T&S PRACTICE #2 (TREBLE CLEF)

CSMTA Achievement Day Name : _____ Teacher code: _____

Terms&Signs Prep Practice 2 Treble Clef   Score : _____ / 100

1. Circle the correct answer. (8x5pts=40)

a. 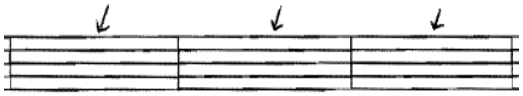 box measure

b. 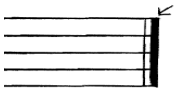 repeat sign double bar line

c. 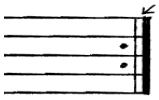 double bar line repeat sign

d. 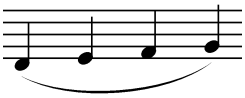 slur tie

e. 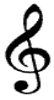 treble clef bass clef

f. 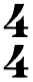 speed signature time signature

g. 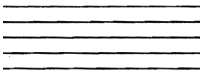 staff double bar

h. 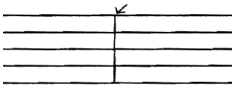 bar line double bar line

2. What does ***p*** mean? Circle the correct answer. Loud Soft (4)

Copyright © 2014 by Colorado State Music Teachers Association

T&S PRACTICE #2 (TREBLE CLEF)

3. Circle the correct names. (7x4pts=28)

a.	*f*	forte	piano
b.	𝅗𝅥.	dotted quarter note	dotted half note
c.	*p*	forte	piano
d.	♩	quarter note	half note
e.	𝅝	whole note	half note
f.	𝅗𝅥	quarter note	half note
g.	𝄽	quarter rest	quarter note

4.

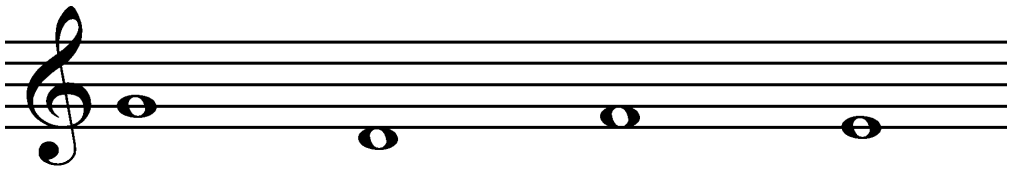

Name these notes. (4x5pts=20)

_____ _____ _____ _____

5. Fill in the blank. (2x4pts=8)

The staff has _____ lines and _____ spaces.

Copyright © 2014 by Colorado State Music Teachers Association

T&S PRACTICE #2 (TREBLE CLEF)

CSMTA Achievement Day Name : _____ Teacher code: _____

Terms&Signs Level 1 Practice 2 Treble Clef Page 1 of 2 Score : _____ / 100

1. Circle one answer in each parenthesis. (2x4pts=8)

A half step is a distance from one key to the (nearest farthest) key on the keyboard.

A whole step is (two three) half steps.

2. Write ***mf*** ***f*** ***p*** ***mp*** in the order of softest to loudest. (4x3pts=12)

_____ _____ _____ _____

softest ←----------→loudest

3.

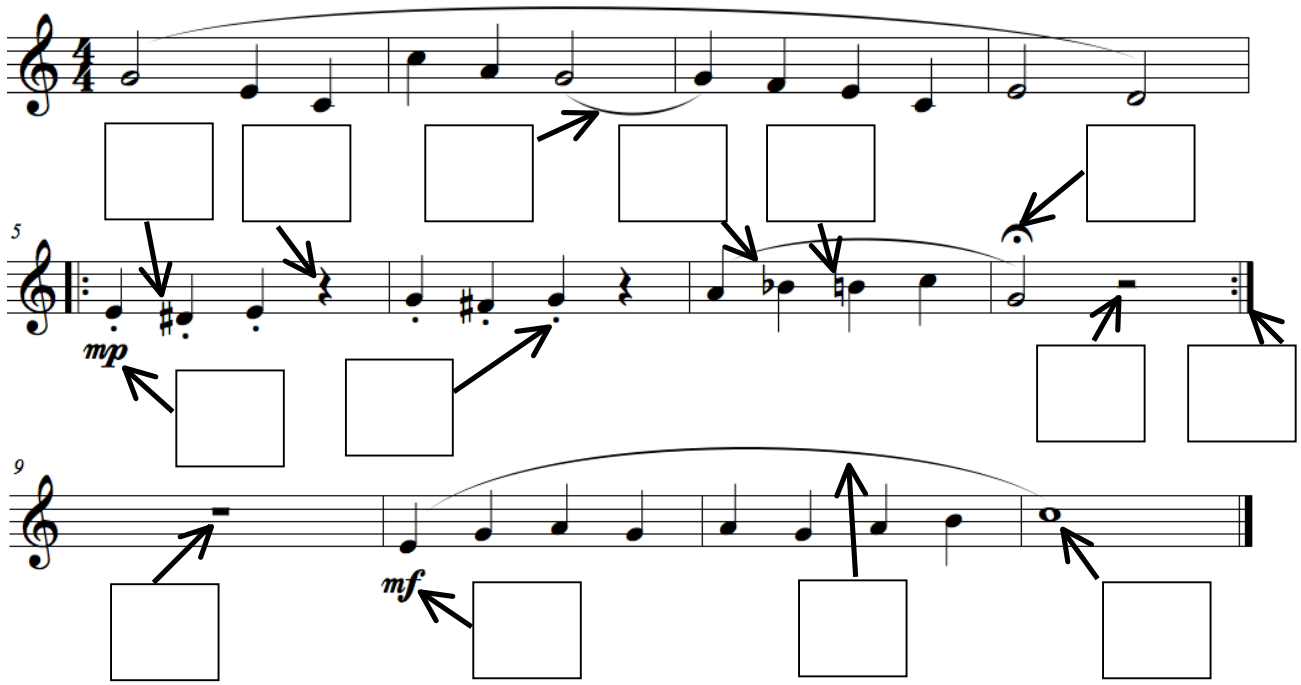

Write the correct letter to match the correct name to the symbol. (14x4pts=56)

_____

A. Sharp	F. Natural	K. Mezzo piano
B. Fermata	G. Quarter rest	L. Whole rest
C. Tie	H. Mezzo forte	M. Flat
D. Repeat sign	I. Slur	N. Staccato
E. Whole note	J. Half rest	

Copyright © 2014 by Colorado State Music Teachers Association

T&S PRACTICE #2 (TREBLE CLEF)

4. Match the meanings to the symbols. (6x4pts=24)

_____ a pause, or hold A. 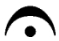

_____ lower a half step B. 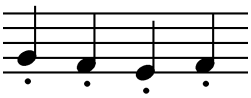

_____ play detached C. 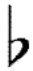

_____ raise a half step D. 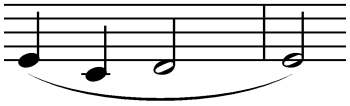

_____ play smoothly connected E. 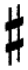

_____ moderately loud F. *mf*

Copyright © 2014 by Colorado State Music Teachers Association

T&S PRACTICE #2 (TREBLE CLEF)

CSMTA Achievement Day Name : _____ Teacher code: _____

Terms&Signs Level 2 Practice 2 Treble Clef Score : _____ / 100

1. For each sign and symbol, choose the correct name from below. (8x3pts=24)

a. 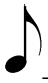 _____

d. _____

g. *ff* _____

b. *pp* _____

e. > or ^ _____

h. 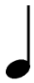 _____

c. 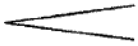 _____

f. *rit.* _____

_____

A. eighth rest
B. crescendo
C. eighth note
D. pianissimo
E. fortissimo
F. accent
G. tenuto
H. ritardando

2. Which of the two tempo markings below is faster? Circle one. (2)

Allegro ***Andante***

3.

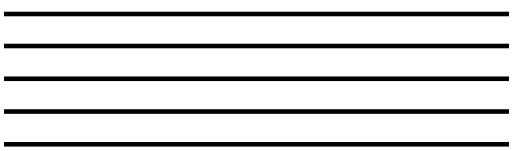

Draw a treble clef. (2)

Copyright © 2014 by Colorado State Music Teachers Association

T&S PRACTICE #2 (TREBLE CLEF)

4. Match the terms with the definitions or symbols. (10x4pts=40)

_____ interval	A. they indicate the volume of music
_____ Allegro	B. a musical sentence
_____ Andante	C. a walking speed
_____ phrase	D. 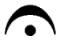
_____ staccato	E. speed of music
_____ fermata	F. lively and quickly
_____ tempo	G. 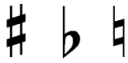
_____ accidentals	H. 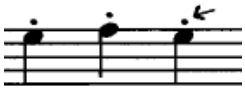
_____ legato	I. distance between two notes
_____ dynamic signs	J. play smoothly connected

5. For each sign and symbol, choose the correct meaning from below. (8x4pts=32)

a. *ff* _____

b. *pp* _____

c. > or ^ _____

d. *rit.* _____

e. 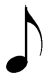 _____

f. 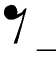 _____

f. 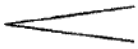 _____

g. 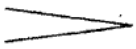 _____

_____

A. half of a quarter note	D. gradually softer	G. gradually louder
B. stress, or play louder	E. very soft	H. half of a quarter rest
C. gradually slow down	F. very loud	

Copyright © 2014 by Colorado State Music Teachers Association

T&S PRACTICE #2 (TREBLE CLEF)

CSMTA Achievement Day Name : _____ Teacher code: _____

Terms&Signs Level 3 Practice 2 Treble Clef Page 1 of 2 Score : _____ / 100

1. Match the signs with their names. (6x4pts=24)

_____ 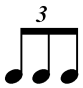

_____ 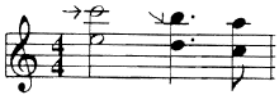

_____ 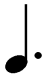

_____ 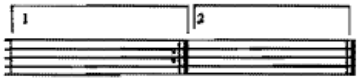

_____ 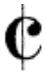

_____ 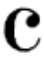

A. ledger line
B. 1st and 2nd ending
C. common time
D. cut time (Alla breve)
E. triplet
F. dotted quarter note

2. Match the terms with their definitions. (8x4pts=32)

A. Gradually softer
B. A scale with 5 notes
C. A group of accidentals at the beginning of each system
D. A scale with a pattern of 'whole-half-whole-whole-half-whole-whole'
E. Play one octave higher or lower than written
F. A scale with a pattern of 'whole-whole-half-whole-whole-whole-half'
G. Return to the beginning, and end at *Fine*
H. Musical sentence

_____ *8 va*
_____ major scale
_____ phrase
_____ pentascale
_____ *D.C. al Fine*
_____ key signature
_____ natural minor scale
_____ decrescendo

Copyright © 2014 by Colorado State Music Teachers Association

T&S PRACTICE #2 (TREBLE CLEF)

3. Which chord is the **minor** chord? Circle A or B. (3)

A 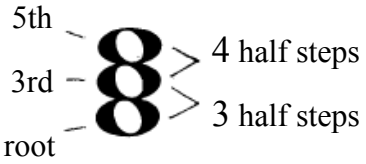

B 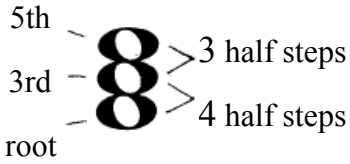

4. Match each tempo marking with its description. (A~D 4x4pts=16, order 3 no partial points, total 19)
Then write the tempo markings from slowest to fastest on the lines given.

_____ Andante	A. medium tempo
_____ Allegretto	B. walking speed
_____ Moderato	C. at ease, slowly
_____ Adagio	D. more lively than Moderato

_____ _____ _____ _____

slowest ←----------→ fastest

5. Circle one correct answer in each parenthesis. (2x3pts=6)

Each major key and its relative minor key share the same (time key) signature. The first note of the minor key is the (5th 6th) note of the major key.

6. Circle the correct answer. (4x4pts=16)

a. 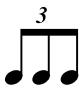 is equal to (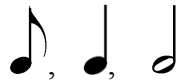).

b. 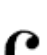 is same as (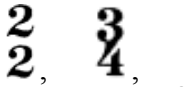).

c. 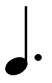 is equal to (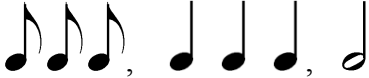).

d. 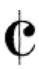 is same as (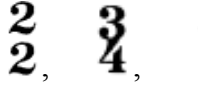).

Copyright © 2014 by Colorado State Music Teachers Association

T&S PRACTICE #2 (TREBLE CLEF)

CSMTA Achievement Day Name : _____ Teacher code: _____

Terms&Signs Level 4 Practice 2 Treble Clef   Score : _____ / 100

1. Match each Italian word with its correct meaning. (7x4pts=28)

_____ meno mosso	A. less motion
_____ dolce	B. little
_____ simile	C. continue in a same manner
_____ ottava (8va)	D. sweetly
_____ poco	E. return to the original tempo
_____ coda	F. ending
_____ a tempo	G. play one octave higher or lower than written

2.

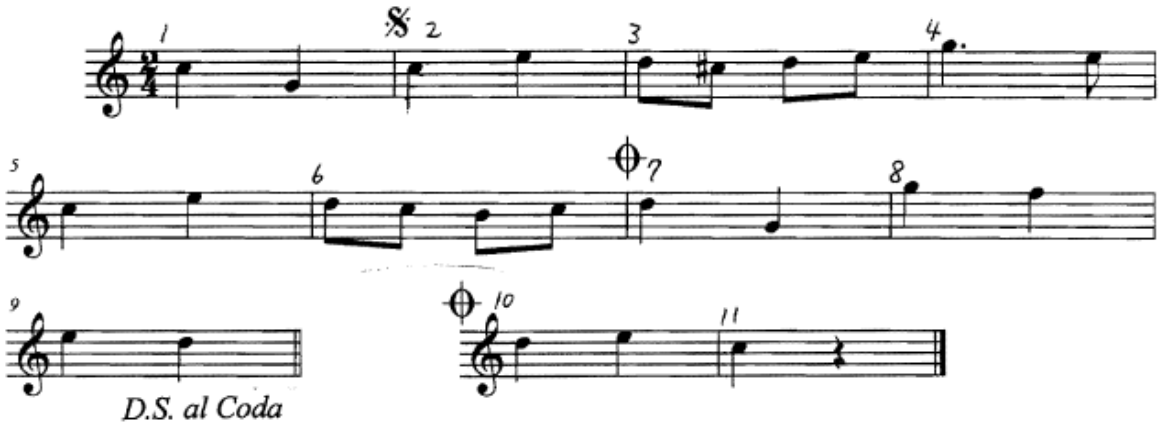

Write the measure numbers in the order in which they would be played in this piece. (4)

____ ____ ____ ____ ____ ____ ____ ____ ____ ____ ____

____ ____ ____ ____ ____

3. Match each tempo marking with its description. (2x4pts=8)

_____ Andantino	A. a modification of "Andante"
_____ Vivace	B. quick, very lively

Copyright © 2014 by Colorado State Music Teachers Association

T&S PRACTICE #2 (TREBLE CLEF)

4. Match each term with its correct meaning, by writing the correct letter next to the term.(5x4pts=20)

A. Two part form (A-B)	_____ binary
B. To write a new piece	_____ imitation
C. A group of accidentals at the beginning of each system	_____ compose
D. To play a composition in a different key	_____ transpose
E. Restatement of a melody in different voices	_____ key signature

5.

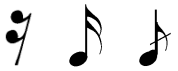

Draw the symbol and choose the meaning. (6x4pts=24)

	symbol	meaning
a. Sixteenth rest	_____	_____
b. Grace note	_____	_____
c. Sixteenth note	_____	_____

Symbol choices

Meaning choices

A. four of these equal one quarter note

B. an ornament note that has little time value

C. four of these equal one quarter rest

6. Write the following tempo markings in the order of slowest to fastest. (4x4pts=16)

Adagio ***Vivace*** ***Allegro*** ***Moderato***

_____ _____ _____ _____

slowest ←----------→ fastest

Copyright © 2014 by Colorado State Music Teachers Association

T&S PRACTICE #2 (TREBLE CLEF)

CSMTA Achievement Day Name : _____ Teacher code: _____

Terms&Signs Level 5 Practice 2 Treble Clef Page 1 of 2 Score : _____ / 100

1. Match the meanings of the following Italian words. (11x4pts=44)

_____ e	A. more
_____ con	B. gradually faster
_____ ***ppp*** (pianississimo)	C. and
_____ ***fp*** (forte piano)	D. in a singing manner
_____ maestoso	E. lively
_____ accelerando	F. majestic, stately
_____ un	G. marked, stressed
_____ cantabile	H. with
_____ più	I. very, very soft
_____ vivo	J. a
_____ marcato	K. loud followed by soft

2. Write the following tempo markings in the order of slowest to fastest. (5x4pts=20)

Presto ***Allegro*** ***Largo*** ***Andante*** ***Vivace***

_____ _____ _____ _____ _____

slowest ←----------→fastest

3.

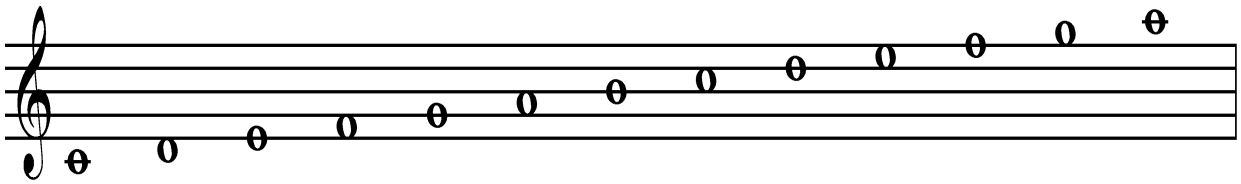

Draw a stem on every note. (4)

Copyright © 2014 by Colorado State Music Teachers Association

T&S PRACTICE #2 (TREBLE CLEF)

4. Match the following terms with definitions. (3x5pts=15)

_____ improvise	A. each voice imitates the first voice
_____ ternary	B. making up pieces as you play
_____ canon	C. A-B-A form (three part form)

5. Choose the definition for each tempo marking. (3x4pts=12)

A. quick, very lively	_____ Largo
B. very fast, rapid	_____ Presto
C. very broad and slow	_____ Vivace

6. What is the name of a form in two parts (A-B)? _____ (5)

Copyright © 2014 by Colorado State Music Teachers Association

T&S PRACTICE #2 (TREBLE CLEF)

CSMTA Achievement Day Name : _____ Teacher code: _____

Terms&Signs Level 6 Practice 2 Treble Clef   Score : _____ 100

1. Which musical example has the syncopation? Circle A or B. (4)

A. Minuet, WoO10, No.2 by Ludwig van Beethoven

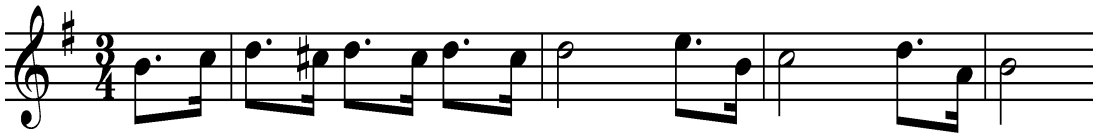

B. Allegro con brio from Symphony No.25, K183 by Wolfgang Amadeus Mozart

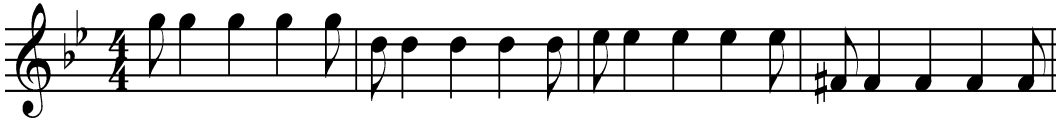

2. Match the meanings of the following words. (8x4pts=32)

_____ con moto	A. follows, continue immediately
_____ subito	B. played in a secretive, mysterious way
_____ sempre	C. with vivacity
_____ con brio	D. sudden emphasis, special stress
_____ misterioso	E. with motion
_____ ***sfz*** (sforzando)	F. always
_____ con spirito	G. suddenly
_____ segue	H. with spirit, spiritedly

3. Choose the correct description for each tempo marking. (4x4pts=16)

a. Larghetto _____	A. slow, serious, solemn
b. Grave _____	B. very fast, rapid
c. Presto _____	C. a very slow tempo
d. Lento _____	D. slightly faster than largo

Copyright © 2014 by Colorado State Music Teachers Association

T&S PRACTICE #2 (TREBLE CLEF)

4.

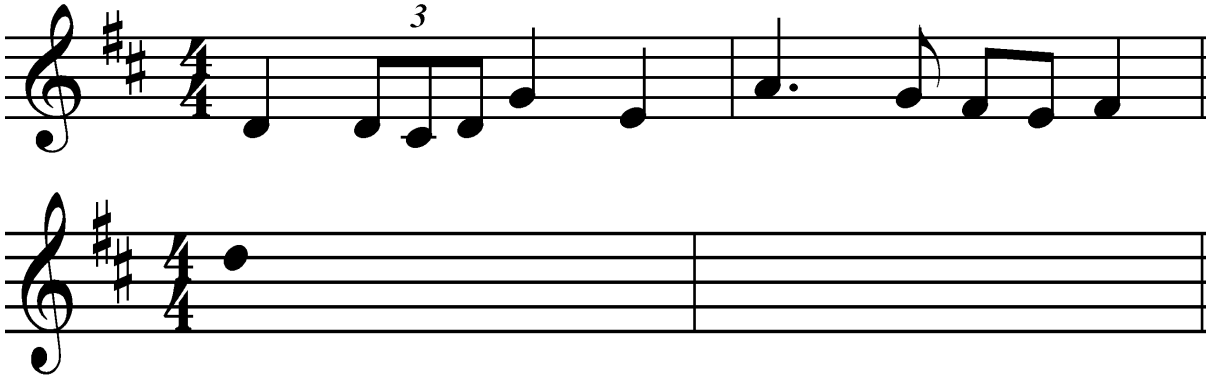

Write this melody one octave higher. The first note is given. (2x3pts each m.=6)

5.

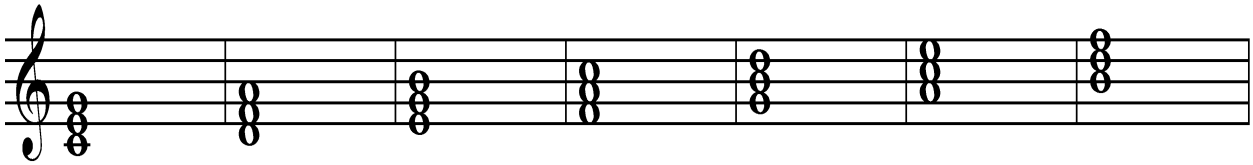

Write the missing names and Roman numerals. (7x3pts=21)

_____	_____	mediant	_____	dominant	sub mediant	leading tone
I	ii	_____	_____	_____	_____	vii°

6. What is the structure of a rondo form? Choose one answer. _____ (4)

a. A-B-A-C-A-B-A b. A-A-B-B c. A-B-A d. A-B-C-A-B-C

7. Circle one correct answer in each parenthesis. (2x4pts=8)

Each major key and its parallel minor key share the same

(tonic key signature). They have the (same different) key signature.

8. Choose the names for each symbol. (3x3pts=9)

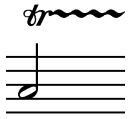

_____

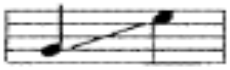

_____

Choices: A. trill
B. glissando

Copyright © 2014 by Colorado State Music Teachers Association

T&S PRACTICE #2 (TREBLE CLEF)

CSMTA Achievement Day Name : _____ Teacher code: _____

Terms&Signs Level 7 Practice 2 Treble Clef   Score : _____ / 100

1.

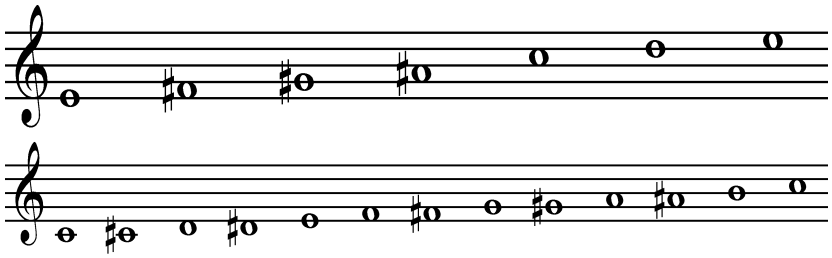

Identify the following scales. (2x3pts=6)
   Choose from: major scale, minor scale, whole tone scale, chromatic scale.
   Write the name on the blank.

_____

_____

2.

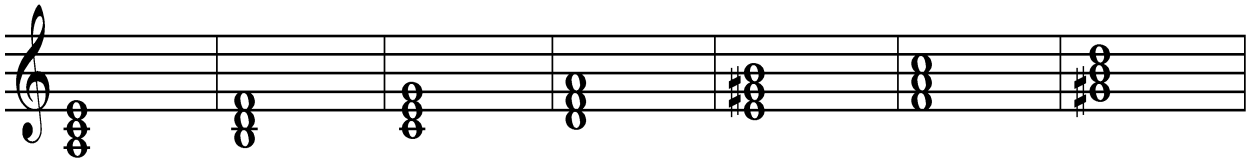

Write the name for the chord built on each scale degree (tonic, dominant, etc.). (12x3pts=36)
   Write the Roman numerals underneath.

_____ _____ _____ _____ _____ _____ _____

_____ ii° _____ _____ _____ _____ vii°

3. Match the meanings of the following Italian words. (7x3pts=21)

_____ tempo primo	A. animated, with spirit
_____ molto	B. playfully, in a joking manner
_____ rallentando	C. much, very
_____ cantando	D. heavy, ponderous
_____ scherzando	E. singing, smooth and flowing
_____ pesante	F. return to the beginning tempo
_____ animato	G. growing slower and slower

Copyright © 2014 by Colorado State Music Teachers Association

T&S PRACTICE #2 (TREBLE CLEF)

4.

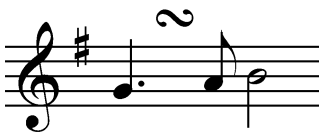

For the symbol below, circle the correct way of playing, A or B. (4)

A. 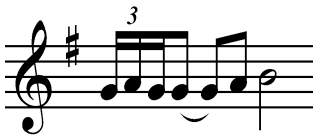

B. 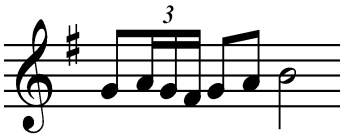

5. Are these sets of notes enharmonically the same or not? (3x4pts=12)
Circle YES or NO for each set.

C sharp / D flat	F sharp / G flat	B flat / B sharp
YES NO	YES NO	YES NO

6. Choose the correct symbols for each term. (3x3pts=9)

Turn _____ Appoggiatura _____ 32nd note _____

a. 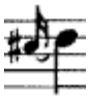 b. 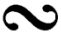 c. 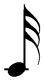

7.

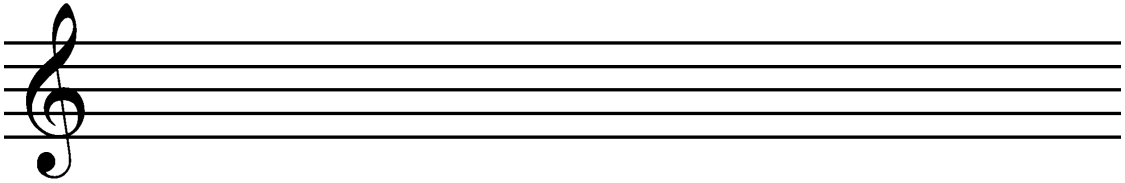

Write a "d natural minor scale," ascending only. (scale 3, pattern 3, total 6)
Write the whole and half step pattern of the natural minor scale.

Pattern _____ _____ _____ _____ _____ _____ _____

8. How do you change a "natural minor scale" to a "harmonic minor scale"? (3)

_____

9.

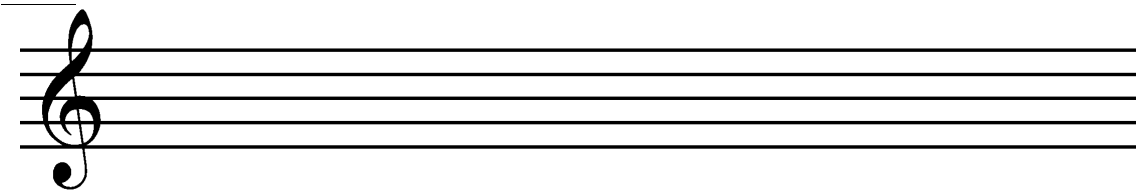

Change the "d natural minor scale" you drew in question 7 above to a "d harmonic minor scale." Use whole notes. (3)

Copyright © 2014 by Colorado State Music Teachers Association

T&S PRACTICE #2 (TREBLE CLEF)

CSMTA Achievement Day Name : _____ Teacher code: _____

Terms&Signs Level 8 Practice 2 Treble Clef   Score : _____ / 100

1. Choose the correct description for each type of triad. (4x4pts=16)

_____ major triad(M)
_____ minor triad(m)
_____ diminished triad(°)
_____ augmented triad(+)

A. a minor 3rd and a perfect 5th from the root
B. similar to a major triad, except the 5th note is raised by a half step
C. similar to a minor triad, except the 5th is lowered by a half step
D. a major 3rd and a perfect 5th from the root

2. Which of these two musical examples contains a "sequence"? Circle A or B. (3)

A.

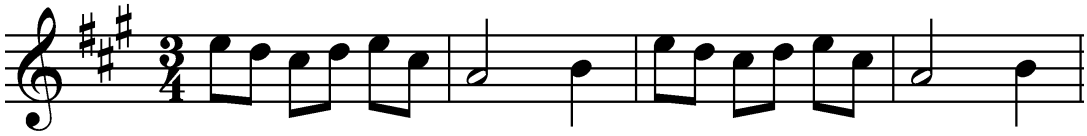

B.

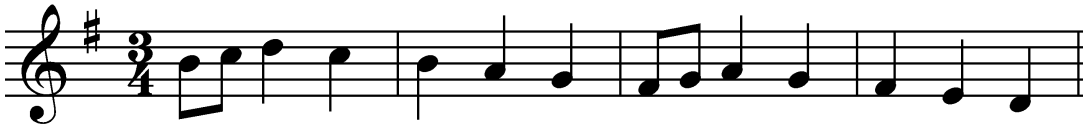

3. Write the missing Roman numerals. (8x3pts=24)

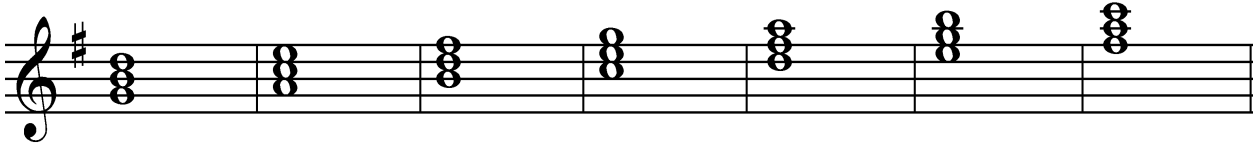

I ii _____ IV _____ vi _____

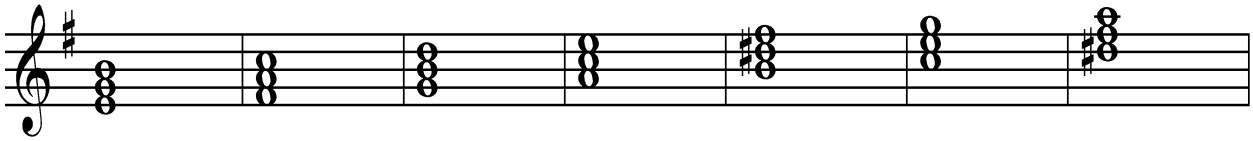

_____ ii° _____ _____ V _____ _____

4. What are the three types of minor scales? (3x3pts=9)

_____ _____ _____

Copyright © 2014 by Colorado State Music Teachers Association

T&S PRACTICE #2 (TREBLE CLEF)

5.

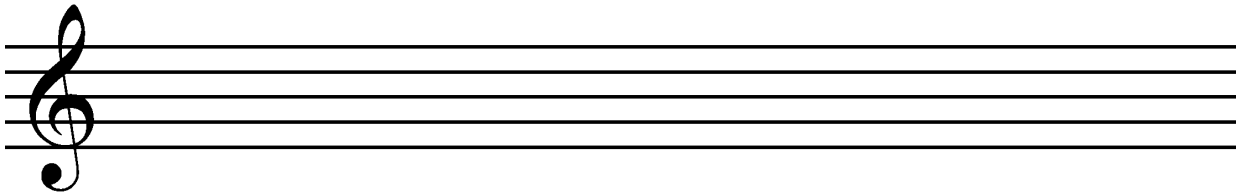

Write a "b melodic minor scale," ascending and descending. Use whole notes. (4)

6. Circle the correct answers within the parenthesis to complete the sentences. (4)

A melodic minor scale has an ascending and a descending portion. To make a natural minor scale into a melodic minor, raise the ([3rd and 4th], [6th and 7th]) notes by one half step when ascending, and lower those notes by one half step when descending.

7. What is the value of the following triplets? Choose the answers. (2x4pts=8)

a. 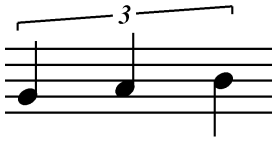

_____

b. 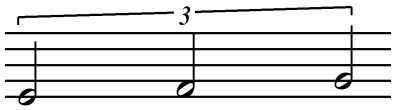

_____

answer choices

A. these three notes equal one half note

B. these three notes equal one whole note

8. Match the meanings of the following Italian words. (8x4pts=32)

_____ brilliante	A. light, airy
_____ smorzando	B. brilliant, showy
_____ semplice	C. with expression, expressively
_____ grazioso	D. dying away
_____ leggiero	E. with special emphasis
_____ espressivo	F. simply
_____ sostenuto	G. gracefully, elegantly
_____ rinforzando	H. sustained, prolonged

Copyright © 2014 by Colorado State Music Teachers Association

T&S PRACTICE #2 (TREBLE CLEF)

CSMTA Achievement Day Name : _____ Teacher code: _____

Terms&Signs Level 9 Practice 2 Treble Clef   Score : _____ / 100

1. Match the meanings of the following Italian words. (9x3pts=27)

_____ morendo	A. but
_____ attacca	B. in an energetic manner, with energy
_____ senza	C. without
_____ energico	D. begin the next section without pause
_____ non troppo	E. "robbed," elasticity of pulse
_____ rubato	F. dying away
_____ legatissimo	G. forcefully, with force
_____ ***fz*** (forzando)	H. not too much
_____ ma	I. very smoothly and evenly

2. Define "diatonic scale." (4)

_____

3. Which scale is a diatonic scale? Circle A or B. (4)

A.

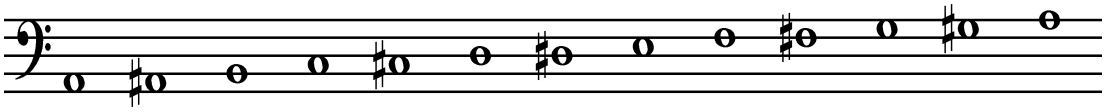

B.

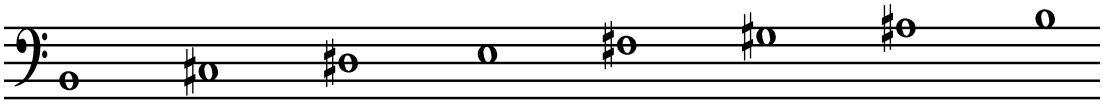

4.

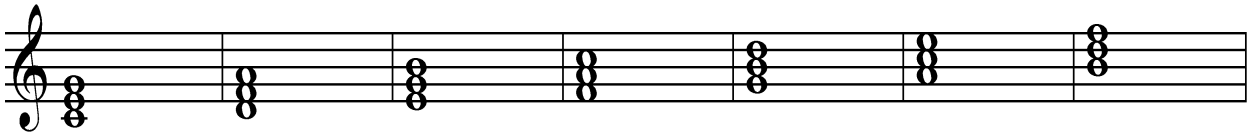

Below is a C major scale with triads in each scale degree. Circle all the primary chords. (4)

Copyright © 2014 by Colorado State Music Teachers Association

T&S PRACTICE #2 (TREBLE CLEF)

5. Write three names of meter type in the boxes marked with ◊. (11x3pts=33)
   Write two names of beat type in the boxes marked with ►.
   Choose the words from below.
   And fill in the boxes A~F with the names that describe the combination of beat type and meter type.

   Word choices : triple, simple, compound, duple, quadruple

Beat	Meter		
	2 beats per measure ◊	3 beats per measure ◊	4 beats per measure ◊
divisible into 2 equal parts ►	A	B	C
divisible into 3 equal parts ►	D	E	F

6.

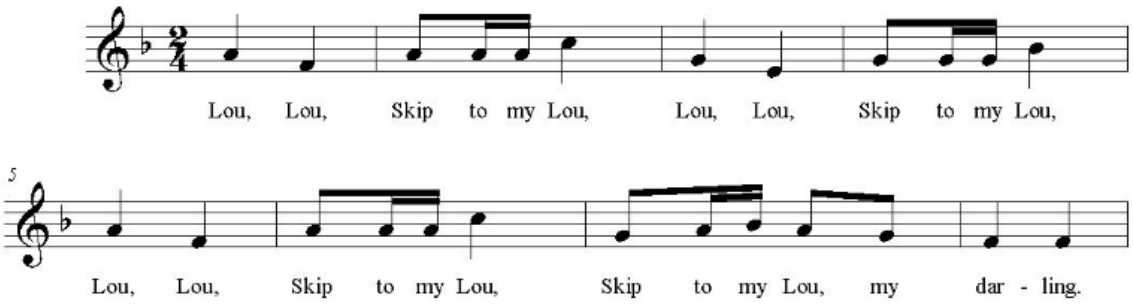

Identify the beat and meter types of the song below. (4)
   Use the letters A~F in the boxes in question 1 above to answer.

Answer : _____

Copyright © 2014 by Colorado State Music Teachers Association

T&S PRACTICE #2 (TREBLE CLEF)

7. Match the following signs with their names and definitions. (4x3pts=12)

	name	definition
𝄫	_____	_____
𝄪	_____	_____

name choices

a. double flat

b. double sharp

definition choices

c. Raise a note by one whole step

d. Lower a note by one whole step

8.

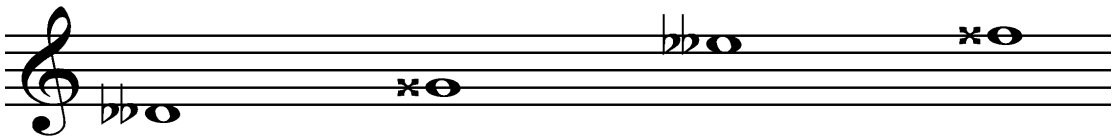

Give an enharmonic spelling for the following notes. (3x4pts=12)

Ex. C _____ _____ _____

Copyright © 2014 by Colorado State Music Teachers Association

T&S PRACTICE #2 (TREBLE CLEF)

CSMTA Achievement Day Name : _____ Teacher code: _____

Terms&Signs Level 10 Practice 2 Treble Clef   Score : _____ / 100

1. Match the meanings of the following Italian words. (10x3pts=30)

_____ risoluto	A. playfully, merrily
_____ agitato	B. growing slower
_____ volante	C. with fire, passionately
_____ L'istesso	D. agitated, excited
_____ ben (or bene)	E. the same
_____ tranquillo	F. in a resolute, decided style
_____ con fuoco	G. flying, light, swift
_____ allargando	H. tranquilly, calmly, quietly
_____ giocoso	I. well, good
_____ stringendo	J. hastening, accelerating rapidly with a crescendo

2. What are the names of three parts or sections of a Sonata-Allegro form? (3x3pts=9)

_____ first section _____ middle section _____ last section

3. Match each type of seventh chord to its definition. (5x4pts=20)

_____ Minor 7th (m7)	A. minor triad + minor 7th
_____ Diminished 7th (°7)	B. diminished triad + diminished 7th
_____ Major 7th (M7)	C. major triad + major 7th
_____ Half-diminished 7th (ø7)	D. major triad + minor 7th
_____ Major-minor 7th (Mm7)	E. diminished triad + minor 7th

4. Define "cadence." (4)

_____

Copyright © 2014 by Colorado State Music Teachers Association

T&S PRACTICE #2 (TREBLE CLEF)

5. Choose the correct answers. (4x4pts=16)

_____ Authentic Cadence

_____ Half cadence

_____ Deceptive cadence

_____ Plagal cadence

A. It sounds like an ending. V→I

B. It sounds unexpected. V→anything except I.
vi is most common.

C. It sounds like music is still continuing. I→V

D. It sounds like an ending. IV→I (Amen cadence)

6.

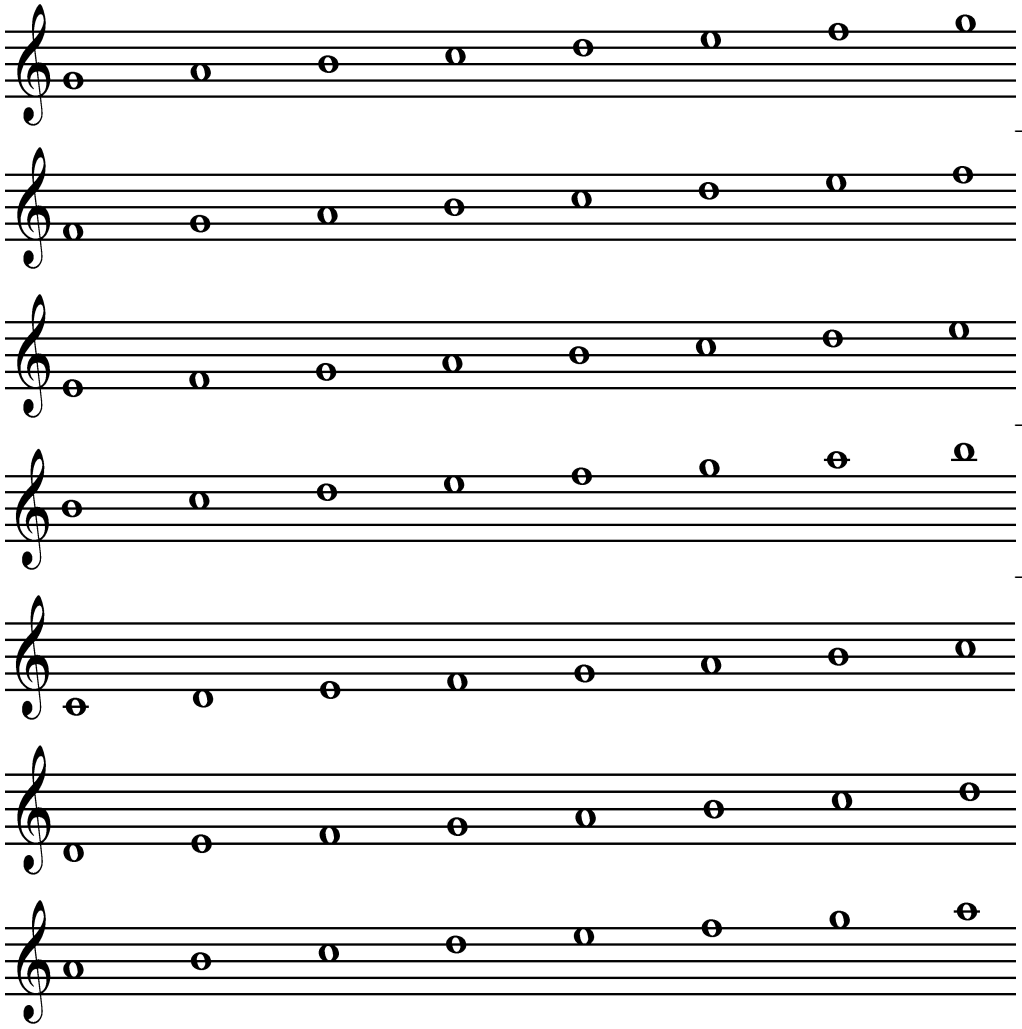

Write the name for each modal scale. (7x3pts=21)

_____

_____

_____

_____

_____

_____

_____

Copyright © 2014 by Colorado State Music Teachers Association

T&S PRACTICE #2 (TREBLE CLEF)

CSMTA Achievement Day Name : _____ Teacher code: _____

Terms&Signs Level 11 Practice 2 Treble Clef   Score : _____ / 100

1. What does "counterpoint" ("contrapuntal") mean? (3)

_____

2. Which music example has more counterpoint? Circle A or B. (3)

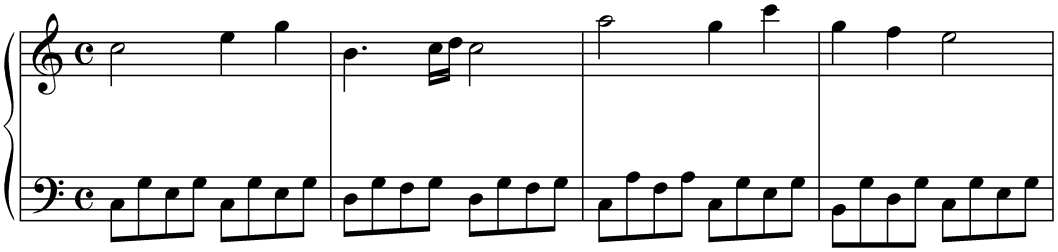

A.

Allegro from Sonata, KV545 by Wolfgang Amadeus Mozart

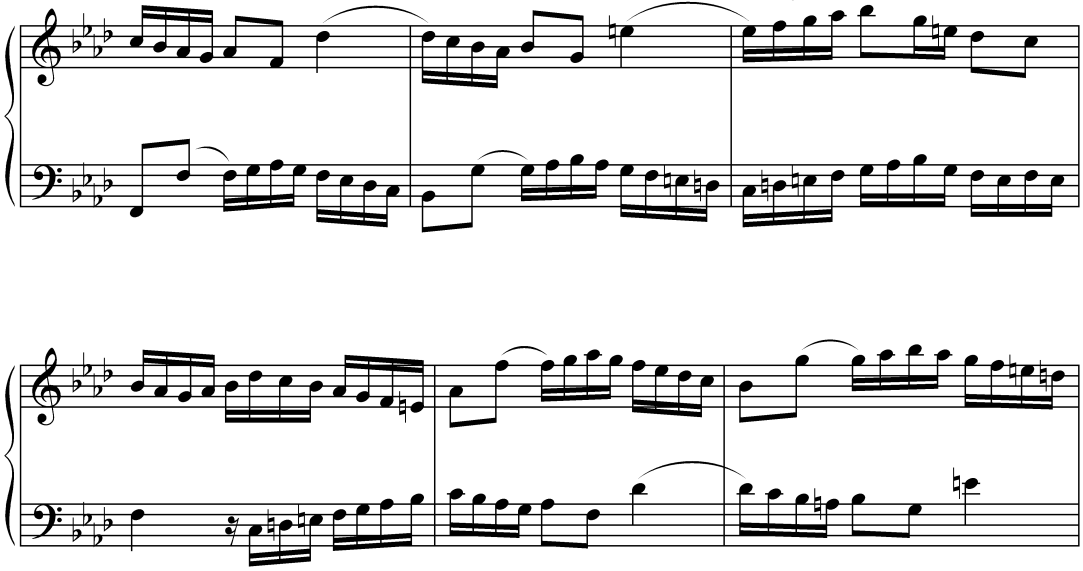

B.

Two Part Invention No.9, BWV780 by Johann Sebastian Bach

3. Define "modulation." (3)

_____

_____

Copyright © 2014 by Colorado State Music Teachers Association

T&S PRACTICE #2 (TREBLE CLEF)

4.

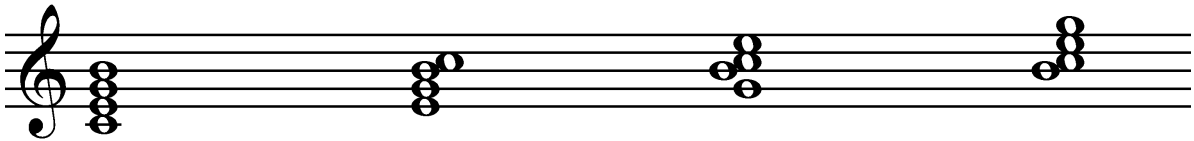

Write the figured bass symbols for the C major 7th chords and its inversions. (4x3pts=12)

root 1st inversion 2nd inversion 3rd inversion

_____ _____ _____ _____

5.

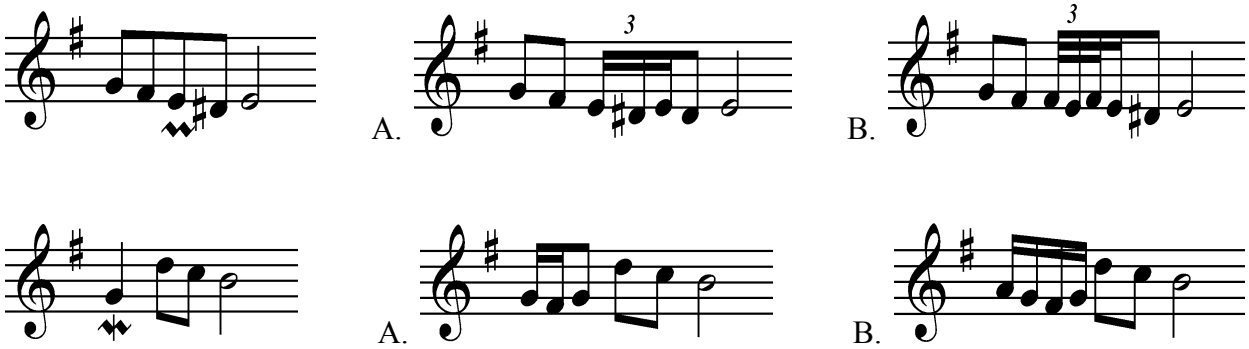

For each symbol, circle the correct way of playing, A or B. (2x3pts=6)

6. Do the following statements describe "modulation" or not? Circle YES or NO. (3x3pts=9)

   a. The first movement of a symphony is in C major. The second movement is in F major.--------- YES NO

   b. The first section of a sonata starts in D major, and ends in A major. --------- YES NO

   c. In the piece in ternary form, A section is in C major, and B section is in c minor. --------- YES NO

7. Explain "monophony" and "polyphony." (3)

_____

_____

_____

Copyright © 2014 by Colorado State Music Teachers Association

T&S PRACTICE #2 (TREBLE CLEF)

8. Match the meanings of the following words. (9x4pts=36)

_____ tanto	A. very little
_____ marziale	B. as much
_____ il tema	C. exact, correct tempo
_____ perdendosi	D. dying away
_____ comodo	E. march-like
_____ assai	F. the theme
_____ tempo giusto	G. largely, broadly
_____ largamente	H. very
_____ pochissimo	I. comfortable

9. Fill in the blanks. (4x4pts=16)

The major-minor 7th chord is made of a major triad and a _____ 7th.

The cadence with the progression of "I→V" is called a _____ cadence.

"Giocoso" means _____ .

The modal scale played 'F-G-A-B-C-D-E-F' is called _____ .

10. Define "non-chord tone." (3)

_____

11.

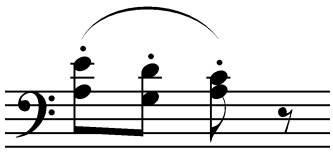

What is the term when notes have a slur AND staccato marks? (2x3pts=6)

_____

How is it played? _____

Copyright © 2014 by Colorado State Music Teachers Association

T&S PRACTICE #2 (TREBLE CLEF)

CSMTA Achievement Day Name : _____ Teacher code: _____

Terms&Signs Level 12 Practice 2 Treble Clef   Score : _____ / 100

1. For the following French words, select the correct definition and write the letter on the line. (6x4pts=24)

_____ peu a peu	A. and
_____ et	B. very
_____ mouvement (or Au Mouvt)	C. back to the original tempo (a tempo)
_____ très	D. little by little
_____ dans	E. without
_____ sans	F. with

2.

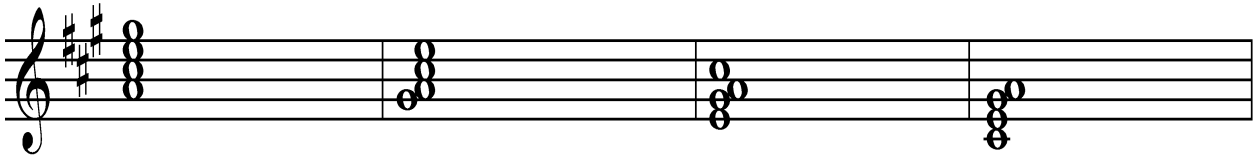

Write the inversion symbols for the 7th chords below. (3x4pts=12)

Ex. 7 _____ _____ _____

3. For the following Italian words, select the correct definition and write the letter on the line. (4x4pts=16)

_____ quasi	A. as if, nearly
_____ affettuoso	B. an alternate version
_____ ossia	C. then, thereafter
_____ poi	D. with affection, very expressively

4.

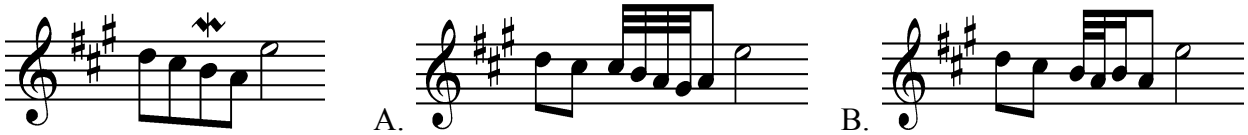

Circle A or B for the correct way of playing the mordent below. (4)

Copyright © 2014 by Colorado State Music Teachers Association

T&S PRACTICE #2 (TREBLE CLEF)

5. Select the correct definition for each type of modulation and write the letter on the line. (3x4pts=12)

_____ Direct modulation

_____ Monophonic modulation

_____ Common chord modulation

A. A phrase ends in one key, and the next phrase starts in a different key.

B. A chord that is common to both keys is used.

C. A single line is used to connect the end of one key to the beginning of another.

6. What do the following German words mean? (2x4pts=8)

Dur _____ Moll _____

7. For each non-chord tone, select the correct definition and write the letter on the line. (4x3pts=12)

_____ suspension _____ neighboring tone

_____ appoggiatura _____ passing tone

A. A tone that is approached by step and left by a step in opposite direction.

B. A chord tone that is suspended to the next chord, then goes down by a step.

C. A tone that is approached by step and left by a step in the same direction.

D. A tone that is approached by a leap and left by a step.

8. Are the following sentences true or false? Circle one. (3x4pts=12)

a. If the piece starts in G major and ends in e minor, a modulation has occurred. True False

b. "Largamente" means "growing slower." True False

c. Polyphony means single line without accompaniment. True False

Copyright © 2014 by Colorado State Music Teachers Association