T&S PRACTICE #2 (PIANO)

CSMTA Achievement Day Name : _____ Teacher code: _____

Terms&Signs Prep A Practice 2 Piano Score : _____ / 100

1. What does ***p*** mean? Circle the correct answer. Loud Soft (4)

2.

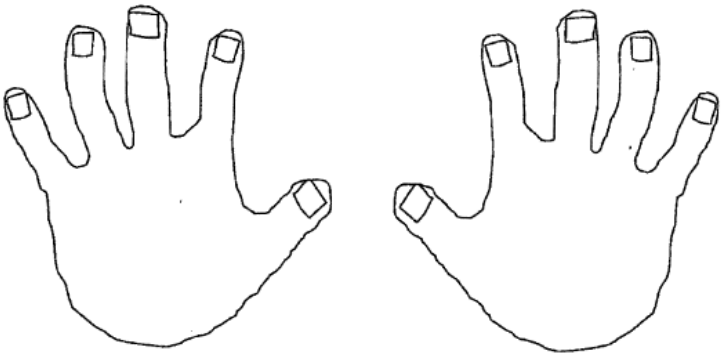

Write the finger number above each finger. (11x2pts=22)
   Mark left hand with "L."

3.

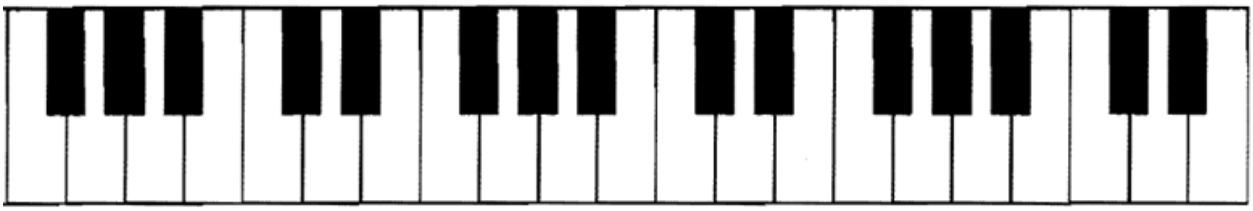

Circle all the groups of **2 black keys**. (3x6pts=18)

4.

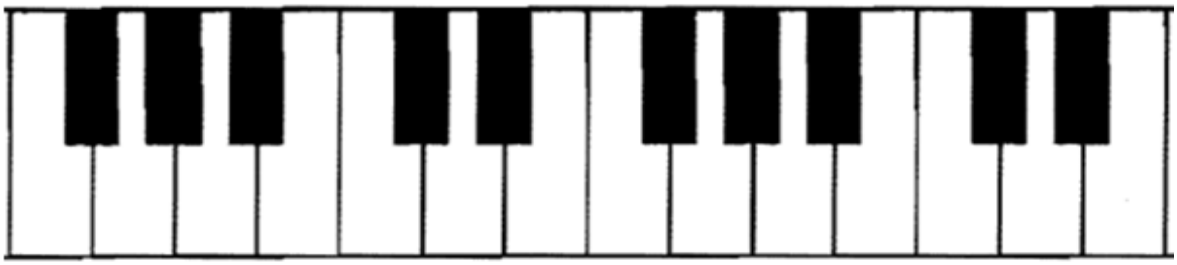

Write the musical alphabet once on the keyboard. (7x2pts=14)

Copyright © 2014 by Colorado State Music Teachers Association

T&S PRACTICE #2 (PIANO)

5. Circle the correct names. (7x6pts=42)

a. 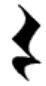 quarter rest quarter note

b. 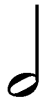 quarter note half note

c. 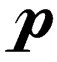 forte piano

d. 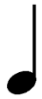 quarter note half note

e. 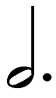 dotted quarter note dotted half note

f. 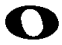 whole note half note

g. 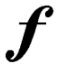 forte piano

Copyright © 2014 by Colorado State Music Teachers Association

T&S PRACTICE #2 (PIANO)

CSMTA Achievement Day Name : _____ Teacher code: _____

Terms&Signs Prep B Practice 2 Piano   Score : _____ / 100

1. Circle the correct answer. (9x6pts=54)

a. 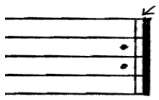 double bar line repeat sign

b. 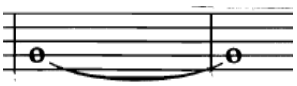 slur tie

c. 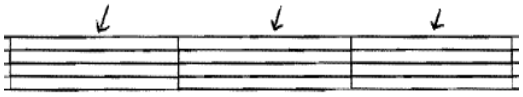 box measure

d. 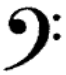 treble clef bass clef

e. 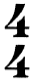 speed signature time signature

f. 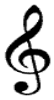 treble clef bass clef

g. 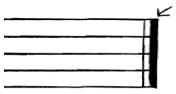 repeat sign double bar line

h. 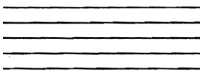 staff double bar

i. 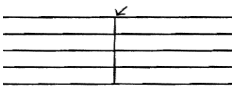 bar line double bar line

Copyright © 2014 by Colorado State Music Teachers Association

T&S PRACTICE #2 (PIANO)

2. Tie or Slur ? Circle one. (2x5pts=10)

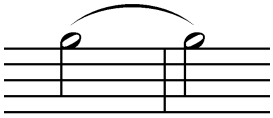

Tie Slur

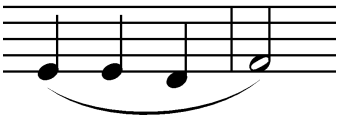

Tie Slur

3. Fill in the blank. (2x6pts=12)

The staff has _____ lines and _____ spaces.

4.

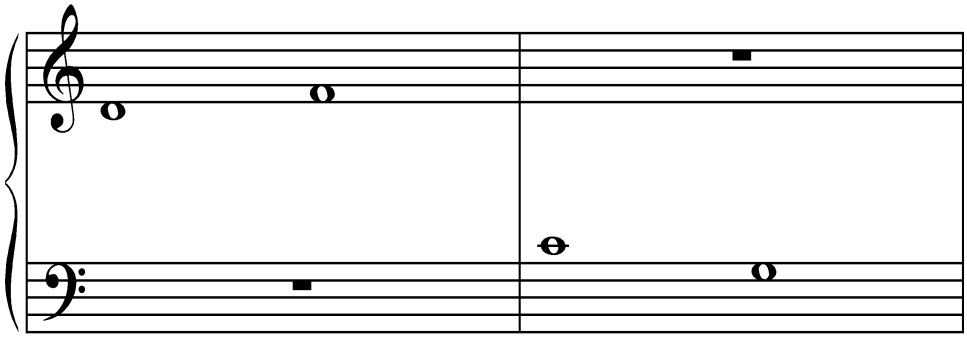

Name these notes. (4x6pts=24)

_____ _____ _____ _____

Copyright © 2014 by Colorado State Music Teachers Association

T&S PRACTICE #2 (PIANO)

CSMTA Achievement Day Name : _____ Teacher code: _____

Terms&Signs Level 1 Practice 2 Piano Page 1 of 2 Score : _____ / 100

1.

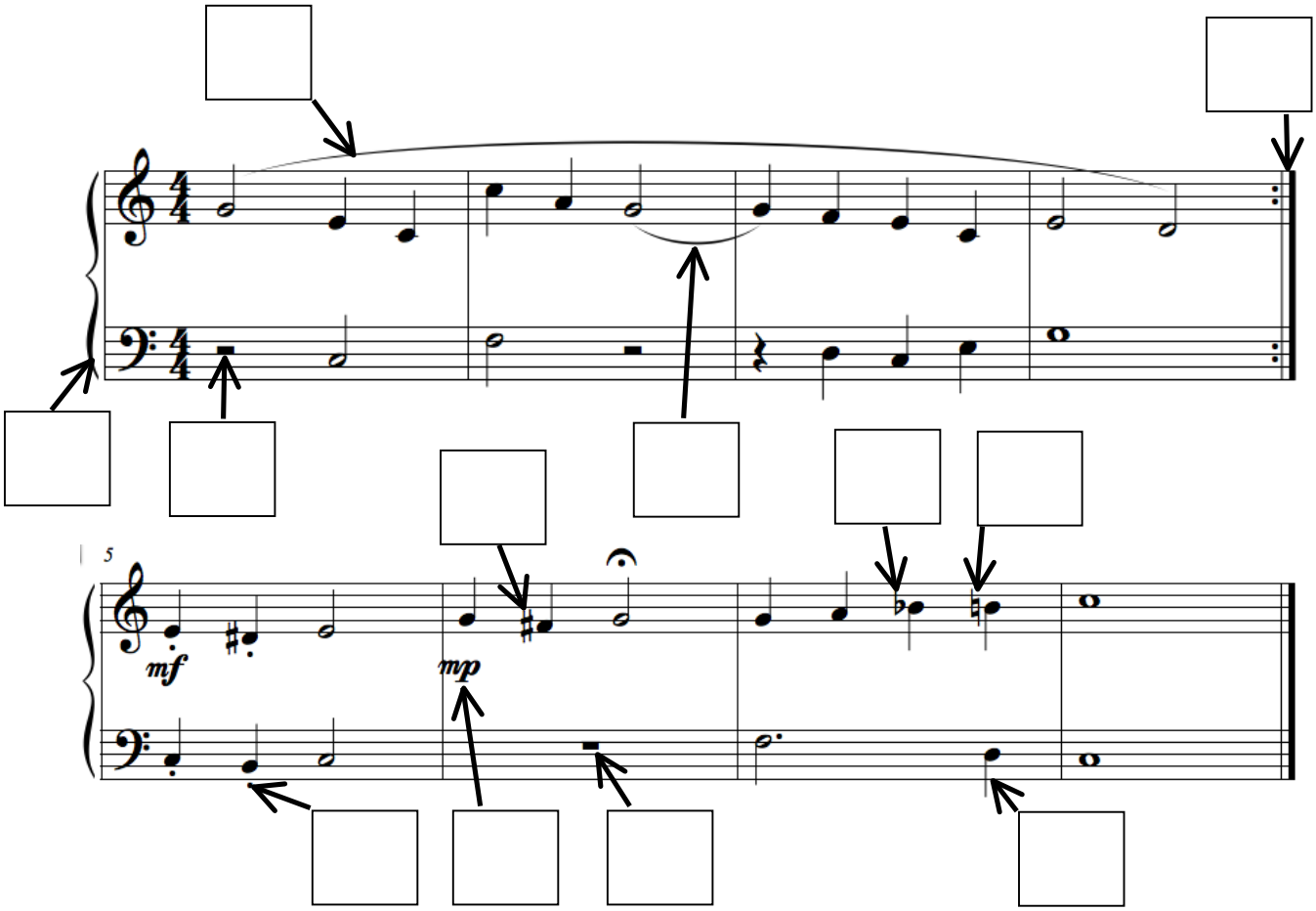

Write the correct letter to match the correct name to the symbol. (12x4pts=48)

_____

A. Whole rest	E. Natural	I. Brace
B. Half rest	F. Slur	J. Staccato
C. Mezzo piano	G. Quarter note	K. Tie
D. Repeat sign	H. Sharp	L. Flat

2. Write ***mf*** ***mp*** ***f*** ***p*** in the order of softest to loudest. (4x4pts=16)

_____ _____ _____ _____

softest ←----------→loudest

Copyright © 2014 by Colorado State Music Teachers Association

T&S PRACTICE #2 (PIANO)

3.

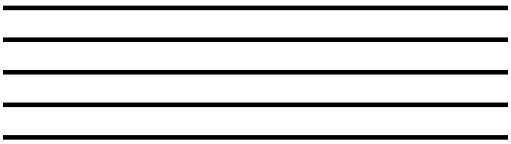

Draw a bass clef. (4)

4. Circle one answer in each parenthesis. (2x4pts=8)

A half step is a distance from one key to the (nearest farthest) key on the keyboard.
A whole step is (two three) half steps.

5. Match the meanings to the symbols. (6x4pts=24)

_____ play detached A. 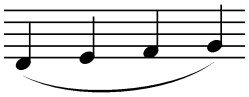

_____ lower a half step B. 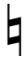

_____ moderately soft C. 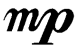

_____ cancels sharp or flat D. 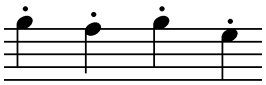

_____ play smoothly connected E. 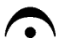

_____ a pause, or hold F. 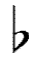

Copyright © 2014 by Colorado State Music Teachers Association

T&S PRACTICE #2 (PIANO)

CSMTA Achievement Day Name : _____ Teacher code: _____

Terms&Signs Level 2 Practice 2 Piano Score : _____ / 100

1. Match the terms with the definitions or symbols. (11x3pts=33)

_____ phrase	A. a walking speed
_____ Allegro	B. *mf*
_____ Andante	C. distance between two notes
_____ accidentals	D. 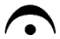
_____ triad or chord	E. speed of music
_____ mezzo forte	F. lively and quickly
_____ tempo	G. 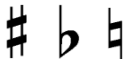
_____ interval	H. 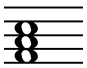
_____ legato	I. 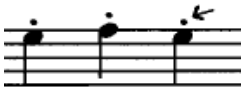
_____ fermata	J. play smoothly connected
_____ staccato	K. a musical sentence

2. Draw a treble clef and a bass clef. (2x4pts=8)

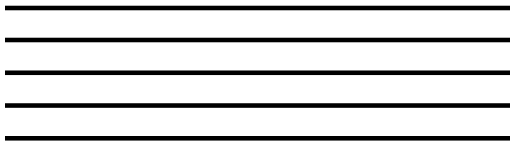

treble clef

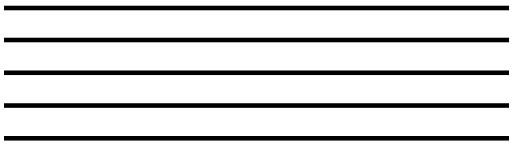

bass clef

3. Which of the two tempo markings below is faster? Circle one. (3)

Allegro ***Andante***

Copyright © 2014 by Colorado State Music Teachers Association

T&S PRACTICE #2 (PIANO)

4. For each sign and symbol, choose the correct name from below. (8x4pts=32)

a. ♪ _____ d. 𝄾 _____ g. *ff* _____

b. *pp* _____ e. > or ^ _____ h. 𝅗𝅥 _____

c. < _____ f. *rit.* _____

_____

A. eighth rest
B. crescendo
C. eighth note
D. pianissimo
E. fortissimo
F. accent
G. tenuto
H. ritardando

5. For each sign and symbol, choose the correct meaning from below. (8x3pts=24)

a. *ff* _____ d. *rit.* _____ g. < _____

b. *pp* _____ e. ♪ _____ h. > _____

c. > or ^ _____ f. 𝄾 _____

_____

A. half of a quarter note
B. stress, or play louder
C. gradually slow down
D. gradually softer
E. very soft
F. very loud
G. gradually louder
H. half of a quarter rest

Copyright © 2014 by Colorado State Music Teachers Association

T&S PRACTICE #2 (PIANO)

CSMTA Achievement Day Name : _____ Teacher code: _____

Terms&Signs Level 3 Practice 2 Piano Page 1 of 2 Score : _____ / 100

1. Match the signs with their names. (8x3pts=24)

_____ 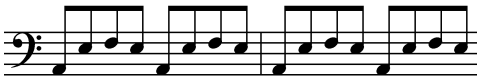

_____ 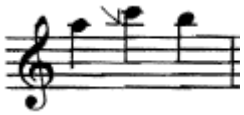

_____ 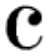

_____ 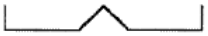

_____ 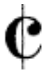

_____ 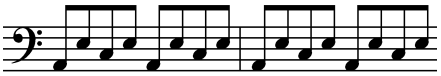

_____ 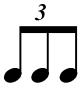

_____ 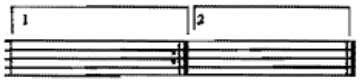

A. ledger line
B. 1st and 2nd ending
C. cut time (Alla breve)
D. common time
E. ostinato
F. Alberti bass
G. triplet
H. pedal marking

2. Which chord is the **minor** chord? Circle A or B. (3)

A 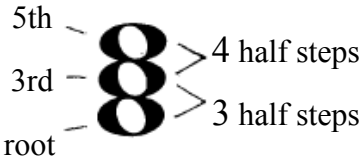

B 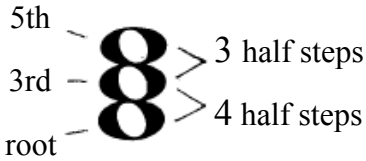

3. Match each tempo marking with its description. Then write the tempo markings from slowest to fastest on the lines given. (A~D 4x3pts=12, order 3 no partial points, total 15)

_____ Andante A. medium tempo
_____ Allegretto B. walking speed
_____ Moderato C. at ease, slowly
_____ Adagio D. more lively than Moderato

_____ _____ _____ _____

slowest ←----------→fastest

Copyright © 2014 by Colorado State Music Teachers Association

T&S PRACTICE #2 (PIANO)

4. Match the terms with their definitions. (10x4pts=40)

A. 4 consecutive notes with a pattern of whole step, whole step, half step

B. A scale with 5 notes

C. A scale with a pattern of 'whole-whole-half-whole-whole-whole-half'

D. Broken chord played in a continuous manner

E. Return to the beginning, and end at *Fine*

F. Tonal center of a composition

G. Musical sentence

H. Play one octave higher or lower than written

I. A scale with a pattern of 'whole-half-whole-whole-half-whole-whole'

J. A group of accidentals at the beginning of each system

_____ natural minor scale
_____ key
_____ phrase
_____ pentascale
_____ *D.C. al Fine*
_____ tetrachord scale
_____ arpeggio
_____ key signature
_____ major scale
_____ *8 va*

5. Circle the correct answer. (4x3pts=12)

a. 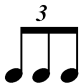 is equal to (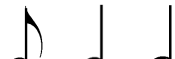).

b. 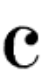 is same as (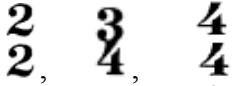).

c. 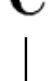 is equal to (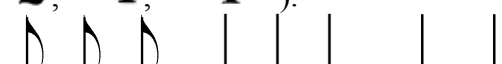).

d. 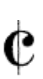 is same as (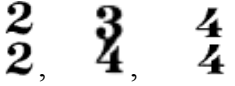).

6. Circle one correct answer in each parenthesis. (2x3pts=6)

Each major key and its relative minor key share the same (time key) signature. The first note of the minor key is the (5th 6th) note of the major key.

Copyright © 2014 by Colorado State Music Teachers Association

T&S PRACTICE #2 (PIANO)

CSMTA Achievement Day Name : _____ Teacher code: _____

Terms&Signs Level 4 Practice 2 Piano   Score : _____ / 100

1. Write the following tempo markings in the order of slowest to fastest. (4x4pts=16)

Allegro ***Adagio*** ***Vivace*** ***Moderato***

_____ _____ _____ _____

slowest ←----------→fastest

2.

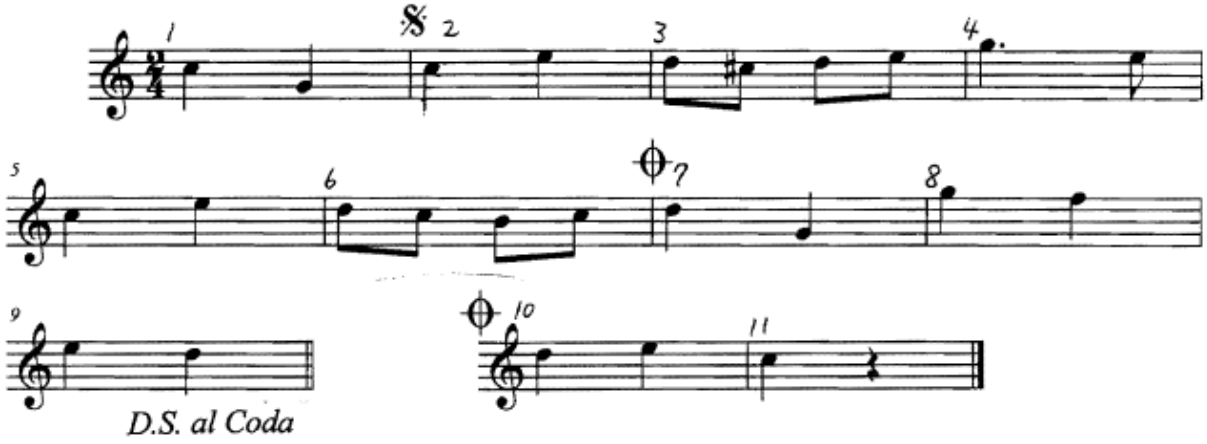

Write the measure numbers in the order in which they would be played in this piece. (5)

____ ____ ____ ____ ____ ____ ____ ____ ____ ____ ____

____ ____ ____ ____ ____

3. Match each term with its correct meaning, by writing the correct letter next to the term.(6x4pts=24)

A. A chord with the root on the bottom _____ transpose

B. A group of accidentals at the beginning of each system _____ binary

C. To play a composition in a different key _____ imitation

D. Restatement of a melody in different voices _____ root position

E. To write a new piece _____ key signature

F. Two part form (A-B) _____ compose

Copyright © 2014 by Colorado State Music Teachers Association

T&S PRACTICE #2 (PIANO)

4. Which one of the following two examples is "Alberti bass" Circle A or B. (3)

A 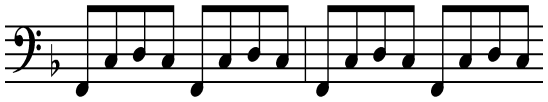

B 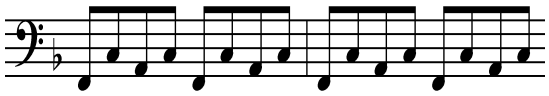

5.

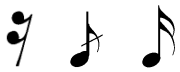

Draw the symbol and choose the meaning. (6x3pts=18)

	symbol	meaning
a. Sixteenth rest	_____	_____
b. Grace note	_____	_____
c. Sixteenth note	_____	_____

Symbol choices

Meaning choices

A. four of these equal one quarter note

B. an ornament note that has little time value

C. four of these equal one quarter rest

6. Match each Italian word with its correct meaning. (7x4pts=28)

_____ a tempo	A. return to the original tempo
_____ dolce	B. little
_____ ottava (8va)	C. ending
_____ non	D. sweetly
_____ meno mosso	E. not
_____ coda	F. play one octave higher or lower than written
_____ poco	G. less motion

7. Match each tempo marking with its description. (2x3pts=6)

_____ Vivace	A. a modification of "Andante"
_____ Andantino	B. quick, very lively

Copyright © 2014 by Colorado State Music Teachers Association

T&S PRACTICE #2 (PIANO)

CSMTA Achievement Day Name : _____ Teacher code: _____

Terms&Signs Level 5 Practice 2 Piano   Score : _____ / 100

1. Choose the definition for each tempo marking. (3x3pts=9)

   A. quick, very lively _____ Largo
   B. very broad and slow _____ Vivace
   C. very fast, rapid _____ Presto

2.

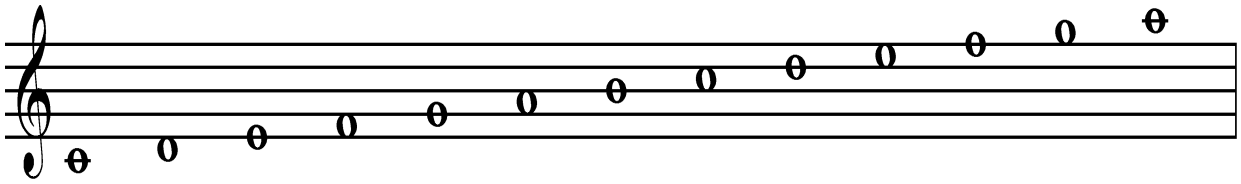

Draw a stem on every note. (3)

3. What is the name of a form in two parts (A-B)? _____ (3)

4. Match the following terms with definitions. (4x3pts=12)

   _____ ternary A. each voice imitates the first voice
   _____ improvise B. making up pieces as you play
   _____ canon C. a chord not in root position
   _____ inversion D. A-B-A form (three part form)

5. Write the following tempo markings in the order of slowest to fastest. (5x2pts=10)

   Andante ***Vivace*** ***Presto*** ***Largo*** ***Allegro***

   _____ _____ _____ _____ _____

   slowest ←----------→fastest

Copyright © 2014 by Colorado State Music Teachers Association

T&S PRACTICE #2 (PIANO)

6.

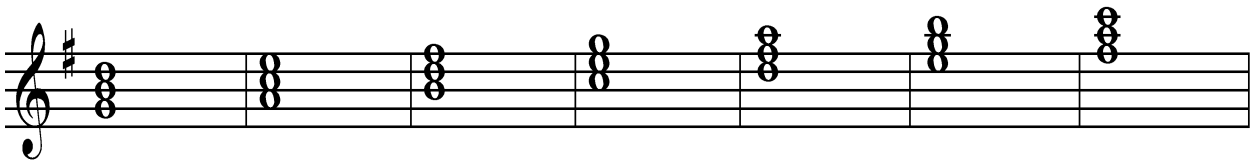

Write the name for the chord built on each scale degree (tonic, dominant, etc.). (13x3pts=39)
   Write the Roman numerals underneath.

_____ _____ _____ _____ _____ _____ _____

_____ _____ _____ _____ _____ _____ vii°

7. Match the meanings of the following Italian words. (8x3pts=24)

_____ vivo	A. marked, stressed
_____ ***ppp*** (pianississimo)	B. lively
_____ poco a poco	C. more
_____ più	D. very, very soft
_____ maestoso	E. gradually faster
_____ accelerando	F. majestic, stately
_____ con	G. little by little
_____ marcato	H. with

Copyright © 2014 by Colorado State Music Teachers Association

T&S PRACTICE #2 (PIANO)

CSMTA Achievement Day Name : _____ Teacher code: _____

Terms&Signs Level 6 Practice 2 Piano   Score : _____ / 100

1.

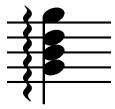

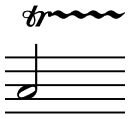

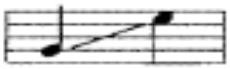

Choose the names for each symbol. (3x3pts=9)

_____ _____ _____

Choices: A. glissando B. trill C. roll

2. Match the meanings of the following words. (9x4pts=36)

_____ con spirito	A. always
_____ con brio	B. suddenly
_____ sempre	C. with vivacity
_____ segue	D. one string, use the soft pedal
_____ subito	E. with spirit, spiritedly
_____ misterioso	F. follows, continue immediately
_____ una corda	G. played in a secretive, mysterious way
_____ con moto	H. sudden emphasis, special stress
_____ ***sfz*** (sforzando)	I. with motion

3.

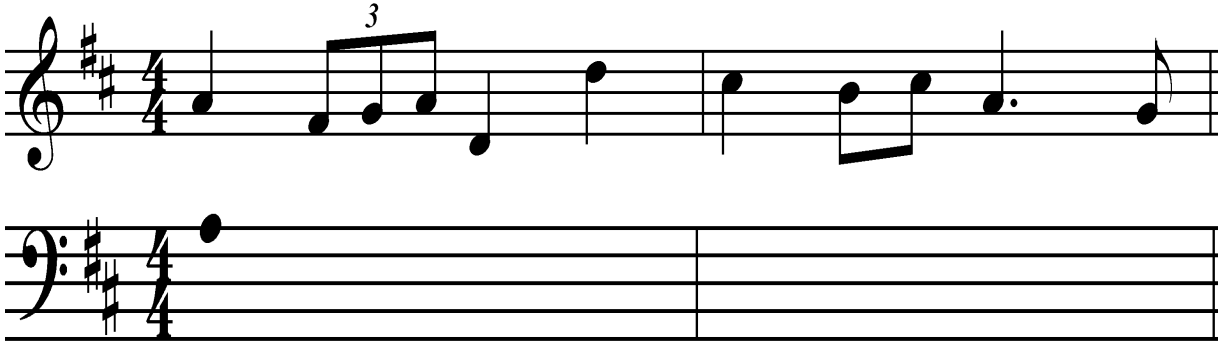

Write this melody one octave lower in the bass clef. The first note is given. (2x3pts each m.=6)

4. What is the structure of a rondo form? Choose one answer. _____ (3)

a. A-B-A b. A-A-B-B c. A-B-A-C-A-B-A d. A-B-C-A-B-C

Copyright © 2014 by Colorado State Music Teachers Association

T&S PRACTICE #2 (PIANO)

5. Choose the correct description for each tempo marking. (4x4pts=16)

   a. Larghetto _____ A. a very slow tempo

   b. Presto _____ B. very fast, rapid

   c. Lento _____ C. slightly faster than largo

   d. Grave _____ D. slow, serious, solemn

6. Which musical example has the syncopation? Circle A or B. (3)

A. Minuet, WoO10, No.2 by Ludwig van Beethoven

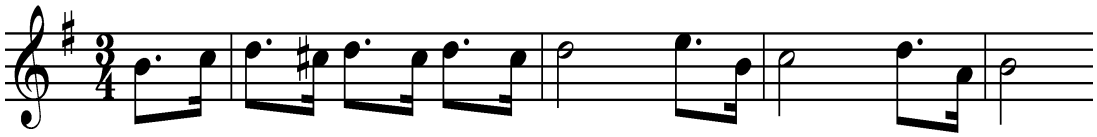

B. Allegro con brio from Symphony No.25, K183 by Wolfgang Amadeus Mozart

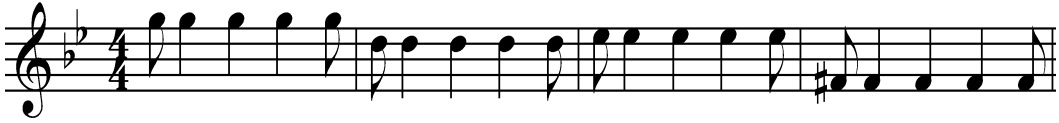

7.

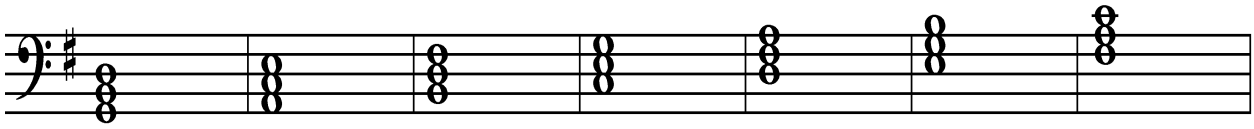

Write the missing names and Roman numerals. (7x3pts=21)

_____	super tonic	_____	sub dominant	_____	_____	leading tone
I	_____	_____	IV	_____	vi	vii°

8. Circle one correct answer in each parenthesis. (2x3pts=6)

   Each major key and its parallel minor key share the same

   (tonic key signature). They have the (same different) key signature.

Copyright © 2014 by Colorado State Music Teachers Association

T&S PRACTICE #2 (PIANO)

CSMTA Achievement Day Name : _____ Teacher code: _____

Terms&Signs Level 7 Practice 2 Piano   Score : _____ / 100

1.

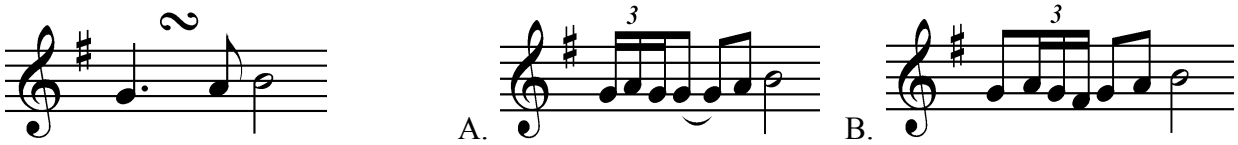

For the symbol below, circle the correct way of playing, A or B. (4)

2.

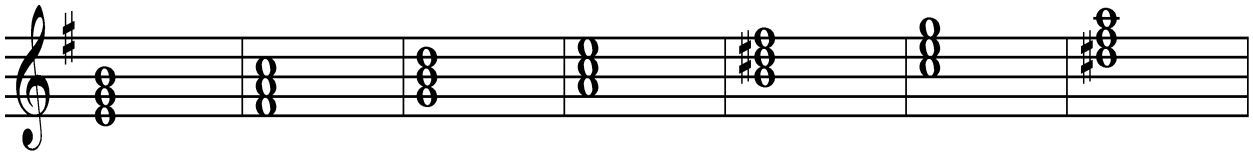

Write the name for the chord built on each scale degree (tonic, dominant, etc.). (12x3pts=36)
Write the Roman numerals underneath.

_____ _____ _____ _____ _____ _____ _____

_____ ii° _____ _____ _____ _____ vii°

3. Are these sets of notes enharmonically the same or not? Circle YES or NO for each set. (3x3pts=9)

C sharp / D flat	F sharp / G flat	B flat / B sharp
YES NO	YES NO	YES NO

4. Match the meanings of the following Italian words. (8x3pts=24)

_____ molto	A. in the style of a march
_____ alla marcia	B. heavy, ponderous
_____ rallentando	C. 3 strings (release soft pedal)
_____ pesante	D. growing slower and slower
_____ scherzando	E. return to the beginning tempo
_____ tre corde	F. playfully, in a joking manner
_____ cantando	G. much, very
_____ tempo primo	H. singing, smooth and flowing

Copyright © 2014 by Colorado State Music Teachers Association

T&S PRACTICE #2 (PIANO)

5.

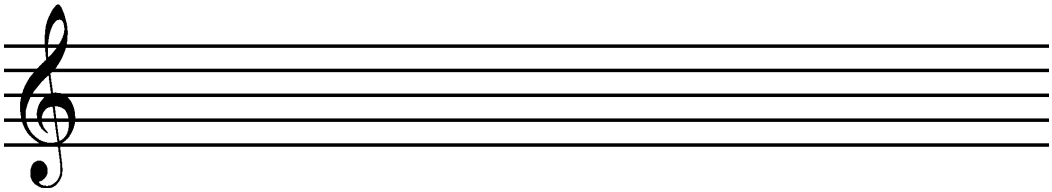

Write a "d natural minor scale," ascending only. (scale 3, pattern 3, total 6)
   Write the whole and half step pattern of the natural minor scale.

Pattern _____ _____ _____ _____ _____ _____ _____

6. How do you change a "natural minor scale" to a "harmonic minor scale"? (3)

_____

7.

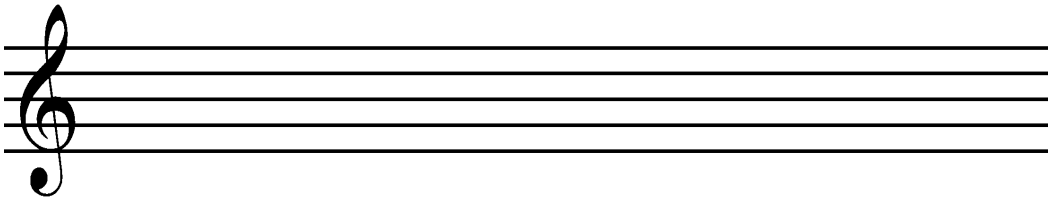

Change the "d natural minor scale" you drew in question 7 above to a "d harmonic minor scale." Use whole notes. (3)

8.

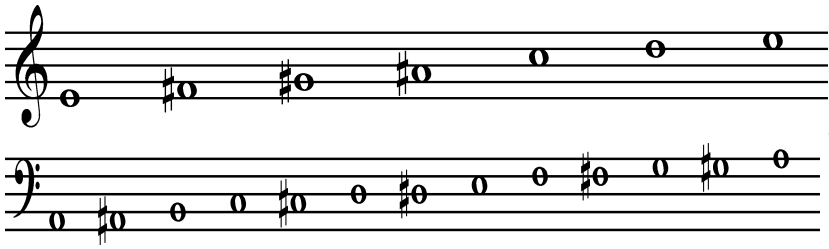

Identify the following scales. Choose from: major scale, minor scale, whole tone scale, chromatic scale. Write the name on the blank. (2x3pts=6)

_____

_____

9. Choose the correct symbols for each term. (3x3pts=9)

32nd note _____ Turn _____ Appoggiatura _____

a. 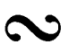 b. 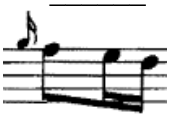 c. 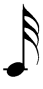

Copyright © 2014 by Colorado State Music Teachers Association

T&S PRACTICE #2 (PIANO)

CSMTA Achievement Day Name : _____ Teacher code: _____

Terms&Signs Level 8 Practice 2 Piano   Score : _____ / 100

1. Match the meanings of the following Italian words. (8x4pts=32)

_____ brilliante	A. light, airy
_____ smorzando	B. brilliant, showy
_____ semplice	C. with expression, expressively
_____ grazioso	D. dying away
_____ leggiero	E. with special emphasis
_____ espressivo	F. simply
_____ sostenuto	G. gracefully, elegantly
_____ rinforzando	H. sustained, prolonged

2. Write the missing Roman numerals. (8x3pts=24)

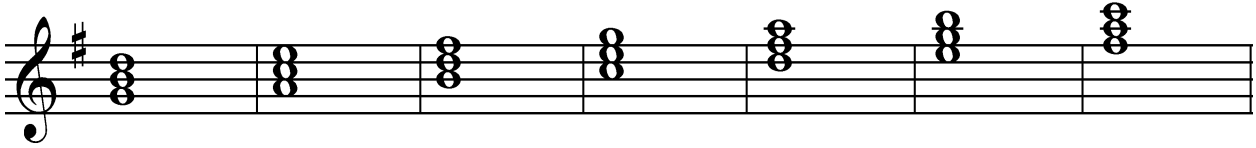

I ii _____ IV _____ vi _____

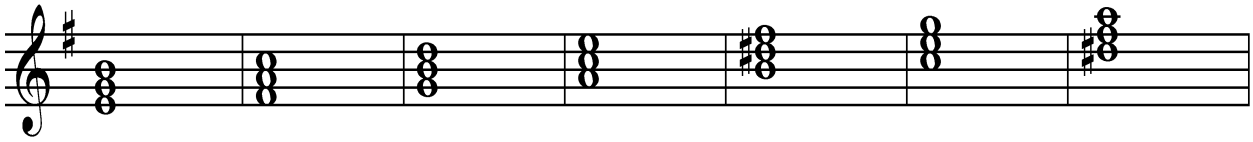

_____ ii° _____ _____ V _____ _____

3. Circle the correct answers within the parenthesis to complete the sentences. (4)

A melodic minor scale has an ascending and a descending portion. To make a natural minor scale into a melodic minor, raise the ([3rd and 4th], [6th and 7th]) notes by one half step when ascending, and lower those notes by one half step when descending.

4.

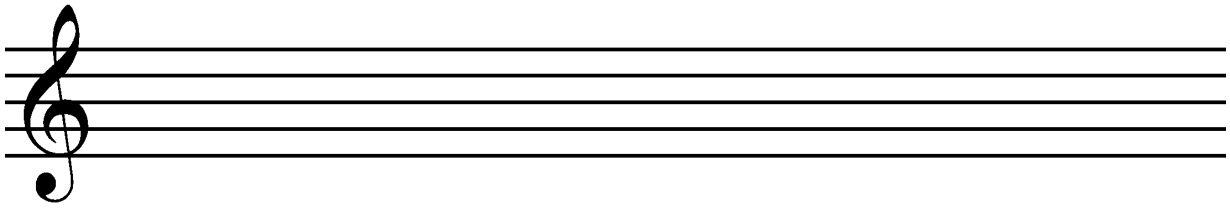

Write a "b melodic minor scale, ascending and descending." (4)
Use whole notes.

Copyright © 2014 by Colorado State Music Teachers Association

T&S PRACTICE #2 (PIANO)

5. What are the three types of minor scales? (3x3pts=9)

_____ _____ _____

6. Which of these two musical examples contains a "sequence"? Circle A or B. (3)

A.

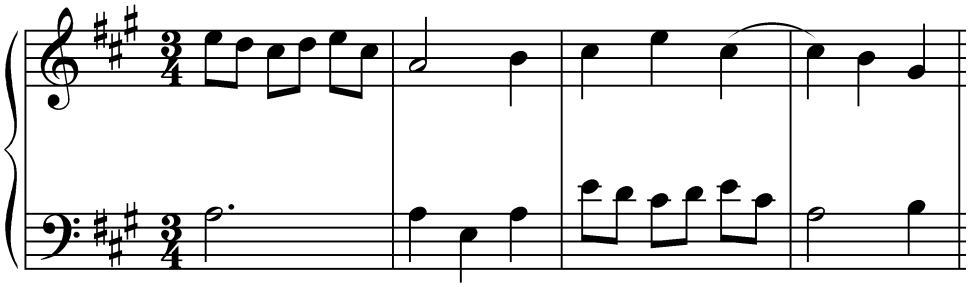

B.

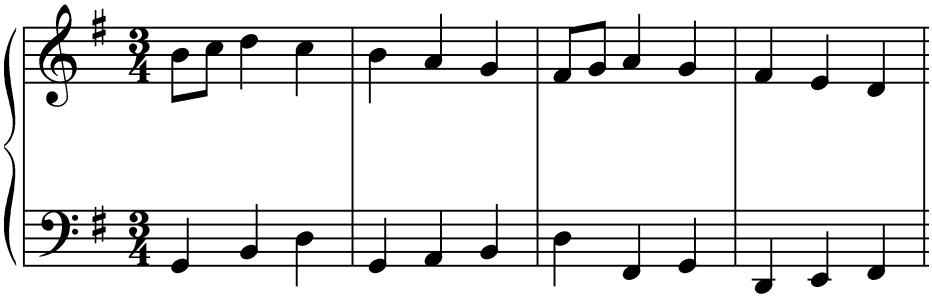

7. What is the value of the following triplets? Choose the answers. (2x4pts=8)

a.

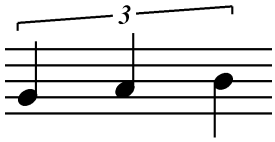

_____

b.

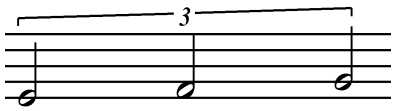

_____

answer choices

A. these three notes equal one half note

B. these three notes equal one whole note

8. Choose the correct description for each type of triad. (4x4pts=16)

_____ major triad(M)

_____ minor triad(m)

_____ diminished triad(°)

_____ augmented triad(+)

A. a minor 3rd and a perfect 5th from the root

B. similar to a major triad, except the 5th note is raised by a half step

C. similar to a minor triad, except the 5th is lowered by a half step

D. a major 3rd and a perfect 5th from the root

Copyright © 2014 by Colorado State Music Teachers Association

T&S PRACTICE #2 (PIANO)

CSMTA Achievement Day Name : _____ Teacher code: _____

Terms&Signs Level 9 Practice 2 Piano   Score : _____ / 100

1. What is this sign? Ped. ✻ (3)

   _____

2. Match the following signs with their names and definitions. (4x3pts=12)

	name	definition
𝄫	_____	_____
𝄪	_____	_____

name choices
a. double sharp
b. double flat

definition choices
c. Lower a note by one whole step
d. Raise a note by one whole step

3.

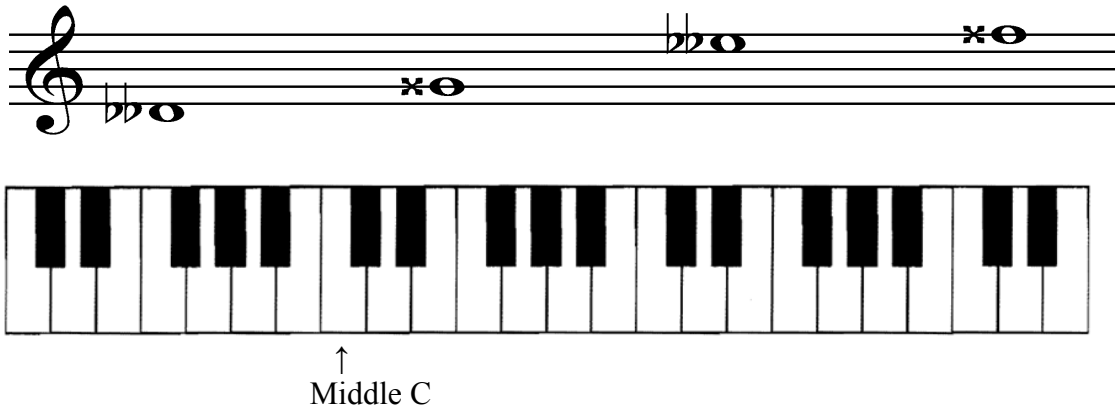

Mark X on the keyboard to show which keys are supposed to be played for the following notes. (4x3pts=12)

4. Define "diatonic scale." (4)

   _____

5. Which scale is a diatonic scale? Circle A or B. (3)

A.

B.

Copyright © 2014 by Colorado State Music Teachers Association

T&S PRACTICE #2 (PIANO)

6. Write three names of meter type in the boxes marked with ◊. (11x3pts=33)
   Write two names of beat type in the boxes marked with ►.
   Choose the words from below.
   And fill in the boxes A~F with the names that describe the combination of beat type and meter type.

   Word choices : simple, triple, compound, quadruple, duple,

Beat	Meter		
	2 beats per measure ◊	3 beats per measure ◊	4 beats per measure ◊
divisible into 2 equal parts ►	A	B	C
divisible into 3 equal parts ►	D	E	F

7.

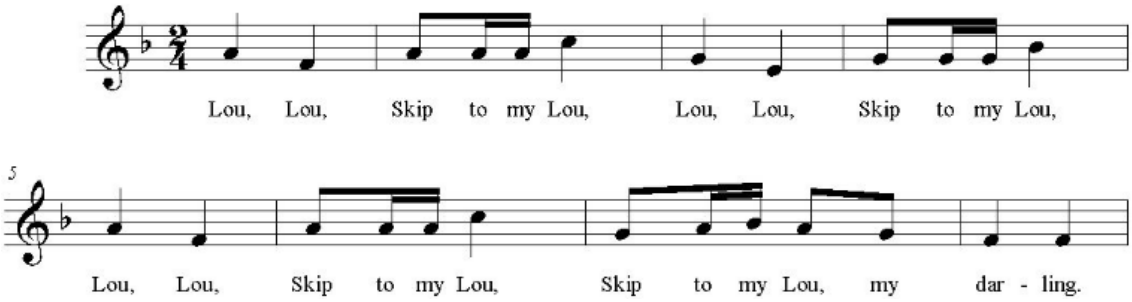

Identify the beat and meter types of the song below. (3)
   Use the letters A~F in the boxes in question 6 above to answer.

Answer : _____

8.

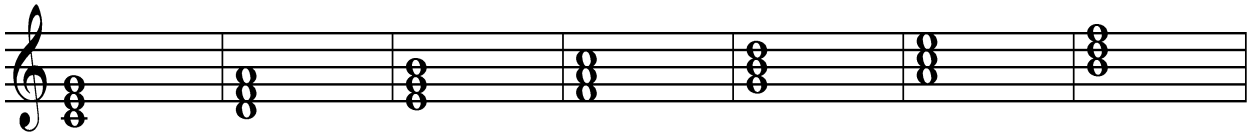

Below is a C major scale with triads in each scale degree. Circle all the primary chords. (3)

Copyright © 2014 by Colorado State Music Teachers Association

T&S PRACTICE #2 (PIANO)

9. Match the meanings of the following Italian words. (9x3pts=27)

_____ morendo	A. but
_____ attacca	B. in an energetic manner, with energy
_____ senza	C. without
_____ energico	D. begin the next section without pause
_____ non troppo	E. "robbed," elasticity of pulse
_____ rubato	F. dying away
_____ legatissimo	G. forcefully, with force
_____ ***fz*** (forzando)	H. not too much
_____ ma	I. very smoothly and evenly

Copyright © 2014 by Colorado State Music Teachers Association

T&S PRACTICE #2 (PIANO)

CSMTA Achievement Day Name : _____ Teacher code: _____

Terms&Signs Level 10 Practice 2 Piano   Score : _____ / 100

1. Define "cadence." (4)

_____

2. Choose the correct answers. (4x4pts=16)

_____ Authentic Cadence
_____ Half cadence
_____ Deceptive cadence
_____ Plagal cadence

A. It sounds like an ending. V→I
B. It sounds unexpected. V→anything except I. vi is most common.
C. It sounds like music is still continuing. I→V
D. It sounds like an ending. IV→I (Amen cadence)

3. Match the meanings of the following Italian words. (10x3pts=30)

_____ risoluto
_____ agitato
_____ volante
_____ L'istesso
_____ ben (or bene)
_____ tranquillo
_____ con fuoco
_____ allargando
_____ giocoso
_____ stringendo

A. playfully, merrily
B. growing slower
C. with fire, passionately
D. agitated, excited
E. the same
F. in a resolute, decided style
G. flying, light, swift
H. tranquilly, calmly, quietly
I. well, good
J. hastening, accelerating rapidly with a crescendo

4. What are the names of three parts or sections of a Sonata-Allegro form? (3x3pts=9)

_____ first section _____ middle section _____ last section

Copyright © 2014 by Colorado State Music Teachers Association

T&S PRACTICE #2 (PIANO)

5.

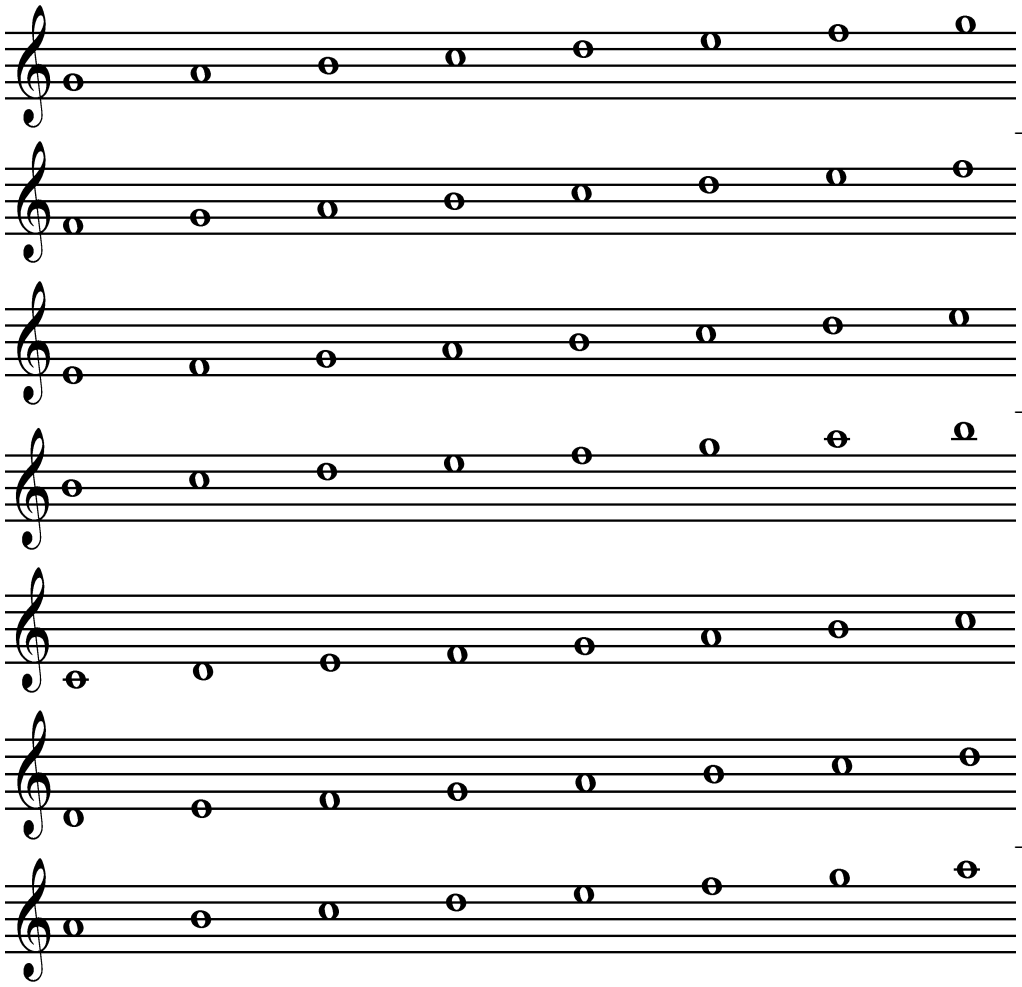

Write the name for each modal scale. (7x3pts=21)

_____

_____

_____

_____

_____

_____

_____

6. Match each type of seventh chord to its definition. (5x4pts=20)

_____ Minor 7th (m7)	A. minor triad + minor 7th
_____ Diminished 7th (°7)	B. diminished triad + diminished 7th
_____ Major 7th (M7)	C. major triad + major 7th
_____ Half-diminished 7th (ø7)	D. major triad + minor 7th
_____ Major-minor 7th (Mm7)	E. diminished triad + minor 7th

Copyright © 2014 by Colorado State Music Teachers Association

T&S PRACTICE #2 (PIANO)

CSMTA Achievement Day Name : _____ Teacher code: _____

Terms&Signs Level 11 Practice 2 Piano   Score : _____ / 100

1. What does "counterpoint" ("contrapuntal") mean? (3)

_____

2. Which music example has more counterpoint? Circle A or B. (3)

A.

Allegro from Sonanta, KV545 by Wolfgang Amadeus Mozart

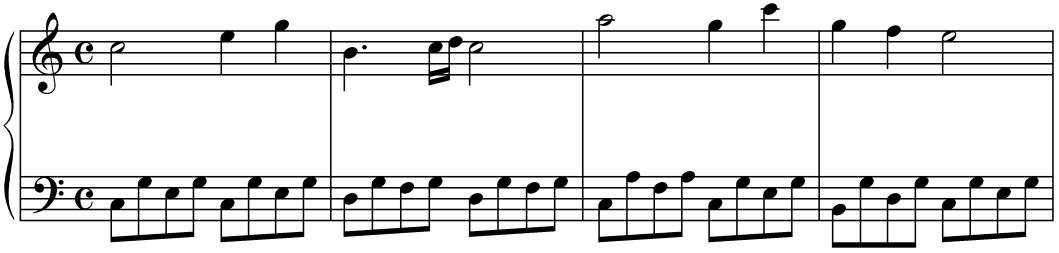

B.

Two Part Invention No.9, BWV780 by Johann Sebastian Bach

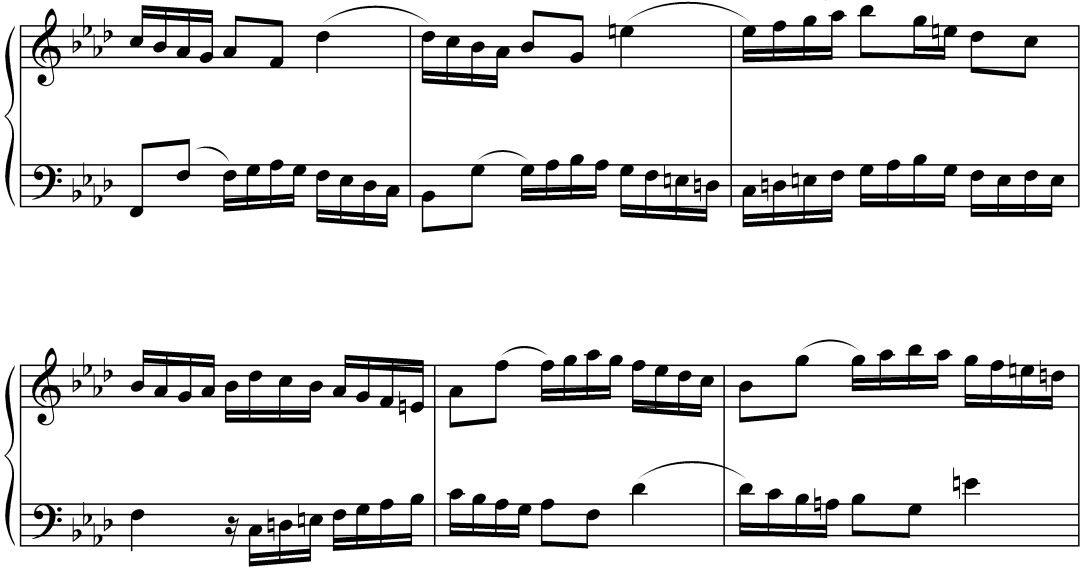

3. Define "modulation." (3)

_____

_____

Copyright © 2014 by Colorado State Music Teachers Association

T&S PRACTICE #2 (PIANO)

4.

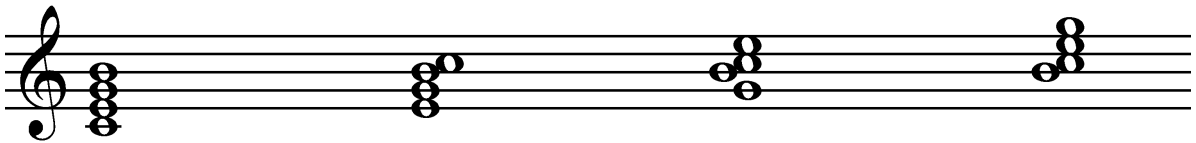

Write the figured bass symbols for the C major 7th chord and its inversions. (4x3pts=12)

root 1st inversion 2nd inversion 3rd inversion

_____ _____ _____ _____

5.

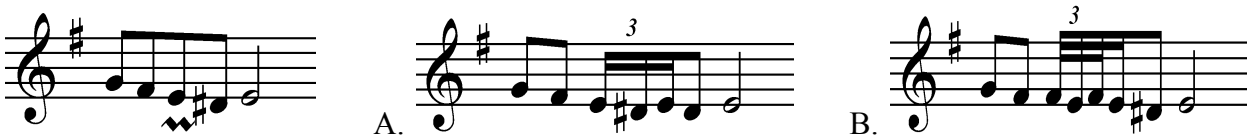

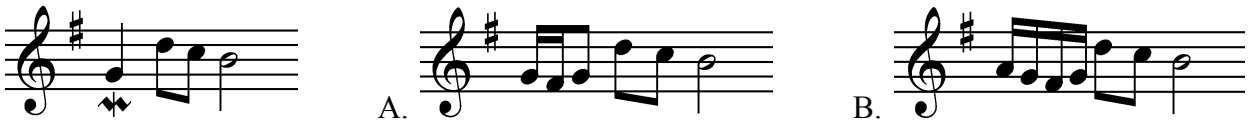

For each symbol, circle the correct way of playing, A or B. (2x3pts=6)

6. Do the following statements describe "modulation" or not? Circle YES or NO. (3x3pts=9)

   a. The first movement of a symphony is in C major. The second movement is in F major.--------- YES NO

   b. The first section of a sonata starts in D major, and ends in A major. --------- YES NO

   c. In the piece in ternary form, A section is in C major, and B section is in c minor. --------- YES NO

7. Explain "monophony" and "polyphony." (3)

_____

_____

_____

Copyright © 2014 by Colorado State Music Teachers Association

T&S PRACTICE #2 (PIANO)

8. Match the meanings of the following words. (9x4pts=36)

_____ tanto	A. very little
_____ marziale	B. as much
_____ il tema	C. exact, correct tempo
_____ perdendosi	D. dying away
_____ comodo	E. march-like
_____ assai	F. the theme
_____ tempo giusto	G. largely, broadly
_____ largamente	H. very
_____ pochissimo	I. comfortable

9. Fill in the blanks. (4x4pts=16)

The major-minor 7th chord is made of a major triad and a _____ 7th.

The cadence with the progression of "I→V" is called a _____ cadence.

"Giocoso" means _____ .

The modal scale played 'F-G-A-B-C-D-E-F' is called _____ .

10. Define "non-chord tone." (3)

_____

11.

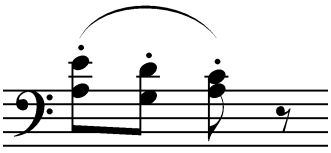

What is the term when notes have a slur AND staccato marks? (2x3pts=6)

_____

How is it played? _____

Copyright © 2014 by Colorado State Music Teachers Association

T&S PRACTICE #2 (PIANO)

CSMTA Achievement Day Name : _____ Teacher code: _____

Terms&Signs Level 12 Practice 2 Piano   Score : _____ / 100

1. For the following French words, select the correct definition and write the letter on the line. (8x3pts=24)

_____ peu a peu	A. and
_____ et	B. very
_____ mouvement (or Au Mouvt)	C. back to the original tempo (a tempo)
_____ m.g. (main gauche)	D. little by little
_____ m.d. (main droite)	E. without
_____ sans	F. left hand
_____ dans	G. right hand
_____ très	H. with

2.

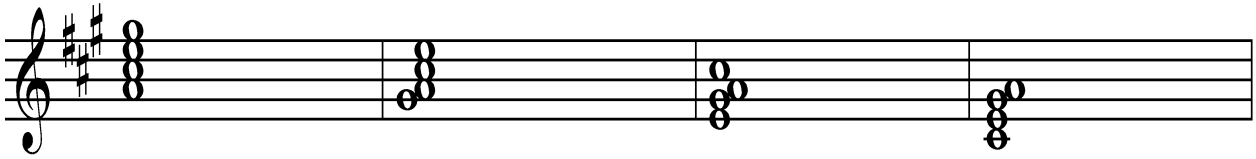

Write the inversion symbols for the 7th chords below. (3x3pts=9)

Ex. 7 _____ _____ _____

3. For the following Italian words, select the correct definition and write the letter on the line. (5x4pts=20)

_____ quasi	A. as if, nearly
_____ con sordina	B. an alternate version
_____ ossia	C. then, thereafter
_____ poi	D. with mute
_____ affettuoso	E. with affection, very expressively

4.

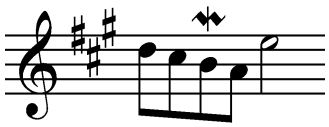

Circle A or B for the correct way of playing the mordent below. (3)

A. 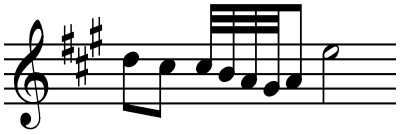

B. 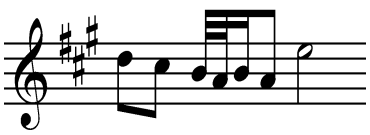

Copyright © 2014 by Colorado State Music Teachers Association

T&S PRACTICE #2 (PIANO)

5. Select the correct definition for each type of modulation and write the letter on the line. (3x4pts=12)

_____ Direct modulation

_____ Monophonic modulation

_____ Common chord modulation

A. A phrase ends in one key, and the next phrase starts in a different key.

B. A chord that is common to both keys is used.

C. A single line is used to connect the end of one key to the beginning of another.

6. What do the following German words mean? (2x4pts=8)

Dur _____ Moll _____

7. For each non-chord tone, select the correct definition and write the letter on the line. (4x3pts=12)

_____ suspension _____ neighboring tone

_____ appoggiatura _____ passing tone

A. A tone that is approached by step and left by a step in opposite direction.

B. A chord tone that is suspended to the next chord, then goes down by a step.

C. A tone that is approached by step and left by a step in the same direction.

D. A tone that is approached by a leap and left by a step.

8. Are the following sentences true or false? Circle one. (3x4pts=12)

a. If the piece starts in G major and ends in e minor, a modulation has occurred. True False

b. "Largamente" means "growing slower." True False

c. Polyphony means single line without accompaniment. True False

Copyright © 2014 by Colorado State Music Teachers Association