T&S PRACTICE #1 (BASS CLEF)

CSMTA Achievement Day Name : _____ Teacher code: _____

Terms&Signs Prep Practice 1 Bass Clef   Score : _____ / 100

1. Circle the correct names. (7x4pts=28)

a.	𝅝	whole note	half note
b.	𝄽	quarter rest	quarter note
c.	*p*	forte	piano
d.	𝅘𝅥	quarter note	half note
e.	*f*	forte	piano
f.	𝅗𝅥	quarter note	half note
g.	𝅗𝅥.	dotted quarter note	dotted half note

2. What does *f* mean? Circle the correct answer. Loud Soft (4)

3.

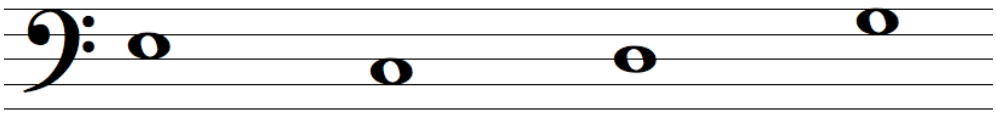

Name these notes. (4x5pts=20)

_____ _____ _____ _____

Copyright © 2014 by Colorado State Music Teachers Association

T&S PRACTICE #1 (BASS CLEF)

4. Fill in the blank. (2x4pts=8)

The staff has _____ lines and _____ spaces.

5. Circle the correct answer. (8x5pts=40)

a. 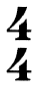 speed signature time signature

b. 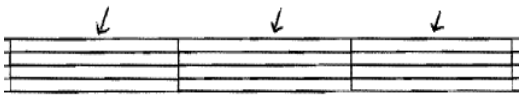 box measure

c. 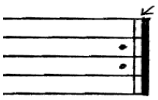 double bar line repeat sign

d. 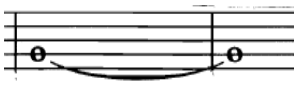 slur tie

e. 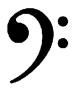 treble clef bass clef

f. 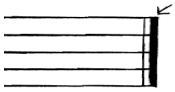 repeat sign double bar line

g. 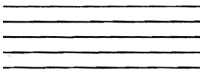 staff double bar

h. 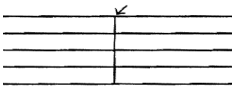 bar line double bar line

Copyright © 2014 by Colorado State Music Teachers Association

T&S PRACTICE #1 (BASS CLEF)

CSMTA Achievement Day Name : _____ Teacher code: _____

Terms&Signs Level 1 Practice 1 Bass Clef Page 1 of 2 Score : _____ / 100

1.

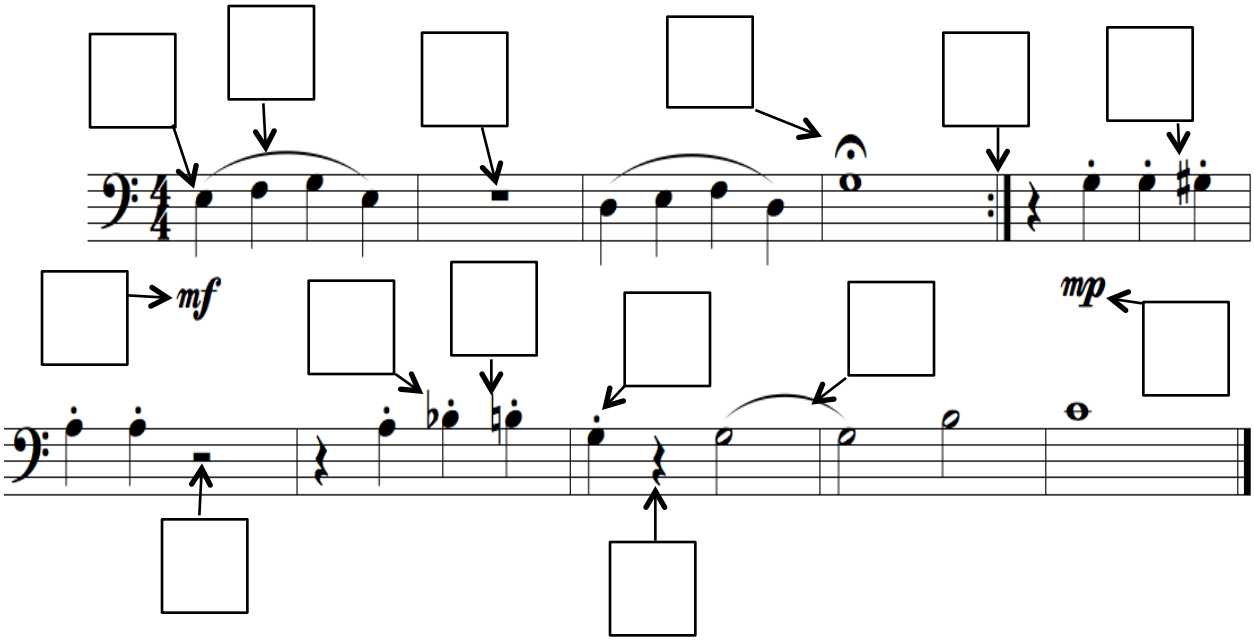

Write the correct letter to match the correct name to the symbol. (14x4pts=56)

_____

A. Slur	F. Natural	K. Staccato
B. Whole rest	G. Quarter rest	L. Fermata
C. Tie	H. Mezzo forte	M. Flat
D. Repeat sign	I. Sharp	N. Mezzo piano
E. Quarter note	J. Half rest	

2. Match the meanings to the symbols. (6x4pts=24)

_____ play detached A. 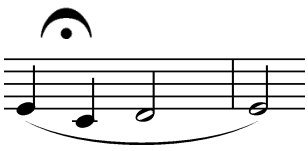

_____ lower a half step B. 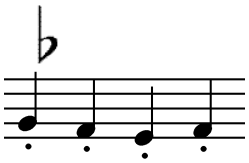

_____ moderately loud C.

_____ raise a half step D.

_____ play smoothly connected E. 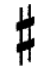

_____ a pause, or hold F. *mf*

Copyright © 2014 by Colorado State Music Teachers Association

T&S PRACTICE #1 (BASS CLEF)

3. Circle one answer in each parenthesis. (2x4pts=8)

A half step is a distance from one key to the (nearest farthest) key on the keyboard.

A whole step is (two three) half steps.

4. Write ***f*** ***mp*** ***p*** ***mf*** in the order of softest to loudest. (4x3pts=12)

_____ _____ _____ _____

softest ←----------→loudest

Copyright © 2014 by Colorado State Music Teachers Association

T&S PRACTICE #1 (BASS CLEF)

CSMTA Achievement Day Name : _____ Teacher code: _____

Terms&Signs Level 2 Practice 1 Bass Clef Score : _____ / 100

1. Which of the two tempo markings below is faster? Circle one. (2)

Andante ***Allegro***

2. Match the terms with the definitions or symbols. (10x4pts=40)

_____ phrase	A. a walking speed
_____ Allegro	B. a musical sentence
_____ Andante	C. distance between two notes
_____ accidentals	D. 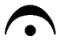
_____ staccato	E. speed of music
_____ dynamic signs	F. lively and quickly
_____ tempo	G. 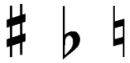
_____ interval	H. they indicate the volume of music
_____ legato	I. 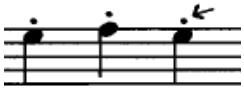
_____ fermata	J. play smoothly connected

3.

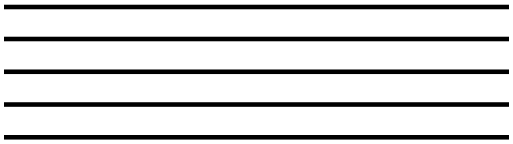

Draw a bass clef. (2)

Copyright © 2014 by Colorado State Music Teachers Association

T&S PRACTICE #1 (BASS CLEF)

4. For each sign and symbol, choose the correct name from below. (8x4pts=32)

a. 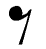 _____

b. *pp* _____

c. *ff* _____

d. *rit.* _____

e. > or ^ _____

f. 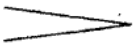 _____

g. 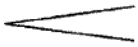 _____

h. _____

_____

A. eighth rest
B. crescendo
C. accent
D. pianissimo
E. fortissimo
F. diminuendo
G. tenuto
H. ritardando

5. For each sign and symbol, choose the correct meaning from below. (8x3pts=24)

a. 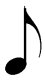 _____

b. 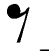 _____

c. *ff* _____

d. *rit.* _____

e. > or ^ _____

f. 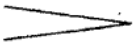 _____

g. 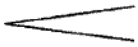 _____

h. _____

_____

A. half of a quarter note
B. stress, or play louder
C. gradually slow down
D. gradually softer
E. half of a quarter rest
F. very loud
G. gradually louder
H. hold for full value

Copyright © 2014 by Colorado State Music Teachers Association

T&S PRACTICE #1 (BASS CLEF)

CSMTA Achievement Day Name : _____ Teacher code: _____

Terms&Signs Level 3 Practice 1 Bass Clef   Score : _____ / 100

1. Circle the correct answer. (4x4pts=16)

   a. 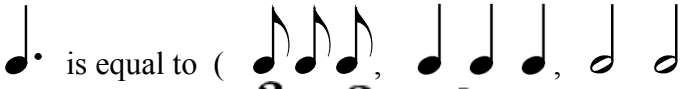 is equal to (, ,).

   b. 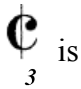 is same as (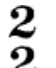 , 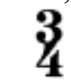 , 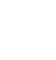).

   c. 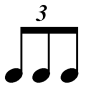 is equal to (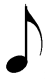 , 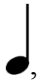 , 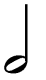).

   d. 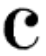 is same as (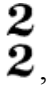 , 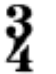 , 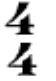).

2. Match the terms with their definitions. (8x4pts=32)

   A. A group of accidentals at the beginning of each system
   B. A scale with a pattern of 'whole-half-whole-whole-half-whole-whole'
   C. A scale with 5 notes
   D. Return to the beginning, and end at *Fine*
   E. Gradually softer
   F. Musical sentence
   G. Play one octave higher or lower than written
   H. A scale with a pattern of 'whole-whole-half-whole-whole-whole-half'

   _____ phrase
   _____ pentascale
   _____ *D.C. al Fine*
   _____ natural minor scale
   _____ key signature
   _____ decrescendo
   _____ major scale
   _____ *8 va*

3. Circle one correct answer in each parenthesis. (2x3pts=6)

   Each major key and its relative minor key share the same (time key) signature. The first note of the minor key is the (5th 6th) note of the major key.

Copyright © 2014 by Colorado State Music Teachers Association

T&S PRACTICE #1 (BASS CLEF)

4. Match the signs with their names. (6x4pts=24)

_____ 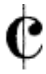

_____ 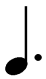

_____ 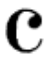

_____ 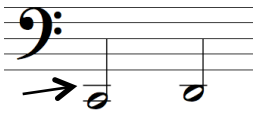

_____ 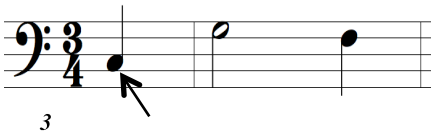

_____ 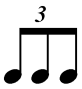

A. ledger line
B. upbeat
C. common time
D. cut time (Alla breve)
E. triplet
F. dotted quarter note

5. Match each tempo marking with its description. (A~D 4x4pts=16, order 3 no partial points, total 19)
Then write the tempo markings from slowest to fastest on the lines given.

_____ Moderato
_____ Allegretto
_____ Andante
_____ Adagio

A. more lively than Moderato
B. walking speed
C. at ease, slowly
D. medium tempo

_____ _____ _____ _____

slowest ←----------→ fastest

6. Which chord is the **major** chord? Circle A or B. (3)

A 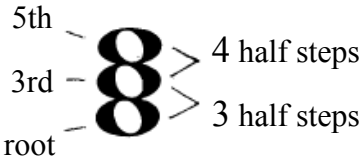

B 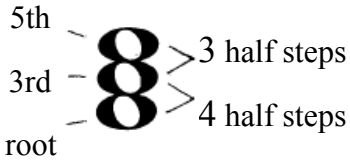

Copyright © 2014 by Colorado State Music Teachers Association

T&S PRACTICE #1 (BASS CLEF)

CSMTA Achievement Day Name : _____ Teacher code: _____

Terms&Signs Level 4 Practice 1 Bass Clef Page 1 of 2 Score : _____ / 100

1.

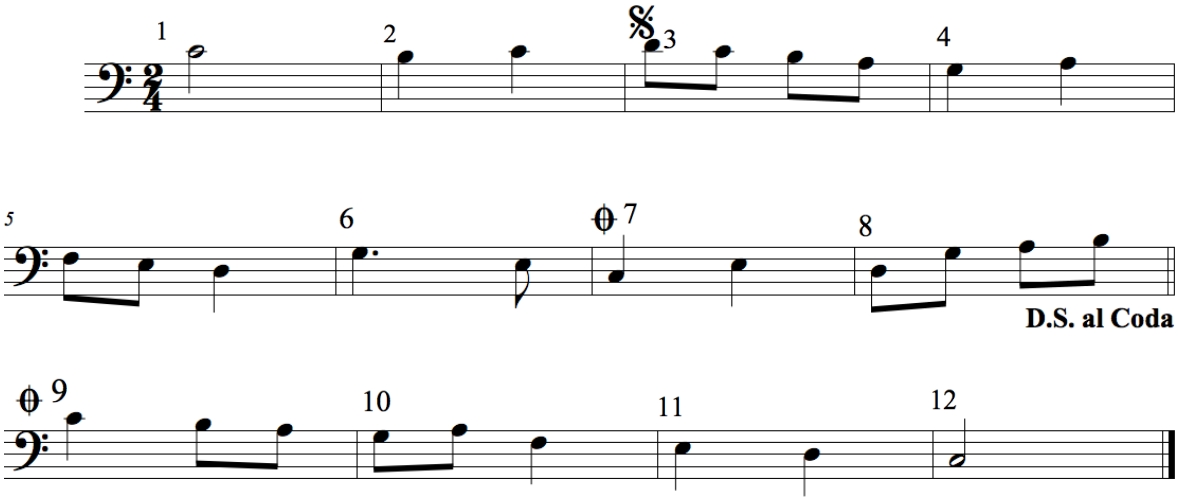

Write the measure numbers in the order in which they would be played in this piece. (4)

___ ___ ___ ___ ___ ___ ___ ___ ___ ___ ___

___ ___ ___ ___ ___

2. Match each term with its correct meaning, by writing the correct letter next to the term.(5x4pts=20)

A. A group of accidentals at the beginning of each system _____ transpose

B. To write a new piece _____ imitation

C. Restatement of a melody in different voices _____ compose

D. To play a composition in a different key _____ binary

E. Two part form (A-B) _____ key signature

3. Match each tempo marking with its description. (2x4pts=8)

_____ Andantino A. quick, very lively

_____ Vivace B. a modification of "Andante"

Copyright © 2014 by Colorado State Music Teachers Association

T&S PRACTICE #1 (BASS CLEF)

4. Draw the symbol and choose the meaning. (6x4pts=24)

	symbol	meaning
a. Sixteenth note	_____	_____
b. Sixteenth rest	_____	_____
c. Grace note	_____	_____

Symbol choices

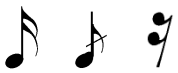

Meaning choices

A. four of these equal one quarter note

B. an ornament note that has little time value

C. four of these equal one quarter rest

5. Match each Italian word with its correct meaning. (7x4pts=28)

_____ a tempo	A. return to the original tempo
_____ dolce	B. little
_____ simile	C. less motion
_____ ottava (8va)	D. sweetly
_____ meno mosso	E. continue in a same manner
_____ coda	F. play one octave higher or lower than written
_____ poco	G. ending

6. Write the following tempo markings in the order of slowest to fastest. (4x4pts=16)

Vivace ***Allegro*** ***Moderato*** ***Adagio***

_____ _____ _____ _____

slowest ←----------→ fastest

Copyright © 2014 by Colorado State Music Teachers Association

T&S PRACTICE #1 (BASS CLEF)

CSMTA Achievement Day Name : _____ Teacher code: _____

Terms&Signs Level 5 Practice 1 Bass Clef Page 1 of 2 Score : _____ / 100

1. Write the following tempo markings in the order of slowest to fastest. (5x4pts=20)

Allegro ***Presto*** ***Andante*** ***Vivace*** ***Largo***

_____ _____ _____ _____ _____

slowest ←----------→fastest

2. Match the following terms with definitions. (3x5pts=15)

_____ ternary A. A-B-A form (three part form)

_____ improvise B. making up pieces as you play

_____ canon C. each voice imitates the first voice

3.

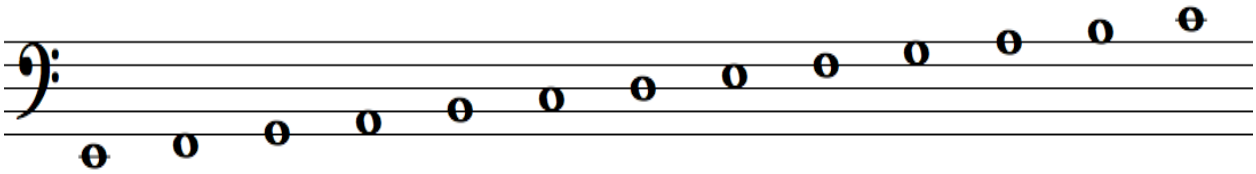

Draw a stem on every note. (4)

4. Choose the definition for each tempo marking. (3x4pts=12)

A. very fast, rapid _____ Vivace

B. quick, very lively _____ Presto

C. very broad and slow _____ Largo

5. What is the name of a form in two parts (A-B)? _____ (5)

Copyright © 2014 by Colorado State Music Teachers Association

T&S PRACTICE #1 (BASS CLEF)

6. Match the meanings of the following Italian words. (11x4pts=44)

_____ e	A. a
_____ con	B. marked, stressed
_____ poco a poco	C. and
_____ ***fp*** (forte piano)	D. lively
_____ marcato	E. loud followed by soft
_____ accelerando	F. majestic, stately
_____ un	G. little by little
_____ cantabile	H. with
_____ vivo	I. more
_____ maestoso	J. gradually faster
_____ più	K. in a singing manner

Copyright © 2014 by Colorado State Music Teachers Association

T&S PRACTICE #1 (BASS CLEF)

CSMTA Achievement Day Name : _____ Teacher code: _____

Terms&Signs Level 6 Practice 1 Bass Clef Page 1 of 2 Score : _____ / 100

1.

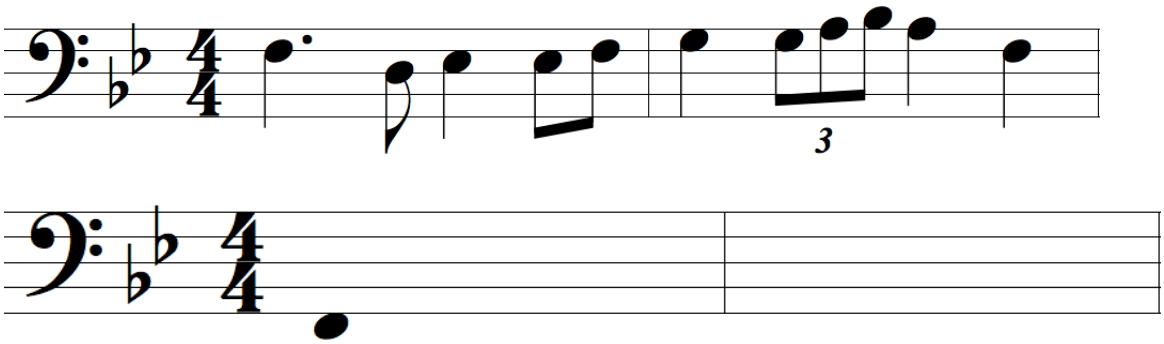

Write this melody one octave lower. The first note is given. (2x3pts each m.=6)

2. Match the meanings of the following words. (8x4pts=32)

_____ con brio	A. always
_____ subito	B. suddenly
_____ sempre	C. with vivacity
_____ segue	D. sudden emphasis, special stress
_____ con moto	E. with motion
_____ ***sfz*** (sforzando)	F. follows, continue immediately
_____ con spirito	G. played in a secretive, mysterious way
_____ misterioso	H. with spirit, spiritedly

3.

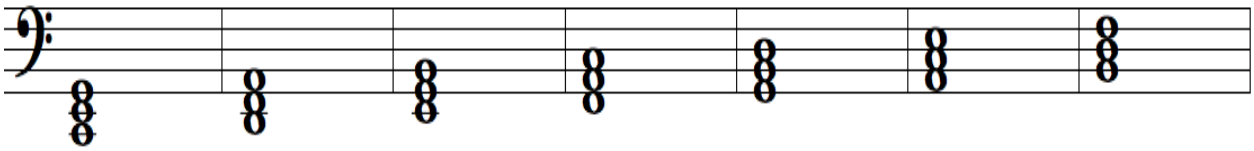

Write the missing names and Roman numerals. (7x3pts=21)

tonic	_____	mediant	sub dominant	_____	sub mediant	_____
I	_____	_____	_____	_____	vi	vii°

Copyright © 2014 by Colorado State Music Teachers Association

T&S PRACTICE #1 (BASS CLEF)

4. What is the structure of a rondo form? Choose one answer. _____ (4)

   a. A-B-A b. A-A-B-B c. A-B-A-C-A-B-A d. A-B-C-A-B-C

5. Choose the correct description for each tempo marking. (4x4pts=16)

a. Presto _____	A. a very slow tempo
b. Grave _____	B. very fast, rapid
c. Lento _____	C. slow, serious, solemn
d. Larghetto _____	D. slightly faster than largo

6. Choose the names for each symbol. (3x3pts=9)

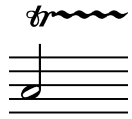

_____

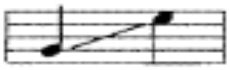

_____

Choices: A. glissando
B. trill

7. Which musical example has the syncopation? Circle A or B. (4)

A. No.19 from *First Term At The Piano* by Béla Bartók

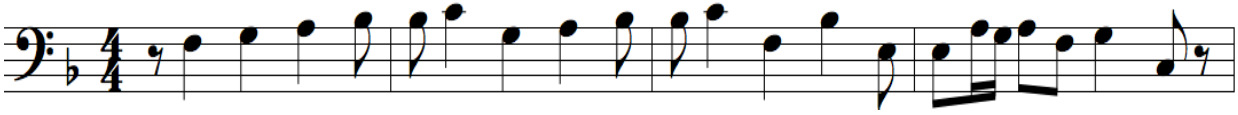

B. Eine Kleine Nachtmusik, K525 by Wolfgang Amadeus Mozart

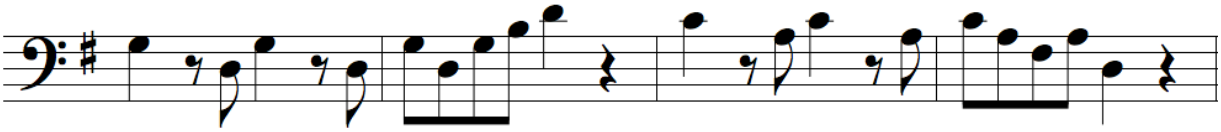

8. Circle one correct answer in each parenthesis. (2x4pts=8)

   Each major key and its parallel minor key share the same

   (tonic key signature). They have the (same different) key signature.

Copyright © 2014 by Colorado State Music Teachers Association

T&S PRACTICE #1 (BASS CLEF)

CSMTA Achievement Day Name : _____ Teacher code: _____

Terms&Signs Level 7 Practice 1 Bass Clef Page 1 of 2 Score : _____ / 100

1.

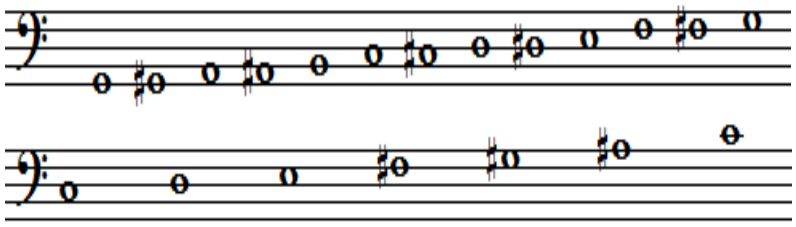

Identify the following scales. (2x3pts=6)
   Choose from: major scale, minor scale, whole tone scale, chromatic scale.
   Write the name on the blank.

_____

_____

2.

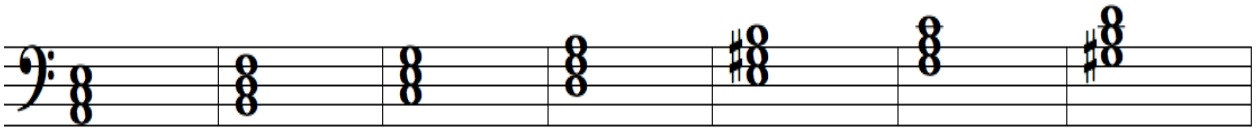

Write the name for the chord built on each scale degree (tonic, dominant, etc.). (12x3pts=36)
   Write the Roman numerals underneath.

_____ _____ _____ _____ _____ _____ _____

_____ ii° _____ _____ _____ _____ vii°

3. Match the meanings of the following Italian words. (7x3pts=21)

_____ rallentando	A. in the style of a march
_____ alla marcia	B. playfully, in a joking manner
_____ animato	C. return to the beginning tempo
_____ cantando	D. heavy, ponderous
_____ scherzando	E. singing, smooth and flowing
_____ tempo primo	F. animated, with spirit
_____ pesante	G. growing slower and slower

Copyright © 2014 by Colorado State Music Teachers Association

T&S PRACTICE #1 (BASS CLEF)

4.

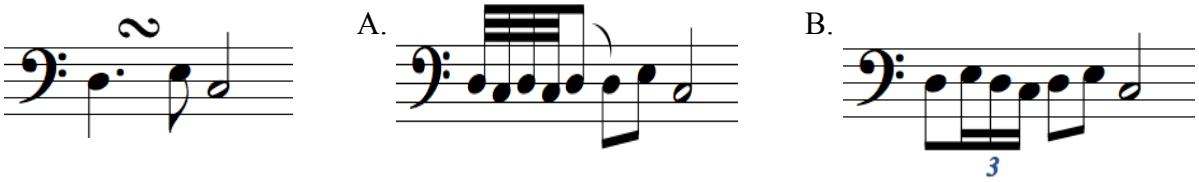

For the symbol below, circle the correct way of playing, A or B. (4)

5. Are these sets of notes enharmonically the same or not? (3x4pts=12)
Circle YES or NO for each set.

C sharp / C flat	A sharp / A flat	E flat / D sharp
YES NO	YES NO	YES NO

6. Choose the correct symbols for each term. (3x3pts=9)

Appoggiatura _____ Turn _____ 32nd note _____

a. 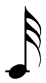 b. 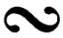 c. 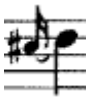

7.

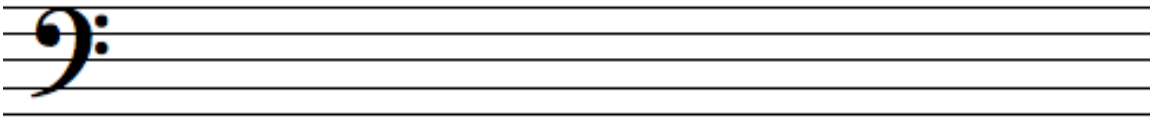

Write a "e natural minor scale," ascending only. (scale 3, pattern 3, total 6)
Write the whole and half step pattern of the natural minor scale.

Pattern _____ _____ _____ _____ _____ _____ _____

8. How do you change a "natural minor scale" to a "harmonic minor scale"? (3)

_____

9.

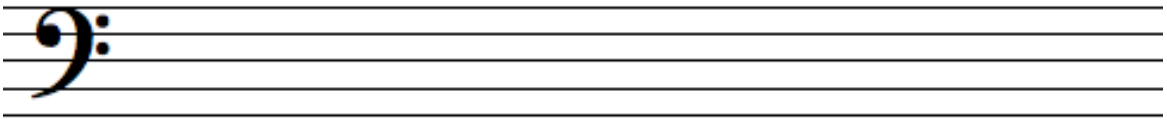

Change the "e natural minor scale" you drew in question 7 above to a "e harmonic minor scale." Use whole notes. (3)

Copyright © 2014 by Colorado State Music Teachers Association

T&S PRACTICE #1 (BASS CLEF)

CSMTA Achievement Day Name : _____ Teacher code: _____

Terms&Signs Level 8 Practice 1 Bass Clef   Score : _____ / 100

1. What are the three types of minor scales? (3x3pts=9)

_____ _____ _____

2.

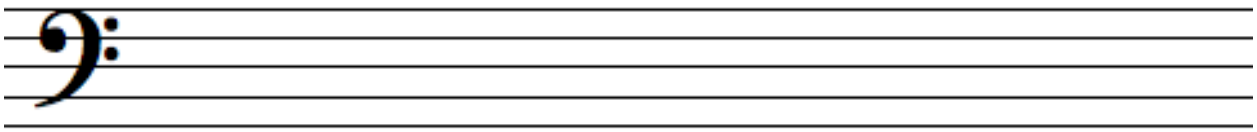

Write a "g melodic minor scale," ascending and descending. Use whole notes. (4)

3. Which of these two musical examples contains a "sequence"? Circle A or B. (3)

A. Andante from Sonata, Hob XVI:19 by Joseph Haydn

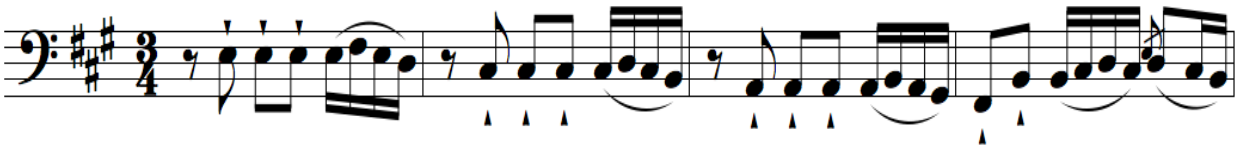

B. Contredanse, K.15e by Wolfgang Amadeus Mozart

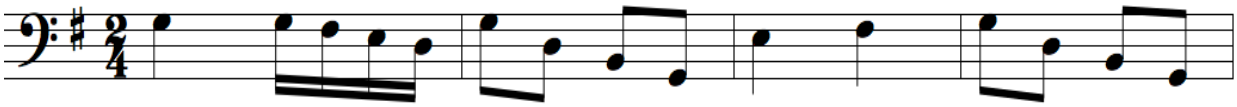

4. Write the missing Roman numerals. (8x3pts=24)

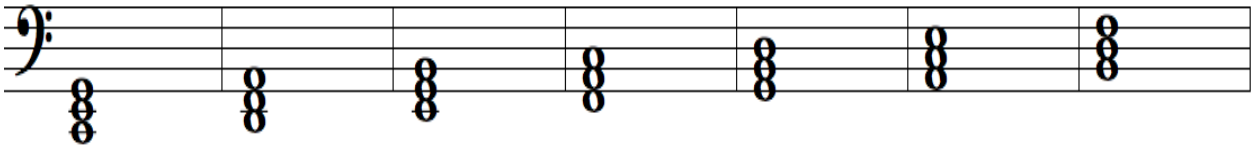

I _____ iii _____ V vi _____

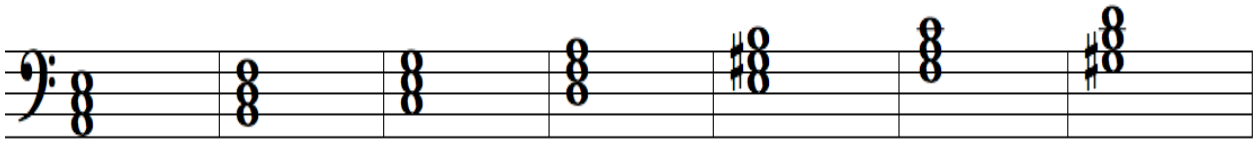

i _____ _____ iv _____ _____ _____

Copyright © 2014 by Colorado State Music Teachers Association

T&S PRACTICE #1 (BASS CLEF)

5. Circle the correct answers within the parenthesis to complete the sentences. (4)

A melodic minor scale has an ascending and a descending portion. To make a natural minor scale into a melodic minor, raise the ([3rd and 4th], [6th and 7th]) notes by one half step when ascending, and lower those notes by one half step when descending.

6. Match the meanings of the following Italian words. (8x4pts=32)

_____ espressivo	A. sustained, prolonged
_____ leggiero	B. with special emphasis
_____ semplice	C. simply
_____ rinforzando	D. dying away
_____ grazioso	E. brilliant, showy
_____ brilliante	F. with expression, expressively
_____ sostenuto	G. light, airy
_____ smorzando	H. gracefully, elegantly

7. What is the value of the following triplets? Choose the answers. (2x4pts=8)

a. 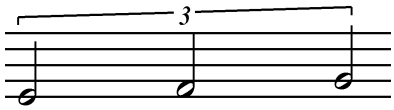

_____

b. 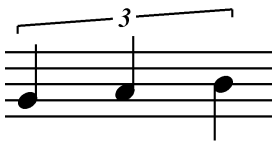

_____

answer choices

A. these three notes equal one whole note

B. these three notes equal one half note

8. Choose the correct description for each type of triad. (4x4pts=16)

_____ diminished triad(°)	A. a major 3rd and a perfect 5th from the root
_____ minor triad(m)	B. a minor 3rd and a perfect 5th from the root
_____ major triad(M)	C. similar to a minor triad, except the 5th is lowered by a half step
_____ augmented triad(+)	D. similar to a major triad, except the 5th note is raised by a half step

Copyright © 2014 by Colorado State Music Teachers Association

T&S PRACTICE #1 (BASS CLEF)

CSMTA Achievement Day Name : _____ Teacher code: _____

Terms&Signs Level 9 Practice 1 Bass Clef   Score : _____ / 100

1. Write three names of meter type in the boxes marked with ◊. (11x3pts=33)
   Write two names of beat type in the boxes marked with ►.
   Choose the words from below.
   And fill in the boxes A~F with the names that describe the combination of beat type and meter type.

   Word choices : triple, simple, compound, duple, quadruple

Beat	Meter		
	2 beats per measure ◊	3 beats per measure ◊	4 beats per measure ◊
divisible into 2 equal parts ►	A	B	C
divisible into 3 equal parts ►	D	E	F

2.

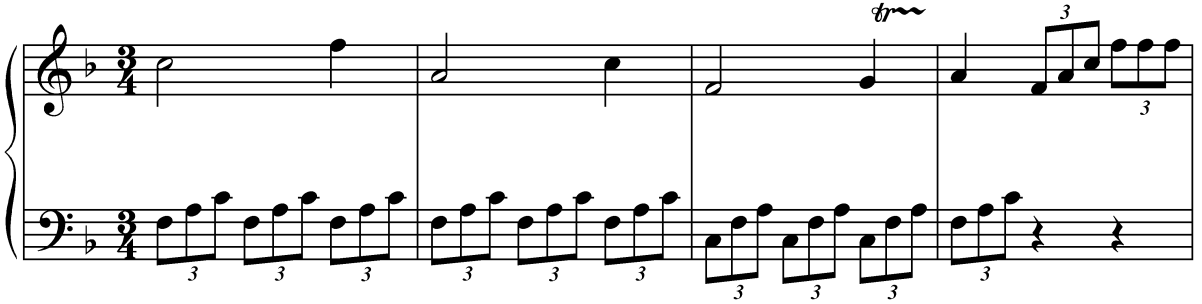

Identify the beat and meter types of the song below. (4)
   Use the letters A~F in the boxes in question 1 above to answer.

Andante from Sonatina, Op.36, No.1 by Muzio Clementi

Answer : _____

Copyright © 2014 by Colorado State Music Teachers Association

T&S PRACTICE #1 (BASS CLEF)

3. Define "diatonic scale." (4)

_____

4. Which scale is a diatonic scale? Circle A or B. (4)

A.

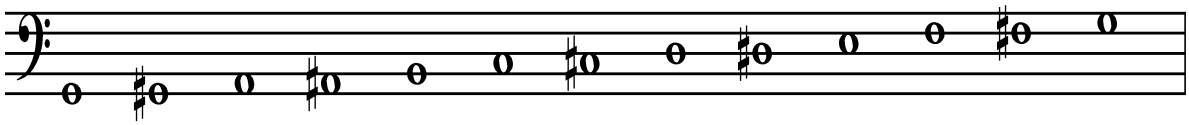

B.

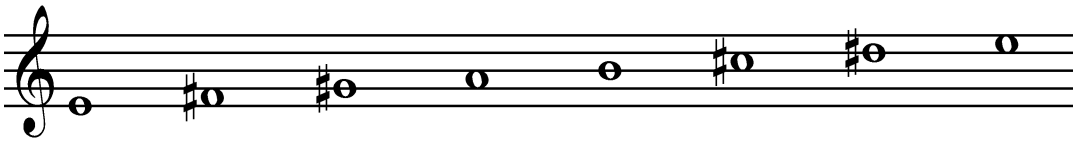

5. Match the following signs with their names and definitions. (4x3pts=12)

	name	definition
♭♭	_____	_____
𝄪	_____	_____

name choices

a. double sharp

b. double flat

definition choices

c. Lower a note by one whole step

d. Raise a note by one whole step

6.

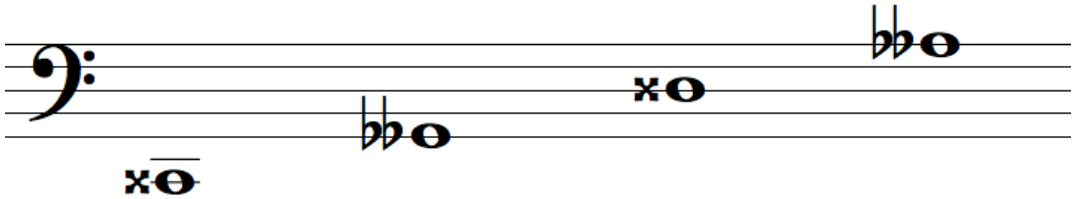

Give an enharmonic spelling for the following notes. (3x4pts=12)

Ex. D _____ _____ _____

7.

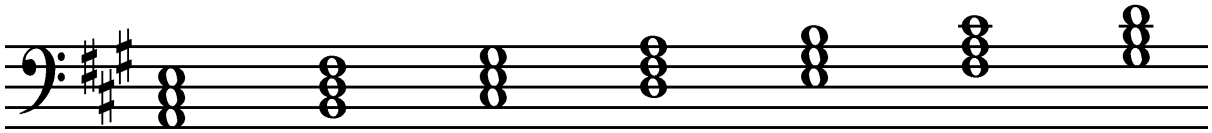

Below is a A major scale with triads in each scale degree. Circle all the primary chords. (4)

Copyright © 2014 by Colorado State Music Teachers Association

T&S PRACTICE #1 (BASS CLEF)

8. Match the meanings of the following Italian words. (9x3pts=27)

_____ non troppo	A. growing softer and slower, decreasing
_____ attacca	B. in an energetic manner, with energy
_____ rubato	C. without
_____ energico	D. begin the next section without pause
_____ ***fz*** (forzando)	E. "robbed," elasticity of pulse
_____ senza	F. but
_____ legatissimo	G. forcefully, with force
_____ calando	H. not too much
_____ ma	I. very smoothly and evenly

Copyright © 2014 by Colorado State Music Teachers Association

T&S PRACTICE #1 (BASS CLEF)

CSMTA Achievement Day Name : _____ Teacher code: _____

Terms&Signs Level 10 Practice 1 Bass Clef   Score : _____ / 100

1. Choose the correct answers. (4x4pts=16)

_____ Plagal cadence

_____ Authentic Cadence

_____ Deceptive cadence

_____ Half cadence

A. It sounds like an ending. IV→I (Amen cadence)

B. It sounds unexpected. V→anything except I.
vi is most common.

C. It sounds like music is still continuing. I→V

D. It sounds like an ending. V→I

2.

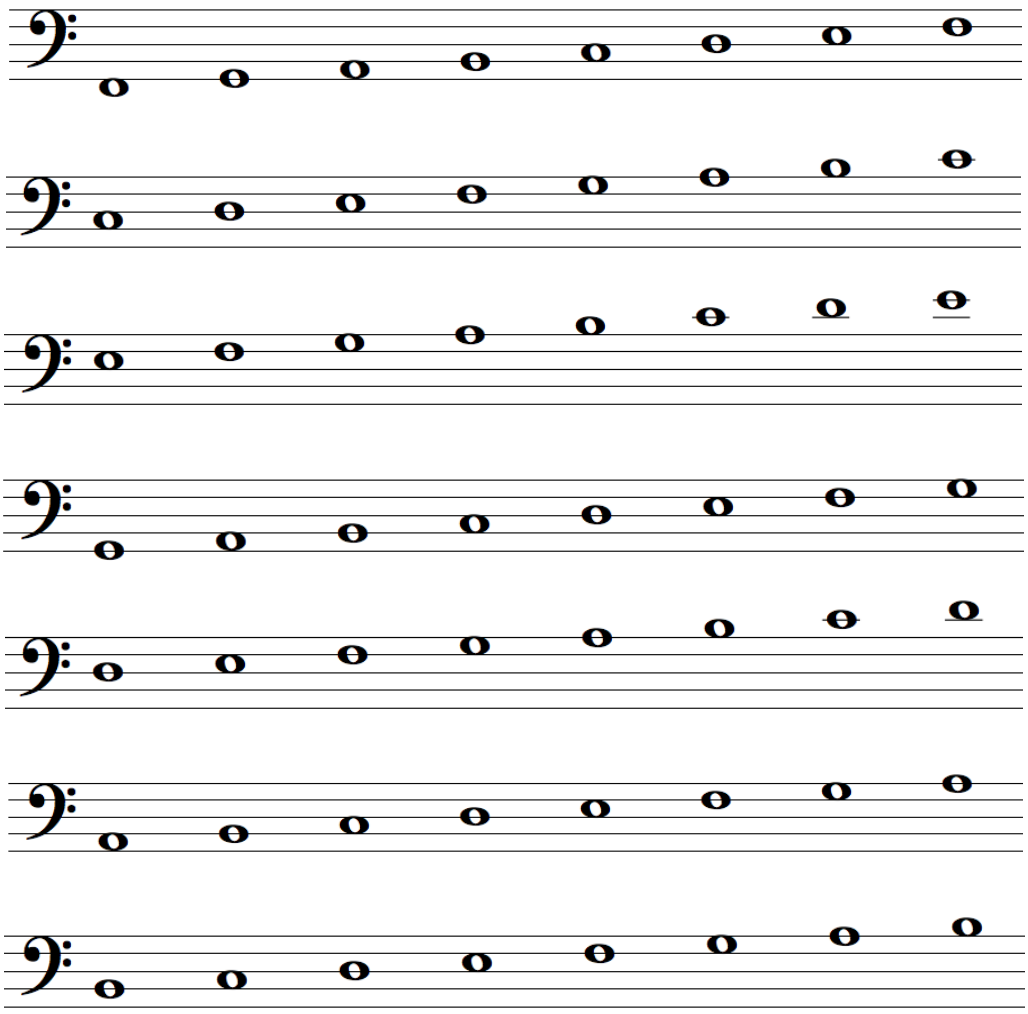

Write the name for each modal scale. (7x3pts=21)

_____

_____

_____

_____

_____

_____

_____

Copyright © 2014 by Colorado State Music Teachers Association

T&S PRACTICE #1 (BASS CLEF)

3. What are the names of three parts or sections of a Sonata-Allegro form? (3x3pts=9)

_____ _____ _____
first section middle section last section

4. Define "cadence." (4)

_____

5. Match the meanings of the following Italian words. (10x3pts=30)

_____ ben (or bene)	A. agitated, excited
_____ agitato	B. growing slower
_____ allargando	C. with fire, passionately
_____ risoluto	D. playfully, merrily
_____ tranquillo	E. well, good
_____ L'istesso	F. in a resolute, decided style
_____ stringendo	G. flying, light, swift
_____ volante	H. tranquilly, calmly, quietly
_____ giocoso	I. the same
_____ con fuoco	J. hastening, accelerating rapidly with a crescendo

6. Match each type of seventh chord to its definition. (5x4pts=20)

_____ Half-diminished 7th (ø7)	A. minor triad + minor 7th
_____ Major-minor 7th (Mm7)	B. diminished triad + minor 7th
_____ Minor 7th (m7)	C. major triad + major 7th
_____ Major 7th (M7)	D. diminished triad + diminished 7th
_____ Diminished 7th (°7)	E. major triad + minor 7th

Copyright © 2014 by Colorado State Music Teachers Association

T&S PRACTICE #1 (BASS CLEF)

CSMTA Achievement Day Name : _____ Teacher code: _____

Terms&Signs Level 11 Practice 1 Bass Clef   Score : _____ / 100

1. Explain "monophony" and "polyphony." (3)

_____

_____

_____

2.

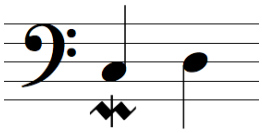

For each symbol, circle the correct way of playing, A or B. (2x3pts=6)

A. 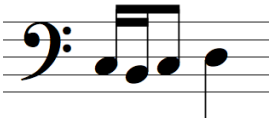

B. 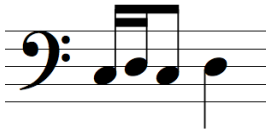

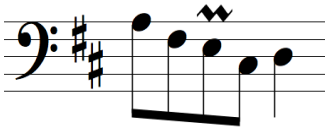

A. 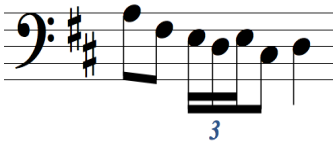

B. 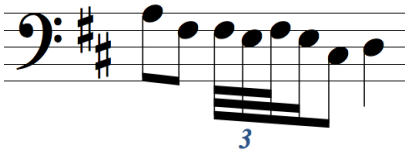

3. Define "modulation." (3)

_____

_____

4. Do the following statements describe "modulation" or not? Circle YES or NO. (3x3pts=9)

   a. A piece starts in G major and ends in e minor. --------- YES NO

   b. The first section of a sonata starts in A major, and ends in E major. --------- YES NO

   c. The first movement of a symphony is in F major. The second movement is in B flat major.----- YES NO

5. Define "non-chord tone." (3)

_____

Copyright © 2014 by Colorado State Music Teachers Association

T&S PRACTICE #1 (BASS CLEF)

6.

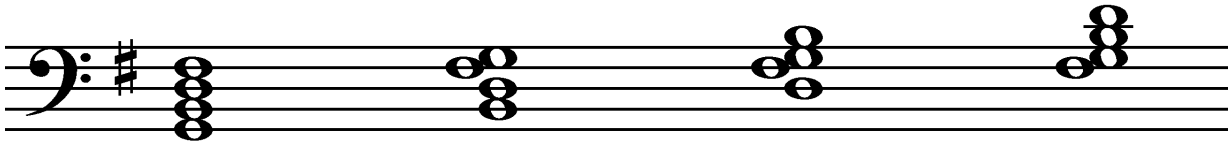

Write the figured bass symbols for the G major 7th chords and its inversions. (4x3pts=12)

root 1st inversion 2nd inversion 3rd inversion

_____ _____ _____ _____

7. Fill in the blanks. (4x4pts=16)

The middle section of a Sonata-Allegro form is called _____.

The cadence with the progression of "V→I" is called a _____ cadence.

The major 7th chord is made of a major triad and a _____ 7th.

The modal scale played 'E-F-G-A-B-C-D-E' is called _____ .

8. Match the meanings of the following words. (9x4pts=36)

_____ largamente	A. very
_____ ritmico, ritmo	B. as much
_____ il tema	C. exact, correct tempo
_____ sotto voce	D. in an undertone, with a subdued sound, "half voice"
_____ marziale	E. march-like
_____ assai	F. the theme
_____ tempo giusto	G. largely, broadly
_____ tanto	H. dying away
_____ perdendosi	I. rhythmically

9.

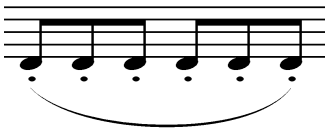

What is the term when notes have a slur AND staccato marks? (2x3pts=6)

_____

How is it played? _____

Copyright © 2014 by Colorado State Music Teachers Association

T&S PRACTICE #1 (BASS CLEF)

10. What does "counterpoint" ("contrapuntal") mean? (3)

_____

11. Which music example has more counterpoint? Circle A or B. (3)

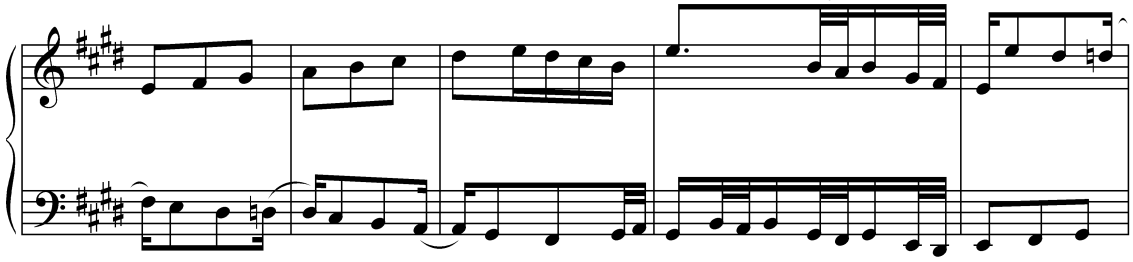

A.

Two Part Invention No.6, BWV777 by Johann Sebastian Bach

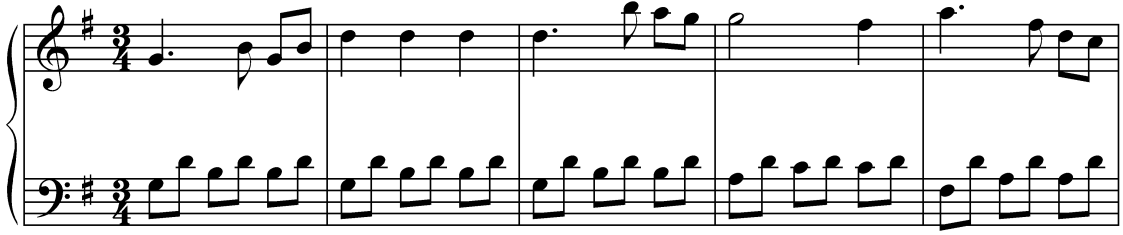

B.

Allegretto from Sonatina, Op.55, No.2 by Friedrich Kuhlau

Copyright © 2014 by Colorado State Music Teachers Association

T&S PRACTICE #1 (BASS CLEF)

CSMTA Achievement Day Name : _____ Teacher code: _____

Terms&Signs Level 12 Practice 1 Bass Clef Page 1 of 2 Score : _____ / 100

1. For each non-chord tone, select the correct definition and write the letter on the line. (4x3pts=12)

_____ passing tone _____ neighboring tone

_____ appoggiatura _____ suspension

A. A tone that is approached by a leap and left by a step.
B. A chord tone that is suspended to the next chord, then goes down by a step.
C. A tone that is approached by step and left by a step in the same direction.
D. A tone that is approached by step and left by a step in opposite direction.

2. For the following Italian words, select the correct definition and write the letter on the line. (4x4pts=16)

_____ affettuoso A. with affection, very expressively

_____ quasi B. an alternate version

_____ ossia C. as if, nearly

_____ poi D. then, thereafter

3.

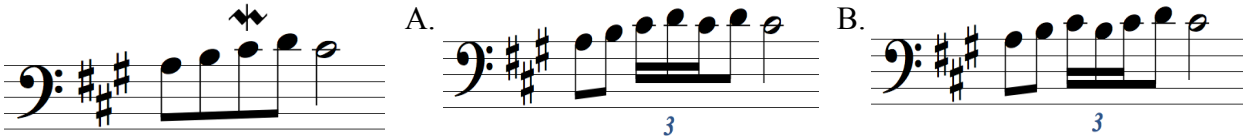

Circle A or B for the correct way of playing the mordent below. (4)

4.

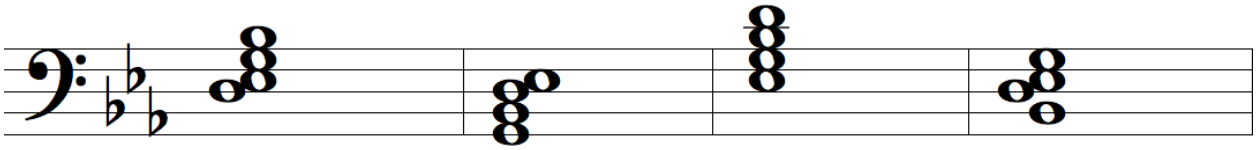

Write the inversion symbols for the 7th chords below. (3x4pts=12)

Ex. $\frac{4}{2}$ _____ _____ _____

Copyright © 2014 by Colorado State Music Teachers Association

T&S PRACTICE #1 (BASS CLEF)

5. For the following French words, select the correct definition and write the letter on the line. (6x4pts=24)

_____ peu a peu	A. very
_____ mouvement (or Au Mouvt)	B. slow down (rallentando)
_____ Cédez	C. back to the original tempo (a tempo)
_____ très	D. little by little
_____ dans	E. without
_____ sans	F. with

6. Select the correct definition for each type of modulation and write the letter on the line. (3x4pts=12)

_____ Direct modulation

_____ Common chord modulation

_____ Monophonic modulation

A. A chord that is common to both keys is used.
B. A phrase ends in one key, and the next phrase starts in a different key.
C. A single line is used to connect the end of one key to the beginning of another.

7. What do the following German words mean? (2x4pts=8)

Dur _____ Moll _____

8. Are the following sentences true or false? Circle one. (3x4pts=12)

a. If a piece starts in C major and ends in F major, a modulation has occurred. True False

b. The first section of sonata form is called exposition. True False

c. "Tempo giusto" means "exact, correct tempo." True False

Copyright © 2014 by Colorado State Music Teachers Association