Answers – T&S PRACTICE #2 (PIANO)

CSMTA Achievement Day Name : _____ Teacher code: _____

Terms&Signs Prep A Practice 2 Piano   Score : _____ / 100

1. What does ***p*** mean? Circle the correct answer. Loud (Soft) (4)

2.

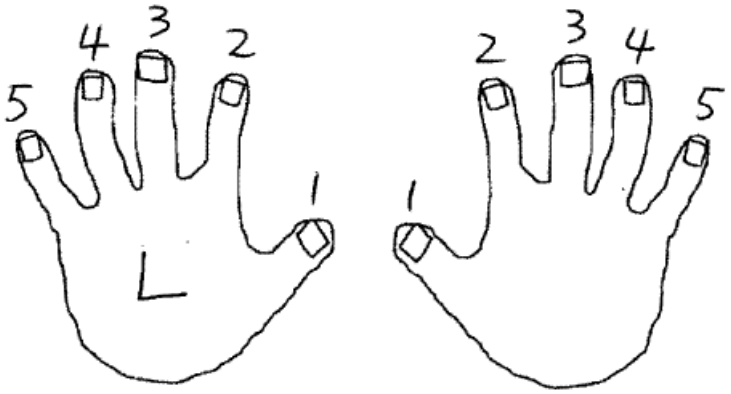

Write the finger number above each finger. (11x2pts=22)
   Mark left hand with "L."

3.

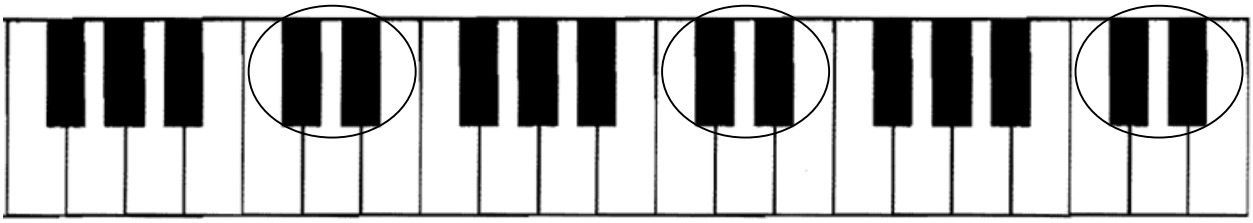

Circle all the groups of **2 black keys**. (3x6pts=18)

4.

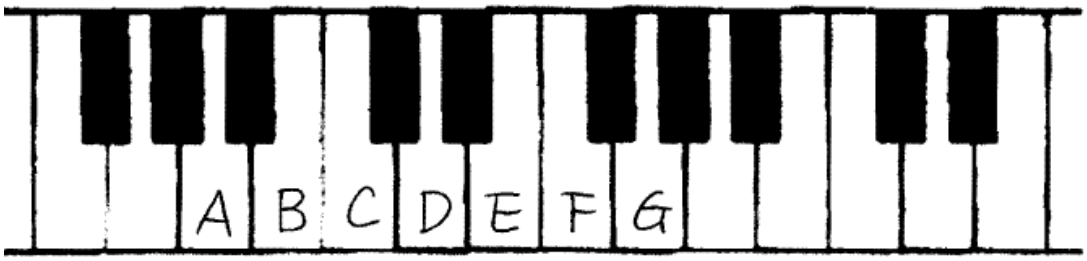

Write the musical alphabet once on the keyboard. (7x2pts=14)

Copyright © 2014 by Colorado State Music Teachers Association

Answers – T&S PRACTICE #2 (PIANO)

5. Circle the correct names. (7x6pts=42)

a. 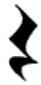 quarter rest quarter note

b. 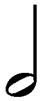 quarter note half note

c. *p* forte piano

d. 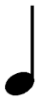 quarter note half note

e. 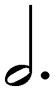 dotted quarter note dotted half note

f. 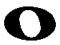 whole note half note

g. *f* forte piano

Copyright © 2014 by Colorado State Music Teachers Association

Answers – T&S PRACTICE #2 (PIANO)

CSMTA Achievement Day Name : _____ Teacher code: _____

Terms&Signs Prep B Practice 2 Piano   Score : _____ / 100

1. Circle the correct answer. (9x6pts=54)

a. 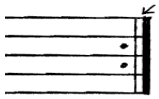 double bar line **repeat sign**

b. 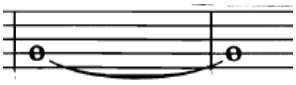 slur **tie**

c. 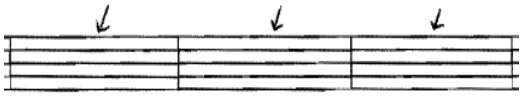 box **measure**

d. 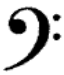 treble clef **bass clef**

e. 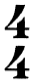 speed signature **time signature**

f. 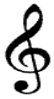 **treble clef** bass clef

g. 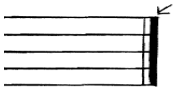 repeat sign **double bar line**

h. 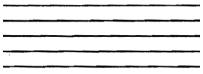 **staff** double bar

i. 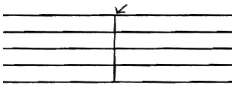 **bar line** double bar line

Copyright © 2014 by Colorado State Music Teachers Association

Answers – T&S PRACTICE #2 (PIANO)

2. Tie or Slur ? Circle one. (2x5pts=10)

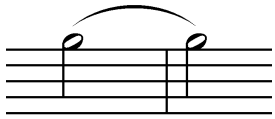

Tie Slur

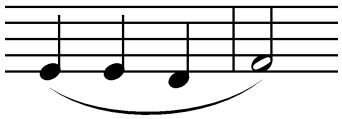

Tie Slur

3. Fill in the blank. (2x6pts=12)

The staff has __5____ lines and __4___ spaces.

4.

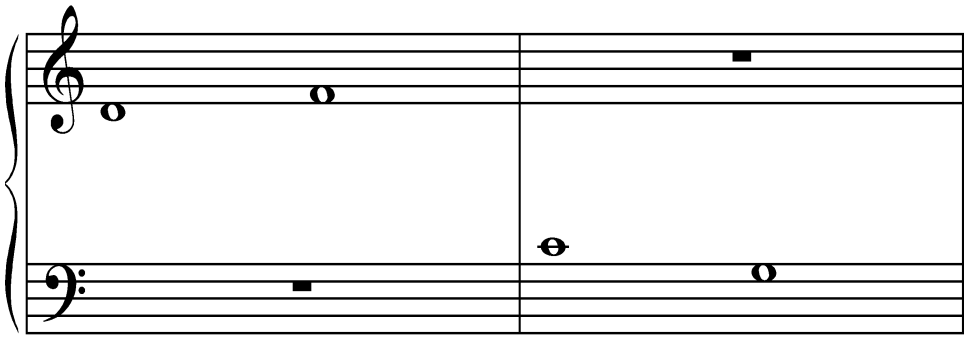

Name these notes. (4x6pts=24)

__D____ __F____ __C____ __G____

Copyright © 2014 by Colorado State Music Teachers Association

Answers – T&S PRACTICE #2 (PIANO)

CSMTA Achievement Day Name : _____ Teacher code: _____

Terms&Signs Level 1 Practice 2 Piano Page 1 of 2 Score : _____ / 100

1.

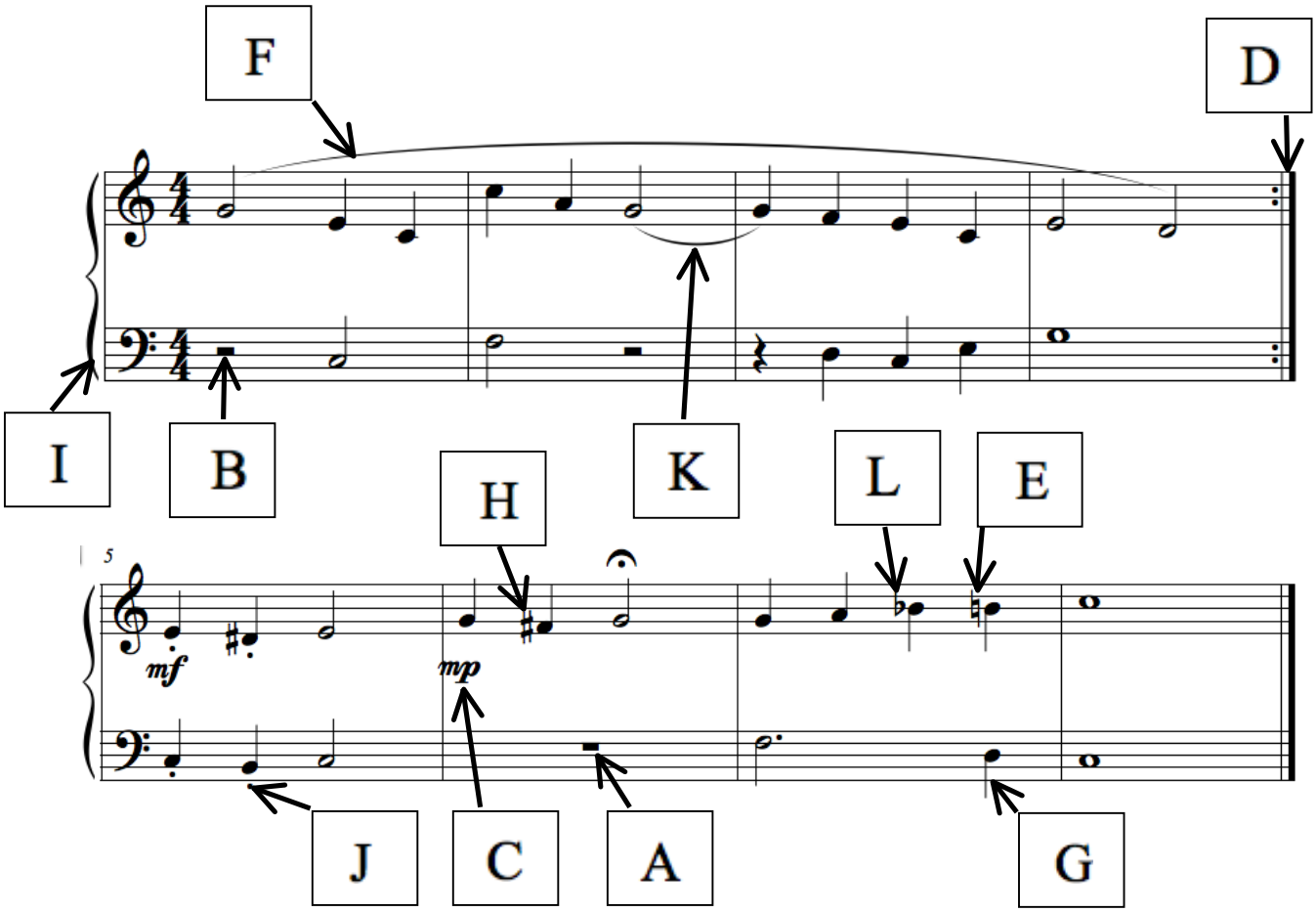

Write the correct letter to match the correct name to the symbol. (12x4pts=48)

A. Whole rest	E. Natural	I. Brace
B. Half rest	F. Slur	J. Staccato
C. Mezzo piano	G. Quarter note	K. Tie
D. Repeat sign	H. Sharp	L. Flat

2. Write ***mf*** ***mp*** ***f*** ***p*** in the order of softest to loudest. (4x4pts=16)

p *mp* *mf* *f*

softest ←----------→loudest

Copyright © 2014 by Colorado State Music Teachers Association

Answers – T&S PRACTICE #2 (PIANO)

3. Draw a bass clef. (4)

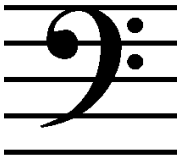

←Correct - Two dots catch F line.

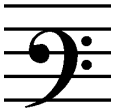

←not correct

4. Circle one answer in each parenthesis. (2x4pts=8)

A half step is a distance from one key to the (nearest farthest) key on the keyboard.
A whole step is (two three) half steps.

5. Match the meanings to the symbols. (6x4pts=24)

___D____	play detached	A.	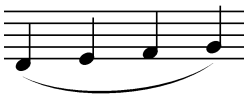
___F____	lower a half step	B.	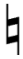
___C____	moderately soft	C.	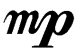
___B____	cancels sharp or flat	D.	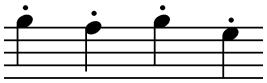
___A____	play smoothly connected	E.	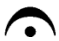
___E____	a pause, or hold	F.	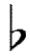

Copyright © 2014 by Colorado State Music Teachers Association

Answers – T&S PRACTICE #2 (PIANO)

CSMTA Achievement Day Name : _____ Teacher code: _____

Terms&Signs Level 2 Practice 2 Piano Score : _____ / 100

1. Match the terms with the definitions or symbols. (11x3pts=33)

_K_____ phrase	A. a walking speed
_F_____ Allegro	B. *mf*
_A_____ Andante	C. distance between two notes
_G_____ accidentals	D. 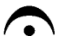
_H_____ triad or chord	E. speed of music
_B_____ mezzo forte	F. lively and quickly
_E_____ tempo	G. 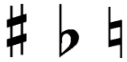
_C_____ interval	H. 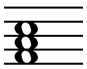
_J_____ legato	I. 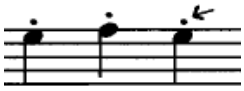
_D_____ fermata	J. play smoothly connected
_I_____ staccato	K. a musical sentence

2.

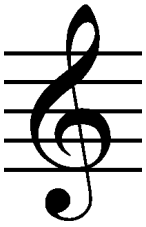

Draw a treble clef and a bass clef. (2x4pts=8)

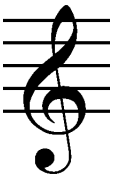

←not correct

↑

*Correct - The swirl fits in bottom half of staff.
The swirl touches the middle line and the bottom line.

treble clef

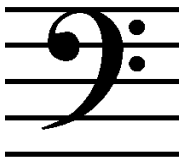

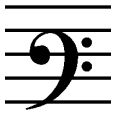

←not correct

↑

*Correct – Two dots catch F line.

bass clef

3. Which of the two tempo markings below is faster? Circle one. (3)

Allegro ***Andante***

Copyright © 2014 by Colorado State Music Teachers Association

Answers – T&S PRACTICE #2 (PIANO)

4. For each sign and symbol, choose the correct name from below. (8x4pts=32)

a. 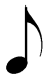 __C___

d. ___A___

g. *ff* __E____

b. *pp* __D___

e. > or ^ __F____

h. 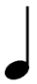 __G___

c. 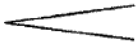 __B___

f. *rit.* __H____

A. eighth rest
B. crescendo
C. eighth note
D. pianissimo
E. fortissimo
F. accent
G. tenuto
H. ritardando

5. For each sign and symbol, choose the correct meaning from below. (8x3pts=24)

a. *ff* __F___

d. *rit.* ___C___

g. 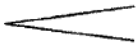 __G____

b. *pp* _E____

e. 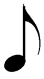 __A____

h. 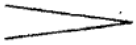 __D____

c. > or ^ __B___

f. 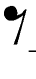 __H____

A. half of a quarter note
B. stress, or play louder
C. gradually slow down
D. gradually softer
E. very soft
F. very loud
G. gradually louder
H. half of a quarter rest

Copyright © 2014 by Colorado State Music Teachers Association

Answers – T&S PRACTICE #2 (PIANO)

CSMTA Achievement Day Name : _____ Teacher code: _____

Terms&Signs Level 3 Practice 2 Piano Page 1 of 2 Score : _____ / 100

1. Match the signs with their names. (8x3pts=24)

___E___ 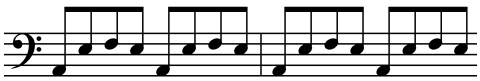

___C___ 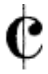

___A___ 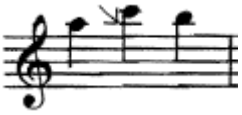

___F___ 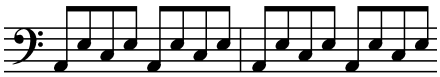

___D___ 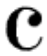

___G___ 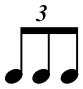

___H___ 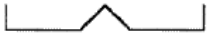

___B___ 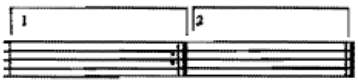

A. ledger line
B. 1st and 2nd ending
C. cut time (Alla breve)
D. common time
E. ostinato
F. Alberti bass
G. triplet
H. pedal marking

2. Which chord is the **minor** chord? Circle A or B. (3)

(A) 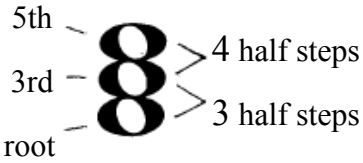

B 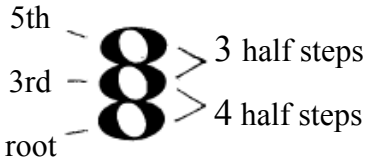

3. Match each tempo marking with its description. Then write the tempo markings from slowest to fastest on the lines given. (A~D 4x3pts=12, order 3 no partial points, total 15)

___B___ Andante A. medium tempo
___D___ Allegretto B. walking speed
___A___ Moderato C. at ease, slowly
___C___ Adagio D. more lively than Moderato

__Adagio_____ ___Andante_____ ___Moderato_____ __Allegro____

slowest ←----------→fastest

Copyright © 2014 by Colorado State Music Teachers Association

Answers – T&S PRACTICE #2 (PIANO)

4. Match the terms with their definitions. (10x4pts=40)

A. 4 consecutive notes with a pattern of whole step, whole step, half step
B. A scale with 5 notes
C. A scale with a pattern of 'whole-whole-half-whole-whole-whole-half'
D. Broken chord played in a continuous manner
E. Return to the beginning, and end at *Fine*
F. Tonal center of a composition
G. Musical sentence
H. Play one octave higher or lower than written
I. A scale with a pattern of 'whole-half-whole-whole-half-whole-whole'
J. A group of accidentals at the beginning of each system

___I___ natural minor scale
___F___ key
___G___ phrase
___B___ pentascale
___E___ *D.C. al Fine*
___A___ tetrachord scale
___D___ arpeggio
___J___ key signature
___C___ major scale
___H___ *8 va*

5. Circle the correct answer. (4x3pts=12)

a. 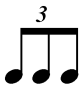 is equal to (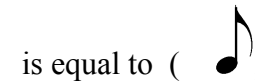).

b. 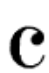 is same as (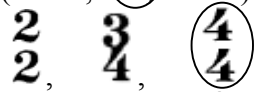).

c. 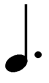 is equal to (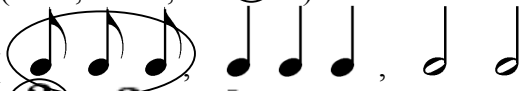).

d. 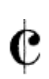 is same as (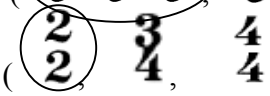).

6. Circle one correct answer in each parenthesis. (2x3pts=6)

Each major key and its relative minor key share the same (time key) signature. The first note of the minor key is the (5th 6th) note of the major key.

Copyright © 2014 by Colorado State Music Teachers Association

Answers – T&S PRACTICE #2 (PIANO)

CSMTA Achievement Day Name : _____ Teacher code: _____

Terms&Signs Level 4 Practice 2 Piano   Score : _____ 100

1. Write the following tempo markings in the order of slowest to fastest. (4x4pts=16)

Allegro ***Adagio*** ***Vivace*** ***Moderato***

___Adagio_____ ___Moderato_____ ___Allegro_____ __Vivace_____

slowest ←----------→fastest

2.

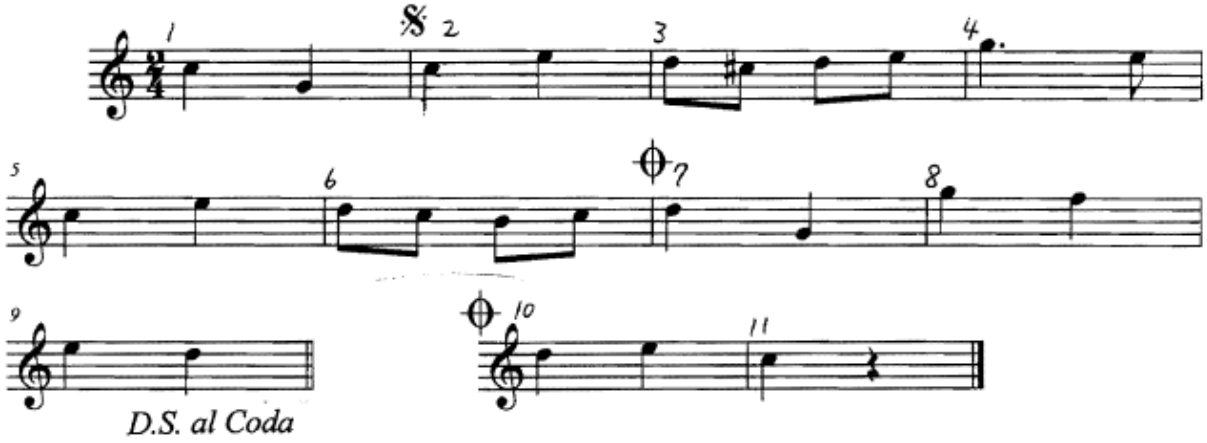

Write the measure numbers in the order in which they would be played in this piece. (5)

__1_ _2_ _3__ _4__ _5__ _6__ _7__ _8__ _9__ _2__ _3__

_4__ _5__ _6__ _10_ _11_

3. Match each term with its correct meaning, by writing the correct letter next to the term.(6x4pts=24)

A. A chord with the root on the bottom __C___ transpose

B. A group of accidentals at the beginning of each system __F___ binary

C. To play a composition in a different key __D___ imitation

D. Restatement of a melody in different voices __A___ root position

E. To write a new piece __B___ key signature

F. Two part form (A-B) __E___ compose

Copyright © 2014 by Colorado State Music Teachers Association

Answers – T&S PRACTICE #2 (PIANO)

4. Which one of the following two examples is "Alberti bass" Circle A or B. (3)

A 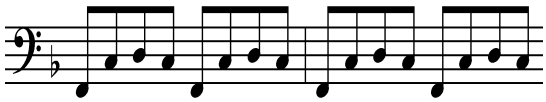

B 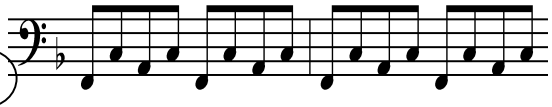

5.

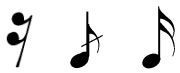

Draw the symbol and choose the meaning. (6x3pts=18)

	symbol	meaning
a. Sixteenth rest	__𝄿__	__C____
b. Grace note	_____	__B___
c. Sixteenth note	_____	__A____

Symbol choices

Meaning choices

A. four of these equal one quarter note

B. an ornament note that has little time value

C. four of these equal one quarter rest

6. Match each Italian word with its correct meaning. (7x4pts=28)

__A____a tempo	A. return to the original tempo
__D____dolce	B. little
__F____ ottava (8va)	C. ending
__E____ non	D. sweetly
__G____ meno mosso	E. not
__C____ coda	F. play one octave higher or lower than written
__B____ poco	G. less motion

7. Match each tempo marking with its description. (2x3pts=6)

__B____ Vivace	A. a modification of "Andante"
__A____ Andantino	B. quick, very lively

Copyright © 2014 by Colorado State Music Teachers Association

Answers – T&S PRACTICE #2 (PIANO)

CSMTA Achievement Day Name : _____ Teacher code: _____

Terms&Signs Level 5 Practice 2 Piano   Score : _____ / 100

1. Choose the definition for each tempo marking. (3x3pts=9)

A. quick, very lively	__B____ Largo
B. very broad and slow	__A____ Vivace
C. very fast, rapid	__C____ Presto

2.

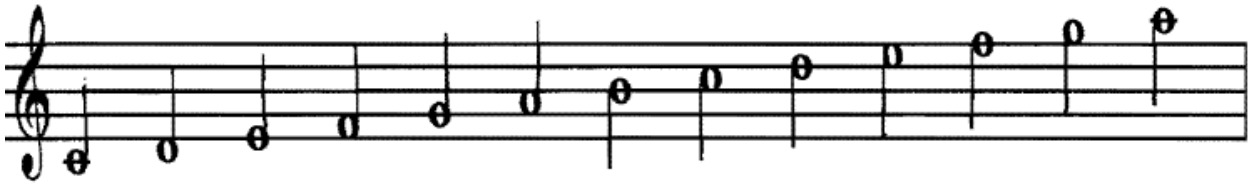

Draw a stem on every note. (3)

*When a note is on the middle line or higher, the stem goes down.

3. What is the name of a form in two parts (A-B)? ___binary (form)_____ (3)

4. Match the following terms with definitions. (4x3pts=12)

__D____ ternary	A. each voice imitates the first voice
__B____ improvise	B. making up pieces as you play
__A____ canon	C. a chord not in root position
__C____ inversion	D. A-B-A form (three part form)

5. Write the following tempo markings in the order of slowest to fastest. (5x2pts=10)

Andante ***Vivace*** ***Presto*** ***Largo*** ***Allegro***

_Largo____ __Andante___ __Allegro____ ___Vivace____ ___Presto___

slowest ←----------→fastest

Copyright © 2014 by Colorado State Music Teachers Association

Answers – T&S PRACTICE #2 (PIANO)

6.

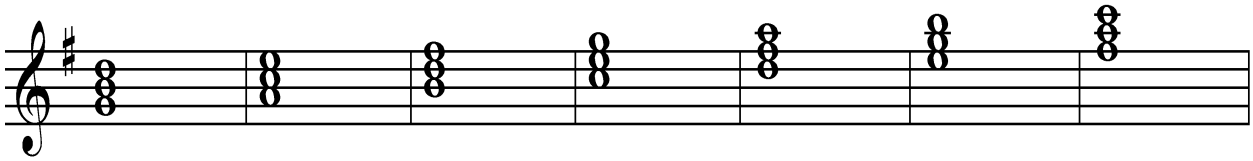

Write the name for the chord built on each scale degree (tonic, dominant, etc.). (13x3pts=39)
Write the Roman numerals underneath.

tonic	super tonic	mediant	sub dominant	dominant	sub mediant	leading tone
I	ii	iii	IV	V	vi	vii°

7. Match the meanings of the following Italian words. (8x3pts=24)

___B___ vivo	A. marked, stressed
___D___ ***ppp*** (pianississimo)	B. lively
___G___ poco a poco	C. more
___C___ più	D. very, very soft
___F___ maestoso	E. gradually faster
___E___ accelerando	F. majestic, stately
___H___ con	G. little by little
___A___ marcato	H. with

Copyright © 2014 by Colorado State Music Teachers Association

Answers – T&S PRACTICE #2 (PIANO)

CSMTA Achievement Day Name : _____ Teacher code: _____

Terms&Signs Level 6 Practice 2 Piano   Score : _____ / 100

1. Choose the names for each symbol. (3x3pts=9)

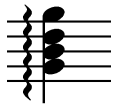

_C___

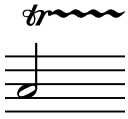

_B___

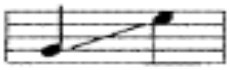

__A__

Choices: A. glissando B. trill C. roll

2. Match the meanings of the following words. (9x4pts=36)

__E____ con spirito	A. always
__C____ con brio	B. suddenly
__A____ sempre	C. with vivacity
__F____ segue	D. one string, use the soft pedal
__B____ subito	E. with spirit, spiritedly
__G____ misterioso	F. follows, continue immediately
__D____ una corda	G. played in a secretive, mysterious way
__I____ con moto	H. sudden emphasis, special stress
__H____ ***sfz*** (sforzando)	I. with motion

3.

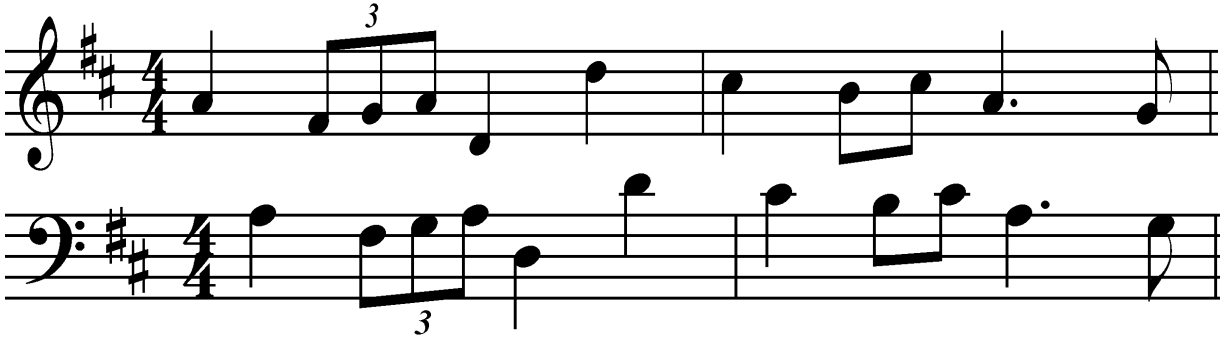

Write this melody one octave lower in the bass clef. The first note is given. (2x3pts each m.=6)

4. What is the structure of a rondo form? Choose one answer. _c___ (3)

a. A-B-A b. A-A-B-B c. A-B-A-C-A-B-A d. A-B-C-A-B-C

Copyright © 2014 by Colorado State Music Teachers Association

Answers – T&S PRACTICE #2 (PIANO)

5. Choose the correct description for each tempo marking. (4x4pts=16)

a. Larghetto __C____	A. a very slow tempo
b. Presto __B____	B. very fast, rapid
c. Lento __A____	C. slightly faster than largo
d. Grave __D___	D. slow, serious, solemn

6. Which musical example has the syncopation? Circle A or B. (3)

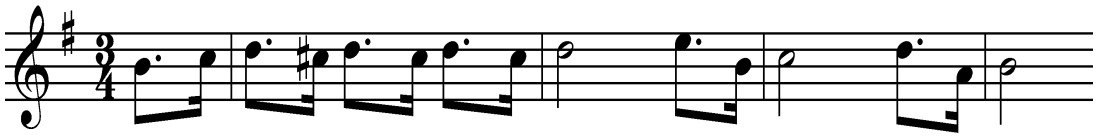

A.

Minuet, WoO10, No.2 by Ludwig van Beethoven

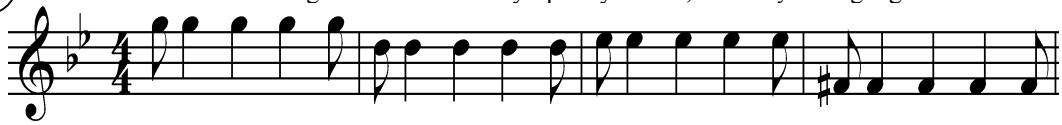

B.

Allegro con brio from Symphony No.25, K183 by Wolfgang Amadeus Mozart

7.

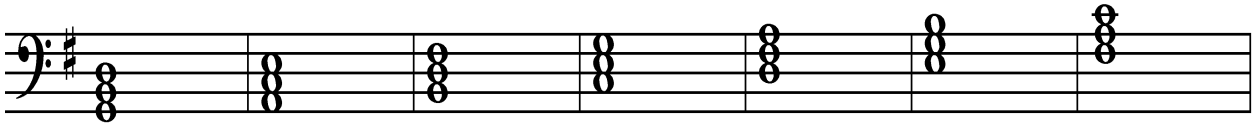

Write the missing names and Roman numerals. (7x3pts=21)

__tonic____	super tonic	__mediant_	sub dominant	_dominant_	sub _mediant__	leading tone
I	__ii___	__iii___	IV	__V____	vi	vii°

8. Circle one correct answer in each parenthesis. (2x3pts=6)

Each major key and its parallel minor key share the same

(tonic key signature). They have the (same different) key signature.

Copyright © 2014 by Colorado State Music Teachers Association

Answers – T&S PRACTICE #2 (PIANO)

CSMTA Achievement Day Name : _____ Teacher code: _____

Terms&Signs Level 7 Practice 2 Piano   Score : _____ / 100

1.

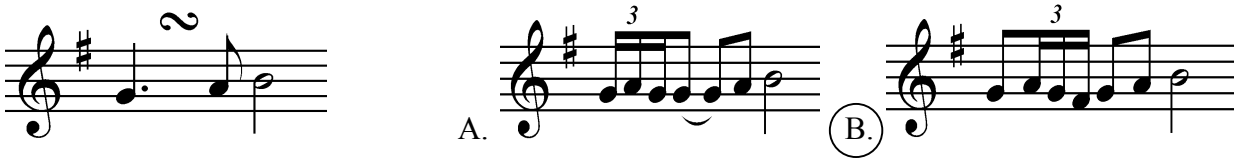

For the symbol below, circle the correct way of playing, A or B. (4)

2.

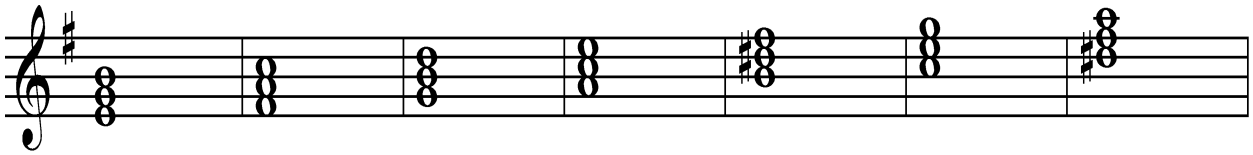

Write the name for the chord built on each scale degree (tonic, dominant, etc.). (12x3pts=36)
Write the Roman numerals underneath.

tonic	super tonic	mediant	sub dominant	dominant	sub mediant	leading tone
i	ii°	III	iv	V	VI	vii°

3. Are these sets of notes enharmonically the same or not? Circle YES or NO for each set. (3x3pts=9)

C sharp / D flat	F sharp / G flat	B flat / B sharp
YES NO	YES NO	YES NO

4. Match the meanings of the following Italian words. (8x3pts=24)

G molto	A. in the style of a march
A alla marcia	B. heavy, ponderous
D rallentando	C. 3 strings (release soft pedal)
B pesante	D. growing slower and slower
F scherzando	E. return to the beginning tempo
C tre corde	F. playfully, in a joking manner
H cantando	G. much, very
E tempo primo	H. singing, smooth and flowing

Copyright © 2014 by Colorado State Music Teachers Association

Answers – T&S PRACTICE #2 (PIANO)

5.

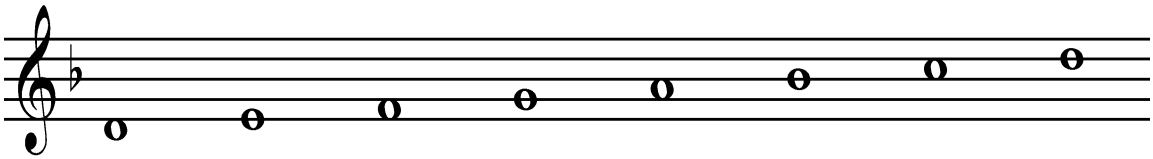

Write a "d natural minor scale," ascending only. (scale 3, pattern 3, total 6)
   Write the whole and half step pattern of the natural minor scale.

Pattern _W___ _H___ _W___ _W___ _H___ _W___ _W___

6. How do you change a "natural minor scale" to a "harmonic minor scale"? (3)

   Raise the 7th note by a half step.

7.

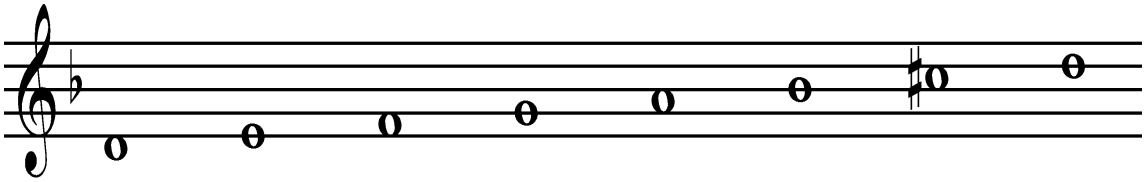

Change the "d natural minor scale" you drew in question 7 above to a "d harmonic minor scale." Use whole notes. (3)

8. Identify the following scales. Choose from: major scale, minor scale, whole tone scale, chromatic scale. Write the name on the blank. (2x3pts=6)

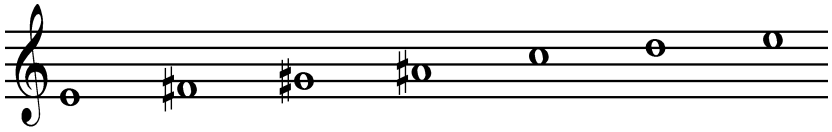

__whole tone scale_____

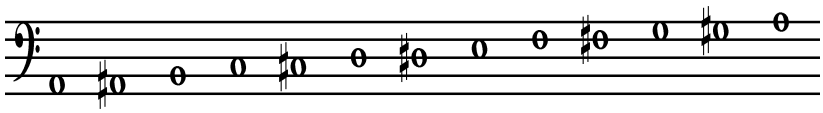

__chromatic scale_____

9. Choose the correct symbols for each term. (3x3pts=9)

32nd note __c___ Turn __a___ Appoggiatura __b___

a. 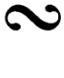

b. 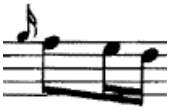

c. 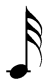

Copyright © 2014 by Colorado State Music Teachers Association

Answers – T&S PRACTICE #2 (PIANO)

CSMTA Achievement Day Name : _____ Teacher code: _____

Terms&Signs Level 8 Practice 2 Piano   Score : _____ / 100

1. Match the meanings of the following Italian words. (8x4pts=32)

___B___ brilliante	A. light, airy
___D___ smorzando	B. brilliant, showy
___F___ semplice	C. with expression, expressively
___G___ grazioso	D. dying away
___A___ leggiero	E. with special emphasis
___C___ espressivo	F. simply
___H___ sostenuto	G. gracefully, elegantly
___E___ rinforzando	H. sustained, prolonged

2. Write the missing Roman numerals. (8x3pts=24)

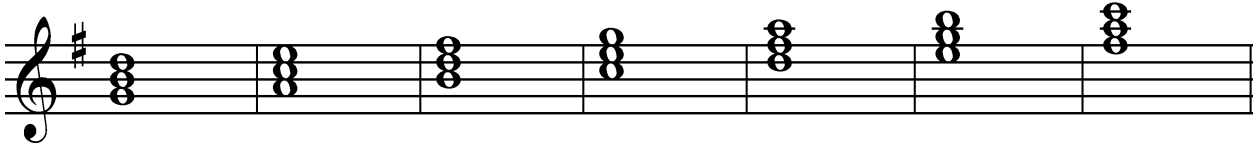

I ii _iii_ IV _V___ vi _vii°__

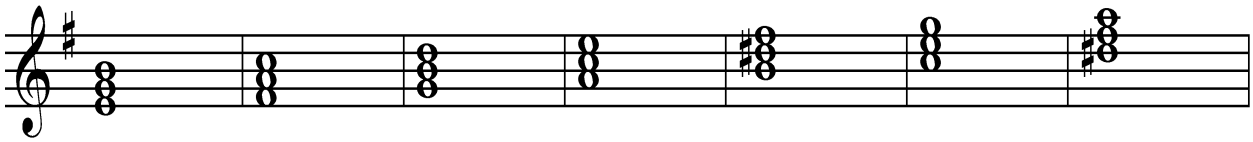

__i__ ii° _III__ _iv__ V _VI__ _vii°_

3. Circle the correct answers within the parenthesis to complete the sentences. (4)

A melodic minor scale has an ascending and a descending portion. To make a natural minor scale into a melodic minor, raise the ([3rd and 4th], [6th and 7th]) notes by one half step when ascending, and lower those notes by one half step when descending.

4.

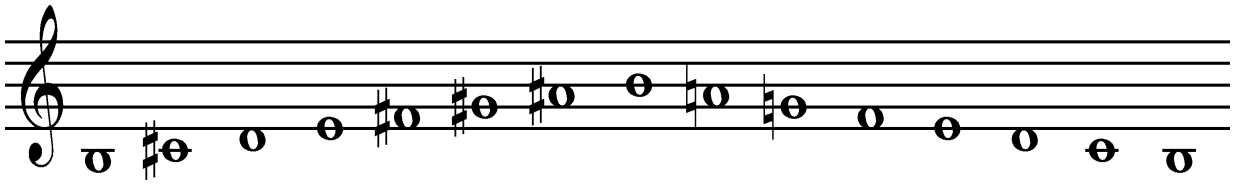

Write a "b melodic minor scale, ascending and descending." (4)
Use whole notes.

Copyright © 2014 by Colorado State Music Teachers Association

Answers – T&S PRACTICE #2 (PIANO)

5. What are the three types of minor scales? (3x3pts=9)

___natural_____ ___harmonic_____ ___melodic_____

6. Which of these two musical examples contains a "sequence"? Circle A or B. (3)

A.

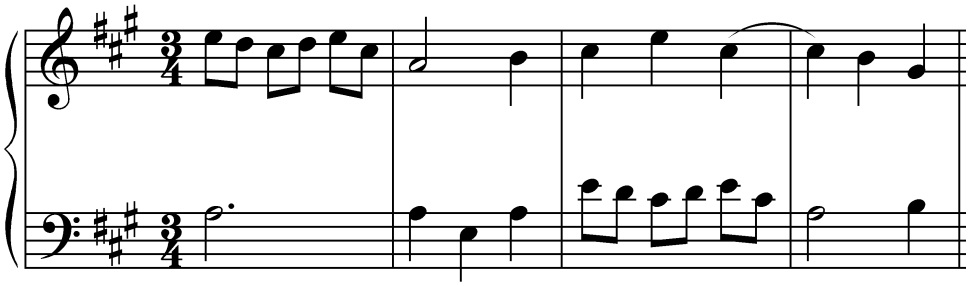

B.

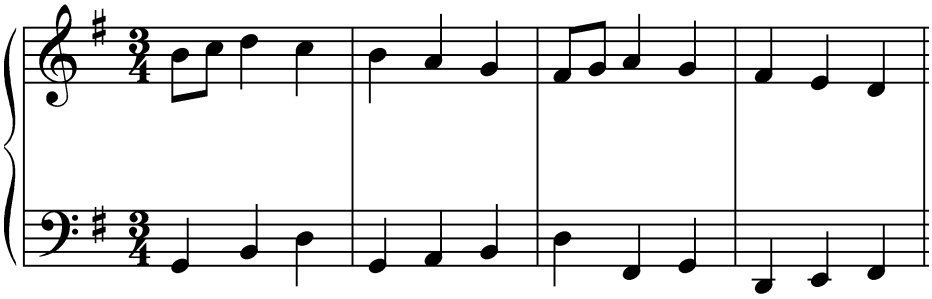

7. What is the value of the following triplets? Choose the answers. (2x4pts=8)

a.

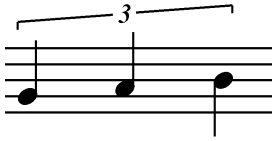

___A____

b.

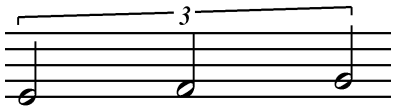

___B____

answer choices

A. these three notes equal one half note

B. these three notes equal one whole note

8. Choose the correct description for each type of triad. (4x4pts=16)

__D___ major triad(M)

__A___ minor triad(m)

__C___ diminished triad(°)

__B___ augmented triad(+)

A. a minor 3rd and a perfect 5th from the root

B. similar to a major triad, except the 5th note is raised by a half step

C. similar to a minor triad, except the 5th is lowered by a half step

D. a major 3rd and a perfect 5th from the root

Copyright © 2014 by Colorado State Music Teachers Association

Answers – T&S PRACTICE #2 (PIANO)

CSMTA Achievement Day Name : _____ Teacher code: _____

Terms&Signs Level 9 Practice 2 Piano   Score : _____ / 100

1. What is this sign? Ped. ✻ (3)

   ___pedal marking_____

2. Match the following signs with their names and definitions. (4x3pts=12)

	name	definition
♭♭	__b____	___c____
𝄪	__a____	___d____

name choices
a. double sharp
b. double flat

definition choices
c. Lower a note by one whole step
d. Raise a note by one whole step

3.

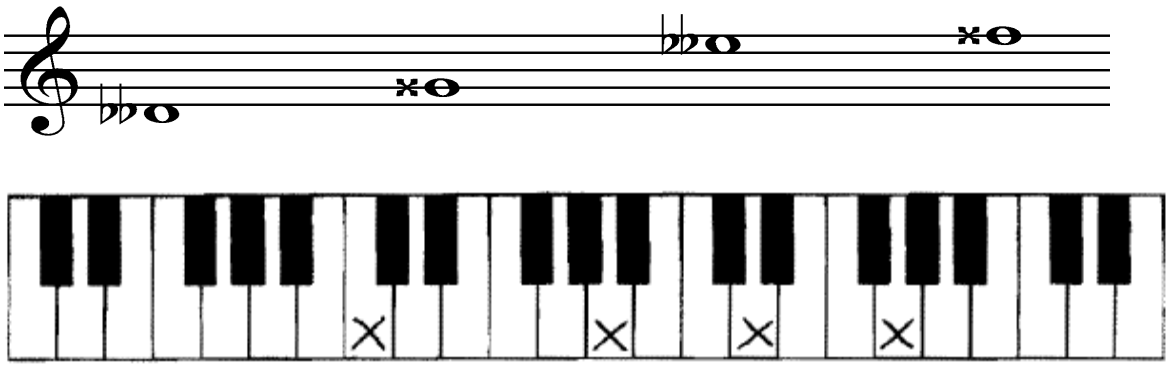

Mark X on the keyboard to show which keys are supposed to be played for the following notes. (4x3pts=12)

↑
Middle C

4. Define "diatonic scale." (4)

   ____A scale with seven different notes._____

5. Which scale is a diatonic scale? Circle A or B. (3)

A.

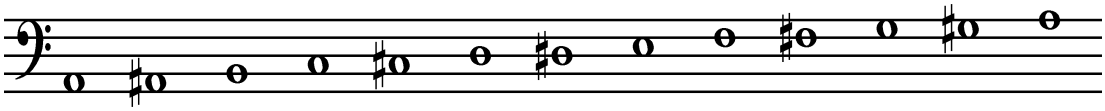

B.

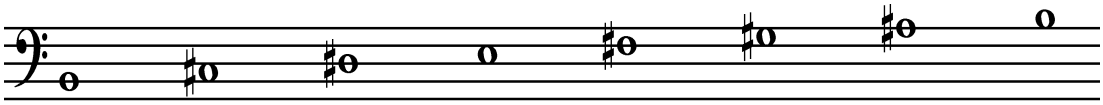

Copyright © 2014 by Colorado State Music Teachers Association

Answers – T&S PRACTICE #2 (PIANO)

6. Write three names of meter type in the boxes marked with ◊. (11x3pts=33)
Write two names of beat type in the boxes marked with ►.
Choose the words from below.
And fill in the boxes A~F with the names that describe the combination of beat type and meter type.

Word choices : simple, triple, compound, quadruple, duple,

Beat	Meter		
	2 beats per measure ◊ duple	3 beats per measure ◊ triple	4 beats per measure ◊ quadruple
divisible into 2 equal parts ► simple	A simple duple	B simple triple	C simple quadruple
divisible into 3 equal parts ► compound	D compound duple	E compound triple	F compound quadruple

7.

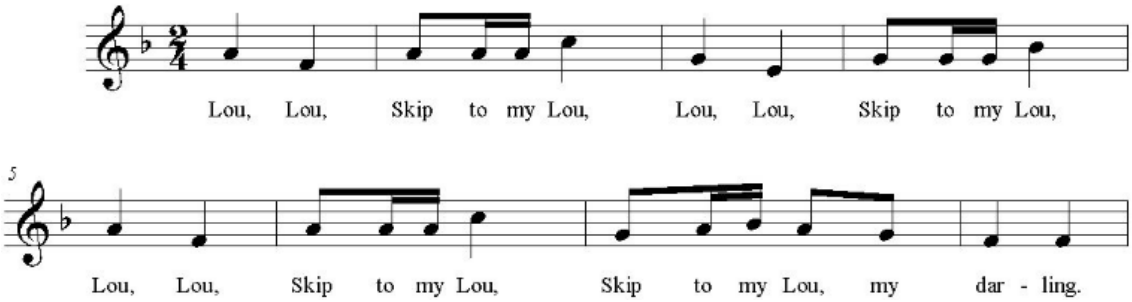

Identify the beat and meter types of the song below. (3)
Use the letters A~F in the boxes in question 6 above to answer.

Answer : __A____

8.

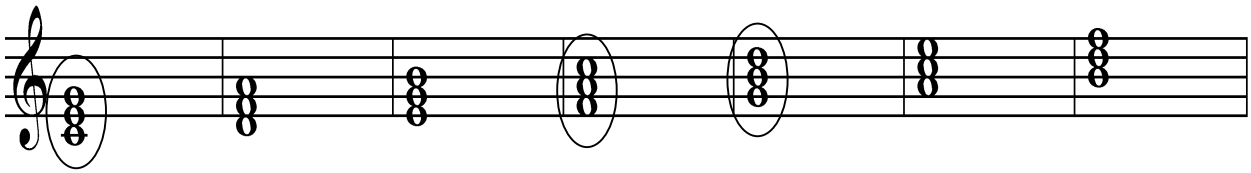

Below is a C major scale with triads in each scale degree. Circle all the primary chords. (3)

Copyright © 2014 by Colorado State Music Teachers Association

Answers – T&S PRACTICE #2 (PIANO)

9. Match the meanings of the following Italian words. (9x3pts=27)

__F____ morendo	A. but
__D____ attacca	B. in an energetic manner, with energy
__C____ senza	C. without
__B____energico	D. begin the next section without pause
__H____ non troppo	E. "robbed," elasticity of pulse
__E____ rubato	F. dying away
__I____ legatissimo	G. forcefully, with force
__G____***fz*** (forzando)	H. not too much
__A____ ma	I. very smoothly and evenly

Copyright © 2014 by Colorado State Music Teachers Association

Answers – T&S PRACTICE #2 (PIANO)

CSMTA Achievement Day Name : _____ Teacher code: _____

Terms&Signs Level 10 Practice 2 Piano   Score : _____ / 100

1. Define "cadence." (4)

An ending of a phrase, section, or movement._____
The chord progression that provides resolution to a phrase._____

2. Choose the correct answers. (4x4pts=16)

__A___ Authentic Cadence
__C___ Half cadence
__B___ Deceptive cadence
__D___ Plagal cadence

A. It sounds like an ending. V→I
B. It sounds unexpected. V→anything except I. vi is most common.
C. It sounds like music is still continuing. I→V
D. It sounds like an ending. IV→I (Amen cadence)

3. Match the meanings of the following Italian words. (10x3pts=30)

__F____ risoluto
__D____ agitato
__G____ volante
__E____ L'istesso
__I____ ben (or bene)
__H____ tranquillo
__C____ con fuoco
__B____ allargando
__A____ giocoso
__J____ stringendo

A. playfully, merrily
B. growing slower
C. with fire, passionately
D. agitated, excited
E. the same
F. in a resolute, decided style
G. flying, light, swift
H. tranquilly, calmly, quietly
I. well, good
J. hastening, accelerating rapidly with a crescendo

4. What are the names of three parts or sections of a Sonata-Allegro form? (3x3pts=9)

___Exposition_____ (first section) __Development_____ (middle section) __Recapitulation_____ (last section)

Copyright © 2014 by Colorado State Music Teachers Association

Answers – T&S PRACTICE #2 (PIANO)

5. Write the name for each modal scale. (7x3pts=21)

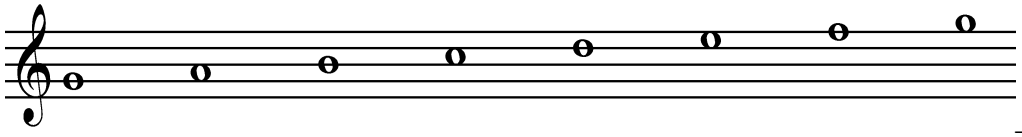

__Mixolydian__

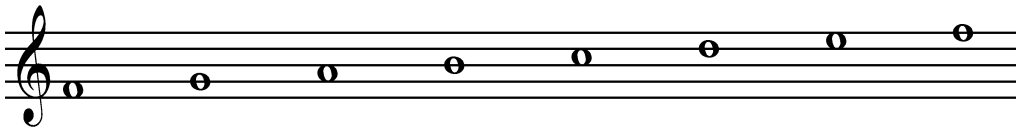

_Lydian_____

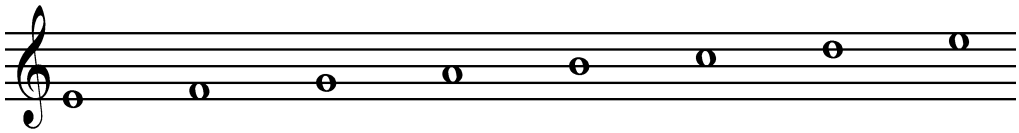

__Phrygian____

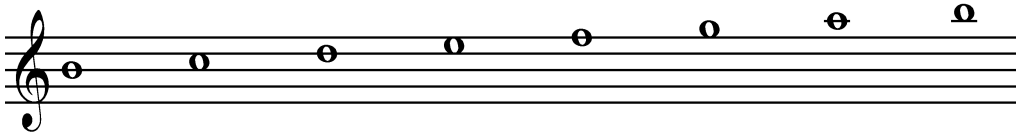

__Locrian_____

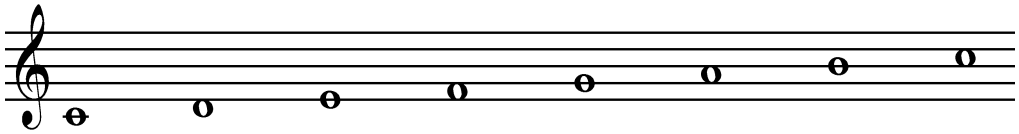

_Ionian_____

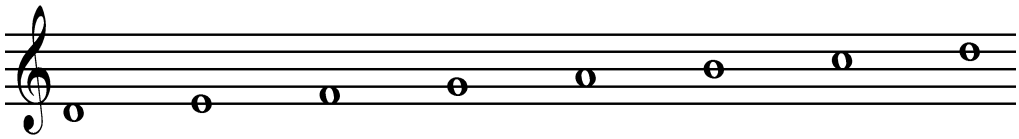

__Dorian_____

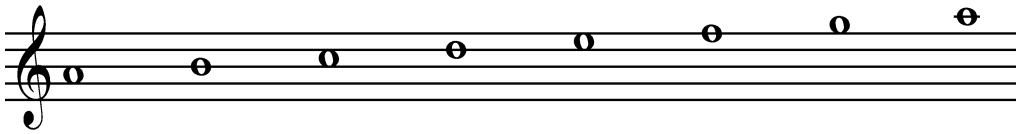

__Aeolian_____

6. Match each type of seventh chord to its definition. (5x4pts=20)

__A___ Minor 7th (m7)	A. minor triad + minor 7th
__B___ Diminished 7th (°7)	B. diminished triad + diminished 7th
__C___ Major 7th (M7)	C. major triad + major 7th
__E___ Half-diminished 7th (ø7)	D. major triad + minor 7th
__D___ Major-minor 7th (Mm7)	E. diminished triad + minor 7th

Copyright © 2014 by Colorado State Music Teachers Association

Answers – T&S PRACTICE #2 (PIANO)

CSMTA Achievement Day Name : _____ Teacher code: _____

Terms&Signs Level 11 Practice 2 Piano   Score : _____ / 100

1. What does "counterpoint" ("contrapuntal") mean? (3)

   Two or more equally important lines sounding together._____

2. Which music example has more counterpoint? Circle A or B. (3)

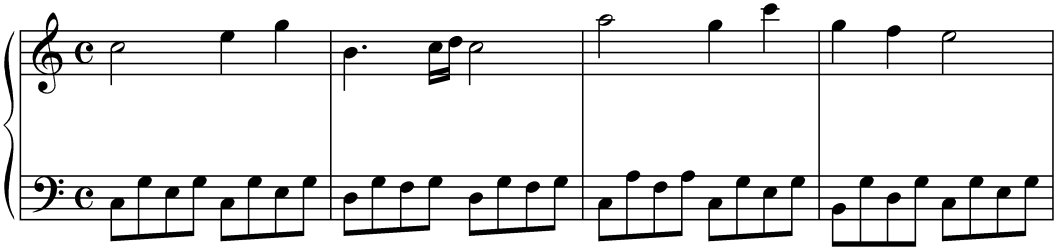

A.

Allegro from Sonanta, KV545 by Wolfgang Amadeus Mozart

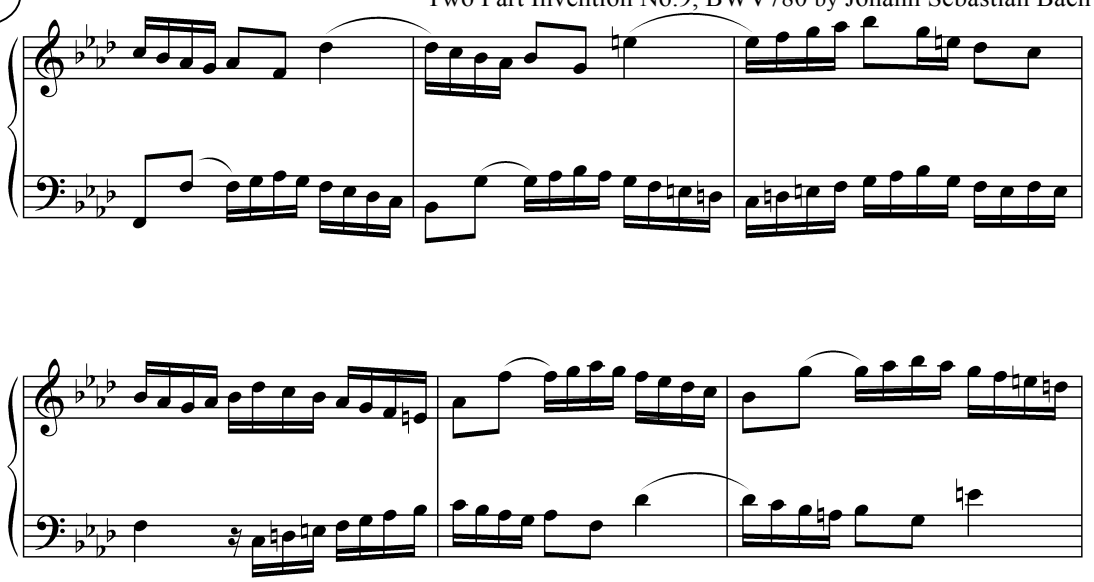

B.

Two Part Invention No.9, BWV780 by Johann Sebastian Bach

3. Define "modulation." (3)

   The shift (change) of tonal center that takes place within a section or movement (within a composition).

Copyright © 2014 by Colorado State Music Teachers Association

Answers – T&S PRACTICE #2 (PIANO)

4.

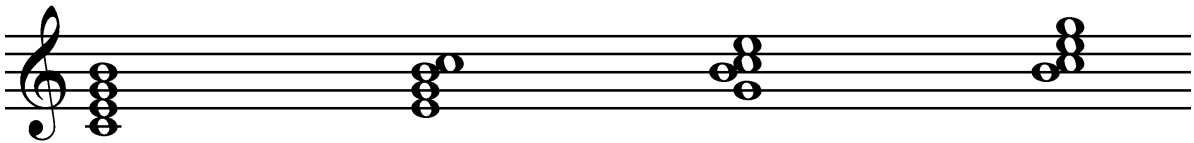

Write the figured bass symbols for the C major 7th chord and its inversions. (4x3pts=12)

root	1st inversion	2nd inversion	3rd inversion
	6	4	4
7	5	3	2

5.

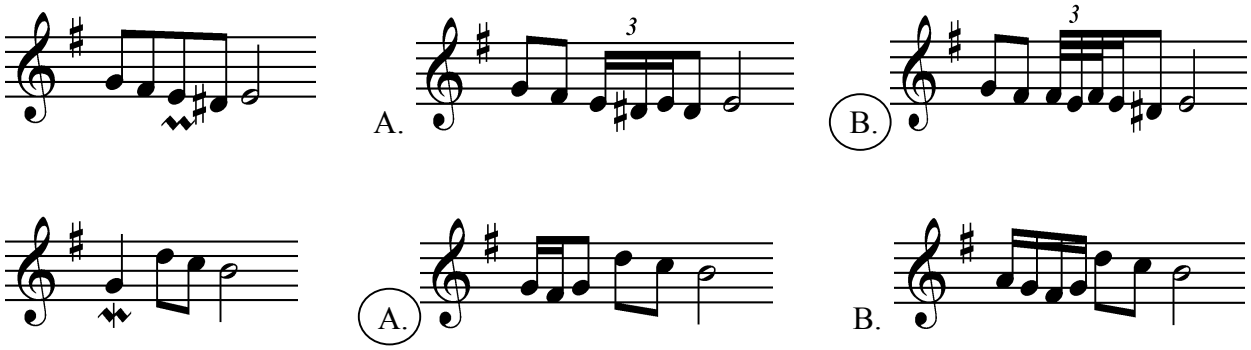

For each symbol, circle the correct way of playing, A or B. (2x3pts=6)

6. Do the following statements describe "modulation" or not? Circle YES or NO. (3x3pts=9)

a. The first movement of a symphony is in C major. The second movement is in F major.--------- YES (NO)

b. The first section of a sonata starts in D major, and ends in A major. --------- (YES) NO

c. In the piece in ternary form, A section is in C major, and B section is in c minor. --------- YES (NO)

*Changing major to minor is a change of mode, not key. The tonal center stays in C.

7. Explain "monophony" and "polyphony." (3)

Monophony is an unaccompanied single line or melody. Polyphony is two or more lines or melodies sounding simultaneously.

Copyright © 2014 by Colorado State Music Teachers Association

Answers – T&S PRACTICE #2 (PIANO)

8. Match the meanings of the following words. (9x4pts=36)

___B____ tanto	A. very little
___E____ marziale	B. as much
___F____ il tema	C. exact, correct tempo
___D____ perdendosi	D. dying away
___I____ comodo	E. march-like
___H____ assai	F. the theme
___C____ tempo giusto	G. largely, broadly
___G____ largamente	H. very
___A____ pochissimo	I. comfortable

9. Fill in the blanks. (4x4pts=16)

The major-minor 7th chord is made of a major triad and a _minor_____ 7th.

The cadence with the progression of "I→V" is called a __half_____ cadence.

"Giocoso" means ___playfully_____ .

The modal scale played 'F-G-A-B-C-D-E-F' is called _Lydian_____ .

10. Define "non-chord tone." (3)

The tone that doesn't belong to the chord._____

11.

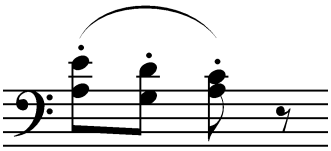

What is the term when notes have a slur AND staccato marks? (2x3pts=6)

___portato_____

How is it played? ___Play slightly detached within a slur._____

Copyright © 2014 by Colorado State Music Teachers Association

Answers – T&S PRACTICE #2 (PIANO)

CSMTA Achievement Day Name : _____ Teacher code: _____

Terms&Signs Level 12 Practice 2 Piano   Score : _____ 100

1. For the following French words, select the correct definition and write the letter on the line. (8x3pts=24)

___D___ peu a peu	A. and
___A___ et	B. very
___C___ mouvement (or Au Mouvt)	C. back to the original tempo (a tempo)
___F___ m.g. (main gauche)	D. little by little
___G___ m.d. (main droite)	E. without
___E___ sans	F. left hand
___H___ dans	G. right hand
___B___ très	H. with

2.

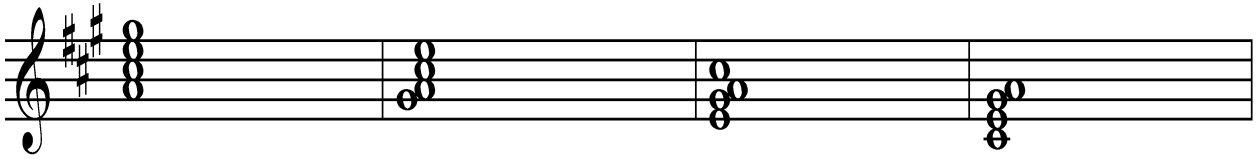

Write the inversion symbols for the 7th chords below. (3x3pts=9)

Ex. 7 4 2 4 3 6 5

3. For the following Italian words, select the correct definition and write the letter on the line. (5x4pts=20)

___A___ quasi	A. as if, nearly
___D___ con sordina	B. an alternate version
___B___ ossia	C. then, thereafter
___C___ poi	D. with mute
___E___ affettuoso	E. with affection, very expressively

4.

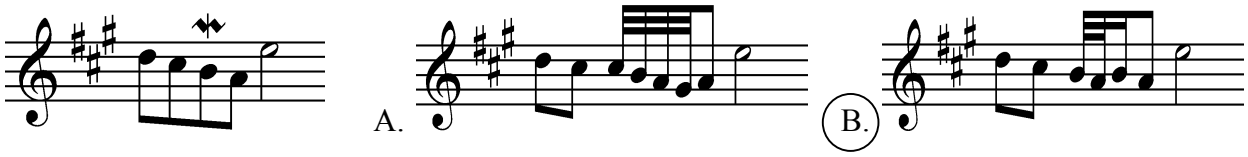

Circle A or B for the correct way of playing the mordent below. (3)

Copyright © 2014 by Colorado State Music Teachers Association

Answers – T&S PRACTICE #2 (PIANO)

5. Select the correct definition for each type of modulation and write the letter on the line. (3x4pts=12)

__A___ Direct modulation

__C___ Monophonic modulation

__B___ Common chord modulation

A. A phrase ends in one key, and the next phrase starts in a different key.

B. A chord that is common to both keys is used.

C. A single line is used to connect the end of one key to the beginning of another.

6. What do the following German words mean? (2x4pts=8)

Dur ___major_____ Moll ____minor_____

7. For each non-chord tone, select the correct definition and write the letter on the line. (4x3pts=12)

__B___ suspension

__A___ neighboring tone

__D___ appoggiatura

__C___ passing tone

A. A tone that is approached by step and left by a step in opposite direction.

B. A chord tone that is suspended to the next chord, then goes down by a step.

C. A tone that is approached by step and left by a step in the same direction.

D. A tone that is approached by a leap and left by a step.

8. Are the following sentences true or false? Circle one. (3x4pts=12)

a. If the piece starts in G major and ends in e minor, a modulation has occurred. (True) False

b. "Largamente" means "growing slower." True (False)

c. Polyphony means single line without accompaniment. True (False)

Copyright © 2014 by Colorado State Music Teachers Association