Answers – T&S PRACTICE #2 (BASS CLEF)

CSMTA Achievement Day Name : _____ Teacher code: _____

Terms&Signs Prep Practice 2 Bass Clef   Score : _____ / 100

1. Circle the correct answer. (8x5pts=40)

a. 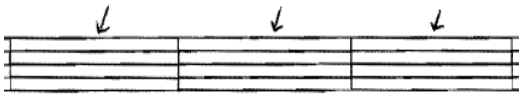 box **measure**

b. 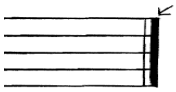 repeat sign **double bar line**

c. 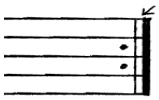 double bar line **repeat sign**

d. 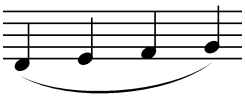 **slur** tie

e. 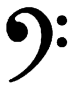 treble clef **bass clef**

f. 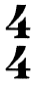 speed signature **time signature**

g. 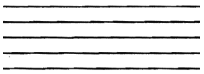 **staff** double bar

h. 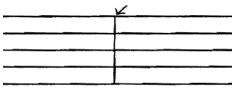 **bar line** double bar line

2. What does ***p*** mean? Circle the correct answer. Loud **Soft** (4)

Copyright © 2014 by Colorado State Music Teachers Association

Answers – T&S PRACTICE #2 (BASS CLEF)

3. Circle the correct names. (7x4pts=28)

a. 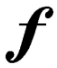 forte piano

b. 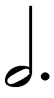 dotted quarter note dotted half note

c. 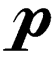 forte piano

d. 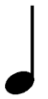 quarter note half note

e. 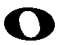 whole note half note

f. 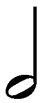 quarter note half note

g. 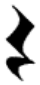 quarter rest quarter note

4.

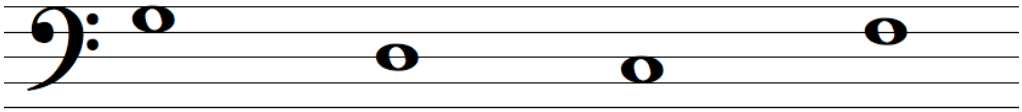

Name these notes. (4x5pts=20)

__G___ ___D___ __C____ __F____

5. Fill in the blank. (2x4pts=8)

The staff has __5____ lines and __4___ spaces.

Copyright © 2014 by Colorado State Music Teachers Association

Answers – T&S PRACTICE #2 (BASS CLEF)

CSMTA Achievement Day Name : _____ Teacher code: _____

Terms&Signs Level 1 Practice 2 Bass Clef Page 1 of 2 Score : _____ / 100

1. Circle one answer in each parenthesis. (2x4pts=8)

   A half step is a distance from one key to the (nearest farthest) key on the keyboard.

   A whole step is (two three) half steps.

2. Write ***mf*** ***f*** ***p*** ***mp*** in the order of softest to loudest. (4x3pts=12)

   p *mp* *mf* *f*

   softest ←----------→loudest

3.

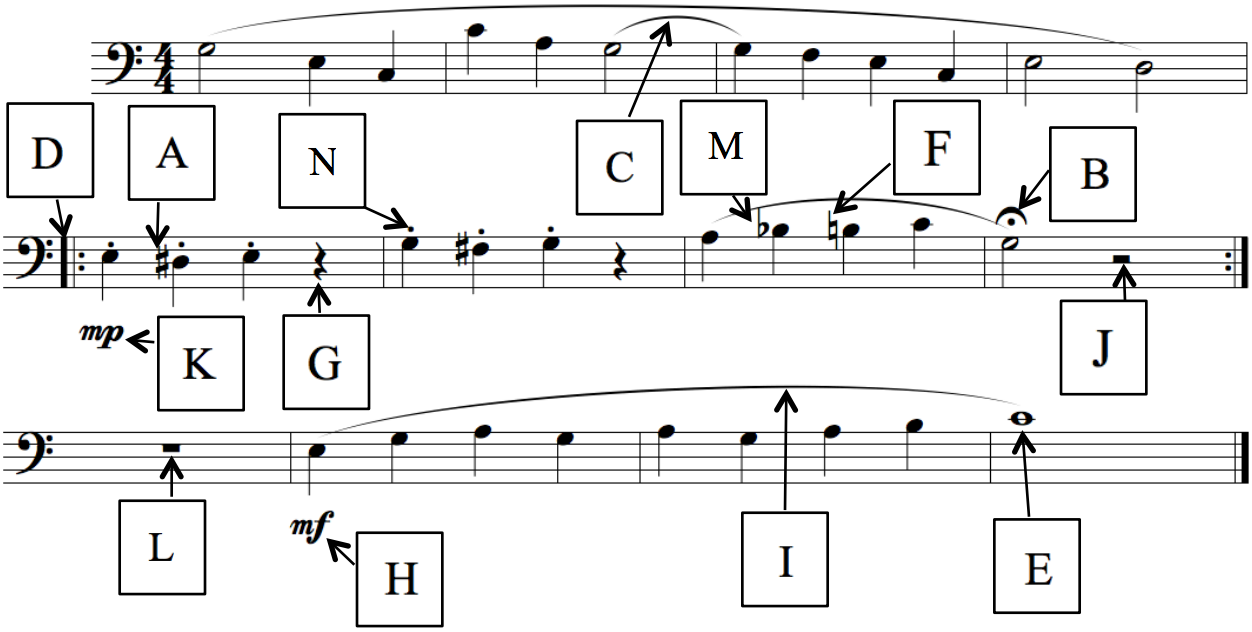

Write the correct letter to match the correct name to the symbol. (14x4pts=56)

A. Sharp
B. Fermata
C. Tie
D. Repeat sign
E. Whole note
F. Natural
G. Quarter rest
H. Mezzo forte
I. Slur
J. Half rest
K. Mezzo piano
L. Whole rest
M. Flat
N. Staccato

Copyright © 2014 by Colorado State Music Teachers Association

Answers – T&S PRACTICE #2 (BASS CLEF)

4. Match the meanings to the symbols. (6x4pts=24)

___A____ a pause, or hold

___C____ lower a half step

___B____ play detached

___E____ raise a half step

___D____ play smoothly connected

___F____ moderately loud

A. 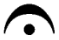

B. 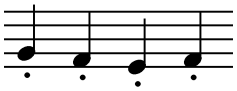

C. 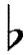

D. 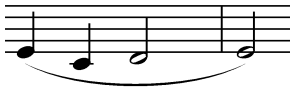

E. 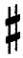

F. 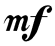

Copyright © 2014 by Colorado State Music Teachers Association

Answers – T&S PRACTICE #2 (BASS CLEF)

CSMTA Achievement Day Name : _____ Teacher code: _____

Terms&Signs Level 2 Practice 2 Bass Clef Score : _____ / 100

1. For each sign and symbol, choose the correct name from below. (8x3pts=24)

a. 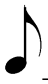 __C___

d. 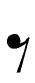 __A____

g. *ff* __E____

b. *pp* __D___

e. > or ^ __F_____

h. 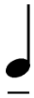 __G___

c. 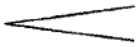 _B____

f. *rit.* __H____

A. eighth rest
B. crescendo
C. eighth note
D. pianissimo
E. fortissimo
F. accent
G. tenuto
H. ritardando

2. Which of the two tempo markings below is faster? Circle one. (2)

Allegro *Andante*

3. Draw a bass clef. (2)

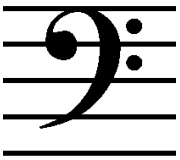

←Correct - Two dots catch F line.

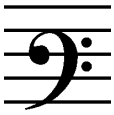

← Not correct.

Copyright © 2014 by Colorado State Music Teachers Association

Answers – T&S PRACTICE #2 (BASS CLEF)

4. Match the terms with the definitions or symbols. (10x4pts=40)

__I____ interval	A. they indicate the volume of music
__F____ Allegro	B. a musical sentence
__C____ Andante	C. a walking speed
__B____ phrase	D. 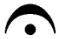
__H____ staccato	E. speed of music
__D____ fermata	F. lively and quickly
__E____ tempo	G. 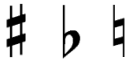
__G____ accidentals	H. 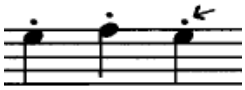
__J____ legato	I. distance between two notes
__A____ dynamic signs	J. play smoothly connected

5. For each sign and symbol, choose the correct meaning from below. (8x4pts=32)

a. *ff* __F___

b. *pp* __E___

c. > or ^ _B____

d. *rit.* __C____

e. 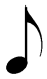 __A____

f. 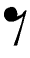 __H____

g. 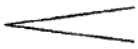 __G____

h. 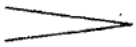 __D____

_____

A. half of a quarter note	D. gradually softer	G. gradually louder
B. stress, or play louder	E. very soft	H. half of a quarter rest
C. gradually slow down	F. very loud	

Copyright © 2014 by Colorado State Music Teachers Association

Answers – T&S PRACTICE #2 (BASS CLEF)

CSMTA Achievement Day Name : _____ Teacher code: _____

Terms&Signs Level 3 Practice 2 Bass Clef Page 1 of 2 Score : _____ 100

1. Match the signs with their names. (6x4pts=24)

__E____ 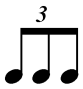

__F____ 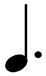

__D____ 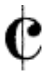

__A____ 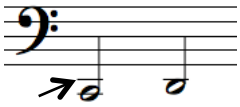

__B____ 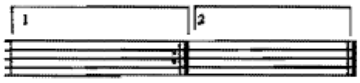

__C____ 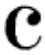

A. ledger line
B. 1st and 2nd ending
C. common time
D. cut time (Alla breve)
E. triplet
F. dotted quarter note

2. Match the terms with their definitions. (8x4pts=32)

A. Gradually softer
B. A scale with 5 notes
C. A group of accidentals at the beginning of each system
D. A scale with a pattern of 'whole-half-whole-whole-half-whole-whole'
E. Play one octave higher or lower than written
F. A scale with a pattern of 'whole-whole-half-whole-whole-whole-half'
G. Return to the beginning, and end at *Fine*
H. Musical sentence

__E____ *8 va*
__F____ major scale
__H____ phrase
__B____ pentascale
__G____ *D.C. al Fine*
__C____ key signature
__D___ natural minor scale
__A____ decrescendo

Copyright © 2014 by Colorado State Music Teachers Association

Answers – T&S PRACTICE #2 (BASS CLEF)

3.

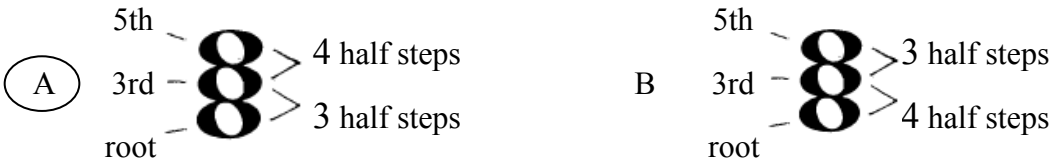

Which chord is the **minor** chord? Circle A or B. (3)

4. Match each tempo marking with its description. (A~D 4x4pts=16, order 3 no partial points, total 19)
Then write the tempo markings from slowest to fastest on the lines given.

__B____ Andante	A. medium tempo
__D____ Allegretto	B. walking speed
__A____ Moderato	C. at ease, slowly
__C____ Adagio	D. more lively than Moderato

__Adagio_____ __Andante_____ ___Moderato____ __Allegretto____
slowest ←----------→ fastest

5. Circle one correct answer in each parenthesis. (2x3pts=6)

Each major key and its relative minor key share the same (time key) signature. The first note of the minor key is the (5th 6th) note of the major key.

6. Circle the correct answer. (4x4pts=16)

a. 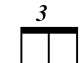 is equal to (, ,).

b. 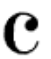 is same as (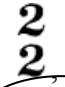 , 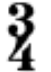 , 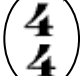).

c. 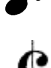 is equal to (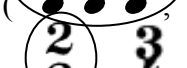 , 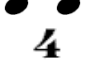 ,).

d. 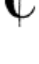 is same as (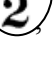 , 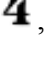 , 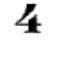).

Copyright © 2014 by Colorado State Music Teachers Association

Answers – T&S PRACTICE #2 (BASS CLEF)

CSMTA Achievement Day Name : _____ Teacher code: _____

Terms&Signs Level 4 Practice 2 Bass Clef   Score : _____ / 100

1. Match each Italian word with its correct meaning. (7x4pts=28)

__A____meno mosso	A. less motion
__D____dolce	B. little
__C____ simile	C. continue in a same manner
__G____ ottava (8va)	D. sweetly
__B____ poco	E. return to the original tempo
__F____ coda	F. ending
__E____ a tempo	G. play one octave higher or lower than written

2.

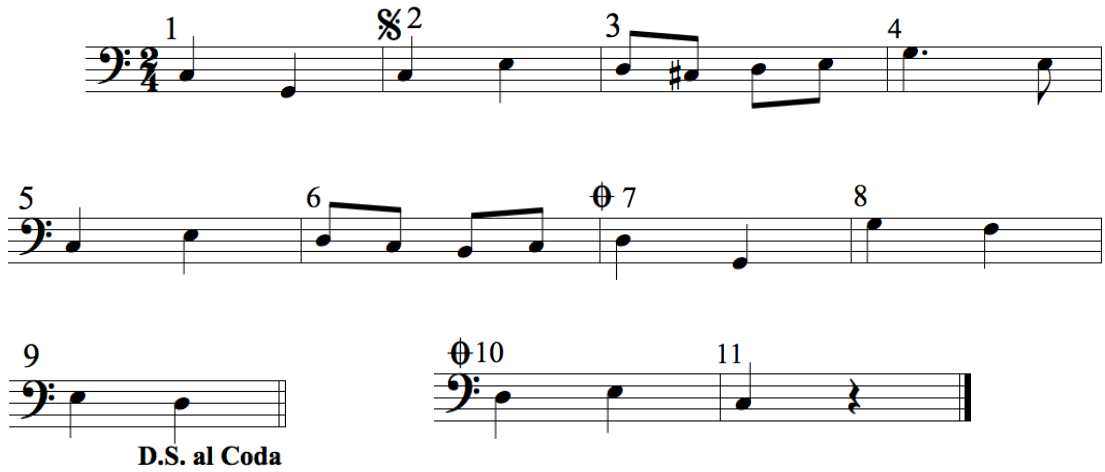

Write the measure numbers in the order in which they would be played in this piece. (4)

_1__ _2__ _3__ _4__ _5__ _6__ _7__ _8__ _9__ _2__ _3__

_4__ _5__ _6__ _10_ _11

3. Match each tempo marking with its description. (2x4pts=8)

__A____ Andantino	A. a modification of "Andante"
__B____ Vivace	B. quick, very lively

Copyright © 2014 by Colorado State Music Teachers Association

Answers – T&S PRACTICE #2 (BASS CLEF)

4. Match each term with its correct meaning, by writing the correct letter next to the term.(5x4pts=20)

A. Two part form (A-B)	__A___ binary
B. To write a new piece	__E___ imitation
C. A group of accidentals at the beginning of each system	__B___ compose
D. To play a composition in a different key	__D___ transpose
E. Restatement of a melody in different voices	__C___ key signature

5.

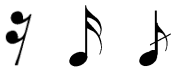

Draw the symbol and choose the meaning. (6x4pts=24)

	symbol	meaning
a. Sixteenth rest	_____	__C____
b. Grace note	_____	__B____
c. Sixteenth note	_____	__A____

Symbol choices

Meaning choices

A. four of these equal one quarter note

B. an ornament note that has little time value

C. four of these equal one quarter rest

6. Write the following tempo markings in the order of slowest to fastest. (4x4pts=16)

Adagio ***Vivace*** ***Allegro*** ***Moderato***

___Adagio____ __Moderato____ __Allegro_____ ___Vivace___

slowest ←----------→ fastest

Copyright © 2014 by Colorado State Music Teachers Association

Answers – T&S PRACTICE #2 (BASS CLEF)

CSMTA Achievement Day Name : _____ Teacher code: _____

Terms&Signs Level 5 Practice 2 Bass Clef Page 1 of 2 Score : _____ / 100

1. Match the meanings of the following Italian words. (11x4pts=44)

__C___ e	A. more
__H____ con	B. gradually faster
__I____ ***ppp*** (pianississimo)	C. and
__K____ ***fp*** (forte piano)	D. in a singing manner
__F____ maestoso	E. lively
__B____ accelerando	F. majestic, stately
__J____ un	G. marked, stressed
__D____ cantabile	H. with
__A____ più	I. very, very soft
__E____ vivo	J. a
__G____ marcato	K. loud followed by soft

2. Write the following tempo markings in the order of slowest to fastest. (5x4pts=20)

Presto ***Allegro*** ***Largo*** ***Andante*** ***Vivace***

_Largo_____ __Andante____ __Allegro_____ __Vivace_____ __Presto____

slowest ←----------→fastest

3. Draw a stem on every note. (4)

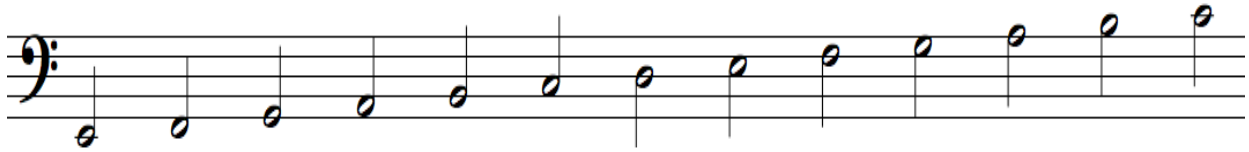

*When a note is on the middle line or higher, the stem goes down.

Copyright © 2014 by Colorado State Music Teachers Association

Answers – T&S PRACTICE #2 (BASS CLEF)

4. Match the following terms with definitions. (3x5pts=15)

__B____ improvise	A. each voice imitates the first voice
__C____ ternary	B. making up pieces as you play
__A____ canon	C. A-B-A form (three part form)

5. Choose the definition for each tempo marking. (3x4pts=12)

A. quick, very lively	__C____ Largo
B. very fast, rapid	__B____ Presto
C. very broad and slow	__A____ Vivace

6. What is the name of a form in two parts (A-B)? __binary (form)_____ (5)

Copyright © 2014 by Colorado State Music Teachers Association

Answers – T&S PRACTICE #2 (BASS CLEF)

CSMTA Achievement Day Name : _____ Teacher code: _____

Terms&Signs Level 6 Practice 2 Bass Clef   Score : _____ 100

1. Which musical example has the syncopation? Circle A or B. (4)

A. Minuet, WoO10, No.2 by Ludwig van Beethoven

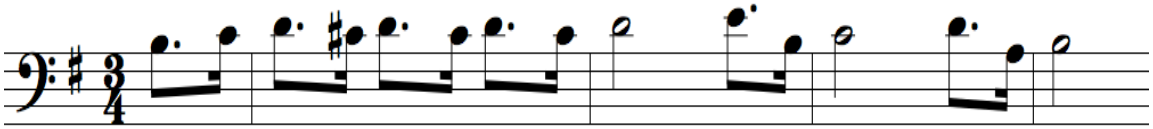

B. Allegro con brio from Symphony No.25, K183 by Wolfgang Amadeus Mozart

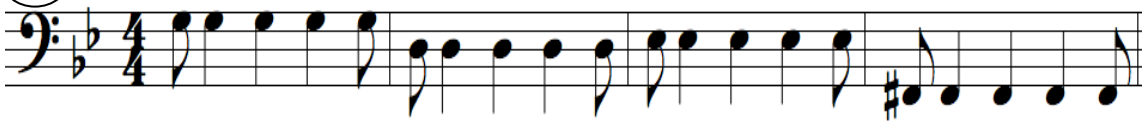

2. Match the meanings of the following words. (8x4pts=32)

__E____ con moto	A. follows, continue immediately
__G____ subito	B. played in a secretive, mysterious way
__F____ sempre	C. with vivacity
__C____ con brio	D. sudden emphasis, special stress
__B____ misterioso	E. with motion
__D____ ***sfz*** (sforzando)	F. always
__H____ con spirito	G. suddenly
__A____ segue	H. with spirit, spiritedly

3. Choose the correct description for each tempo marking. (4x4pts=16)

a. Larghetto __D____	A. slow, serious, solemn
b. Grave __A____	B. very fast, rapid
c. Presto __B____	C. a very slow tempo
d. Lento __C____	D. slightly faster than largo

Copyright © 2014 by Colorado State Music Teachers Association

Answers – T&S PRACTICE #2 (BASS CLEF)

4. Write this melody one octave lower. The first note is given. (2x3pts each m.=6)

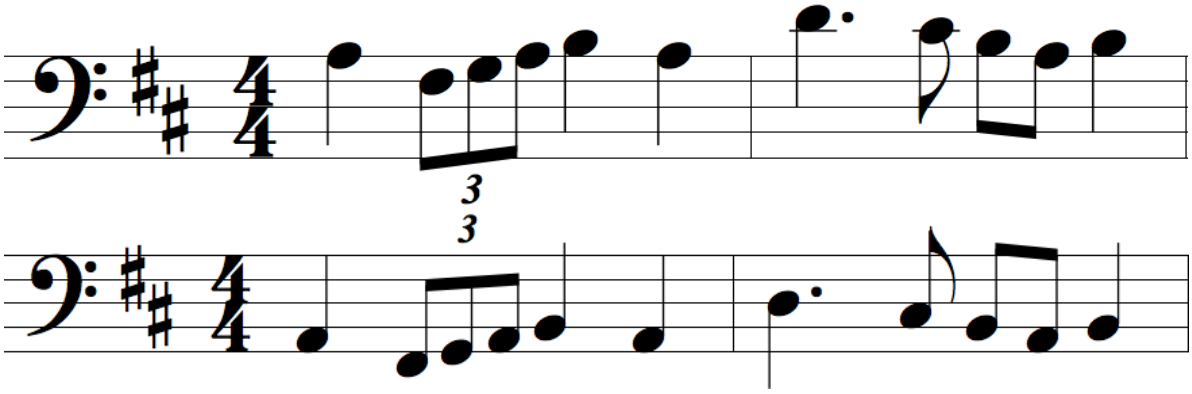

5. Write the missing names and Roman numerals. (7x3pts=21)

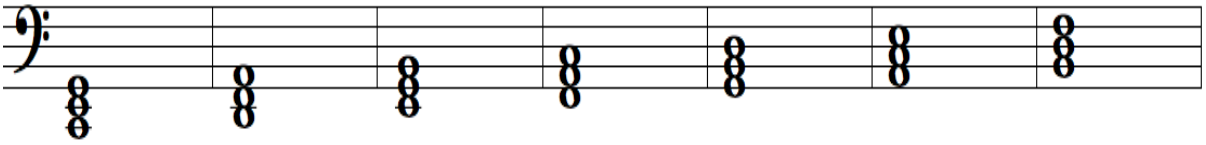

_tonic____	super tonic____	mediant	sub dominant_	dominant	sub mediant	leading tone_____
I	ii	__iii__	_IV____	__V____	_vi___	vii°

6. What is the structure of a rondo form? Choose one answer. __a___ (4)

a. A-B-A-C-A-B-A b. A-A-B-B c. A-B-A d. A-B-C-A-B-C

7. Circle one correct answer in each parenthesis. (2x4pts=8)

Each major key and its parallel minor key share the same

(tonic key signature). They have the (same different) key signature.

8. Choose the names for each symbol. (3x3pts=9)

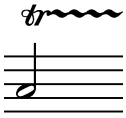

___A____

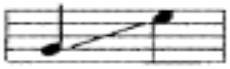

___B____

Choices: A. trill
B. glissando

Copyright © 2014 by Colorado State Music Teachers Association

Answers – T&S PRACTICE #2 (BASS CLEF)

CSMTA Achievement Day Name : _____ Teacher code: _____

Terms&Signs Level 7 Practice 2 Bass Clef Page 1 of 2 Score : _____ / 100

1. Identify the following scales. (2x3pts=6)
   Choose from: major scale, minor scale, whole tone scale, chromatic scale.
   Write the name on the blank.

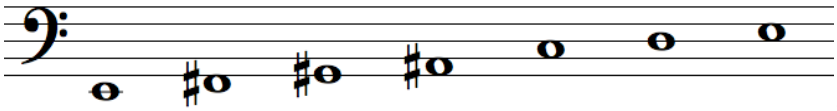

__whole tone scale_____

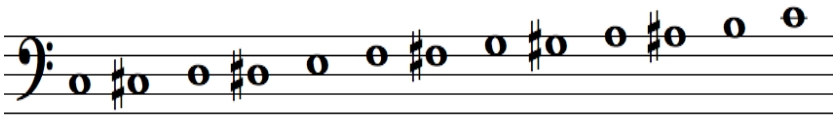

__chromatic scale_____

2.

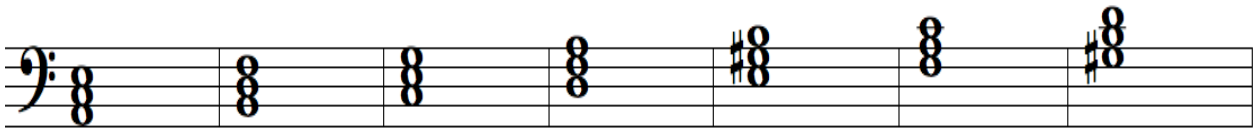

Write the name for the chord built on each scale degree (tonic, dominant, etc.). (12x3pts=36)
   Write the Roman numerals underneath.

tonic	super tonic	mediant	sub dominant	dominant	sub mediant	leading tone
i	ii°	III	iv	V	VI	vii°

3. Match the meanings of the following Italian words. (7x3pts=21)

__F____ tempo primo	A. animated, with spirit
___C___ molto	B. playfully, in a joking manner
___G___ rallentando	C. much, very
___E___ cantando	D. heavy, ponderous
___B___ scherzando	E. singing, smooth and flowing
___D___ pesante	F. return to the beginning tempo
___A___ animato	G. growing slower and slower

Copyright © 2014 by Colorado State Music Teachers Association

Answers – T&S PRACTICE #2 (BASS CLEF)

4.

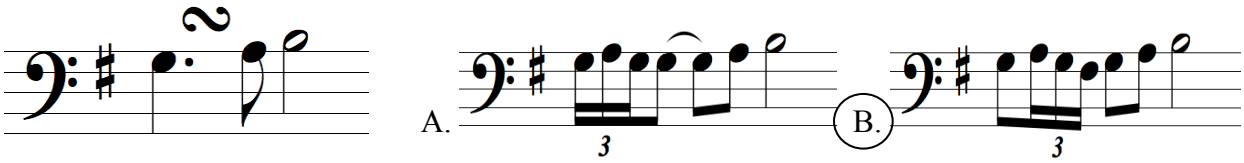

For the symbol below, circle the correct way of playing, A or B. (4)

5. Are these sets of notes enharmonically the same or not? (3x4pts=12)
Circle YES or NO for each set.

C sharp / D flat	F sharp / G flat	B flat / B sharp
YES NO	YES NO	YES NO

6.

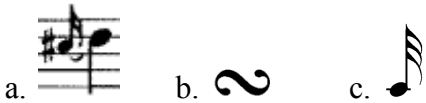

Choose the correct symbols for each term. (3x3pts=9)

Turn __b___ Appoggiatura __a___ 32nd note __c___Turn

7.

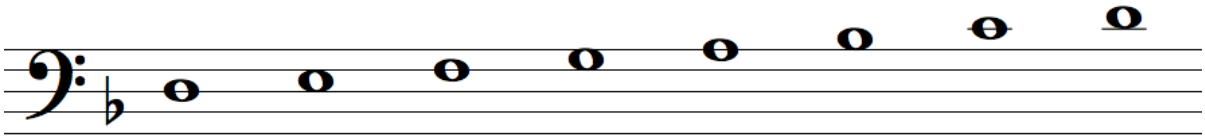

Write a "d natural minor scale," ascending only. (scale 3, pattern 3, total 6)
Write the whole and half step pattern of the natural minor scale.

Pattern _W__ _H__ _W__ _W__ _H__ _W__ _W__

8. How do you change a "natural minor scale" to a "harmonic minor scale"? (3)

Raise the 7th note by a half step.

9.

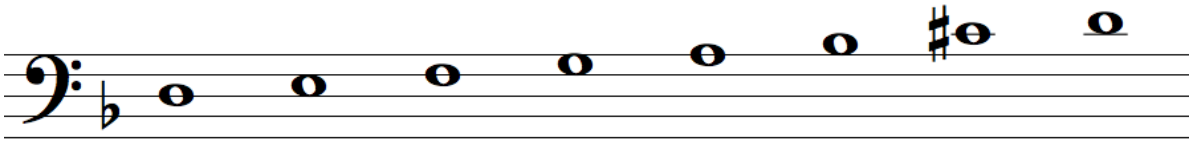

Change the "d natural minor scale" you drew in question 7 above to a "d harmonic minor scale." Use whole notes. (3)

Copyright © 2014 by Colorado State Music Teachers Association

Answers – T&S PRACTICE #2 (BASS CLEF)

CSMTA Achievement Day Name : _____ Teacher code: _____

Terms&Signs Level 8 Practice 2 Bass Clef   Score : _____ / 100

1. Choose the correct description for each type of triad. (4x4pts=16)

__D___ major triad(M)
__A___ minor triad(m)
__C___ diminished triad(°)
__B___ augmented triad(+)

A. a minor 3rd and a perfect 5th from the root
B. similar to a major triad, except the 5th note is raised by a half step
C. similar to a minor triad, except the 5th is lowered by a half step
D. a major 3rd and a perfect 5th from the root

2. Which of these two musical examples contains a "sequence"? Circle A or B. (3)

A.

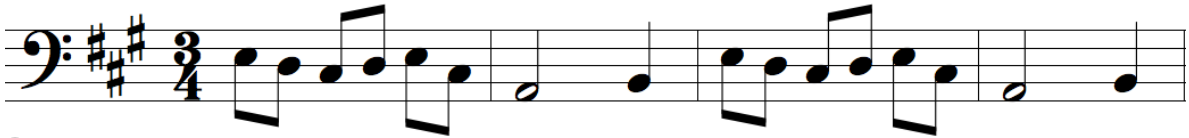

B.

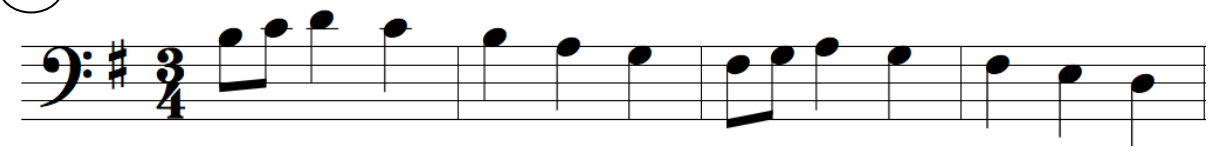

3. Write the missing Roman numerals. (8x3pts=24)

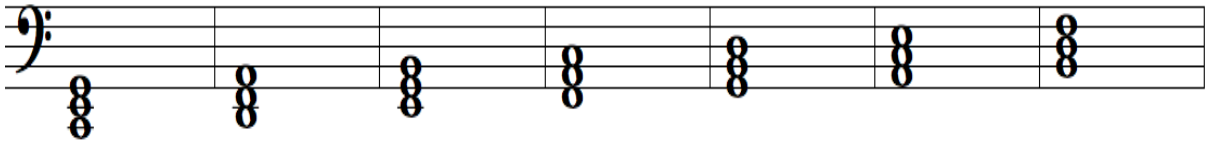

I ii _iii_ IV _V___ vi _vii°_

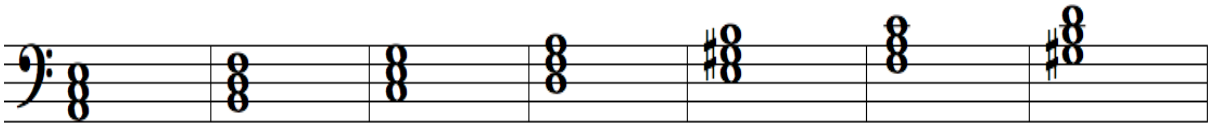

_i___ ii° _III__ _iv__ V _VI__ _vii°_

4. What are the three types of minor scales? (3x3pts=9)

___natural_____ ___harmonic_____ __melodic_____

Copyright © 2014 by Colorado State Music Teachers Association

Answers – T&S PRACTICE #2 (BASS CLEF)

5.

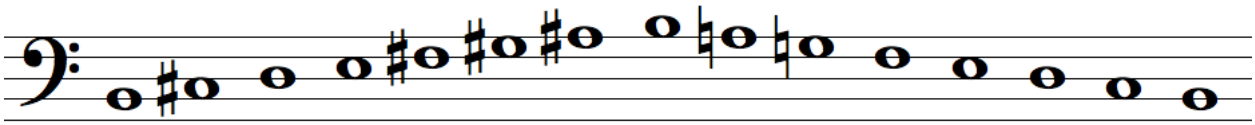

Write a "b melodic minor scale," ascending and descending. Use whole notes. (4)

6. Circle the correct answers within the parenthesis to complete the sentences. (4)

A melodic minor scale has an ascending and a descending portion. To make a natural minor scale into a melodic minor, raise the ([3rd and 4th], [6th and 7th]) notes by one half step when ascending, and lower those notes by one half step when descending.

7. What is the value of the following triplets? Choose the answers. (2x4pts=8)

a. 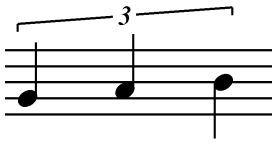

___A____

b. 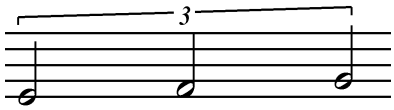

___B____

answer choices

A. these three notes equal one half note

B. these three notes equal one whole note

8. Match the meanings of the following Italian words. (8x4pts=32)

__B____ brilliante	A. light, airy
__D____ smorzando	B. brilliant, showy
__F____ semplice	C. with expression, expressively
__G____ grazioso	D. dying away
__A____ leggiero	E. with special emphasis
__C____ espressivo	F. simply
__H____ sostenuto	G. gracefully, elegantly
__E____ rinforzando	H. sustained, prolonged

Copyright © 2014 by Colorado State Music Teachers Association

Answers – T&S PRACTICE #2 (BASS CLEF)

CSMTA Achievement Day Name : _____ Teacher code: _____

Terms&Signs Level 9 Practice 2 Bass Clef   Score : _____ / 100

1. Match the meanings of the following Italian words. (9x3pts=27)

__F____ morendo	A. but
__D____ attacca	B. in an energetic manner, with energy
__C____ senza	C. without
__B____ energico	D. begin the next section without pause
__H____ non troppo	E. "robbed," elasticity of pulse
__E____ rubato	F. dying away
__I____ legatissimo	G. forcefully, with force
__G____ ***fz*** (forzando)	H. not too much
__A____ ma	I. very smoothly and evenly

2. Define "diatonic scale." (4)

____A scale with seven different notes._____

3. Which scale is a diatonic scale? Circle A or B. (4)

A.

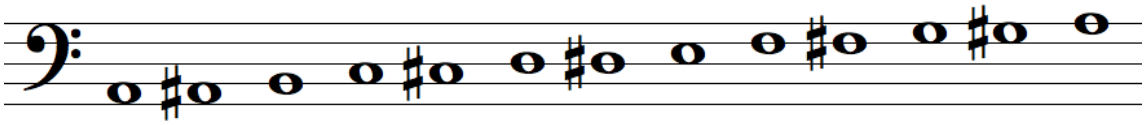

B.

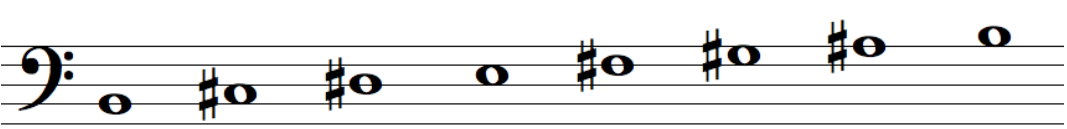

4.

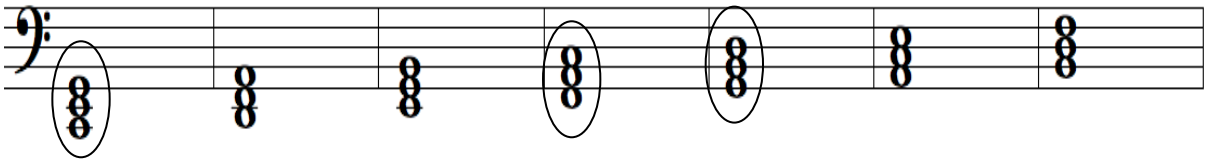

Below is a C major scale with triads in each scale degree. Circle all the primary chords. (4)

Copyright © 2014 by Colorado State Music Teachers Association

Answers – T&S PRACTICE #2 (BASS CLEF)

5. Write three names of meter type in the boxes marked with ◊. (11x3pts=33)
Write two names of beat type in the boxes marked with ►.
Choose the words from below.
And fill in the boxes A~F with the names that describe the combination of beat type and meter type.

Word choices : triple, simple, compound, duple, quadruple

Beat	Meter		
	2 beats per measure ◊ duple	3 beats per measure ◊ triple	4 beats per measure ◊ quadruple
divisible into 2 equal parts ► simple	A simple duple	B simple triple	C simple quadruple
divisible into 3 equal parts ► compound	D compound duple	E compound triple	F compound quadruple

6.

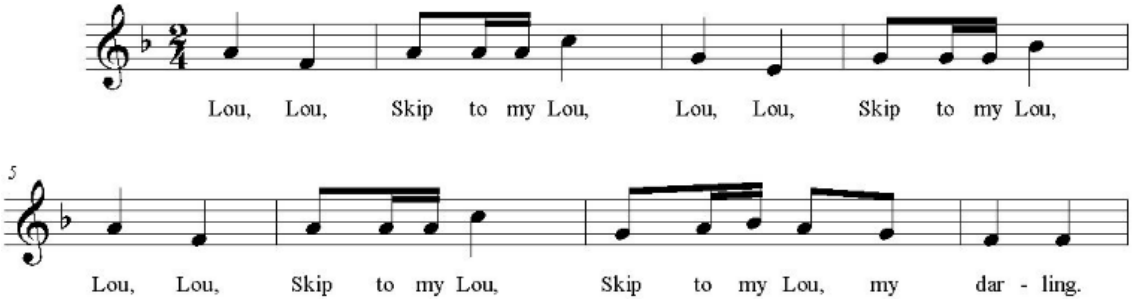

Identify the beat and meter types of the song below. (4)
Use the letters A~F in the boxes in question 1 above to answer.

Answer : __A_____

Copyright © 2014 by Colorado State Music Teachers Association

Answers – T&S PRACTICE #2 (BASS CLEF)

7. Match the following signs with their names and definitions. (4x3pts=12)

	name	definition
𝄫	__a____	__d_____
𝄪	__b____	__c_____

name choices

a. double flat

b. double sharp

definition choices

c. Raise a note by one whole step

d. Lower a note by one whole step

8.

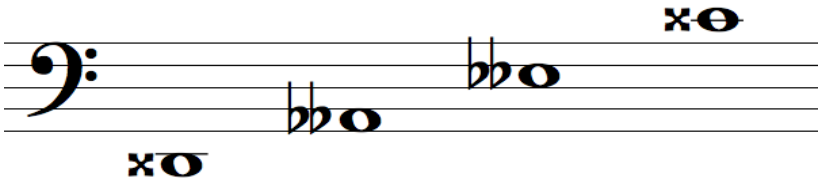

Give an enharmonic spelling for the following notes. (3x4pts=12)

Ex. E__ ___G___ __D____ __D____

Copyright © 2014 by Colorado State Music Teachers Association

Answers – T&S PRACTICE #2 (BASS CLEF)

CSMTA Achievement Day Name : _____ Teacher code: _____

Terms&Signs Level 10 Practice 2 Bass Clef   Score : _____ / 100

1. Match the meanings of the following Italian words. (10x3pts=30)

__F____ risoluto	A. playfully, merrily
__D____ agitato	B. growing slower
__G____ volante	C. with fire, passionately
__E____ L'istesso	D. agitated, excited
__I_____ ben (or bene)	E. the same
__H____ tranquillo	F. in a resolute, decided style
__C____ con fuoco	G. flying, light, swift
__B____ allargando	H. tranquilly, calmly, quietly
__A____ giocoso	I. well, good
__J____ stringendo	J. hastening, accelerating rapidly with a crescendo

2. What are the names of three parts or sections of a Sonata-Allegro form? (3x3pts=9)

___Exposition_____	__Development_____	__Recapitulation_____
first section	middle section	last section

3. Match each type of seventh chord to its definition. (5x4pts=20)

__A___ Minor 7th (m7)	A. minor triad + minor 7th
__B___ Diminished 7th (°7)	B. diminished triad + diminished 7th
__C___ Major 7th (M7)	C. major triad + major 7th
__E___ Half-diminished 7th (ø7)	D. major triad + minor 7th
__D___ Major-minor 7th (Mm7)	E. diminished triad + minor 7th

4. Define "cadence." (4)

An ending of a phrase, section, or movement._____

The chord progression that provides resolution to a phrase._____

Copyright © 2014 by Colorado State Music Teachers Association

Answers – T&S PRACTICE #2 (BASS CLEF)

5. Choose the correct answers. (4x4pts=16)

__A___ Authentic Cadence

__C___ Half cadence

__B___ Deceptive cadence

__D___ Plagal cadence

A. It sounds like an ending. V→I

B. It sounds unexpected. V→anything except I.
vi is most common.

C. It sounds like music is still continuing. I→V

D. It sounds like an ending. IV→I (Amen cadence)

6. Write the name for each modal scale. (7x3pts=21)

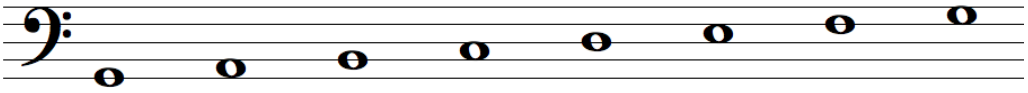

_Mixolydian ___

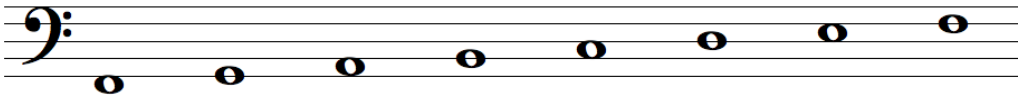

_Lydian _____

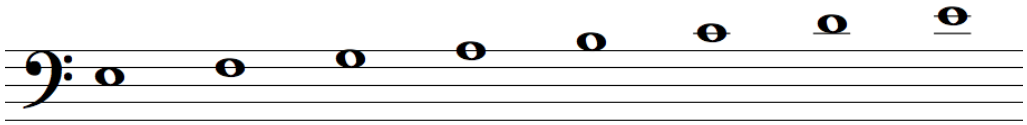

_Phrygian ____

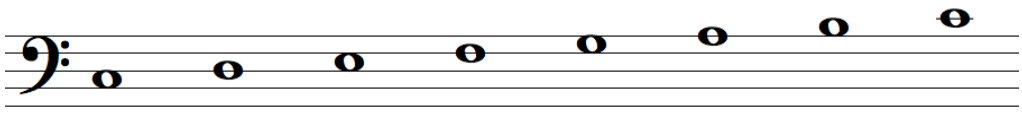

_Ionian _____

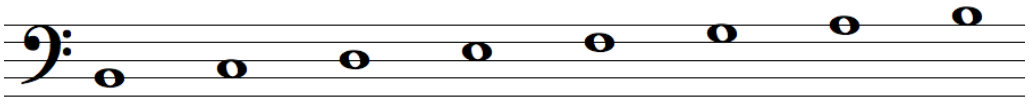

__Locrian ____

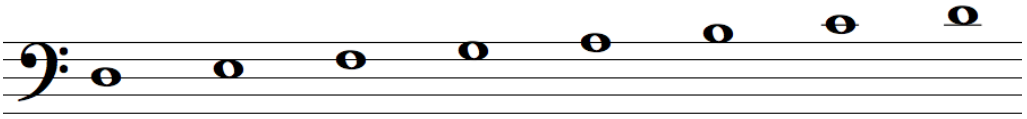

__Dorian _____

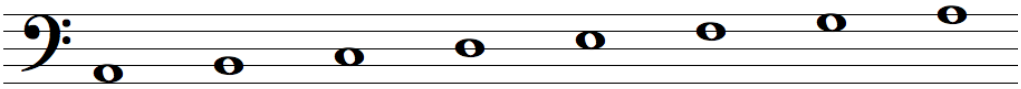

_Aeolian _____

Copyright © 2014 by Colorado State Music Teachers Association

Answers – T&S PRACTICE #2 (BASS CLEF)

CSMTA Achievement Day Name : _____ Teacher code: _____

Terms&Signs Level 11 Practice 2 Bass Clef   Score : _____ / 100

1. What does "counterpoint" ("contrapuntal") mean? (3)

   Two or more equally important lines sounding together._____

2. Which music example has more counterpoint? Circle A or B. (3)

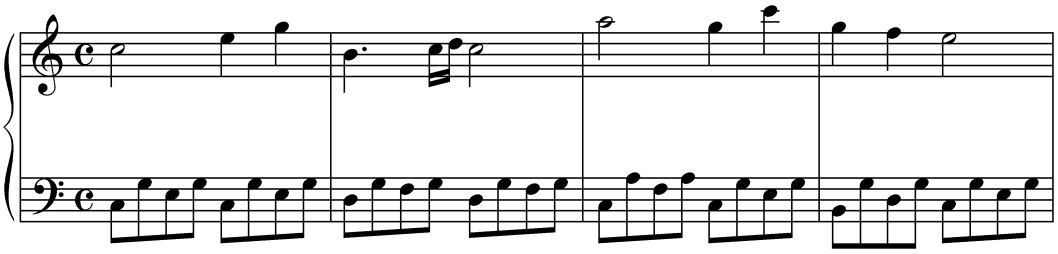

A.

Allegro from Sonata, KV545 by Wolfgang Amadeus Mozart

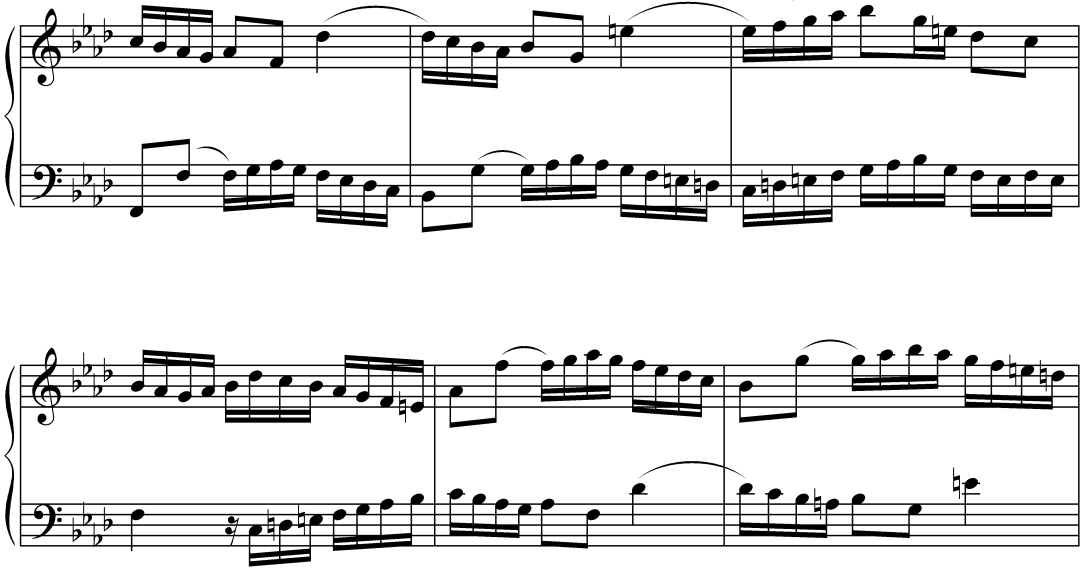

B.

Two Part Invention No.9, BWV780 by Johann Sebastian Bach

3. Define "modulation." (3)

   The shift (change) of tonal center that takes place within a section or movement (within a composition)._____

Copyright © 2014 by Colorado State Music Teachers Association

Answers – T&S PRACTICE #2 (BASS CLEF)

4.

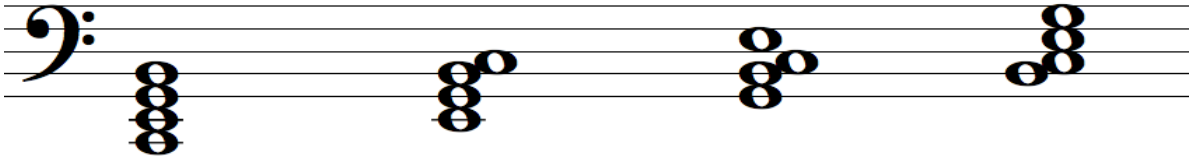

Write the figured bass symbols for the C major 7th chords and its inversions. (4x3pts=12)

root	1st inversion	2nd inversion	3rd inversion
	6	4	4
7	5	3	2

5.

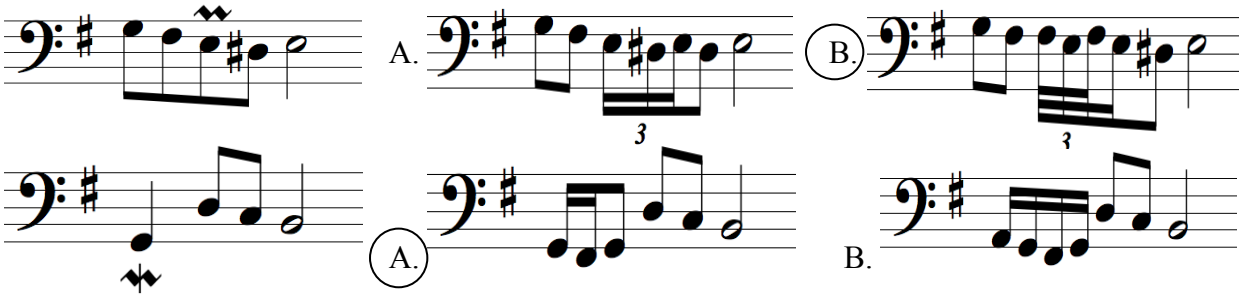

For each symbol, circle the correct way of playing, A or B. (2x3pts=6)

6. Do the following statements describe "modulation" or not? Circle YES or NO. (3x3pts=9)

   a. The first movement of a symphony is in C major. The second movement is in F major.--------- YES (NO)

   b. The first section of a sonata starts in D major, and ends in A major. --------- (YES) NO

   c. In the piece in ternary form, A section is in C major, and B section is in c minor. --------- YES (NO)

   *Changing major to minor is a change of mode, not key. The tonal center stays in C.

7. Explain "monophony" and "polyphony." (3)

Monophony is an unaccompanied single line or melody. Polyphony is two or more lines or melodies sounding simultaneously.

Copyright © 2014 by Colorado State Music Teachers Association

Answers – T&S PRACTICE #2 (BASS CLEF)

8. Match the meanings of the following words. (9x4pts=36)

___B____ tanto	A. very little
___E____ marziale	B. as much
___F____ il tema	C. exact, correct tempo
___D____ perdendosi	D. dying away
___I____ comodo	E. march-like
___H____ assai	F. the theme
___C____ tempo giusto	G. largely, broadly
___G____ largamente	H. very
___A____ pochissimo	I. comfortable

9. Fill in the blanks. (4x4pts=16)

The major-minor 7th chord is made of a major triad and a _minor _____ 7th.

The cadence with the progression of "I→V" is called a _half _____ cadence.

"Giocoso" means _____playfully _____ .

The modal scale played 'F-G-A-B-C-D-E-F' is called ____Lydian _____ .

10. Define "non-chord tone." (3)

The tone that doesn't belong to the chord._____

11.

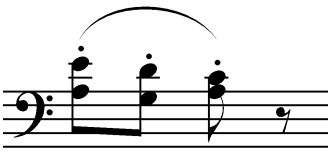

What is the term when notes have a slur AND staccato marks? (2x3pts=6)

___portato ____

How is it played? ___Play slightly detached within a slur._____

Copyright © 2014 by Colorado State Music Teachers Association

Answers – T&S PRACTICE #2 (BASS CLEF)

CSMTA Achievement Day Name : _____ Teacher code: _____

Terms&Signs Level 12 Practice 2 Bass Clef Page 1 of 2 Score : _____ 100

1. For the following French words, select the correct definition and write the letter on the line. (6x4pts=24)

___D___ peu a peu	A. and
___A___ et	B. very
___C___ mouvement (or Au Mouvt)	C. back to the original tempo (a tempo)
___B___ très	D. little by little
___F___ dans	E. without
___E___ sans	F. with

2.

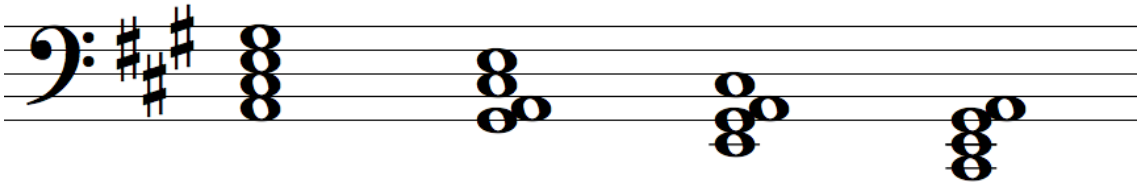

Write the inversion symbols for the 7th chords below. (3x4pts=12)

Ex. 7 4/2 4/3 6/5

3. For the following Italian words, select the correct definition and write the letter on the line. (4x4pts=16)

___A___ quasi	A. as if, nearly
___D___ affettuoso	B. an alternate version
___B___ ossia	C. then, thereafter
___C___ poi	D. with affection, very expressively

4.

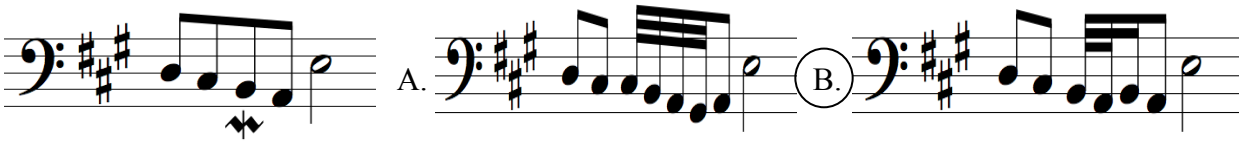

Circle A or B for the correct way of playing the mordent below. (4)

Copyright © 2014 by Colorado State Music Teachers Association

Answers – T&S PRACTICE #2 (BASS CLEF)

5. Select the correct definition for each type of modulation and write the letter on the line. (3x4pts=12)

__A___ Direct modulation

__C___ Monophonic modulation

__B___ Common chord modulation

A. A phrase ends in one key, and the next phrase starts in a different key.

B. A chord that is common to both keys is used.

C. A single line is used to connect the end of one key to the beginning of another.

6. What do the following German words mean? (2x4pts=8)

Dur ___major_____ Moll ___minor_____

7. For each non-chord tone, select the correct definition and write the letter on the line. (4x3pts=12)

__B___ suspension

__D___ appoggiatura

__A___ neighboring tone

__C___ passing tone

A. A tone that is approached by step and left by a step in opposite direction.

B. A chord tone that is suspended to the next chord, then goes down by a step.

C. A tone that is approached by step and left by a step in the same direction.

D. A tone that is approached by a leap and left by a step.

8. Are the following sentences true or false? Circle one. (3x4pts=12)

a. If the piece starts in G major and ends in e minor, a modulation has occurred. True False

b. "Largamente" means "growing slower." True False

c. Polyphony means single line without accompaniment. True False

Copyright © 2014 by Colorado State Music Teachers Association