Answers – T&S PRACTICE #1 (BASS CLEF)

CSMTA Achievement Day Name : _____ Teacher code: _____

Terms&Signs Prep Practice 1 Bass Clef Page 1 of 2 Score : _____ / 100

1. Circle the correct names. (7x4pts=28)

a. 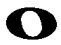 whole note half note

b. 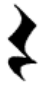 quarter rest quarter note

c. *p* forte piano

d. 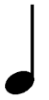 quarter note half note

e. *f* forte piano

f. 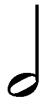 quarter note half note

g. 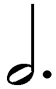 dotted quarter note dotted half note

2. What does *f* mean? Circle the correct answer. Loud Soft (4)

3.

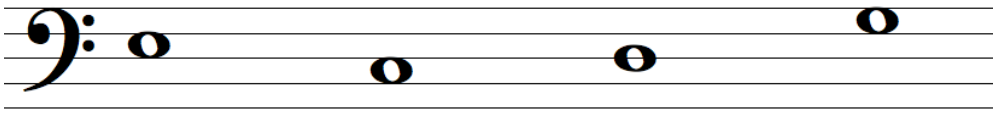

Name these notes. (4x5pts=20)

__E__ __C__ __D__ __G__

Copyright © 2014 by Colorado State Music Teachers Association

Answers – T&S PRACTICE #1 (BASS CLEF)

4. Fill in the blank. (2x4pts=8)

The staff has ___5___ lines and __4___ spaces.

5. Circle the correct answer. (8x5pts=40)

a. 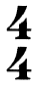 speed signature **(time signature)**

b. 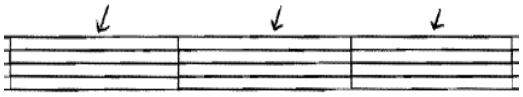 box **(measure)**

c. 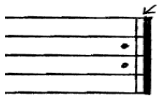 double bar line **(repeat sign)**

d. 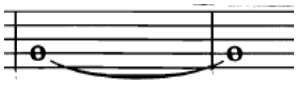 slur **(tie)**

e. 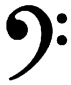 treble clef **(bass clef)**

f. 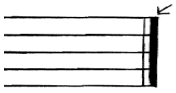 repeat sign **(double bar line)**

g. 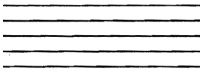 **(staff)** double bar

h. 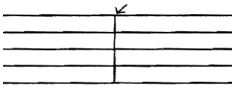 **(bar line)** double bar line

Copyright © 2014 by Colorado State Music Teachers Association

Answers – T&S PRACTICE #1 (BASS CLEF)

CSMTA Achievement Day Name : _____ Teacher code: _____

Terms&Signs Level 1 Practice 1 Bass Clef Page 1 of 2 Score : _____ / 100

1.

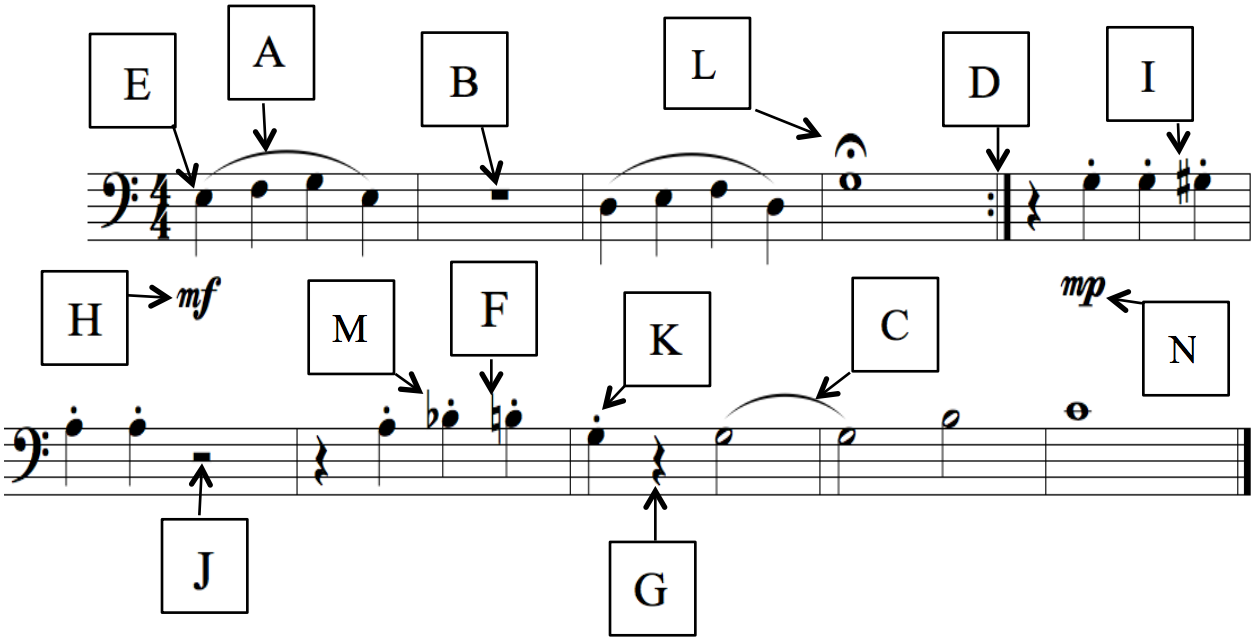

Write the correct letter to match the correct name to the symbol. (14x4pts=56)

A. Slur	F. Natural	K. Staccato
B. Whole rest	G. Quarter rest	L. Fermata
C. Tie	H. Mezzo forte	M. Flat
D. Repeat sign	I. Sharp	N. Mezzo piano
E. Quarter note	J. Half rest	

2. Match the meanings to the symbols. (6x4pts=24)

___D___	play detached	A. 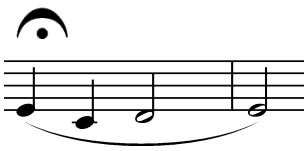
___C___	lower a half step	B.
___F___	moderately loud	C. ♭
___E___	raise a half step	D. 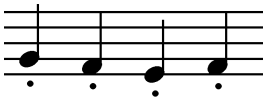
___B___	play smoothly connected	E. ♯
___A___	a pause, or hold	F. *mf*

Copyright © 2014 by Colorado State Music Teachers Association

Answers – T&S PRACTICE #1 (BASS CLEF)

3. Circle one answer in each parenthesis. (2x4pts=8)

   A half step is a distance from one key to the (nearest farthest) key on the keyboard.

   A whole step is (two three) half steps.

4. Write ***f*** ***mp*** ***p*** ***mf*** in the order of softest to loudest. (4x3pts=12)

   p *mp* *mf* *f*

   softest ←----------→loudest

Copyright © 2014 by Colorado State Music Teachers Association

Answers – T&S PRACTICE #1 (BASS CLEF)

CSMTA Achievement Day Name : _____ Teacher code: _____

Terms&Signs Level 2 Practice 1 Bass Clef Score : _____ / 100

1. Which of the two tempo markings below is faster? Circle one. (2)

Andante ***Allegro***

2. Match the terms with the definitions or symbols. (10x4pts=40)

__B____ phrase	A. a walking speed
__F____ Allegro	B. a musical sentence
__A____ Andante	C. distance between two notes
__G____ accidentals	D. 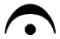
__I____ staccato	E. speed of music
__H____ dynamic signs	F. lively and quickly
__E____ tempo	G. 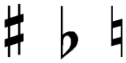
__C____ interval	H. they indicate the volume of music
__J____ legato	I. 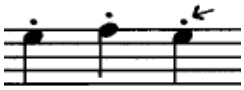
__D____ fermata	J. play smoothly connected

3. Draw a bass clef. (2)

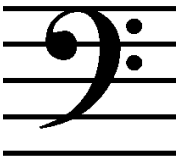 ←Correct - Two dots catch F line.

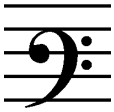 ← Not correct.

Copyright © 2014 by Colorado State Music Teachers Association

Answers – T&S PRACTICE #1 (BASS CLEF)

4. For each sign and symbol, choose the correct name from below. (8x4pts=32)

a. 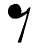 __A___

d. *rit.* __H____

g. 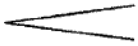 __B____

b. *pp* _D____

e. > or ^ __C____

h. __G___

c. *ff* __E___

f. 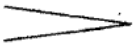 __F___

A. eighth rest
B. crescendo
C. accent
D. pianissimo
E. fortissimo
F. diminuendo
G. tenuto
H. ritardando

5. For each sign and symbol, choose the correct meaning from below. (8x3pts=24)

a. 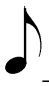 __A___

d. *rit.* __C____

g. 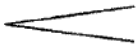 __G___

b. 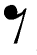 __E___

e. > or ^ __B____

h. __H__

c. *ff* __F___

f. 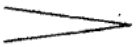 __D____

A. half of a quarter note
B. stress, or play louder
C. gradually slow down
D. gradually softer
E. half of a quarter rest
F. very loud
G. gradually louder
H. hold for full value

Copyright © 2014 by Colorado State Music Teachers Association

Answers – T&S PRACTICE #1 (BASS CLEF)

CSMTA Achievement Day Name : _____ Teacher code: _____

Terms&Signs Level 3 Practice 1 Bass Clef Page 1 of 2 Score : _____ / 100

1. Circle the correct answer. (4x4pts=16)

   a. 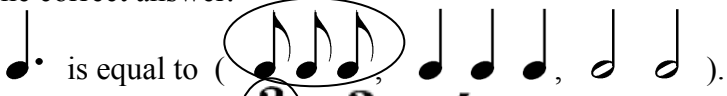 is equal to (♪♪♪, ♩♩♩, 𝅗𝅥𝅗𝅥).

   b. 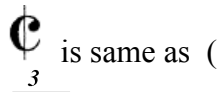 is same as (2/2, 3/4, 4/4).

   c. 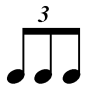 is equal to (♪, ♩, 𝅗𝅥).

   d. 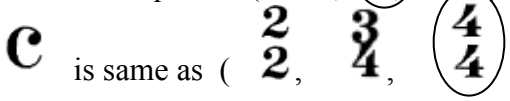 is same as (2/2, 3/4, 4/4).

2. Match the terms with their definitions. (8x4pts=32)

   A. A group of accidentals at the beginning of each system
   B. A scale with a pattern of 'whole-half-whole-whole-half-whole-whole'
   C. A scale with 5 notes
   D. Return to the beginning, and end at *Fine*
   E. Gradually softer
   F. Musical sentence
   G. Play one octave higher or lower than written
   H. A scale with a pattern of 'whole-whole-half-whole-whole-whole-half'

   __F___ phrase
   __C___ pentascale
   __D___ *D.C. al Fine*
   __B___ natural minor scale
   __A___ key signature
   __E___ decrescendo
   __H___ major scale
   __G____ 8 *va*

3. Circle one correct answer in each parenthesis. (2x3pts=6)

   Each major key and its relative minor key share the same (time key) signature. The first note of the minor key is the (5th 6th) note of the major key.

Copyright © 2014 by Colorado State Music Teachers Association

Answers – T&S PRACTICE #1 (BASS CLEF)

4. Match the signs with their names. (6x4pts=24)

__D____ 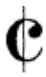

___F___ 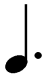

___C___ 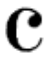

__A____ 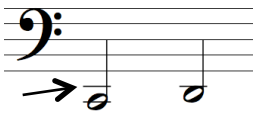

__B____ 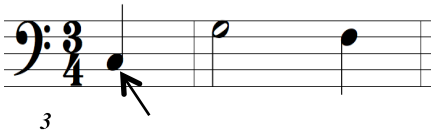

___E___ 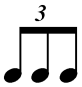

A. ledger line
B. upbeat
C. common time
D. cut time (Alla breve)
E. triplet
F. dotted quarter note

5. Match each tempo marking with its description. (A~D 4x4pts=16, order 3 no partial points, total 19)
Then write the tempo markings from slowest to fastest on the lines given.

__D____ Moderato
__A____ Allegretto
__B____ Andante
__C____ Adagio

A. more lively than Moderato
B. walking speed
C. at ease, slowly
D. medium tempo

__Adagio_____ __Andante_____ ___Moderato____ __Allegretto__
slowest ←----------→ fastest

6. Which chord is the **major** chord? Circle A or B. (3)

A 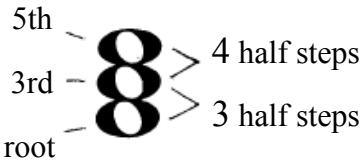

B 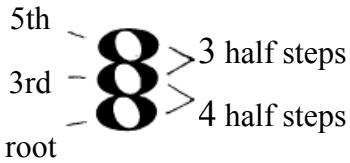

Copyright © 2014 by Colorado State Music Teachers Association

Answers – T&S PRACTICE #1 (BASS CLEF)

CSMTA Achievement Day Name : _____ Teacher code: _____

Terms&Signs Level 4 Practice 1 Bass Clef Page 1 of 2 Score : _____ / 100

1.

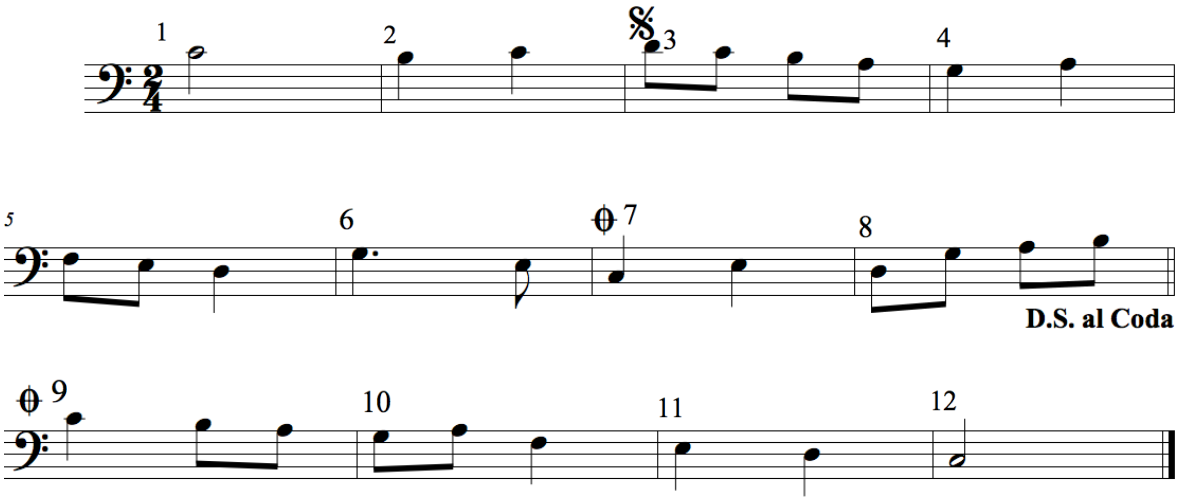

Write the measure numbers in the order in which they would be played in this piece. (4)

_1__ _2__ _3__ _4__ _5__ _6__ _7__ _8__ _3__ _4__ _5__

_6__ _9__ _10_ _11_ _12_

2. Match each term with its correct meaning, by writing the correct letter next to the term.(5x4pts=20)

A. A group of accidentals at the beginning of each system	__D___ transpose
B. To write a new piece	__C___ imitation
C. Restatement of a melody in different voices	__B___ compose
D. To play a composition in a different key	__E___ binary
E. Two part form (A-B)	__A___ key signature

3. Match each tempo marking with its description. (2x4pts=8)

__B____ Andantino	A. quick, very lively
__A____ Vivace	B. a modification of "Andante"

Copyright © 2014 by Colorado State Music Teachers Association

Answers – T&S PRACTICE #1 (BASS CLEF)

4.

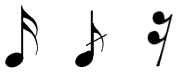

Draw the symbol and choose the meaning. (6x4pts=24)

	symbol	meaning
a. Sixteenth note	____	__A____
b. Sixteenth rest	____	__C____
c. Grace note	____	__B____

Symbol choices

Meaning choices

A. four of these equal one quarter note

B. an ornament note that has little time value

C. four of these equal one quarter rest

5. Match each Italian word with its correct meaning. (7x4pts=28)

__A____a tempo	A. return to the original tempo
__D____dolce	B. little
__E____ simile	C. less motion
__F____ ottava (8va)	D. sweetly
__C____ meno mosso	E. continue in a same manner
__G____ coda	F. play one octave higher or lower than written
__B____ poco	G. ending

6. Write the following tempo markings in the order of slowest to fastest. (4x4pts=16)

Vivace ***Allegro*** ***Moderato*** ***Adagio***

__Adagio_____ __Moderato_____ __Allegro____ ___Vivace_____

slowest ←----------→ fastest

Copyright © 2014 by Colorado State Music Teachers Association

Answers – T&S PRACTICE #1 (BASS CLEF)

CSMTA Achievement Day Name : _____ Teacher code: _____

Terms&Signs Level 5 Practice 1 Bass Clef Page 1 of 2 Score : _____ / 100

1. Write the following tempo markings in the order of slowest to fastest. (5x4pts=20)

Allegro ***Presto*** ***Andante*** ***Vivace*** ***Largo***

__Largo___ ___Andante___ ___Allegro_____ ___Vivace_____ __Presto_____

slowest ←----------→fastest

2. Match the following terms with definitions. (3x5pts=15)

__A____ ternary — A. A-B-A form (three part form)

__B____ improvise — B. making up pieces as you play

__C____ canon — C. each voice imitates the first voice

3.

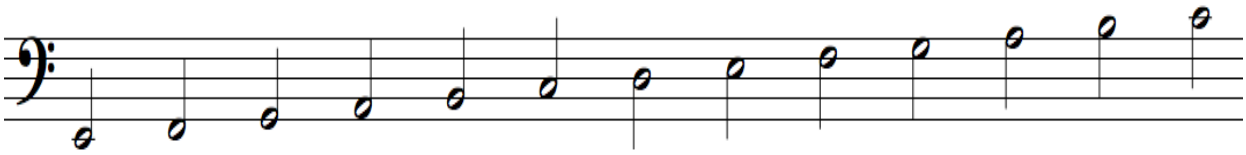

Draw a stem on every note. (4)

*When a note is on the middle line or higher, the stem goes down.

4. Choose the definition for each tempo marking. (3x4pts=12)

A. very fast, rapid — __B____ Vivace

B. quick, very lively — __A____ Presto

C. very broad and slow — __C____ Largo

5. What is the name of a form in two parts (A-B)? __Binary (form)_____ (5)

Copyright © 2014 by Colorado State Music Teachers Association

Answers – T&S PRACTICE #1 (BASS CLEF)

6. Match the meanings of the following Italian words. (11x4pts=44)

__C____ e	A. a
__H____ con	B. marked, stressed
__G____ poco a poco	C. and
__E____ ***fp*** (forte piano)	D. lively
__B____ marcato	E. loud followed by soft
__J____ accelerando	F. majestic, stately
__A____ un	G. little by little
__K____ cantabile	H. with
__D____ vivo	I. more
__F____ maestoso	J. gradually faster
__I____ più	K. in a singing manner

Copyright © 2014 by Colorado State Music Teachers Association

Answers – T&S PRACTICE #1 (BASS CLEF)

CSMTA Achievement Day Name : _____ Teacher code: _____

Terms&Signs Level 6 Practice 1 Bass Clef Page 1 of 2 Score : _____ 100

1.

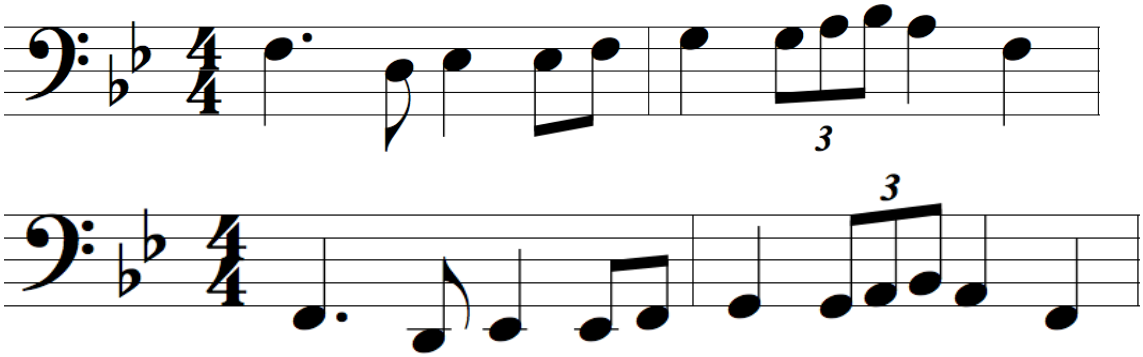

Write this melody one octave lower. The first note is given. (2x3pts each m.=6)

2. Match the meanings of the following words. (8x4pts=32)

__C____	con brio	A. always
__B____	subito	B. suddenly
__A____	sempre	C. with vivacity
__F____	segue	D. sudden emphasis, special stress
__E____	con moto	E. with motion
__D____	***sfz*** (sforzando)	F. follows, continue immediately
__H____	con spirito	G. played in a secretive, mysterious way
__G____	misterioso	H. with spirit, spiritedly

3.

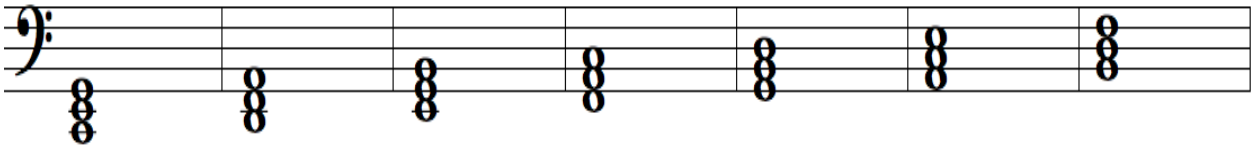

Write the missing names and Roman numerals. (7x3pts=21)

tonic	super _tonic___	mediant	sub dominant	_dominant__	sub mediant	leading __tone____
I	_ii___	__iii___	__IV___	__V____	vi	vii°

Copyright © 2014 by Colorado State Music Teachers Association

Answers – T&S PRACTICE #1 (BASS CLEF)

4. What is the structure of a rondo form? Choose one answer. __c___ (4)

   a. A-B-A b. A-A-B-B (c.) A-B-A-C-A-B-A d. A-B-C-A-B-C

5. Choose the correct description for each tempo marking. (4x4pts=16)

a. Presto __B____	A. a very slow tempo
b. Grave __C____	B. very fast, rapid
c. Lento __A____	C. slow, serious, solemn
d. Larghetto __D____	D. slightly faster than largo

6. Choose the names for each symbol. (3x3pts=9)

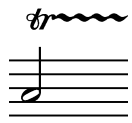

__B_____

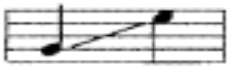

__A_____

Choices: A. glissando
B. trill

7. Which musical example has the syncopation? Circle A or B. (4)

(A.) No.19 from *First Term At The Piano* by Béla Bartók

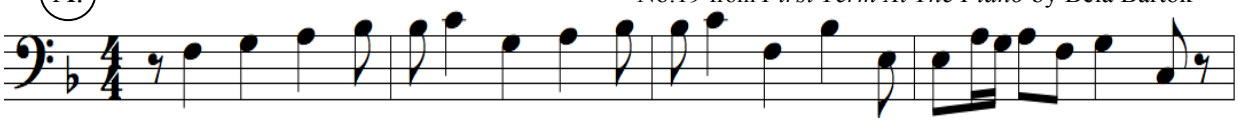

B. Eine Kleine Nachtmusik, K525 by Wolfgang Amadeus Mozart

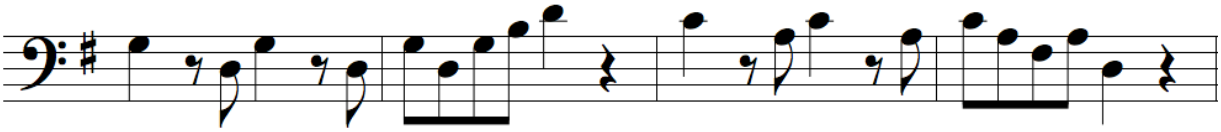

8. Circle one correct answer in each parenthesis. (2x4pts=8)

Each major key and its parallel minor key share the same
((tonic) key signature). They have the (same (different)) key signature.

Copyright © 2014 by Colorado State Music Teachers Association

Answers – T&S PRACTICE #1 (BASS CLEF)

CSMTA Achievement Day Name : _____ Teacher code: _____

Terms&Signs Level 7 Practice 1 Bass Clef   Score : _____ 100

1. Identify the following scales. (2x3pts=6)
   Choose from: major scale, minor scale, whole tone scale, chromatic scale.
   Write the name on the blank.

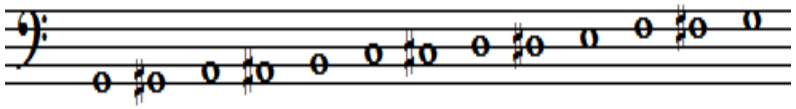

__Chromatic scale_____

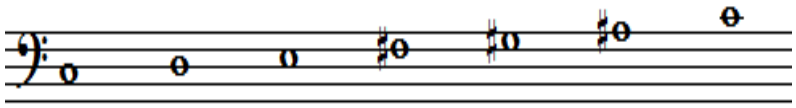

__Whole tone scale_____

2.

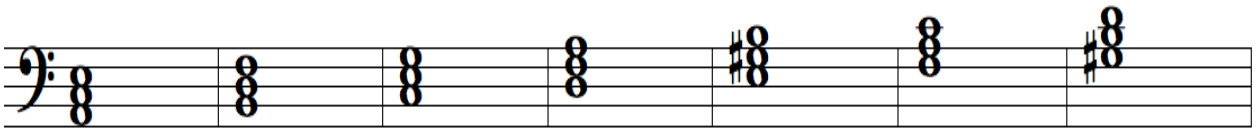

Write the name for the chord built on each scale degree (tonic, dominant, etc.). (12x3pts=36)
   Write the Roman numerals underneath.

_tonic_____	super _tonic____	_mediant__	sub _dominant_	_dominant__	sub _mediant__	leading _tone_____
__i___	ii°	_III__	_iv___	__V___	_VI___	vii°

3. Match the meanings of the following Italian words. (7x3pts=21)

__G____rallentando	A. in the style of a march
__A____ alla marcia	B. playfully, in a joking manner
__F____ animato	C. return to the beginning tempo
__E____ cantando	D. heavy, ponderous
__B____ scherzando	E. singing, smooth and flowing
__C____ tempo primo	F. animated, with spirit
__D____ pesante	G. growing slower and slower

Copyright © 2014 by Colorado State Music Teachers Association

Answers – T&S PRACTICE #1 (BASS CLEF)

4.

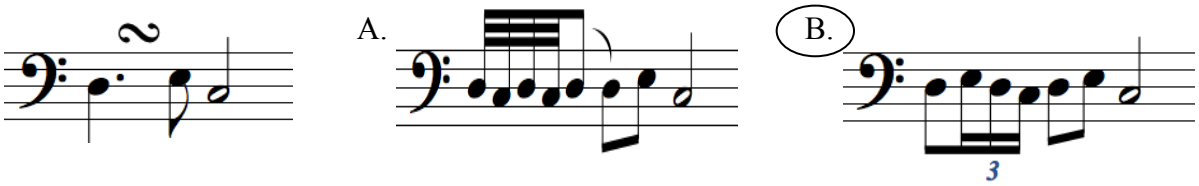

For the symbol below, circle the correct way of playing, A or B. (4)

5. Are these sets of notes enharmonically the same or not? (3x4pts=12)
Circle YES or NO for each set.

C sharp / C flat	A sharp / A flat	E flat / D sharp
YES (NO)	YES (NO)	(YES) NO

6. Choose the correct symbols for each term. (3x3pts=9)

Appoggiatura __c___ Turn __b___ 32nd note __a___

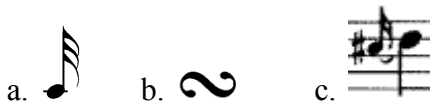

7.

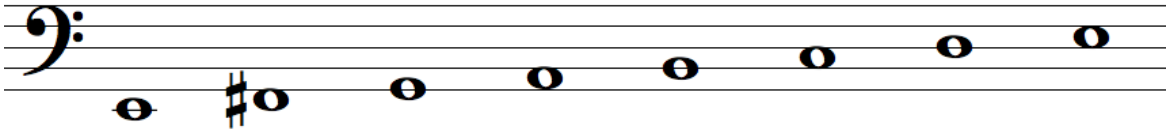

Write a "e natural minor scale," ascending only. (scale 3, pattern 3, total 6)
Write the whole and half step pattern of the natural minor scale.

Pattern _W___ _H___ _W___ _W___ _H___ _W___ _W___

8. How do you change a "natural minor scale" to a "harmonic minor scale"? (3)

Raise the 7th note by a half step.

9.

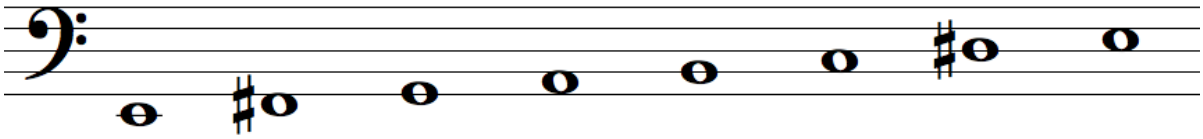

Change the "e natural minor scale" you drew in question 7 above to a "e harmonic minor scale." Use whole notes. (3)

Copyright © 2014 by Colorado State Music Teachers Association

Answers – T&S PRACTICE #1 (BASS CLEF)

CSMTA Achievement Day Name : _____ Teacher code: _____

Terms&Signs Level 8 Practice 1 Bass Clef Page 1 of 2 Score : _____ / 100

1. What are the three types of minor scales? (3x3pts=9)

___natural_____ ___harmonic_____ __melodic_____

2.

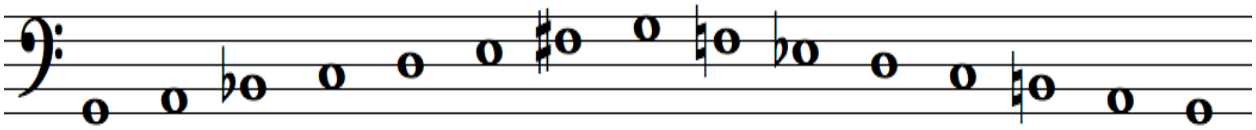

Write a "g melodic minor scale," ascending and descending. Use whole notes. (4)

3. Which of these two musical examples contains a "sequence"? Circle A or B. (3)

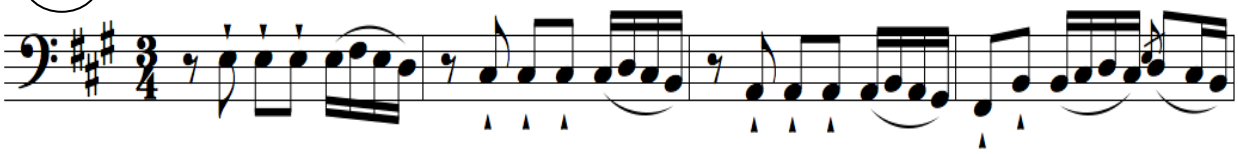

A.

Andante from Sonata, Hob XVI:19 by Joseph Haydn

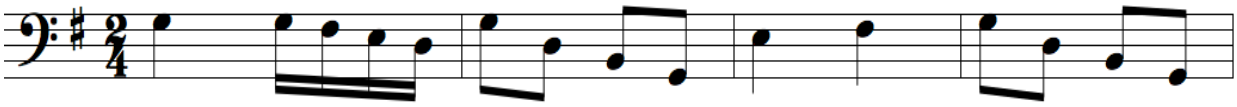

B.

Contredanse, K.15e by Wolfgang Amadeus Mozart

4. Write the missing Roman numerals. (8x3pts=24)

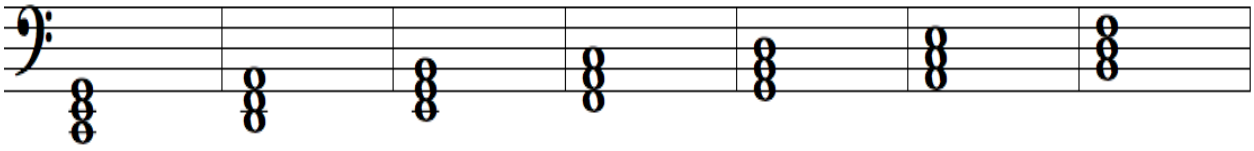

I __ii_ iii _IV__ V vi _vii°_

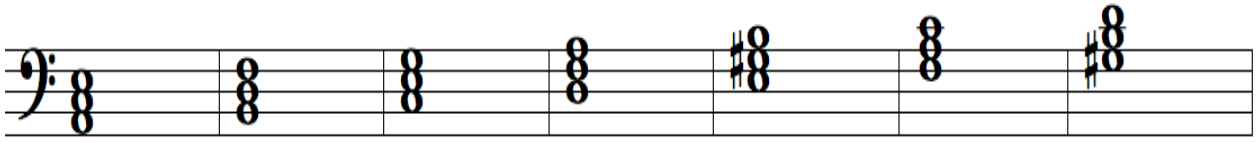

i _ii°__ _III__ iv __V___ __VI__ __vii°

Copyright © 2014 by Colorado State Music Teachers Association

Answers – T&S PRACTICE #1 (BASS CLEF)

5. Circle the correct answers within the parenthesis to complete the sentences. (4)

A melodic minor scale has an ascending and a descending portion. To make a natural minor scale into a melodic minor, raise the ([3rd and 4th], [6th and 7th]) notes by one half step when ascending, and lower those notes by one half step when descending.

6. Match the meanings of the following Italian words. (8x4pts=32)

__F____ espressivo	A. sustained, prolonged
__G____ leggiero	B. with special emphasis
__C____ semplice	C. simply
__B____ rinforzando	D. dying away
__H____ grazioso	E. brilliant, showy
__E____ brilliante	F. with expression, expressively
__A____ sostenuto	G. light, airy
__D____ smorzando	H. gracefully, elegantly

7. What is the value of the following triplets? Choose the answers. (2x4pts=8)

a. 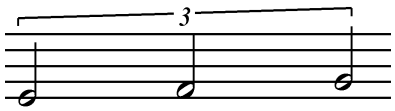

__A____

b. 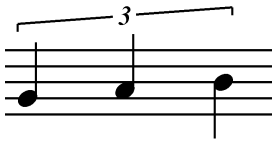

__B____

answer choices

A. these three notes equal one whole note

B. these three notes equal one half note

8. Choose the correct description for each type of triad. (4x4pts=16)

_C____ diminished triad(°)	A. a major 3rd and a perfect 5th from the root
_B____ minor triad(m)	B. a minor 3rd and a perfect 5th from the root
_A____ major triad(M)	C. similar to a minor triad, except the 5th is lowered by a half step
_D____ augmented triad(+)	D. similar to a major triad, except the 5th note is raised by a half step

Copyright © 2014 by Colorado State Music Teachers Association

Answers – T&S PRACTICE #1 (BASS CLEF)

CSMTA Achievement Day Name : _____ Teacher code: _____

Terms&Signs Level 9 Practice 1 Bass Clef   Score : _____ / 100

1. Write three names of meter type in the boxes marked with ◊. (11x3pts=33)
   Write two names of beat type in the boxes marked with ►.
   Choose the words from below.
   And fill in the boxes A~F with the names that describe the combination of beat type and meter type.

   Word choices : triple, simple, compound, duple, quadruple

Beat	Meter		
	2 beats per measure ◊ duple	3 beats per measure ◊ triple	4 beats per measure ◊ quadruple
divisible into 2 equal parts ► simple	A simple duple	B simple triple	C simple quadruple
divisible into 3 equal parts ► compound	D compound duple	E compound triple	F compound quadruple

2.

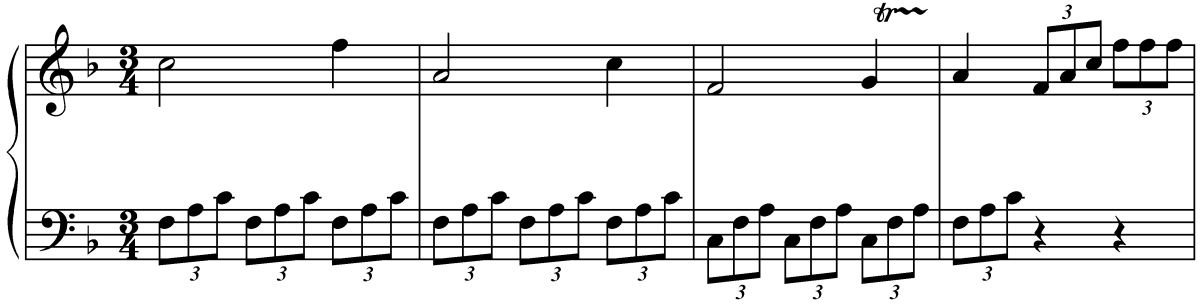

Identify the beat and meter types of the song below. (4)
   Use the letters A~F in the boxes in question 1 above to answer.

Andante from Sonatina, Op.36, No.1 by Muzio Clementi

Answer : ___B____

Copyright © 2014 by Colorado State Music Teachers Association

Answers – T&S PRACTICE #1 (BASS CLEF)

3. Define "diatonic scale." (4)

   A scale with seven different notes.

4. Which scale is a diatonic scale? Circle A or B. (4)

A.

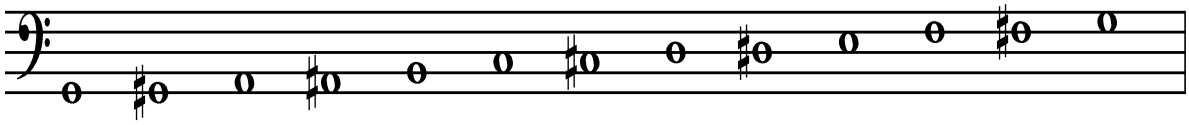

B.

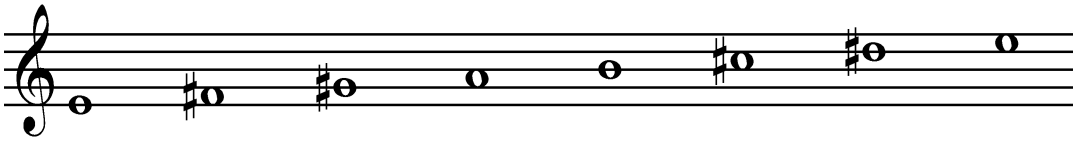

5. Match the following signs with their names and definitions. (4x3pts=12)

	name	definition
𝄫	b	c
𝄪	a	d

name choices

a. double sharp

b. double flat

definition choices

c. Lower a note by one whole step

d. Raise a note by one whole step

6.

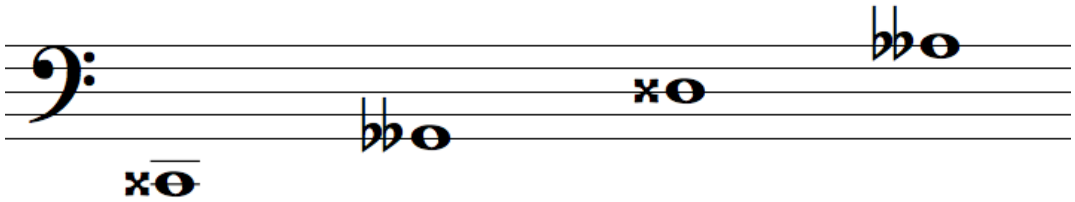

Give an enharmonic spelling for the following notes. (3x4pts=12)

Ex. D F E G

7.

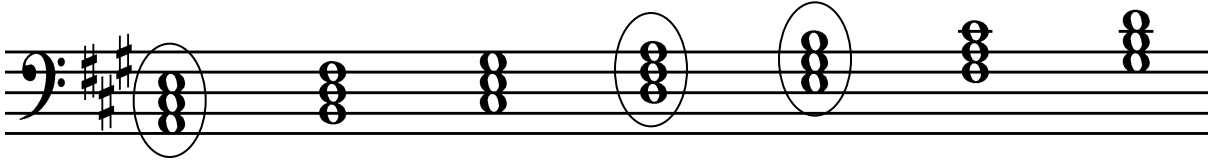

Below is a A major scale with triads in each scale degree. Circle all the primary chords. (4)

Copyright © 2014 by Colorado State Music Teachers Association

Answers – T&S PRACTICE #1 (BASS CLEF)

8. Match the meanings of the following Italian words. (9x3pts=27)

___H___ non troppo	A. growing softer and slower, decreasing
___D___ attacca	B. in an energetic manner, with energy
___E___ rubato	C. without
___B___energico	D. begin the next section without pause
___G___***fz*** (forzando)	E. "robbed," elasticity of pulse
___C___senza	F. but
___I___ legatissimo	G. forcefully, with force
___A___calando	H. not too much
___F___ ma	I. very smoothly and evenly

Copyright © 2014 by Colorado State Music Teachers Association

Answers – T&S PRACTICE #1 (BASS CLEF)

CSMTA Achievement Day Name : _____ Teacher code: _____

Terms&Signs Level 10 Practice 1 Bass Clef   Score : _____ / 100

1. Choose the correct answers. (4x4pts=16)

__A__ Plagal cadence

__D__ Authentic Cadence

__B__ Deceptive cadence

__C__ Half cadence

A. It sounds like an ending. IV→I (Amen cadence)

B. It sounds unexpected. V→anything except I.
vi is most common.

C. It sounds like music is still continuing. I→V

D. It sounds like an ending. V→I

2. Write the name for each modal scale. (7x3pts=21)

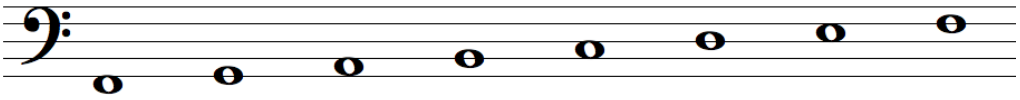

__Lydian_____

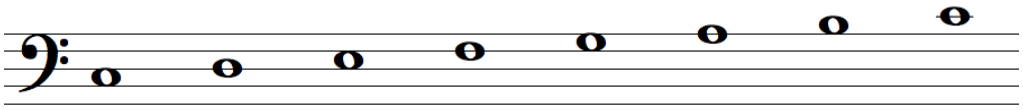

__Ionian_____

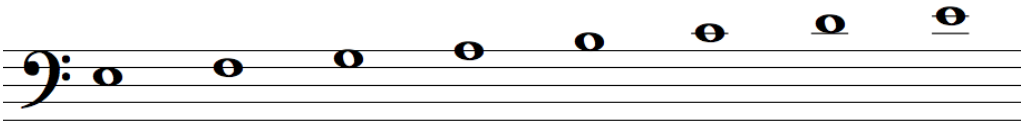

__Phrygian____

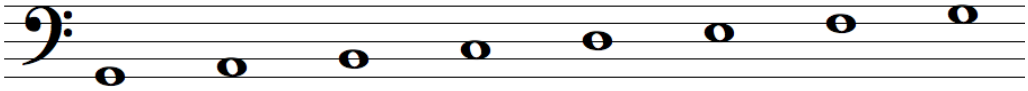

__Mixolydian__

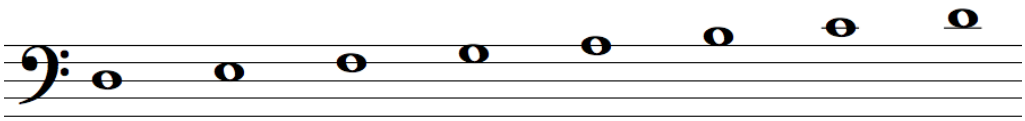

__Dorian_____

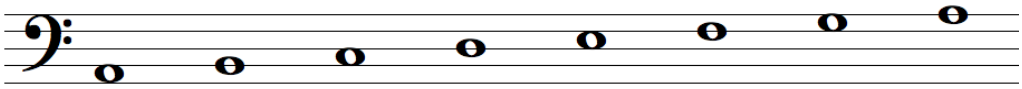

__Aeolian_____

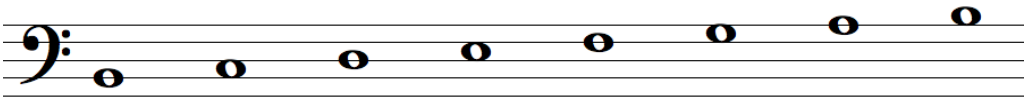

__Locrian_____

Copyright © 2014 by Colorado State Music Teachers Association

Answers – T&S PRACTICE #1 (BASS CLEF)

3. What are the names of three parts or sections of a Sonata-Allegro form? (3x3pts=9)

___Exposition_____	__Development_____	__Recapitulation_____
first section	middle section	last section

4. Define "cadence." (4)

An ending of a phrase, section, or movement._____

The chord progression that provides resolution to a phrase._____

5. Match the meanings of the following Italian words. (10x3pts=30)

__E____ ben (or bene)	A. agitated, excited
__A____ agitato	B. growing slower
__B____ allargando	C. with fire, passionately
__F____ risoluto	D. playfully, merrily
__H____ tranquillo	E. well, good
__I____ L'istesso	F. in a resolute, decided style
__J____ stringendo	G. flying, light, swift
__G____ volante	H. tranquilly, calmly, quietly
__D____ giocoso	I. the same
__C____ con fuoco	J. hastening, accelerating rapidly with a crescendo

6. Match each type of seventh chord to its definition. (5x4pts=20)

_B___ Half-diminished 7th (ø7)	A. minor triad + minor 7th
_E___ Major-minor 7th (Mm7)	B. diminished triad + minor 7th
_A___ Minor 7th (m7)	C. major triad + major 7th
_C___ Major 7th (M7)	D. diminished triad + diminished 7th
_D___ Diminished 7th (°7)	E. major triad + minor 7th

Copyright © 2014 by Colorado State Music Teachers Association

Answers – T&S PRACTICE #1 (BASS CLEF)

CSMTA Achievement Day Name : _____ Teacher code: _____

Terms&Signs Level 11 Practice 1 Bass Clef   Score : _____ / 100

1. Explain "monophony" and "polyphony." (3)

   Monophony is an unaccompanied single line or melody. Polyphony is two or more lines or melodies sounding simultaneously.

2.

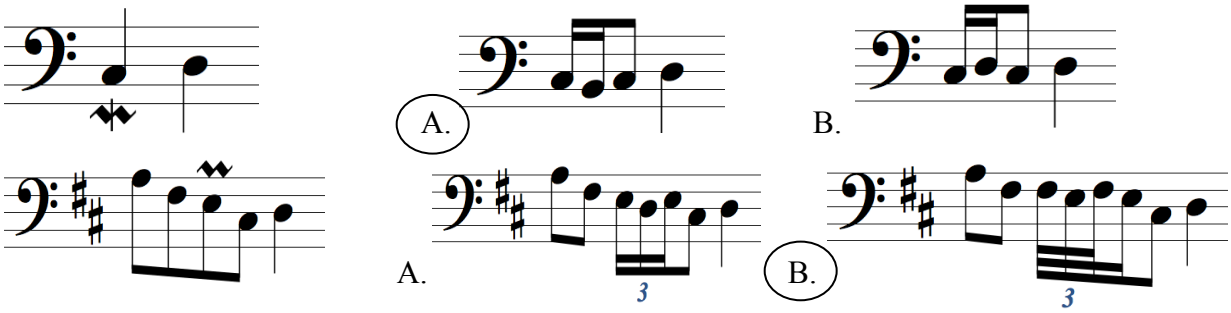

For each symbol, circle the correct way of playing, A or B. (2x3pts=6)

3. Define "modulation." (3)

   The shift (change) of tonal center that takes place within a section or movement (within a composition).

4. Do the following statements describe "modulation" or not? Circle YES or NO. (3x3pts=9)

   a. A piece starts in G major and ends in e minor. --------- YES NO

   b. The first section of a sonata starts in A major, and ends in E major. --------- YES NO

   c. The first movement of a symphony is in F major. The second movement is in B flat major.----- YES NO

5. Define "non-chord tone." (3)

   The tone that doesn't belong to the chord.

Copyright © 2014 by Colorado State Music Teachers Association

Answers – T&S PRACTICE #1 (BASS CLEF)

6.

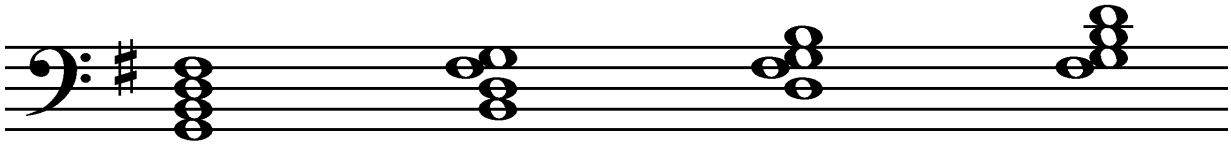

Write the figured bass symbols for the G major 7th chords and its inversions. (4x3pts=12)

root	1st inversion	2nd inversion	3rd inversion
7	6 5	4 3	4 2

7. Fill in the blanks. (4x4pts=16)

The middle section of a Sonata-Allegro form is called _development__.

The cadence with the progression of "V→I" is called a _authentic_____ cadence.

The major 7th chord is made of a major triad and a _major____ 7th.

The modal scale played 'E-F-G-A-B-C-D-E' is called __Phrygian_____ .

8. Match the meanings of the following words. (9x4pts=36)

__G____ largamente	A. very
__I____ ritmico, ritmo	B. as much
__F____ il tema	C. exact, correct tempo
__D____ sotto voce	D. in an undertone, with a subdued sound, "half voice"
__E____ marziale	E. march-like
__A____ assai	F. the theme
__C____ tempo giusto	G. largely, broadly
__B____ tanto	H. dying away
__H____ perdendosi	I. rhythmically

9.

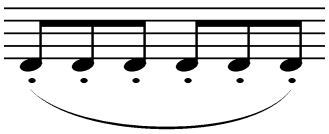

What is the term when notes have a slur AND staccato marks? (2x3pts=6)

___portato____

How is it played? __Play slightly detached within a slur._____

Copyright © 2014 by Colorado State Music Teachers Association

Answers – T&S PRACTICE #1 (BASS CLEF)

10. What does "counterpoint" ("contrapuntal") mean? (3)

Two or more equally important lines sounding together.

11. Which music example has more counterpoint? Circle A or B. (3)

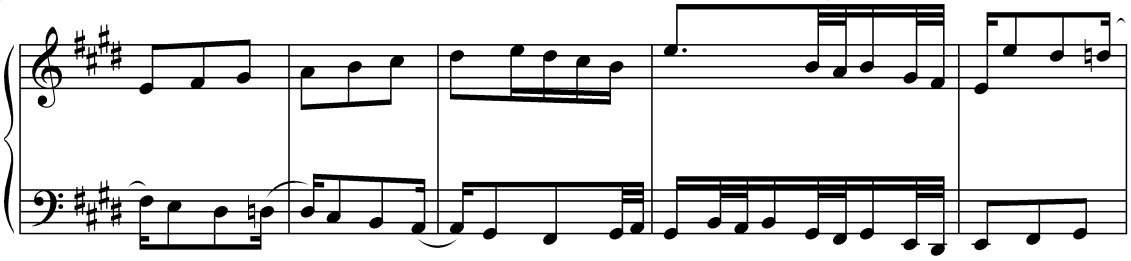

A.

Two Part Invention No.6, BWV777 by Johann Sebastian Bach

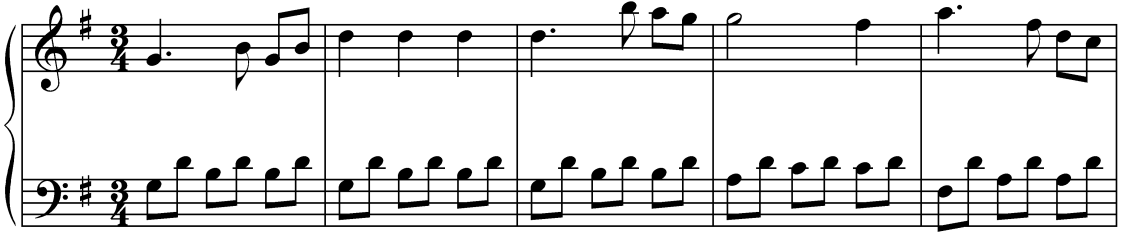

B.

Allegretto from Sonatina, Op.55, No.2 by Friedrich Kuhlau

Copyright © 2014 by Colorado State Music Teachers Association

Answers – T&S PRACTICE #1 (BASS CLEF)

CSMTA Achievement Day Name : _____ Teacher code: _____

Terms&Signs Level 12 Practice 1 Bass Clef Page 1 of 2 Score : _____ 100

1. For each non-chord tone, select the correct definition and write the letter on the line. (4x3pts=12)

__C__ passing tone __D__ neighboring tone

__A__ appoggiatura __B__ suspension

A. A tone that is approached by a leap and left by a step.
B. A chord tone that is suspended to the next chord, then goes down by a step.
C. A tone that is approached by step and left by a step in the same direction.
D. A tone that is approached by step and left by a step in opposite direction.

2. For the following Italian words, select the correct definition and write the letter on the line. (4x4pts=16)

___A___ affettuoso A. with affection, very expressively

___C___ quasi B. an alternate version

___B___ ossia C. as if, nearly

___D___ poi D. then, thereafter

3.

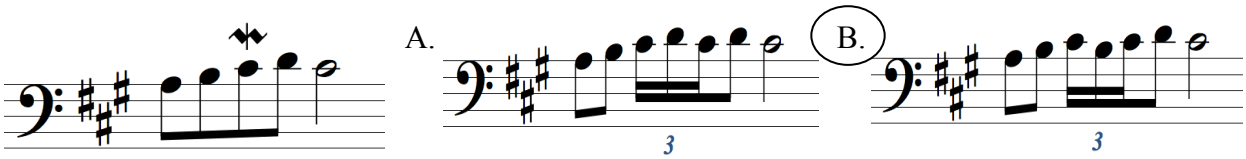

Circle A or B for the correct way of playing the mordent below. (4)

4.

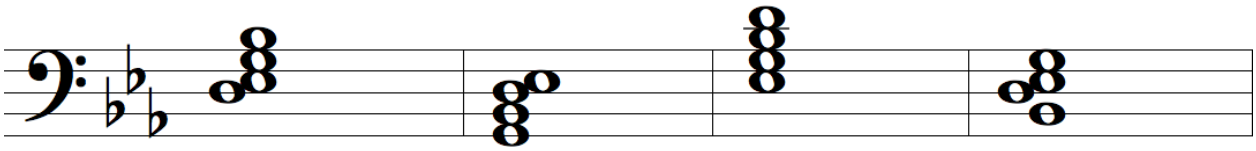

Write the inversion symbols for the 7th chords below. (3x4pts=12)

Ex. 4/2 __6/5_____ __7_____ __4/3_____

Copyright © 2014 by Colorado State Music Teachers Association

Answers – T&S PRACTICE #1 (BASS CLEF)

5. For the following French words, select the correct definition and write the letter on the line. (6x4pts=24)

___D___ peu a peu	A. very
___C___ mouvement (or Au Mouvt)	B. slow down (rallentando)
___B___ Cédez	C. back to the original tempo (a tempo)
___A___ très	D. little by little
___F___ dans	E. without
___E___ sans	F. with

6. Select the correct definition for each type of modulation and write the letter on the line. (3x4pts=12)

__B__ Direct modulation

__A__ Common chord modulation

__C__ Monophonic modulation

A. A chord that is common to both keys is used.
B. A phrase ends in one key, and the next phrase starts in a different key.
C. A single line is used to connect the end of one key to the beginning of another.

7. What do the following German words mean? (2x4pts=8)

Dur ___major_____ Moll ___minor_____

8. Are the following sentences true or false? Circle one. (3x4pts=12)

a. If a piece starts in C major and ends in F major, a modulation has occurred. (True) False
b. The first section of sonata form is called exposition. (True) False
c. "Tempo giusto" means "exact, correct tempo." (True) False

Copyright © 2014 by Colorado State Music Teachers Association