Answers - EAR TRAINING PRACTICE #1

CSMTA Achievement Day Name : _____ Teacher code: _____

Ear Training Level 1 Practice 1   Score : _____ / 100

1. Are the sounds you hear high or low? Circle one answer. (3x4pts=12)

A. 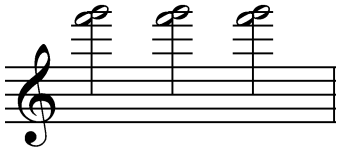

High **Low**

B. 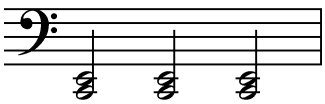

High **Low**

C. 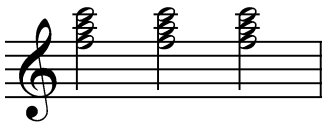

High **Low**

2. You will hear two notes. Which is **higher**, 1 or 2? Circle one answer. (4x4pts=16)

A. 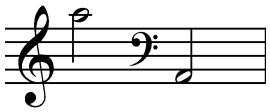

1 **2**

B. 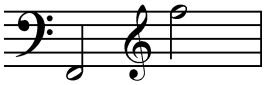

1 **2**

C. 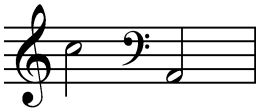

1 **2**

D. 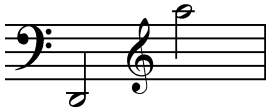

1 **2**

3. Listen to the melodies. Do the sounds go up, down or stay the same? Circle one answer. (4x3pts=12)

A. 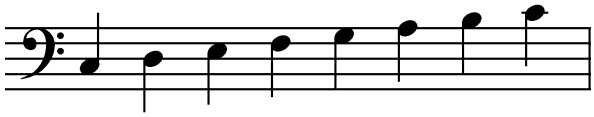

Up **Down** **Same**

B. 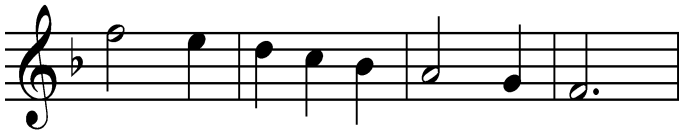

Up **Down** **Same**

C. 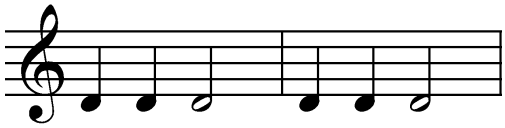

Up **Down** **Same**

D. 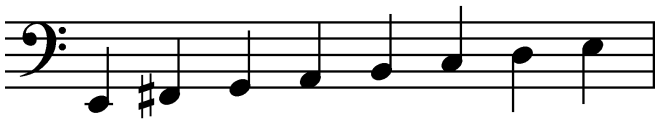

Up **Down** **Same**

4. You will hear two notes played one after the other. Is the distance between them a **Step** or a **Skip**? Circle the correct answer. (6x4pts=24)

A. 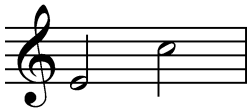

Step **Skip**

B. 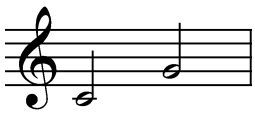

Step **Skip**

Copyright © 2014 by Colorado State Music Teachers Association

Answers - EAR TRAINING PRACTICE #1

C. 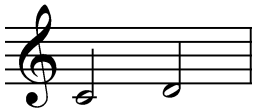 **Step** **Skip**

D. 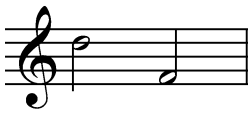 **Step** **Skip**

E. 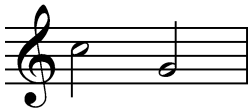 **Step** **Skip**

F. 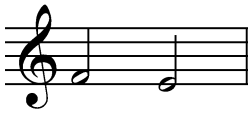 **Step** **Skip**

5. You will hear two short rhythms played one after the other. Listen to both and decide whether they are the same or different. Circle the correct answer. (Evaluator – Please count for 1 measure before starting each question.) (4x4pts=16)

A. 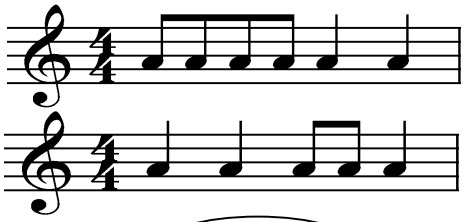

Same **Different**

B. 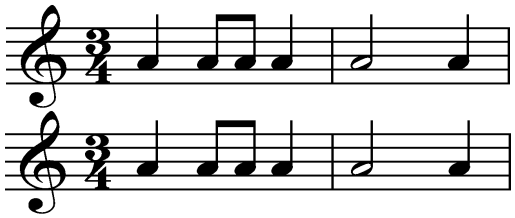

Same **Different**

C. 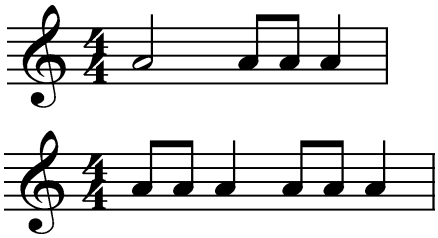

Same **Different**

D. 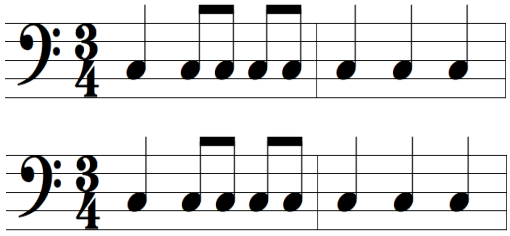

Same **Different**

6. Give this paper to the evaluator and tap the rhythm you hear. (Evaluator – Please count for 1 measure before starting each question. Circle "Yes" if the student tapped the rhythm correctly.) (5x4pts=20)

A. 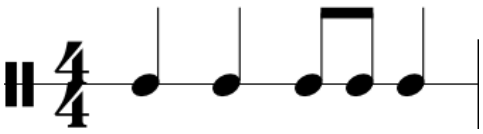

B. 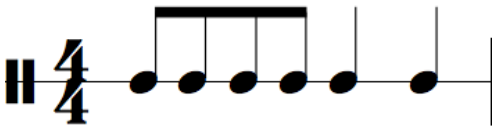

C. 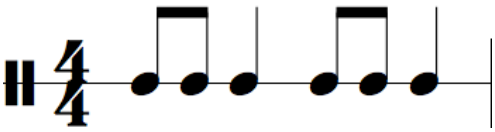

D. 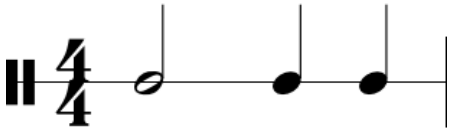

E. 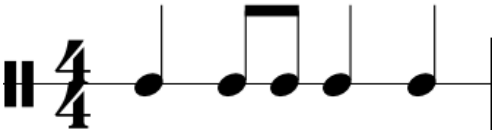

Copyright © 2014 by Colorado State Music Teachers Association

Answers - EAR TRAINING PRACTICE #1

CSMTA Achievement Day Name : _____ Teacher code: _____

Ear Training Level 2 Practice 1 Score : _____ / 100

1. You will hear two notes. Which is **higher**, 1 or 2? Circle one answer. (4x5pts=20)

A. 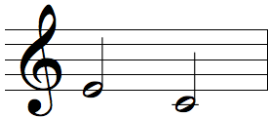

(1) **2**

B. 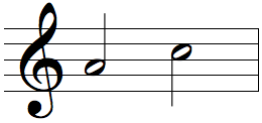

1 **(2)**

C. 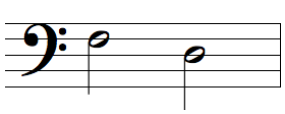

(1) **2**

D. 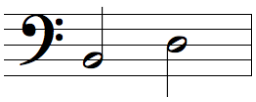

1 **(2)**

2. You will hear two notes played one after the other. Is the distance between them a **Step** or a **Skip**? Circle the correct answer. (6x4pts=24)

A. 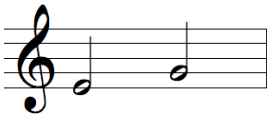

Step **(Skip)**

B. 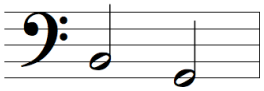

Step **(Skip)**

C. 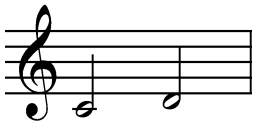

(Step) **Skip**

D. 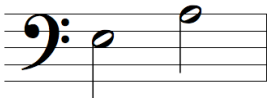

Step **(Skip)**

E. 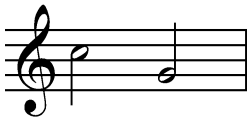

Step **(Skip)**

F. 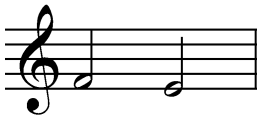

(Step) **Skip**

3. You will hear two short rhythms played one after the other. Listen to both and decide whether they are the same or different. Circle the correct answer. (Evaluator – Please count for 1 measure before starting each question. (4x4pts=16)

A. 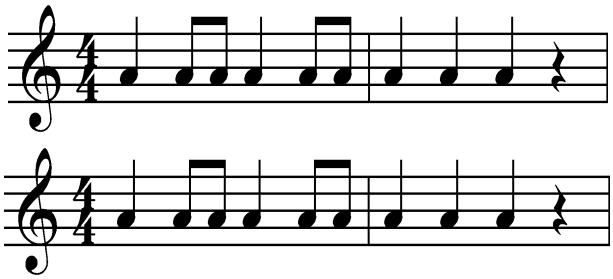

(Same) **Different**

B. 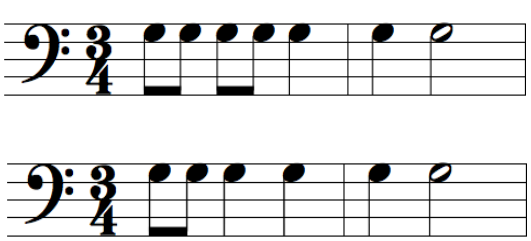

Same **(Different)**

Copyright © 2014 by Colorado State Music Teachers Association

Answers - EAR TRAINING PRACTICE #1

C.

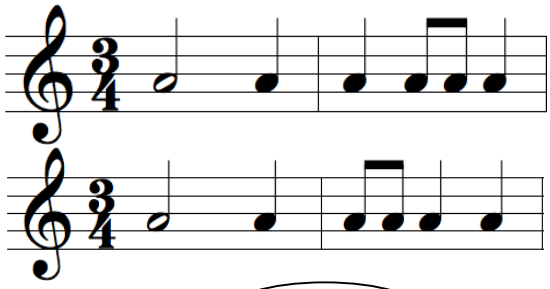

Same **Different**

D.

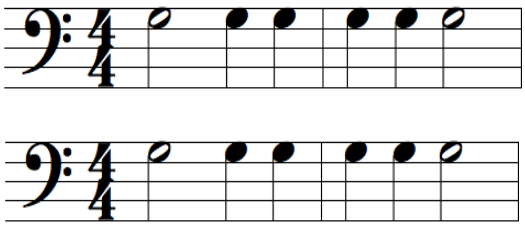

Same **Different**

4. You will hear two short phrases played one after the other. Listen to both and decide whether they are the same or different. Circle the correct answer. (4x5pts=20)

A.

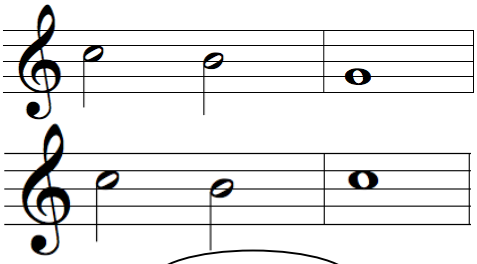

Same **Different**

B.

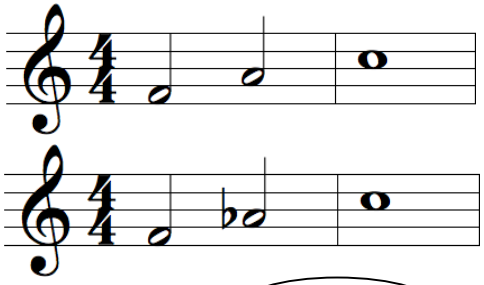

Same **Different**

C.

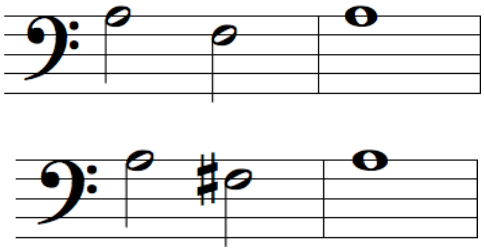

Same **Different**

D.

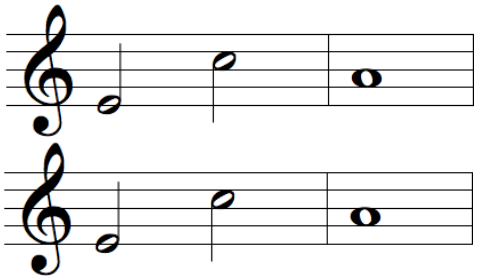

Same **Different**

5. Give this paper to the evaluator and tap the rhythm you hear. (Evaluator – Please count for 1 measure before starting each question. Circle "Yes" if the student tapped the rhythm correctly.) (4x5pts=20)

A.

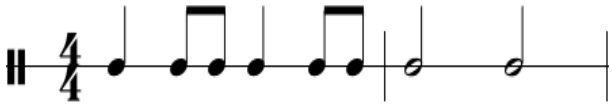

B.

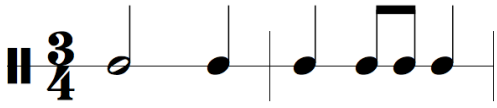

C.

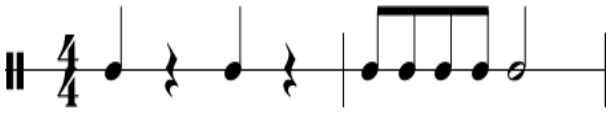

D.

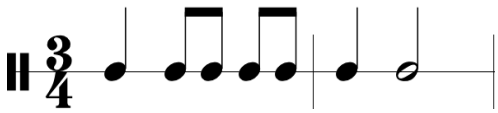

Copyright © 2014 by Colorado State Music Teachers Association

Answers - EAR TRAINING PRACTICE #1

CSMTA Achievement Day Name : _____ Teacher code: _____

Ear Training Level 3 Practice 1 Page 1 of 2 Score : _____ / 100

1. Are the intervals you hear 2nd, 5th, or an octave? Circle one answer. (5x4pts=20)

A.
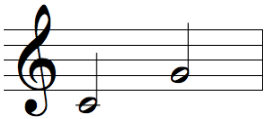
2nd **(5th)** **octave**

B.
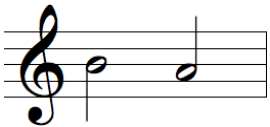
(2nd) **5th** **octave**

C.
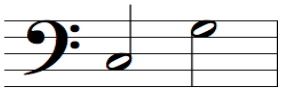
2nd **(5th)** **octave**

D.
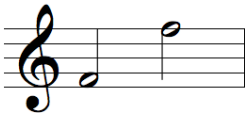
2nd **5th** **(octave)**

E.
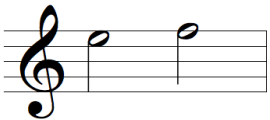
(2nd) **5th** **octave**

2. Notate the rhythm you hear. (Evaluator – Pick one pitch at the piano and play. Please count for 1 measure before starting each question.) (6x3pts each m.=18)

A.
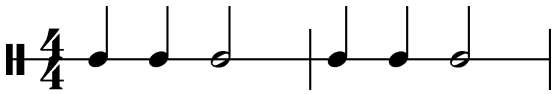

B.
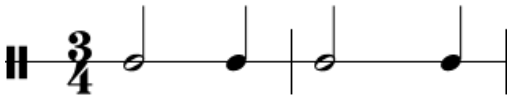

C.
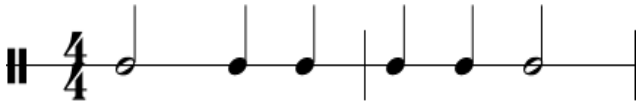

3. Are the chords you hear Major or Minor? Circle one answer. (4x4pts=16)

A.
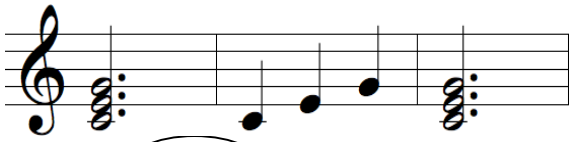
(Major) **Minor**

B.
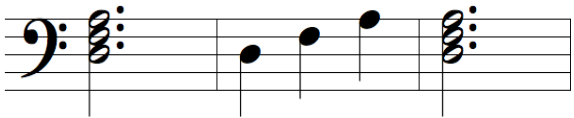
Major **(Minor)**

C.
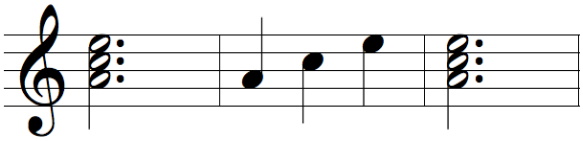
Major **(Minor)**

D.
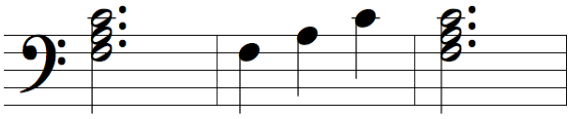
(Major) **Minor**

4. You will hear two notes. Which is **higher**, 1 or 2? Circle one answer. (4x4pts=16)

A.
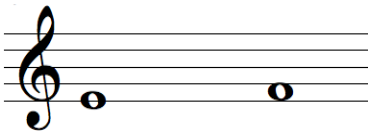
1 (2)

B.
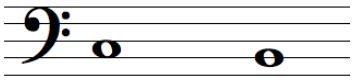
(1) 2

Copyright © 2014 by Colorado State Music Teachers Association

Answers - EAR TRAINING PRACTICE #1

C. 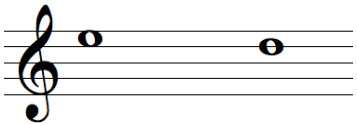

(1) 2

D. 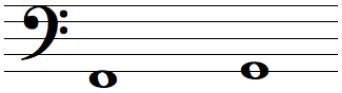

1 (2)

5. Are the pentascales you hear major or minor? Circle one answer. (4x4pts=16)

A. 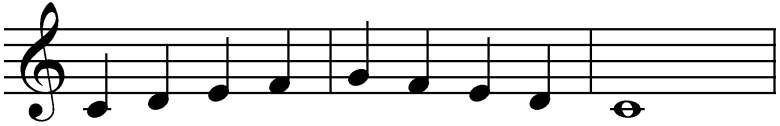

(**Major**) **Minor**

B. 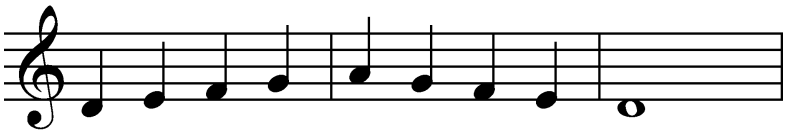

Major (**Minor**)

C. 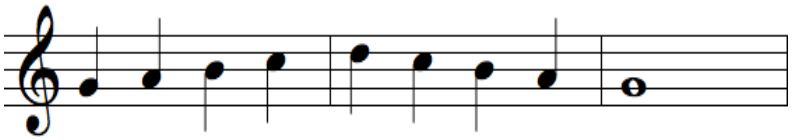

(**Major**) **Minor**

D. 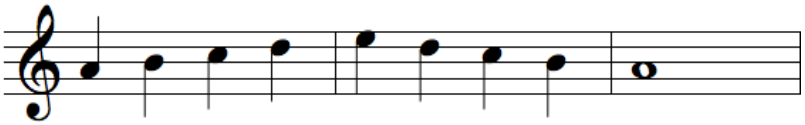

Major (**Minor**)

6. Is the music you hear in 3/4 or 4/4? Circle one answer. (2x3pts=6)

A. 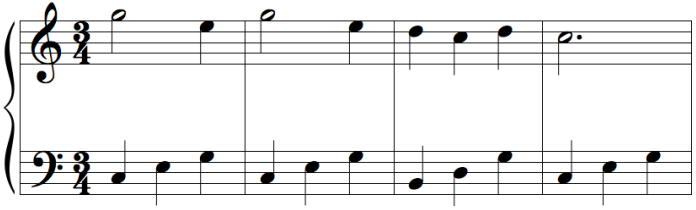

(3/4) 4/4

B. 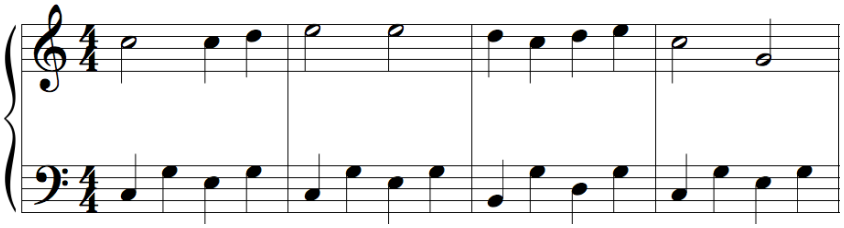

3/4 (4/4)

7. Which music example do you hear, 1 or 2? Circle one answer. (2x4pts=8)

A. 1 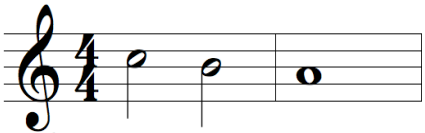

(2) 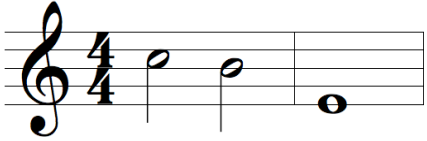

B. 1 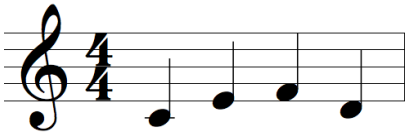

(2) 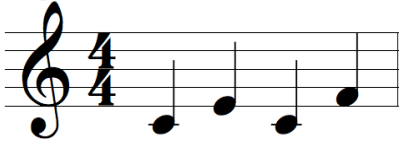

Copyright © 2014 by Colorado State Music Teachers Association

Answers - EAR TRAINING PRACTICE #1

CSMTA Achievement Day Name : _____ Teacher code: _____

Ear Training Level 4 Practice 1   Score : _____ / 100

1. Notate the rhythm you hear. (Evaluator – Pick one pitch at the piano and play. Please count for 1 measure before starting each question.) (8x4pts each m.=32)

A.
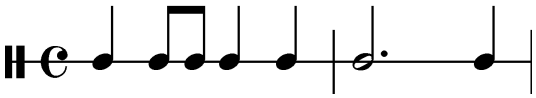

B.
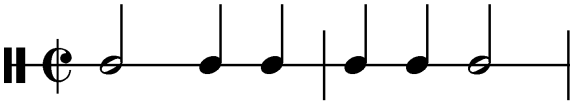

C.
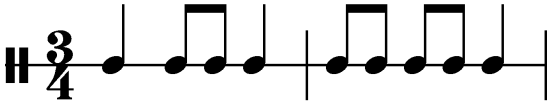

D.
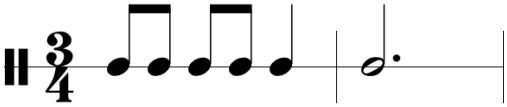

2. Are the chords you hear Major or Minor? Circle one answer. (4x4pts=16)

A.
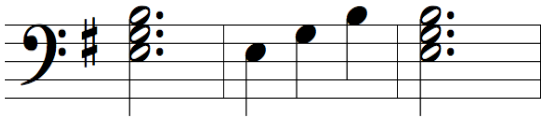

Major **(Minor)**

B.
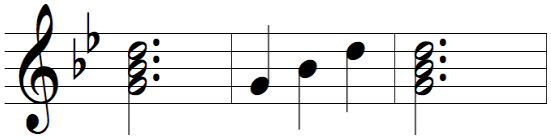

Major **(Minor)**

C.
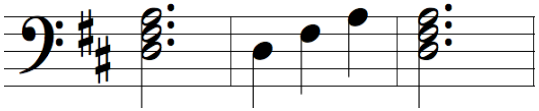

(Major) **Minor**

D.
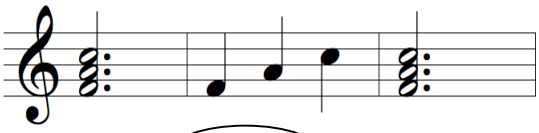

(Major) **Minor**

3. Circle the intervals you hear. Choose from 2nd, 3rd, 4th, 5th, or an octave. (4x4pts=16)

A.
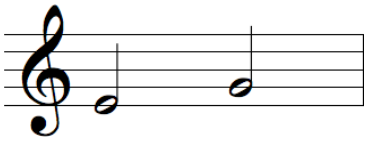

2nd **(3rd)** **4th** **5th** **octave**

B.
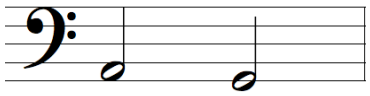

(2nd) **3rd** **4th** **5th** **octave**

C.
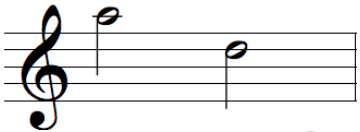

2nd **3rd** **4th** **(5th)** **octave**

D.
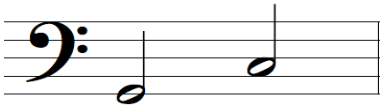

2nd **3rd** **(4th)** **5th** **octave**

Copyright © 2014 by Colorado State Music Teachers Association

Answers - EAR TRAINING PRACTICE #1

4. Are the intervals you hear a half step? Circle one answer. (4x3pts=12)

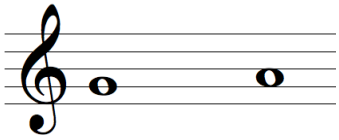

A.

Yes **No**

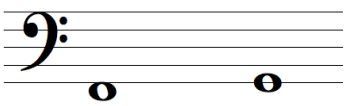

B.

Yes **No**

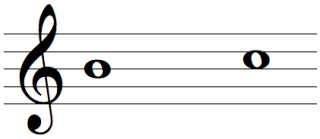

C.

Yes **No**

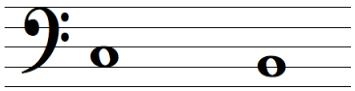

D.

Yes **No**

5. Are the scales you hear major or minor? Circle one answer. (4x4pts=16)

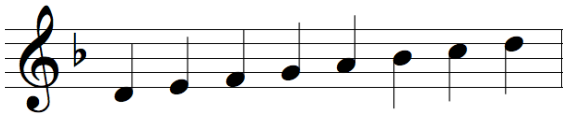

A.

Major **Minor**

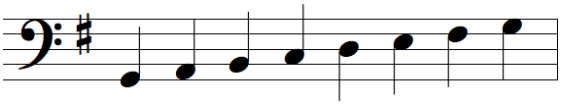

B.

Major **Minor**

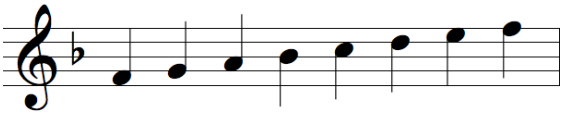

C.

Major **Minor**

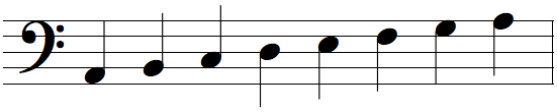

D.

Major **Minor**

6. Is the music you hear in 3/4 or 4/4? Circle one answer. (2x4pts=8)

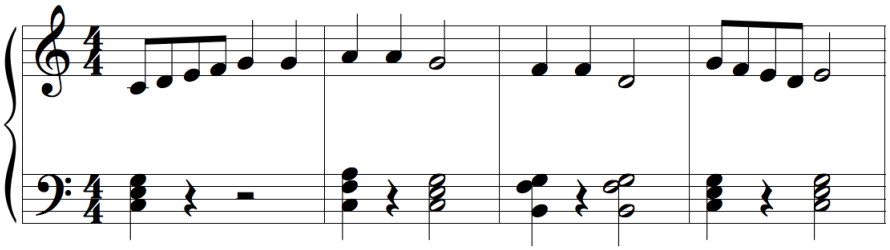

A.

3/4 4/4

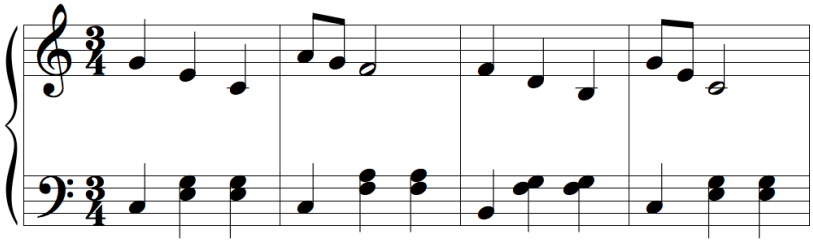

B.

3/4 4/4

Copyright © 2014 by Colorado State Music Teachers Association

Answers - EAR TRAINING PRACTICE #1

CSMTA Achievement Day Name : _____ Teacher code: _____

Ear Training Level 5 Practice 1   Score : _____ / 100

1. Notate the rhythm you hear. (8x3pts each m.=24)

A.
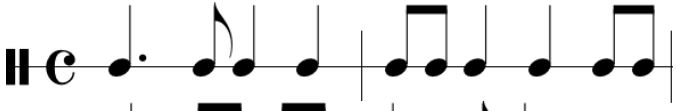

B.
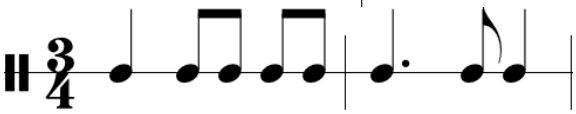

C.
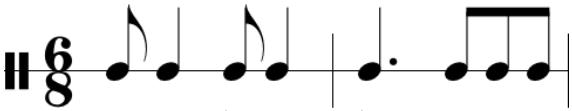

D.
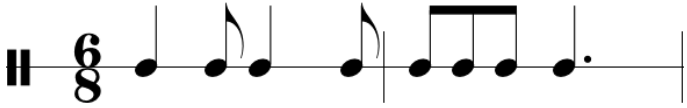

2. Write the last note. Use whole notes or dotted half notes. You will hear the entire melody. The arrows show where to write the notes. (5x4pts=20)

A.
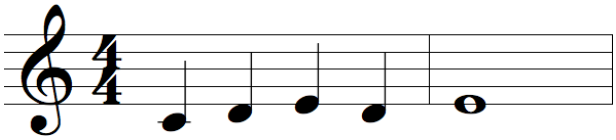

B.
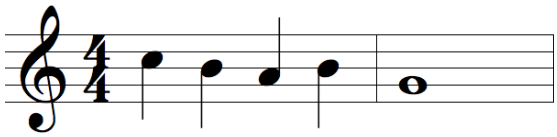

C.
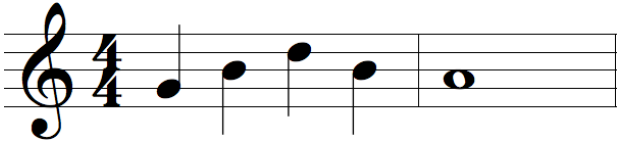

D.
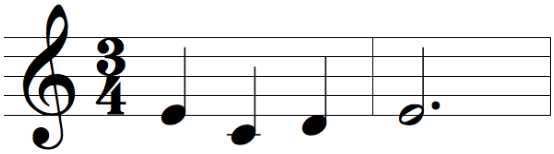

E.
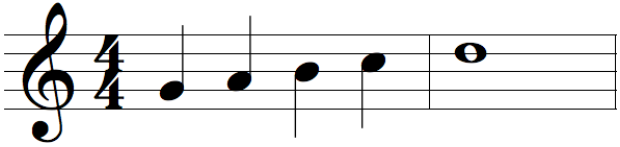

3. Are the chords you hear Major or Minor? Circle one answer. (3x4pts=12)

A.
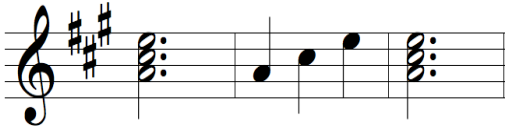

Major **Minor**

B.
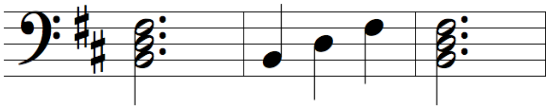

Major **Minor**

C.
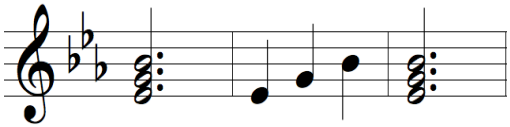

Major **Minor**

Copyright © 2014 by Colorado State Music Teachers Association

Answers - EAR TRAINING PRACTICE #1

4. Identify the intervals you hear. Choose from 2nd, 3rd, 4th, 5th, or an octave. (4x3pts=12)

A. 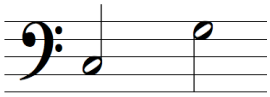

__5th__

B. 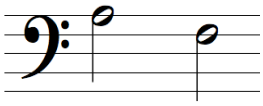

__3rd__

C. 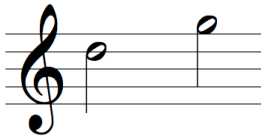

__4th__

D. 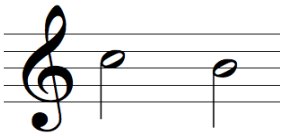

__2nd__

5. Are the chords you hear in root position, the first inversion, or the second inversion? Circle one answer. (4x3pts=12)

A. 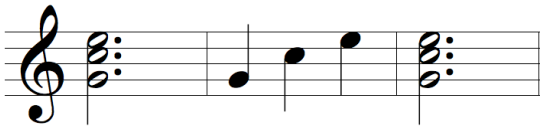

Root position
First inversion
(Second inversion)

B. 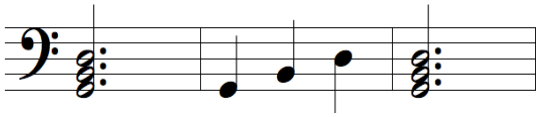

(Root position)
First inversion
Second inversion

C. 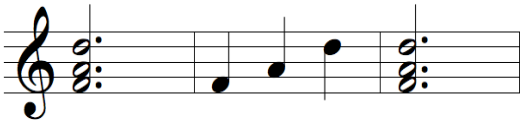

Root position
(First inversion)
Second inversion

D. 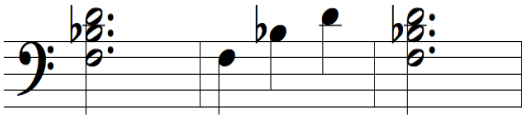

Root position
First inversion
(Second inversion)

6. Are the intervals you hear a half step? Circle one answer. (4x3pts=12)

A. 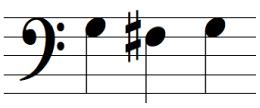

(Yes) No

B. 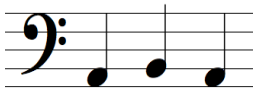

Yes (No)

C. 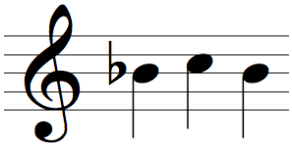

Yes (No)

D. 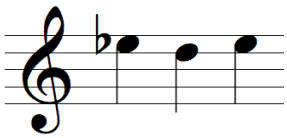

(Yes) No

7. Are the scales you hear major or minor? Circle one answer. (2x4pts=8)

A. 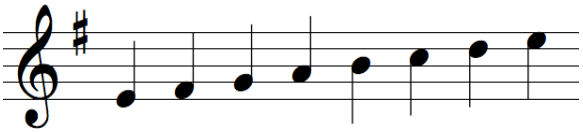

Major (Minor)

B. 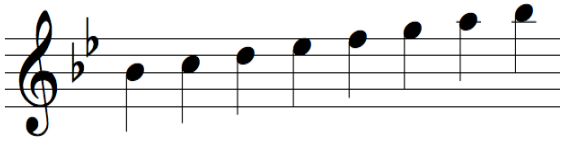

(Major) Minor

Copyright © 2014 by Colorado State Music Teachers Association

Answers - EAR TRAINING PRACTICE #1

CSMTA Achievement Day Name : _____ Teacher code: _____

Ear Training Level 6 Practice 1   Score : _____ / 100

1. Identify the intervals you hear. Choose from 2nd, 3rd, 4th, 5th, 6th, 7th, or an octave. (4x3pts=12)

A. 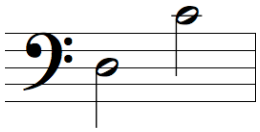
7th

B. 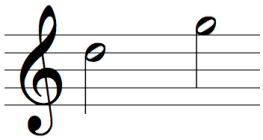
4th

C. 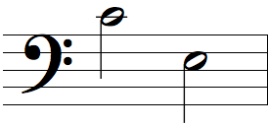
6th

D. 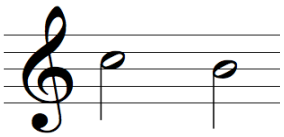
2nd

2. Notate the rhythm you hear. (7x3pts each m.=21)
(Evaluator – Please count for 1 measure before starting each question.)

A. 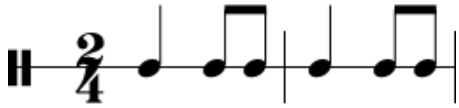

B. 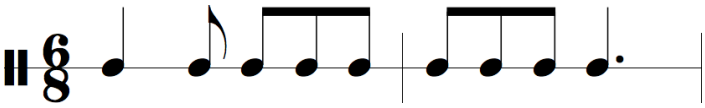

C. 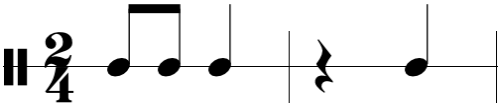

D. 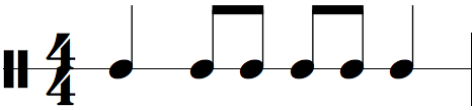

3. Are the chords you hear Major or Minor? Circle one answer. (4x3pts=12)

A. 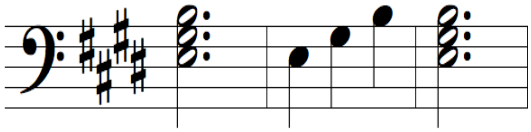
Major **Minor**

B. 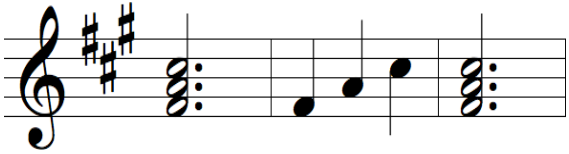
Major **Minor**

C. 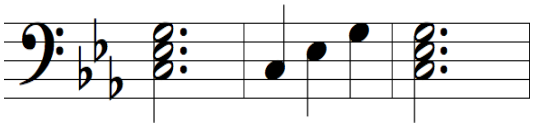
Major **Minor**

D. 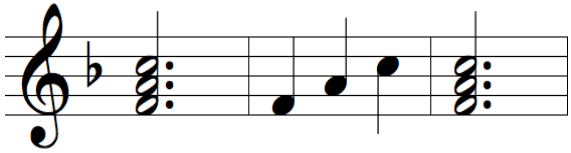
Major **Minor**

4. Write accidentals where needed. (5x3pts=15)
(Evaluator – Please play I-IV-I-V-I (i-iv-i-V-i) before playing each question.)

A. C major 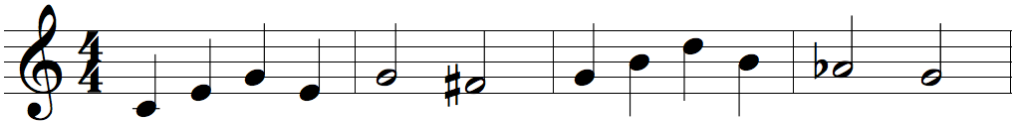

B. d minor 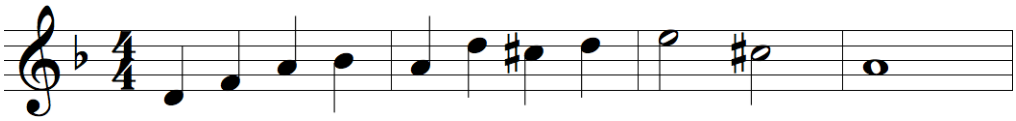

C. G major 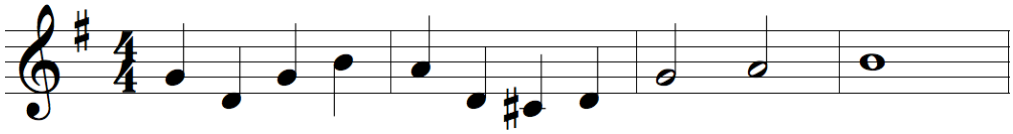

Copyright © 2014 by Colorado State Music Teachers Association

Answers - EAR TRAINING PRACTICE #1

5. Write the missing notes. The arrows show where to write the notes. (6x3pts=18)
(Evaluator – Please play I-IV-I-V-I (i-iv-i-V-i) before playing each question.)

A. c minor

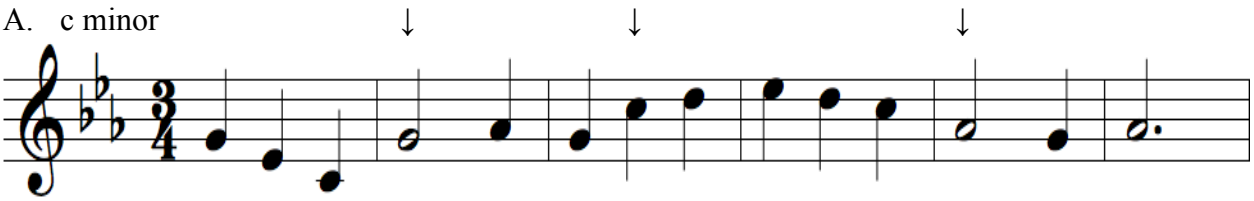

B. F major

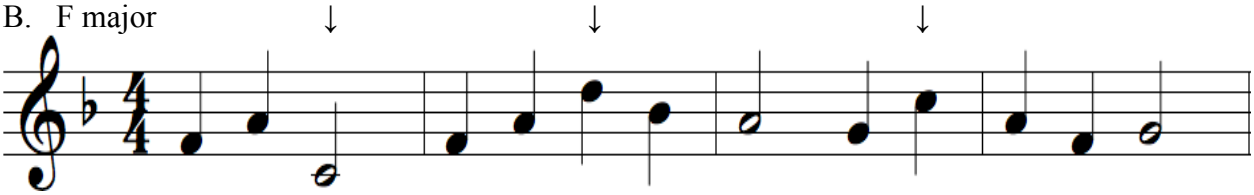

6. Are the scales you hear major or minor? Circle one answer. (2x3pts=6)

A.

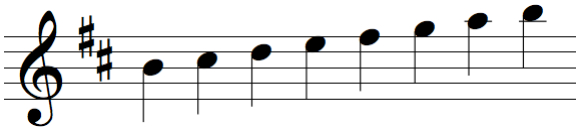

Major **Minor**

B.

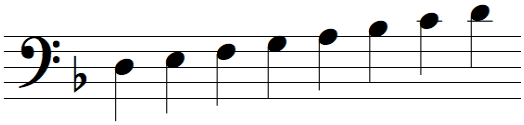

Major **Minor**

7. Are the chords you hear in root position, the first inversion, or the second inversion? (4x4pts=16)
Circle one answer.

A.

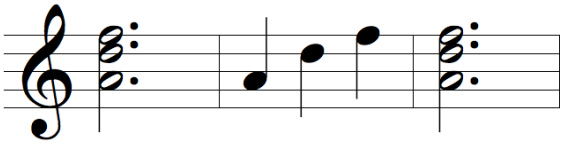

Root position

First inversion

Second inversion

B.

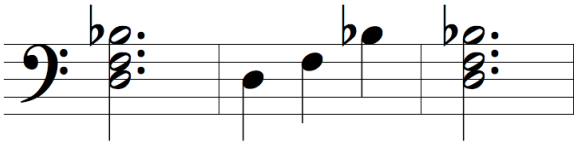

Root position

First inversion

Second inversion

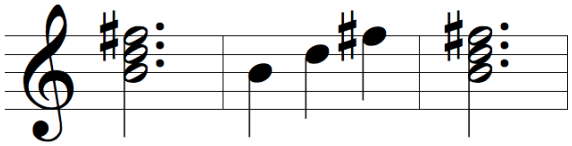

C.

Root position

First inversion

Second inversion

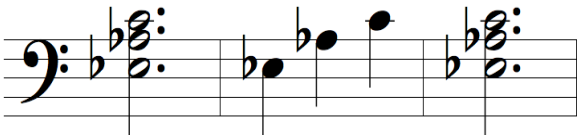

D.

Root position

First inversion

Second inversion

Copyright © 2014 by Colorado State Music Teachers Association

Answers - EAR TRAINING PRACTICE #1

CSMTA Achievement Day Name : _____ Teacher code: _____

Ear Training Level 7 Practice 1   Score : _____ 100

1. Identify the intervals you hear. Include the quality. Use "**M**" for major, "**m**" for minor, "**P**" for perfect. (5x3pts=15)

A. 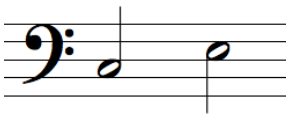

__M3__

B. 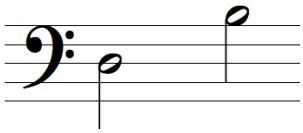

__M6__

C. 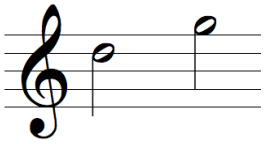

__P4__

D. 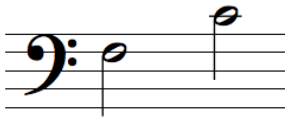

__P5__

E. 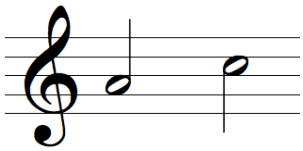

__m3__

2. Notate the rhythm you hear. (8x3pts each m.=24)
(Evaluator – Please count for 1 measure before starting each question.)

A. 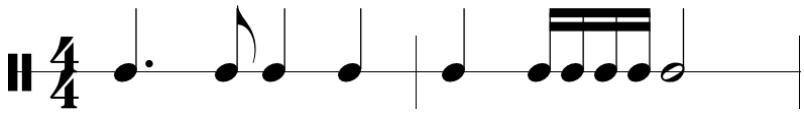

B. 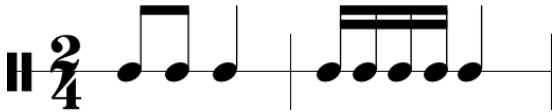

C. 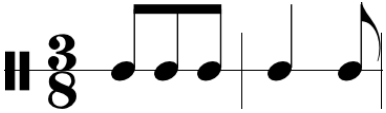

D. 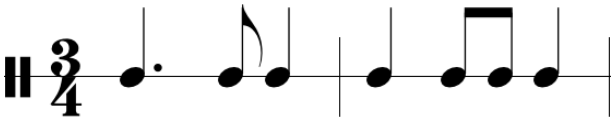

3. Write the missing notes of these melodies. The arrows show where to write the notes. (6x3pts=18)
(Evaluator – Please play I-IV-I-V-I (i-iv-i-V-i)before playing each question.)

A. a minor ↓ ↓ ↓

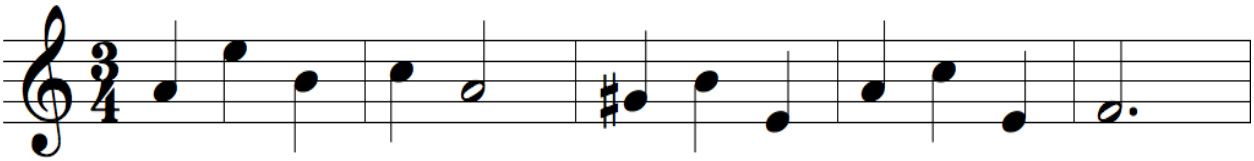

B. G major ↓ ↓ ↓

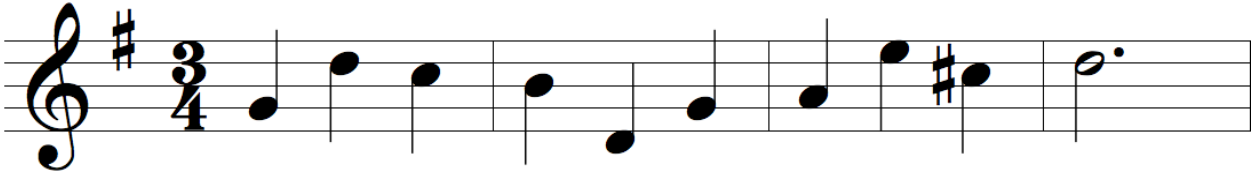

Copyright © 2014 by Colorado State Music Teachers Association

Answers - EAR TRAINING PRACTICE #1

4. Write the Roman numerals of the chord progression you hear. (6x3pts=18)
(Evaluator – Please play I-IV-I-V-I (i-iv-i-V-i) before playing each question.)

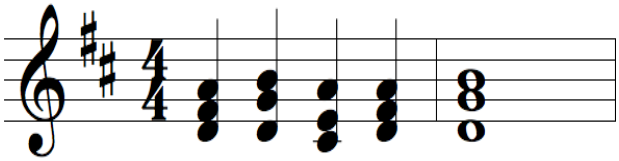

A.

D: I _IV_ _V_ I _IV_

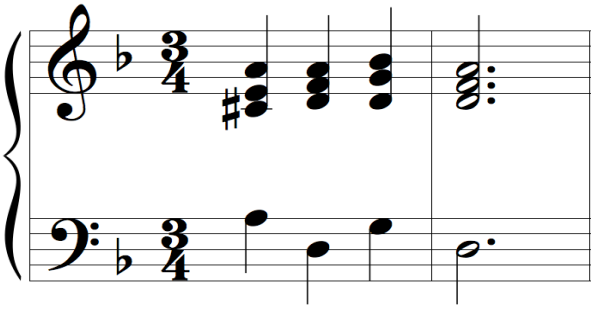

B.

d: _V__ i _iv_ _i__

5. Write accidentals where needed. (4x4pts=16)
(Evaluator – Please play I-IV-I-V-I (i-iv-i-V-i) before playing each question.)

A. F major

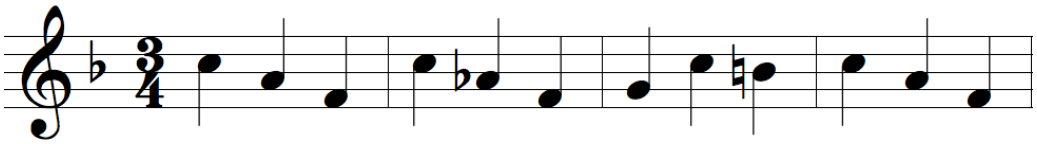

B. a minor

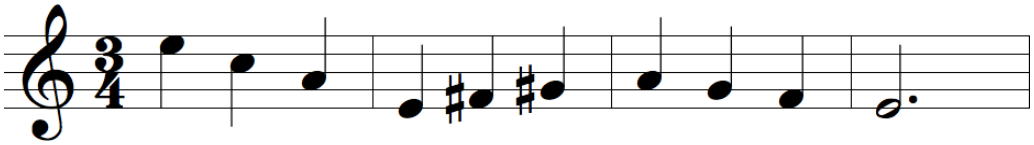

6. Are the chords you hear in root position, the first inversion, or the second inversion? (3x3pts=9)
Circle one answer.

A.

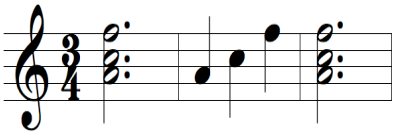

Root position
First inversion
Second inversion

B.

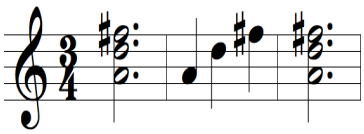

Root position
First inversion
Second inversion

C.

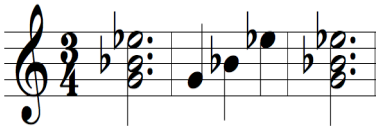

Root position
First inversion
Second inversion

Copyright © 2014 by Colorado State Music Teachers Association

Answers - EAR TRAINING PRACTICE #1

CSMTA Achievement Day Name : _____ Teacher code: _____

Ear Training Level 8 Practice 1 Page 1 of 2 Score : _____ / 100

1. Identify the intervals you hear. Include the quality. Use "**M**" for major, "**m**" for minor, "**P**" for perfect. (5x3pts=15)

A.

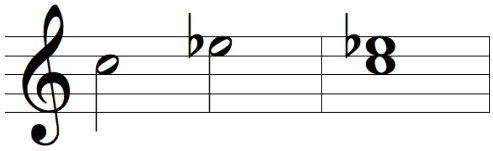

_**m3**_

B.

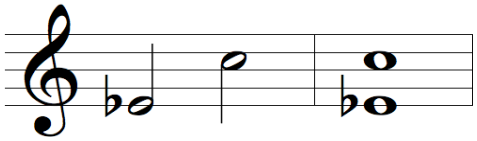

_M6_

C.

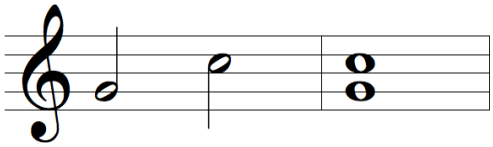

_P4_

D.

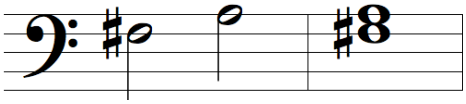

_m3_

E.

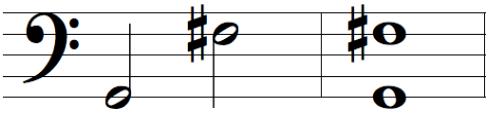

_M7_

2. Write the Roman numerals of the chord progression you hear. (6x3pts=18)
(Evaluator – Please play I-IV-I-V-I (i-iv-i-V-i) before playing each question.)

A.

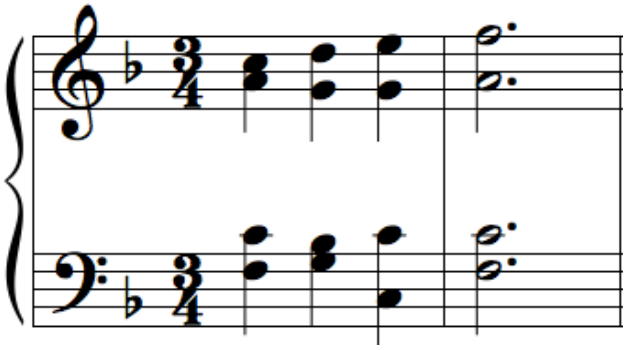

F: I ii _V_ I

B.

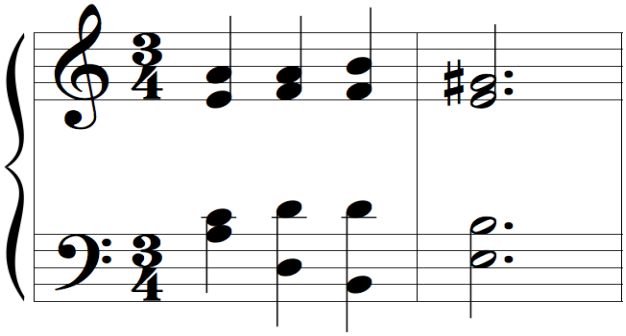

a: i _iv_ ii° V

C.

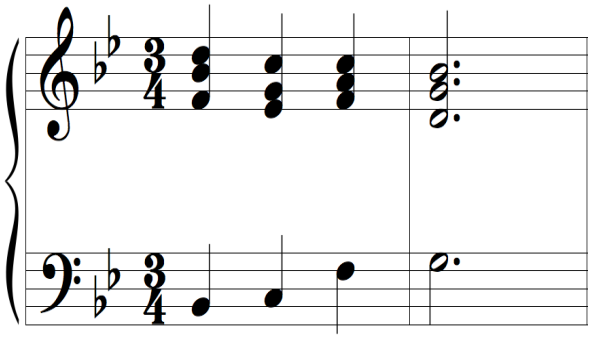

B♭: I ii V vi

Copyright © 2014 by Colorado State Music Teachers Association

Answers - EAR TRAINING PRACTICE #1

3. Notate the rhythm you hear. (9x3pts each m.=27)
(Evaluator – Please count for 1 measure before starting each question.)

A.
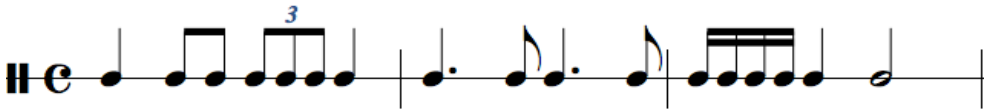

B.
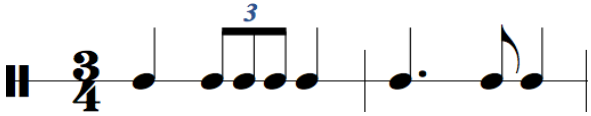

C.
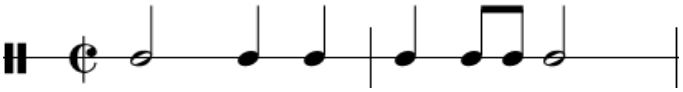

D.
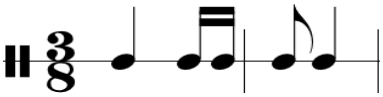

4. Are the minor scales you hear natural, or harmonic minor scale? Circle one answer. (2x4pts=8)

A.
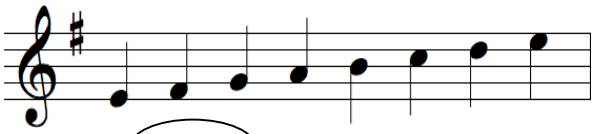

Natural
Harmonic

B.
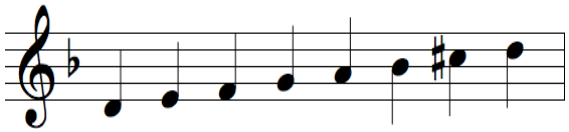

Natural
Harmonic

5. Write the missing notes of these melodies. The arrows show where to write the notes. (8x3pts=24)
(Evaluator – Please play I-IV-I-V-I (i-iv-i-V-i) before playing each question.)

F major

A.
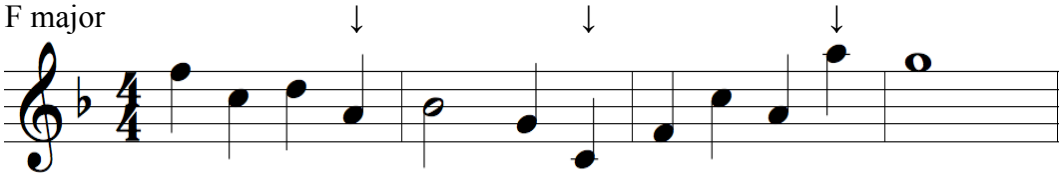

e minor

B.
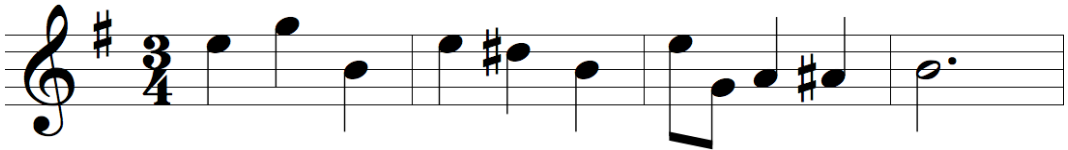

E ♭ major

C.
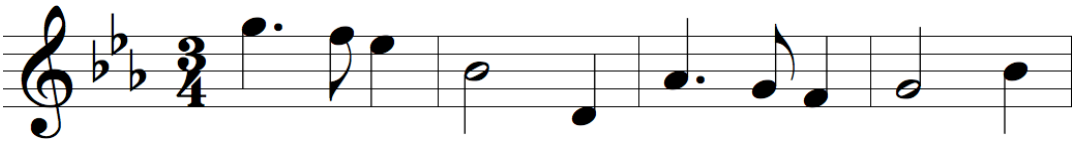

6. Write one accidental where needed. (2x4pts=8)
(Evaluator – Please play I-IV-I-V-I (i-iv-i-V-i) before playing each question.)

A. C major
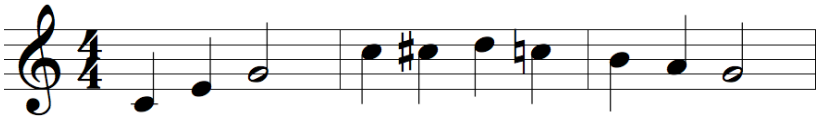

B. e minor
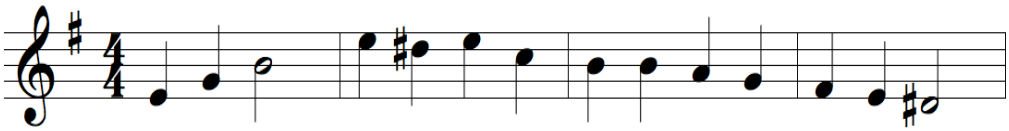

Copyright © 2014 by Colorado State Music Teachers Association

Answers - EAR TRAINING PRACTICE #1

CSMTA Achievement Day Name : _____ Teacher code: _____

Ear Training Level 9 Practice 1   Score : _____ 100

1. Are the minor scales you hear natural, harmonic, or melodic minor scale? Circle one answer. (3x3pts=9)

A.

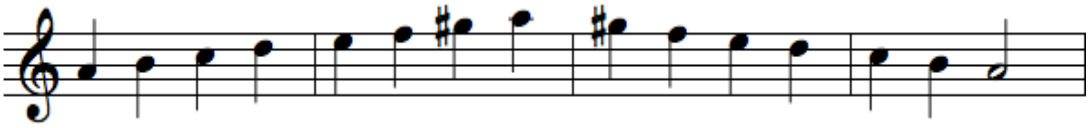

Natural (Harmonic) Melodic

B.

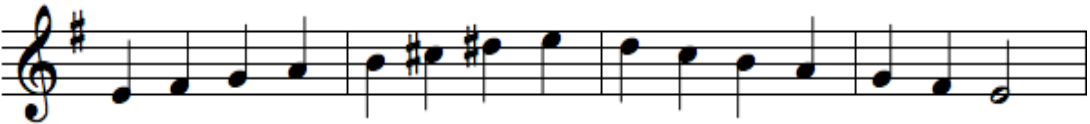

Natural Harmonic (Melodic)

C.

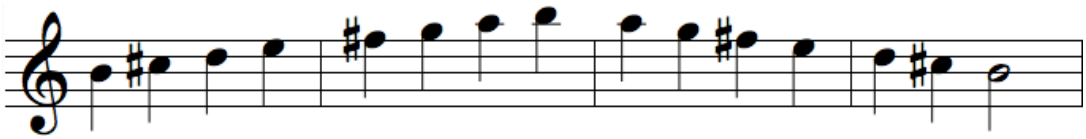

(Natural) Harmonic Melodic

2. Complete the empty measures. (8x3pts=24)
(Evaluator – Please play I-IV-I-V-I (i-iv-i-V-i) before playing each question.)

A. D major

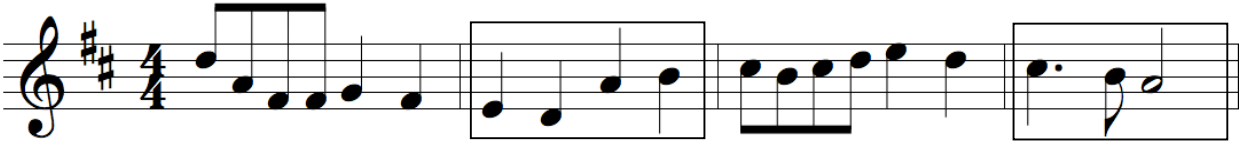

B. a minor

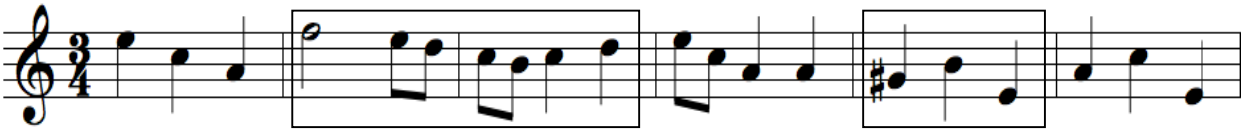

C. d minor

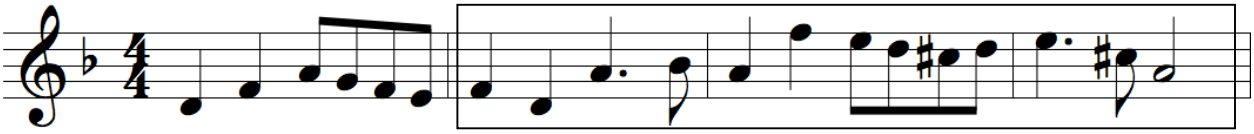

3. Notate the rhythm you hear. (6x3pts each m.=18)
(Evaluator – Please count for 1 measure before starting each question.)

A.

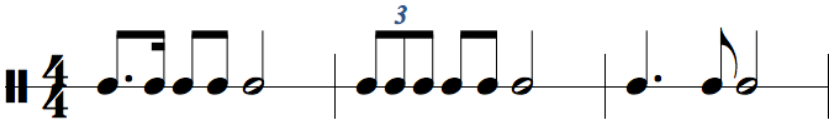

B.

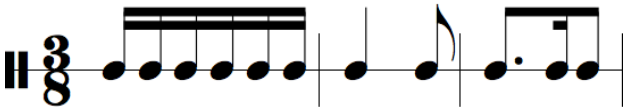

Copyright © 2014 by Colorado State Music Teachers Association

Answers - EAR TRAINING PRACTICE #1

4. Identify the intervals you hear. Include the quality. Use "**M**" for major, "**m**" for minor, "**P**" for perfect. (3x4pts=12)

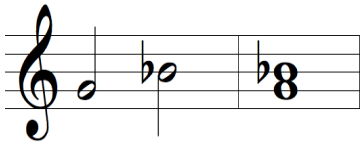

A.

__m3__

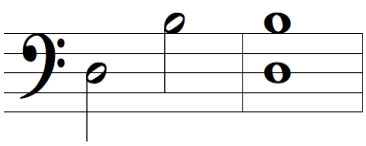

B.

__M6__

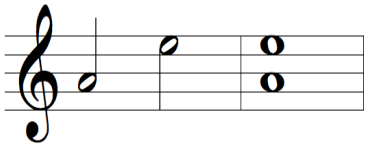

C.

__P5__

5. Circle one correct quality of the chords you hear. (A, B-3pts each, C-4pts, total10)

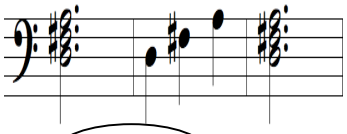

A.

Major
Minor
Augmented
Diminished

B.

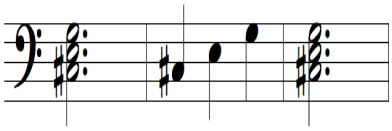

Major
Minor
Augmented
Diminished

C.

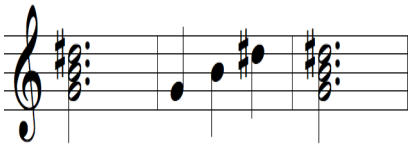

Major
Minor
Augmented
Diminished

6. Write the Roman numerals of the chord progression you hear. (6x3pts=18)
(Evaluator – Please play I-IV-I-V-I (i-iv-i-V-i) before playing each question.)

A.

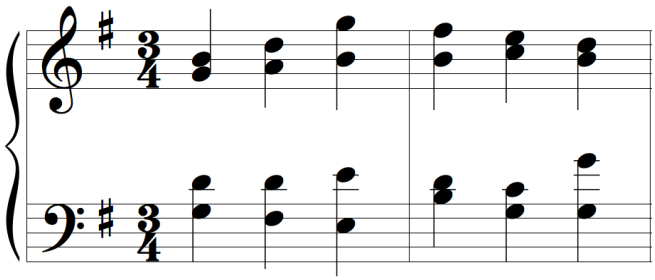

G: I V vi iii IV I

B.

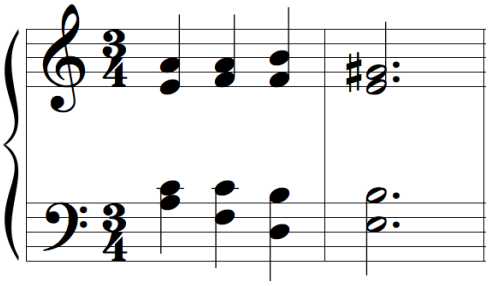

a: i VI ii° V

(Students do not need to answer inversion symbols such as V6, ii6 at this level.)

7. Identify the inversion of the chords you hear. Answer with root, 6, $\frac{6}{4}$. (3x3pts=9)

A.

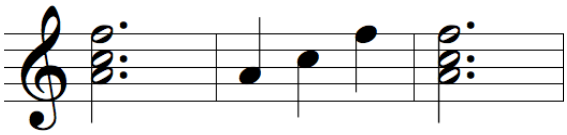

__6__

B.

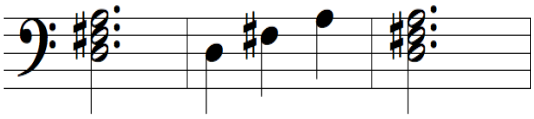

root

C.

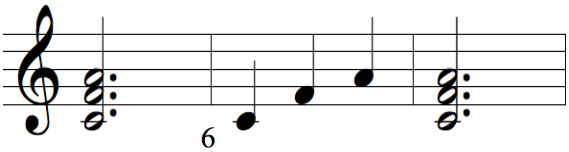

$\frac{6}{4}$

Copyright © 2014 by Colorado State Music Teachers Association

Answers - EAR TRAINING PRACTICE #1

CSMTA Achievement Day Name : _____ Teacher code: _____

Ear Training Level 10 Practice 1   Score : _____ 100

1. Are the minor scales you hear natural, harmonic, or melodic minor scale? Circle one answer. (2x3pts=6)

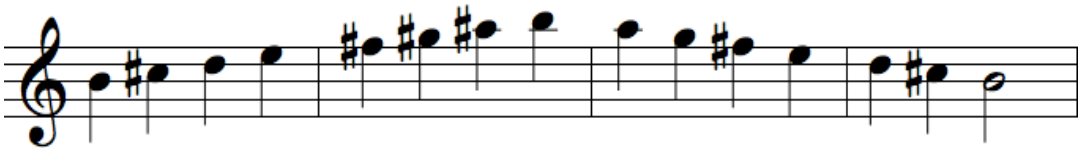

A.

Natural Harmonic (Melodic)

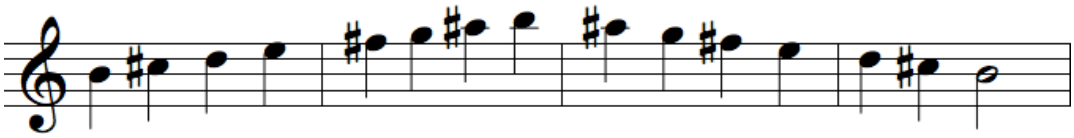

B.

Natural (Harmonic) Melodic

2. Identify the intervals you hear. Include the quality. Use "**M**" for major, "**m**" for minor, "**P**" for perfect, "**TT**" for tritone. (4x4pts=16)

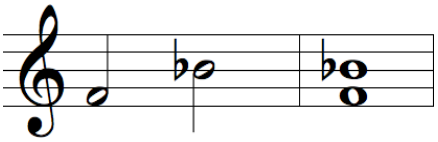

A.

__P4__

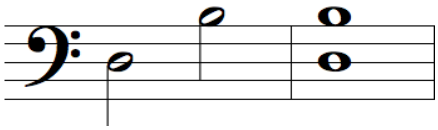

B.

__M6__

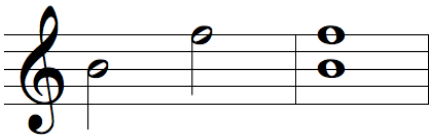

C.

__TT__

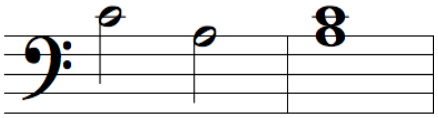

D.

__m3__

3. Circle one correct quality of the chords you hear. (4x3pts=12)

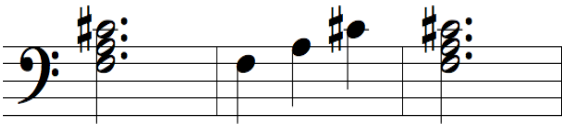

A.

Major Minor
(Augmented) Diminished

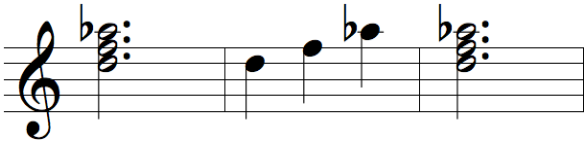

B.

Major Minor
Augmented (Diminished)

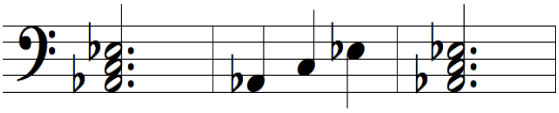

C.

(Major) Minor
Augmented Diminished

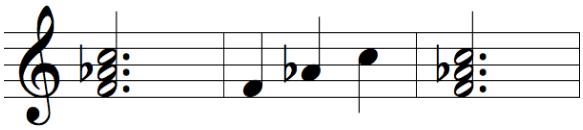

D.

Major (Minor)
Augmented Diminished

Copyright © 2014 by Colorado State Music Teachers Association

Answers - EAR TRAINING PRACTICE #1

4. Notate the rhythm you hear. (A 3x4pts=12, B 2x3pts=6, total 18)
(Evaluator – Please count for 1 measure before starting each question.)

A.

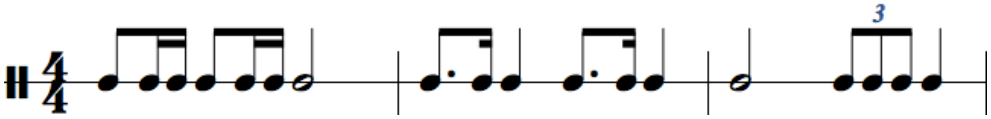

B.

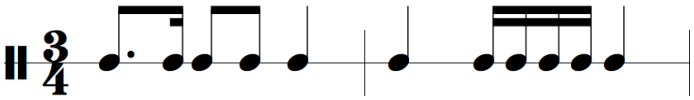

5. Identify the inversion of the chords you hear. Answer with root, 6, $^{6}_{4}$. (4x3pts=12)

A.

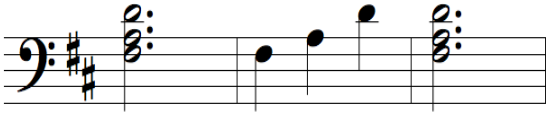

__6__

B.

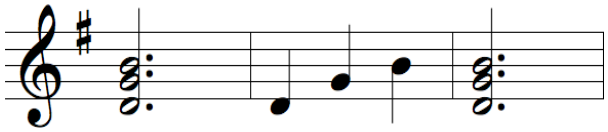

$^{6}_{4}$

C.

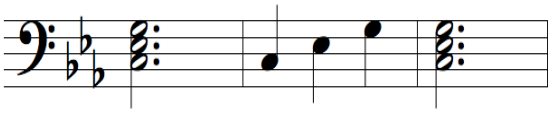

__root__

D.

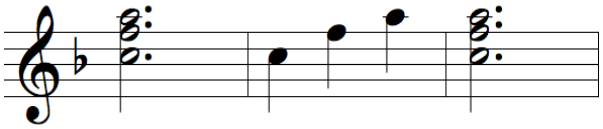

$^{6}_{4}$

6. Complete the empty measures. (6x3pts=18)
(Evaluator – Please play I-IV-I-V-I (i-iv-i-V-i) before playing each question.)

A. g minor

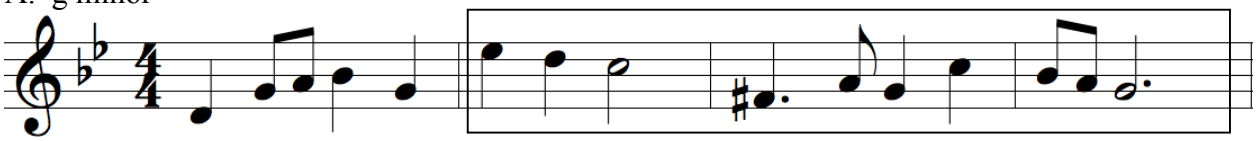

B. G major

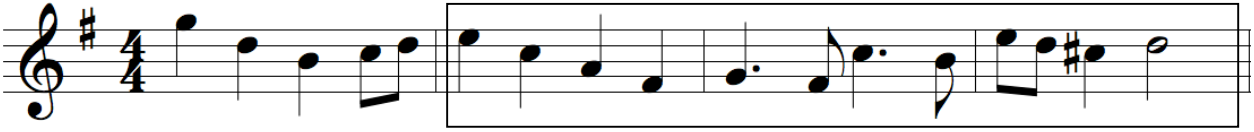

7. Write the chord progression in Roman numerals. Include the inversion symbols. (6x3pts=18)
(Evaluator – Please play I-IV-I-V-I (i-iv-i-V-i) before playing each question.)

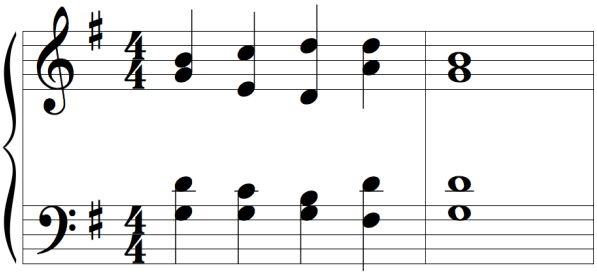

A.

G: I IV^{6}_{4} I V^{6} I

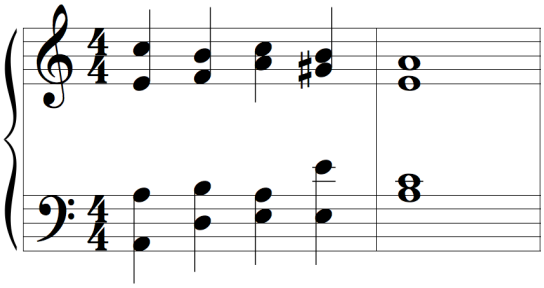

B.

a: i ii^{o6} i^{6}_{4} V i

Copyright © 2014 by Colorado State Music Teachers Association

Answers - EAR TRAINING PRACTICE #1

CSMTA Achievement Day Name : _____ Teacher code: _____

Ear Training Level 11 Practice 1   Score : _____ / 100

1.

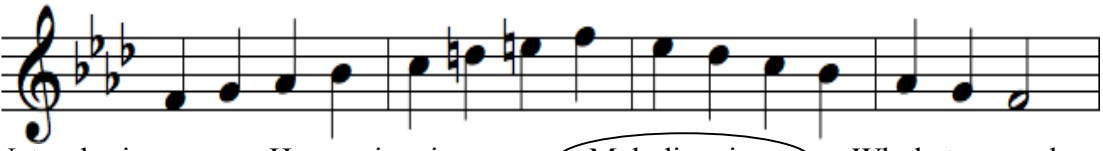

Is the scale you hear major, natural minor, harmonic minor, or melodic minor, or whole tone scale? Circle one answer. (3)

Natural minor Harmonic minor (Melodic minor) Whole tone scale

2.

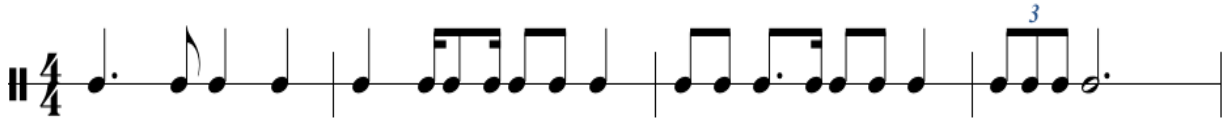

Notate the rhythm you hear. (4x4pts each m.=16)
(Evaluator – Please count for 1 measure before starting each question.)

3. Identify the intervals you hear. Include the quality. Use "**M**" for major, "**m**" for minor, "**P**" for perfect, "**TT**" for tritone. (3x3pts=9)

A. 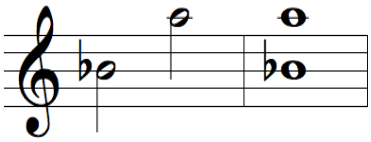

M7

B. 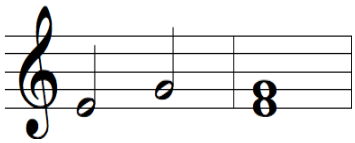

m3

C. 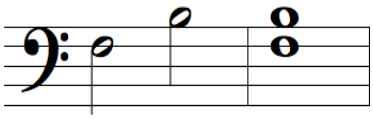

TT

4. Circle one correct name of the cadence you hear. (2x3pts=6)
(Evaluator – Please play I-IV-I-V-I before playing each question.)

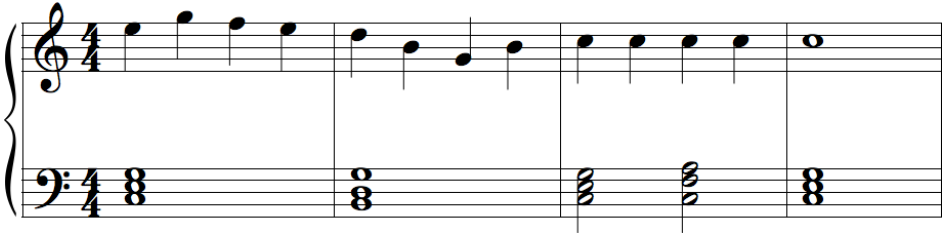

A. C major

Authentic cadence
(Plagal cadence)
Half cadence
Deceptive cadence

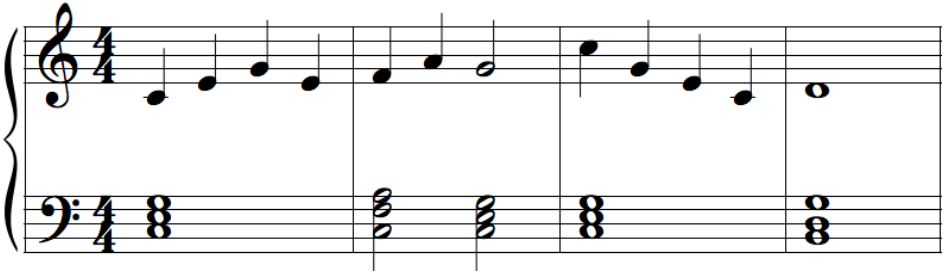

B. C major

Authentic cadence
Plagal cadence
(Half cadence)
Deceptive cadence

Copyright © 2014 by Colorado State Music Teachers Association

Answers - EAR TRAINING PRACTICE #1

5. Circle one correct quality of the seventh chords you hear. (3x3pts=9)

A.

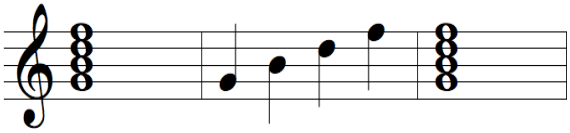

M7 (Mm7) m7 ø7 °7

B.

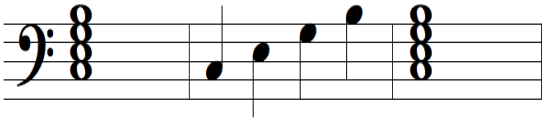

(M7) Mm7 m7 ø7 °7

C.

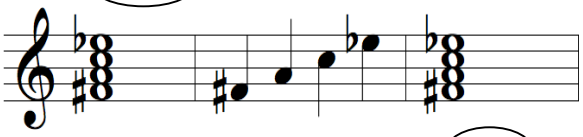

M7 Mm7 m7 ø7 (°7)

6. Notate the melody you hear. (8x3pts each m.=24)
(Evaluator – Please play I-IV-I-V-I (i-iv-i-V-i) before playing each question and count for 1 measure before playing the music. Students are given the first note.)

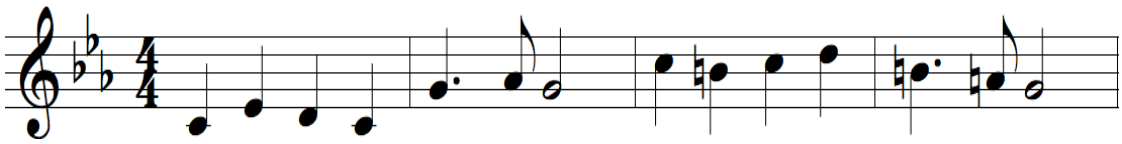

A.
c minor

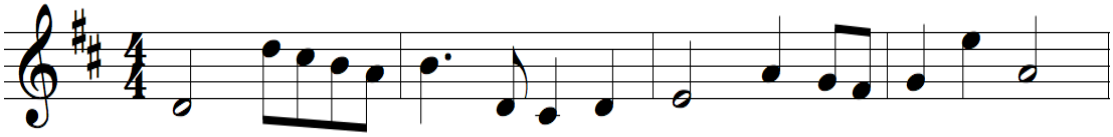

B.
D major

7. Write the chord progression you hear. Include the inversion symbols. (7x3pts=21)
(Evaluator – Please play I-IV-I-V-I (i-iv-i-V-i) before playing each question.)

A.

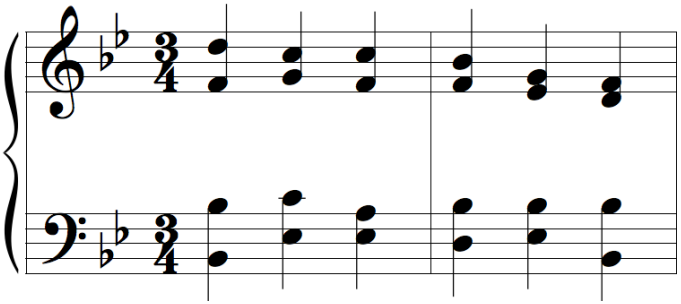

B♭: I ii^6 V^4_2 I^6 IV I

B.

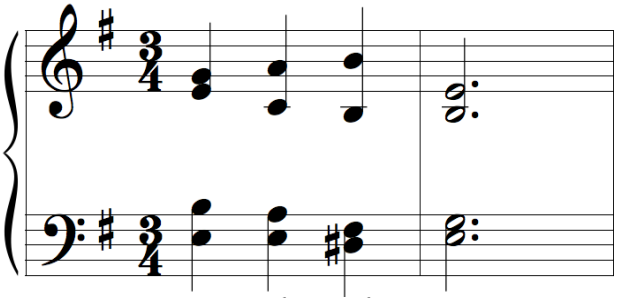

e: i iv^6_4 V^6 i

Copyright © 2014 by Colorado State Music Teachers Association

Answers - EAR TRAINING PRACTICE #1

8. Identify the inversion of the 7th chords you hear. Answer with 7, $\frac{6}{5}$, $\frac{4}{3}$, $\frac{4}{2}$. (4x3pts=12)

A.

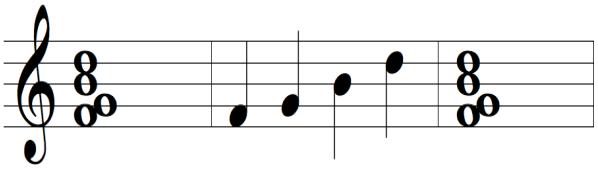

4
2

B.

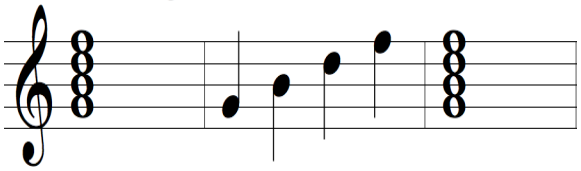

7

C.

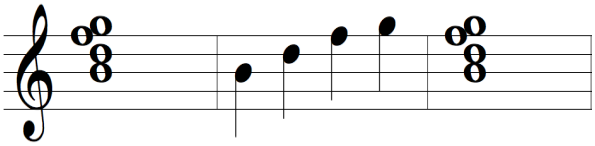

6
5

D.

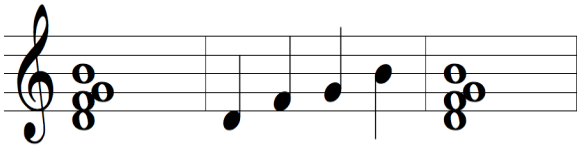

4
3

Copyright © 2014 by Colorado State Music Teachers Association

Answers - EAR TRAINING PRACTICE #1

CSMTA Achievement Day Name : _____ Teacher code: _____

Ear Training Level 12 Practice 1 Page 1 of 2 Score : _____ / 100

1.

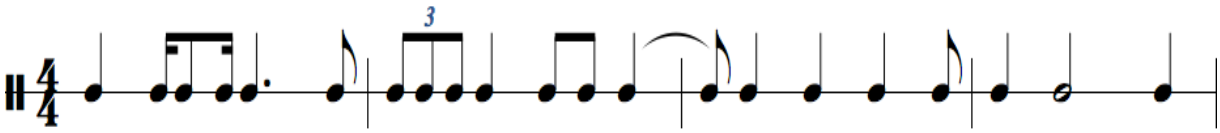

Notate the rhythm you hear. (4x4pts each m.=16)
   (Evaluator – Please count for 1 measure before starting each question.)

2.

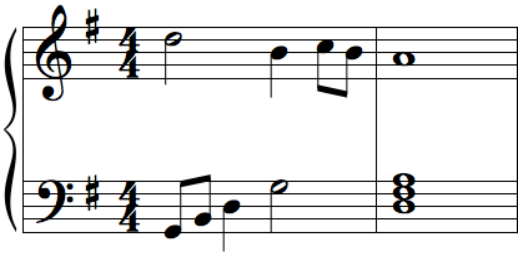

Circle one correct name of the cadence you hear. (Both A and B are in G major.) (2x3pts=6)
   (Evaluator – Please play I-IV-I-V-I (i-iv-i-V-i) before playing each question.)

A. G major

Authentic cadence
Half cadence
Plagal cadence
Deceptive cadence

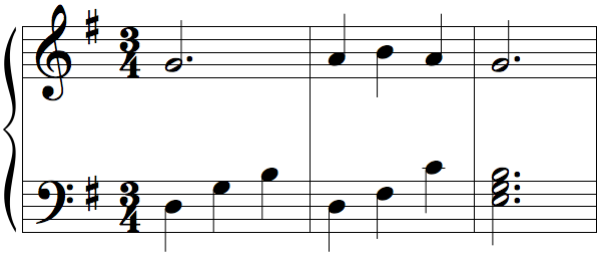

B. G major

Authentic cadence
Half cadence
Plagal cadence
Deceptive cadence

3. Identify the intervals you hear. Include the quality. Use "**M**" for major, "**m**" for minor, "**P**" for perfect, "**TT**" for tritone. (3x4pts=12)

A.

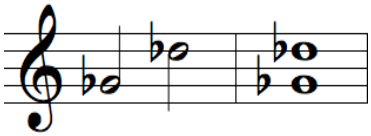

P5

B.

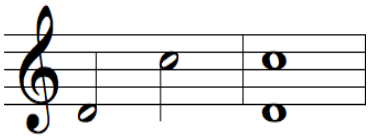

m7

C.

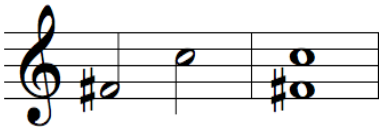

TT

4. Circle one correct quality of the seventh chords you hear. (2x4pts=8)

A.

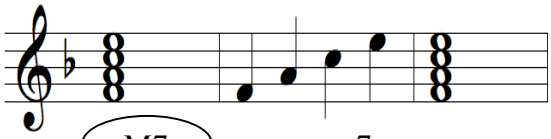

M7 ø7
Mm7 °7
m7

B.

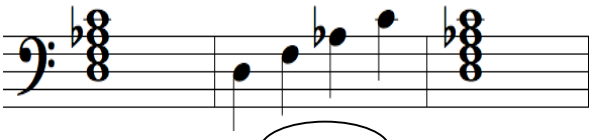

M7 ø7
Mm7 °7
m7

Copyright © 2014 by Colorado State Music Teachers Association

Answers - EAR TRAINING PRACTICE #1

5. Notate the music you hear. (8x4pts each m.=32)
(Evaluator – Please play I-IV-I-V-I (i-iv-i-V-i) before playing each question and count for 1 measure before playing the music. Students are given the first note in each clef.)

A. C major

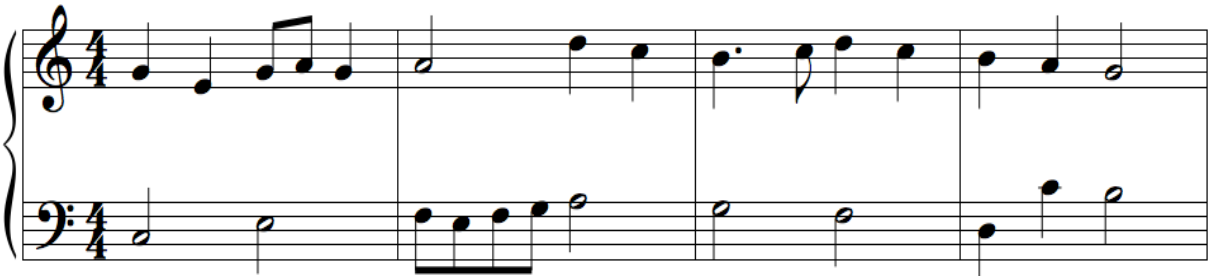

B. d minor

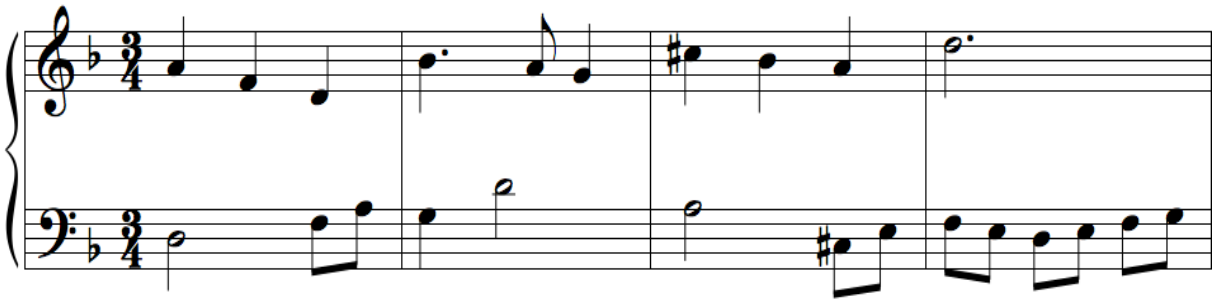

6.

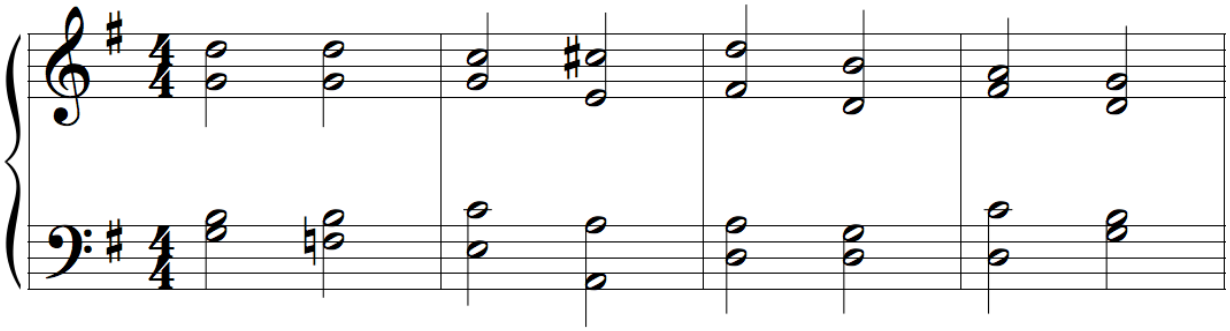

Write the chord progression you hear. Include the inversion symbols. (6x3pts=18)
(Evaluator – Please play I-IV-I-V-I (i-iv-i-V-i) before playing each question.)

G: I V^4_2/IV IV^6 V/V V I^6_4 V^7 I

7. Identify the inversion of the 7th chords you hear. Answer with 7, $\frac{6}{5}$, $\frac{4}{3}$, $\frac{4}{2}$. (2x4pts=8)

A. 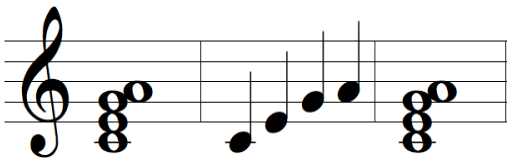 $\frac{6}{5}$

B. 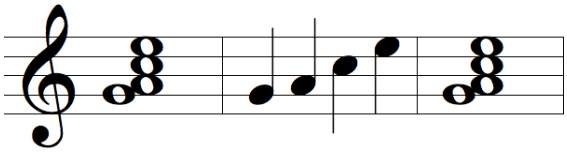 $\frac{4}{2}$

Copyright © 2014 by Colorado State Music Teachers Association